

CLASS: 2

**SESSION NO.: 4** 

**SUBJECT: MATHEMATICS** 

**TOPIC: CH-6 MULTIPLICATION** 

**SUB TOPIC:LET US REVISE..** 

.

#### **CHANGING YOUR TOMORROW**

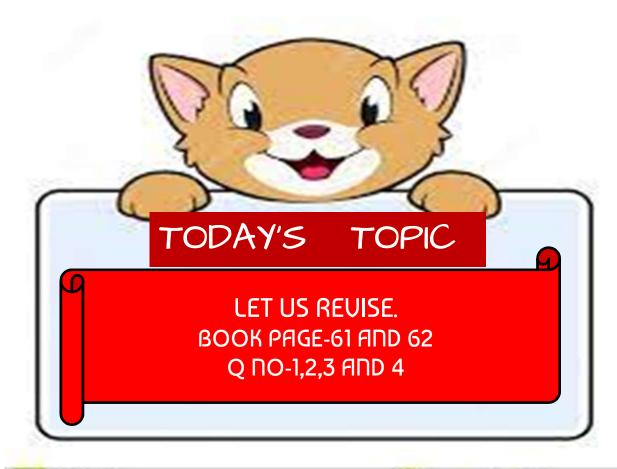
Website: www.odmegroup.org


Email: info@odmps.org


Toll Free: **1800 120 2316** 

Sishu Vihar, Infocity Road, Patia, Bhubaneswar-751024

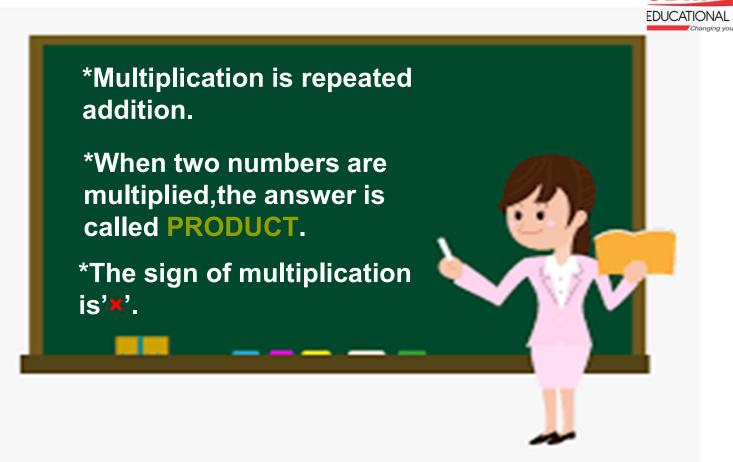


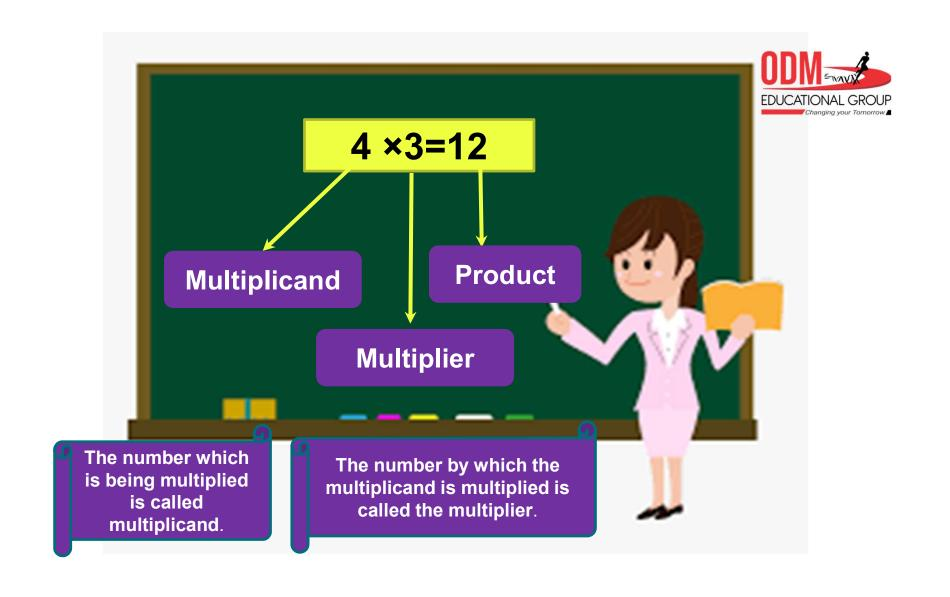










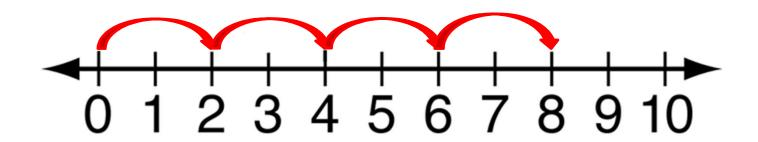









### Multiplication of 2 by 4 using a number line.



$$4 \times 2 = 8$$

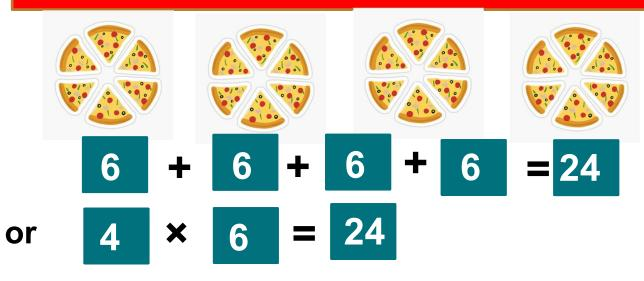


# 1. There are 2 ponds. Each pond has 4 ducks. How many ducks are there in two ponds.





## 2. A pizza has 6 slices. How many slices will 4 pizzas have:

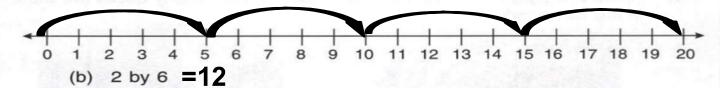


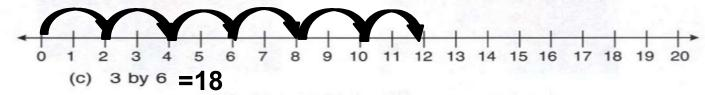
3. Multiplication of 2 by 6 using a number line.

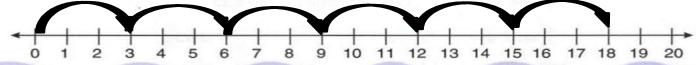


$$6 \times 2 = 12$$

- 4. Multiply the following using a number line.
  - (a) 5 by 4 =20



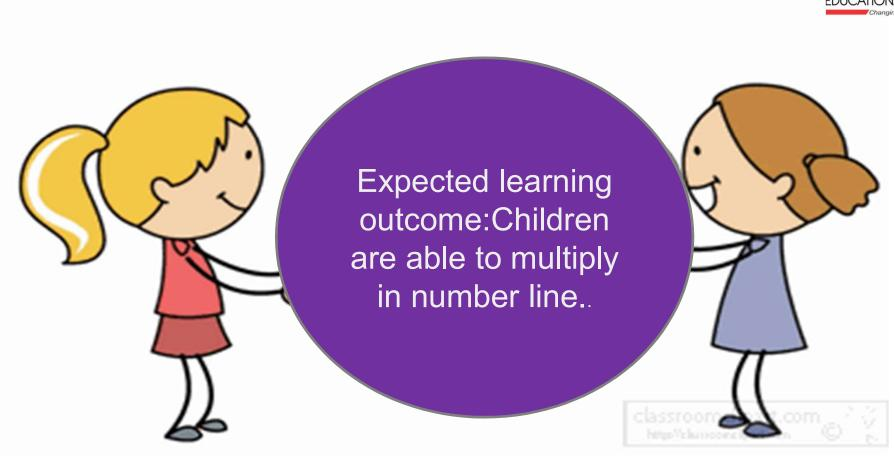






SUB	HOME ASSIGNMENT
Mathematics	Practice book page-63 Qno 5 in book.







# THANKING YOU ODM EDUCATIONAL GROUP