ODM EDUCATIONAL GROUP
Changing your Tomorrow

CLASS : 2
SESSION NO : 2
SUBJECT : MATHEMATICS
TOPIC: CH-8 GEOMETRY
SUB TOPIC:LET US REVISE .

Website: www.odmegroup.org
Email: info@odmps.org
Toll Free: **1800 120 2316**
Sishu Vihar, Infocity Road, Patia, Bhubaneswar- 751024

ODM EDUCATIONAL GROUP
Changing your Tomorrow

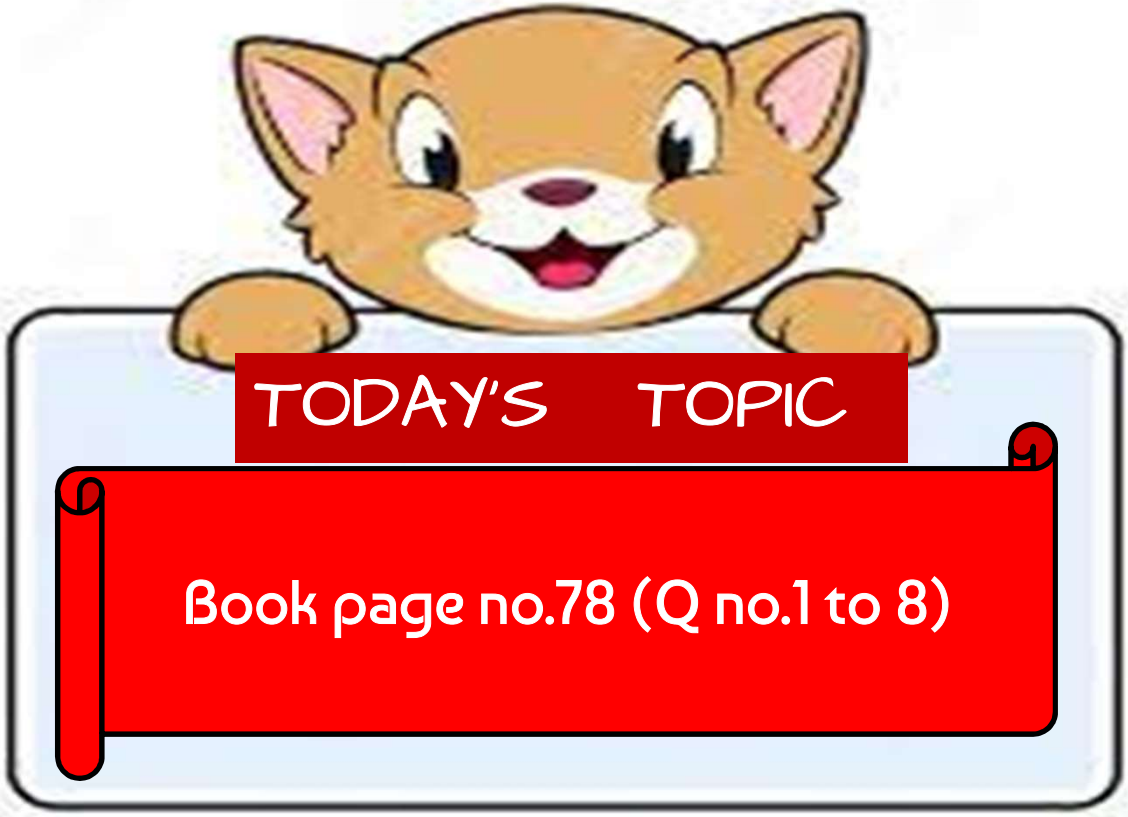

ODM EDUCATIONAL GROUP
Changing your Tomorrow

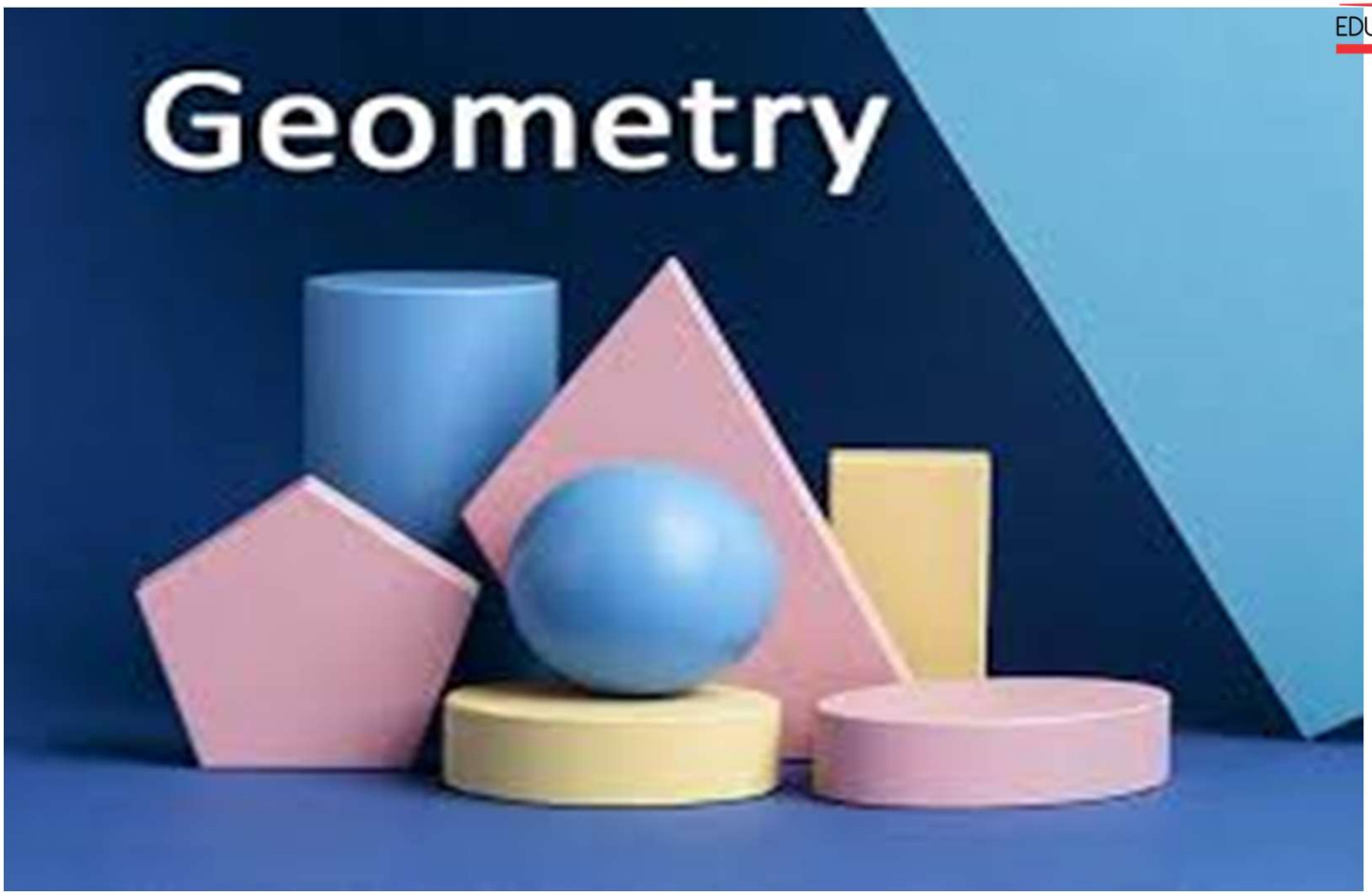

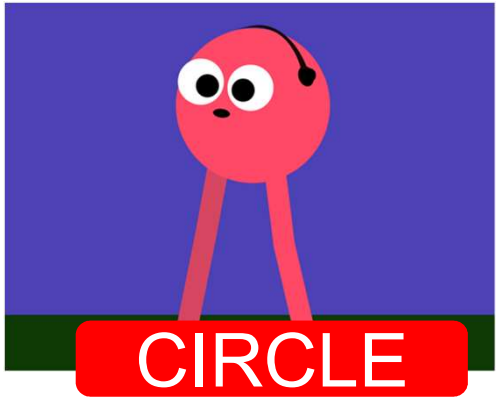

CIRCLE

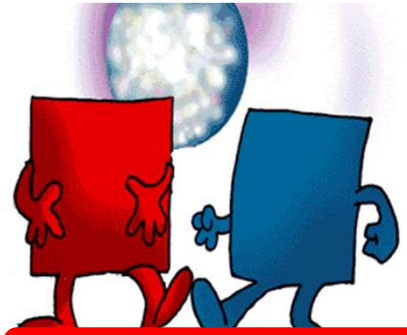

RECTANGLE

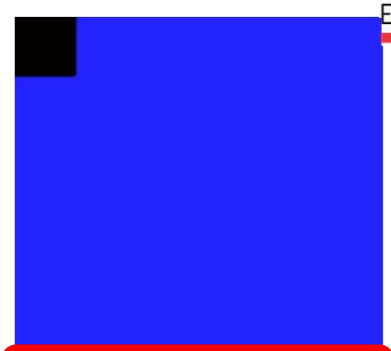

SQUARE

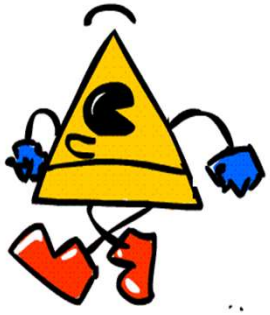

TRIANGLE

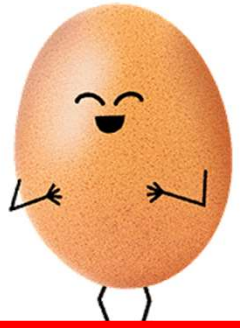

OVAL

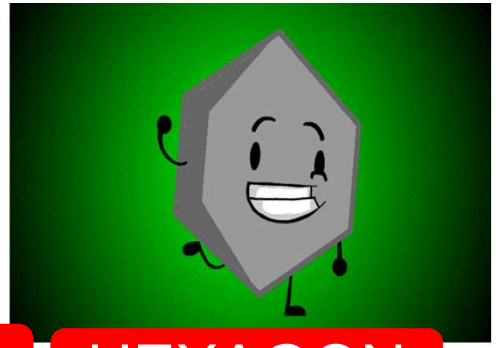

HEXAGON

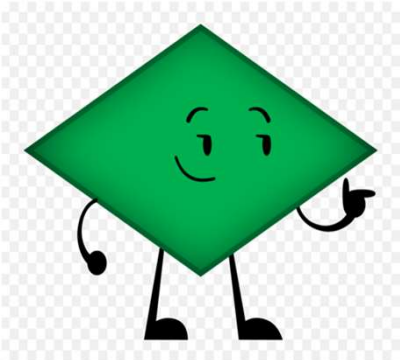

RHOMBUS

2-D shapes

Object related to the shapes.

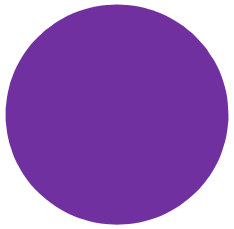

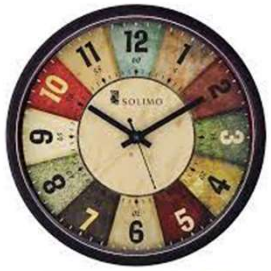

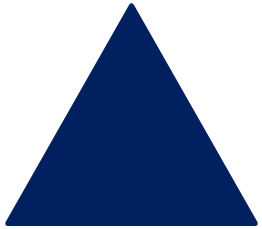

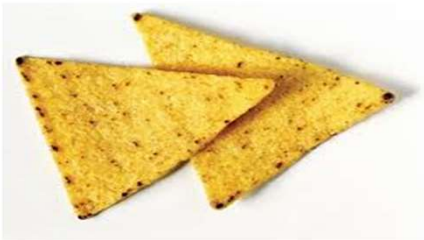

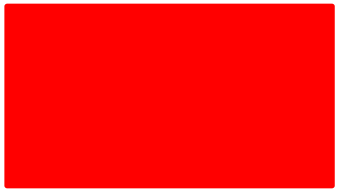

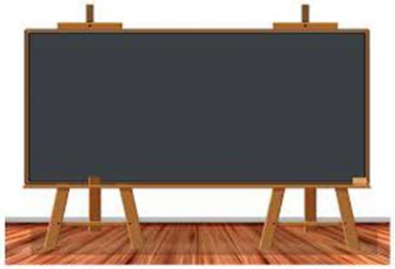

ODM EDUCATIONAL GROUP
Changing your Tomorrow

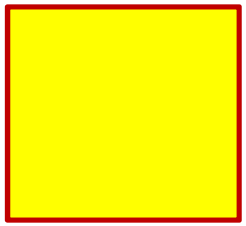

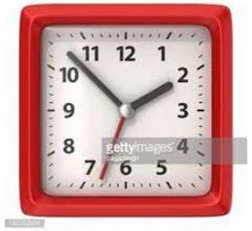

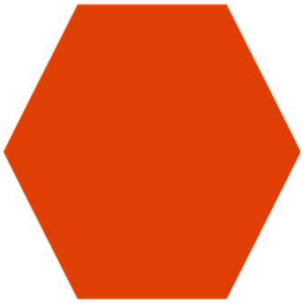

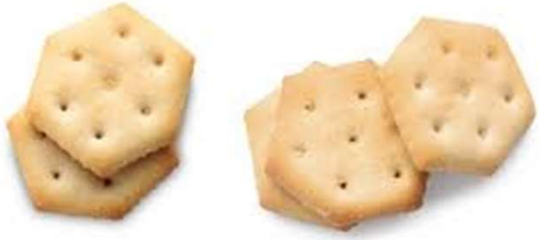

shutterstock.com · 1811695207

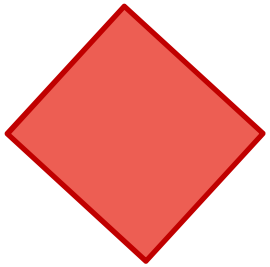

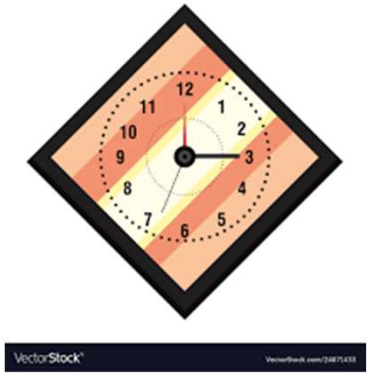

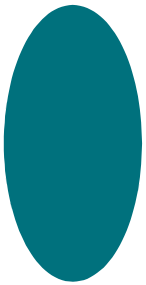

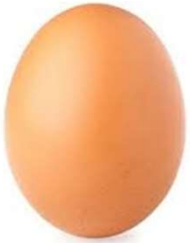

shutterstock.com · 66278776

DIAGONALS

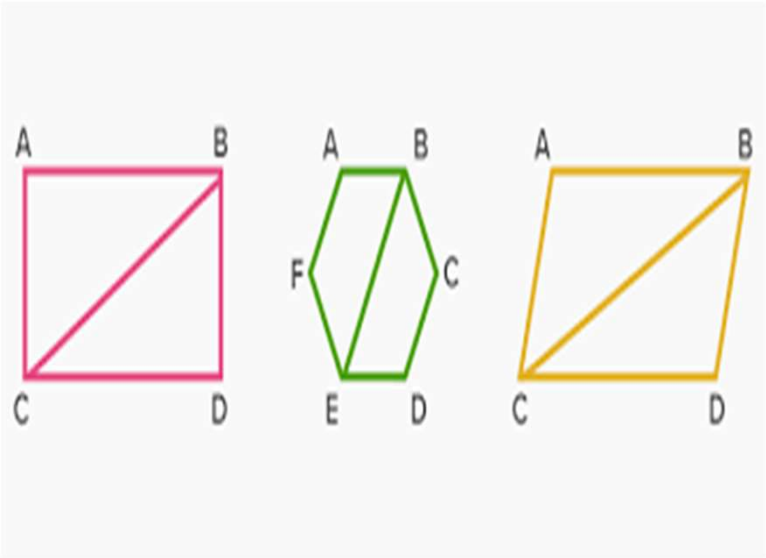

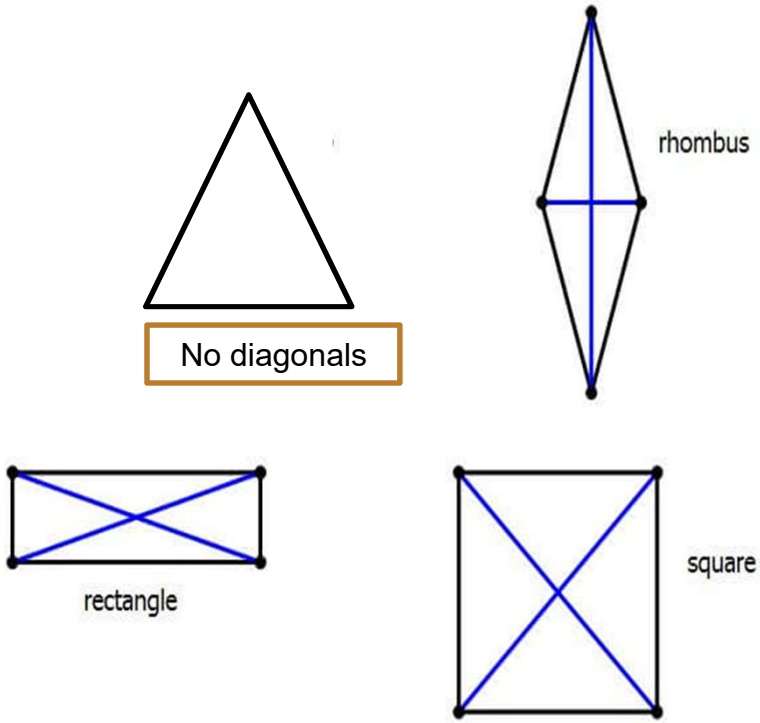

VERTICES

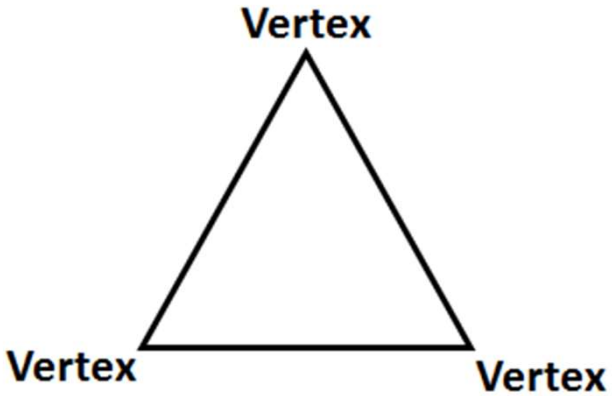

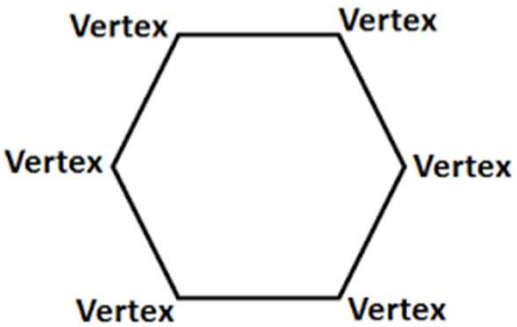

SIDES

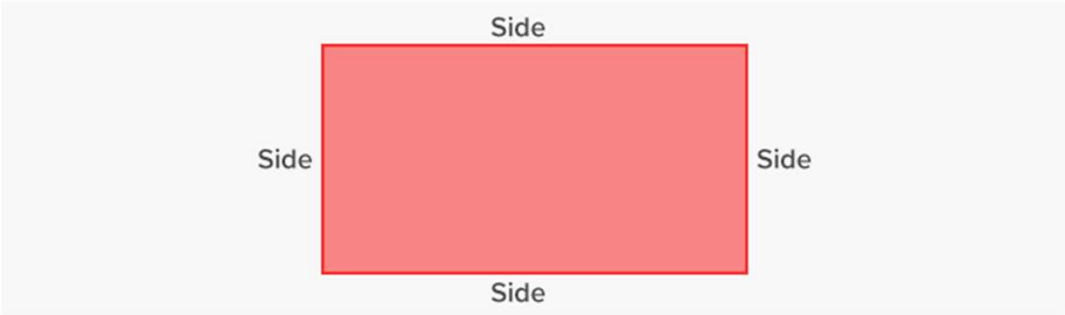

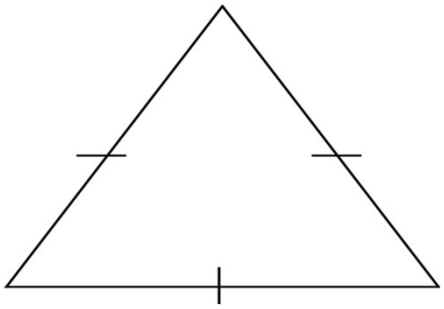

Today's topic

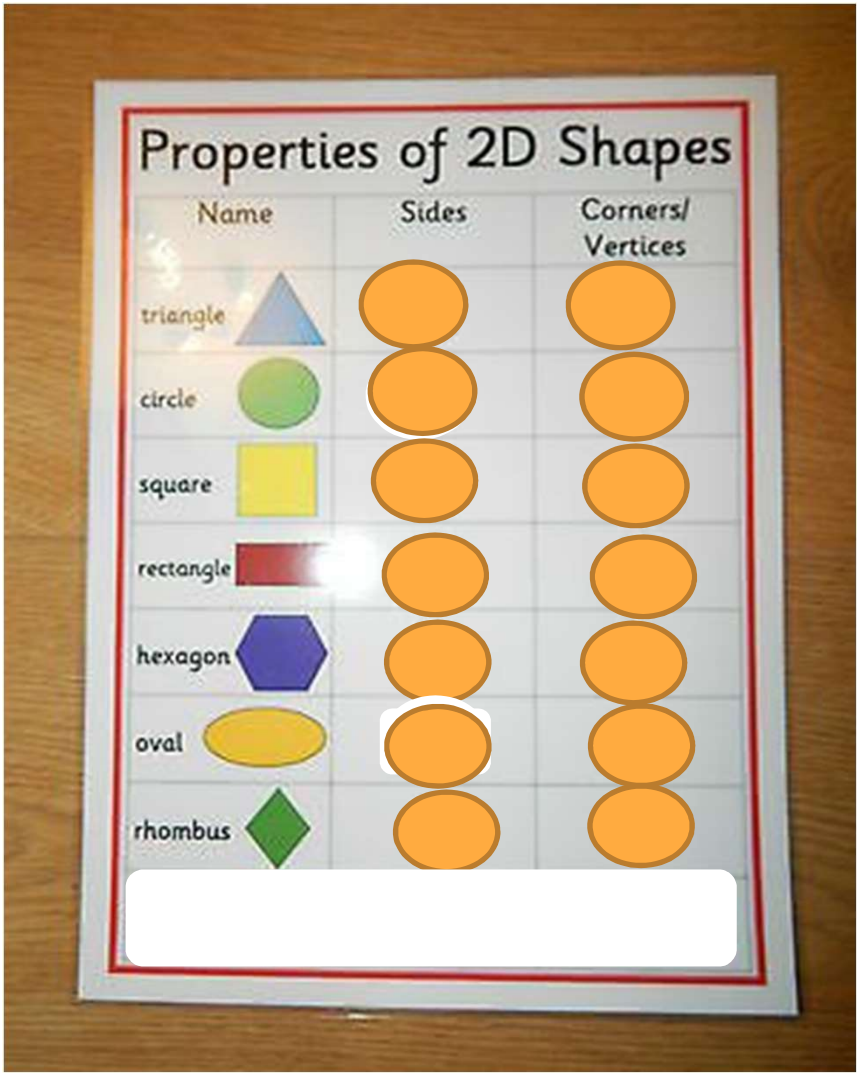

Answer the following.

C.W

Answer the following questions.

1.

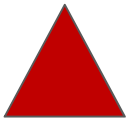

Which shape has 3 vertices?

Ans) Triangle.

2.

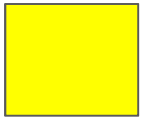

Which shape has all 4 sides equal?

Ans) Square.

3.

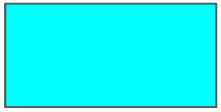

Which shape has its opposite sides equal?

Ans) Rectangle.

4.

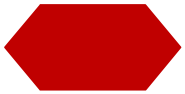

How many sides does a hexagon have?

Ans) 6 sides.

5)

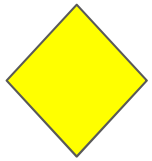

Which shape has unequal diagonals?

Ans) Rhombus.

6)

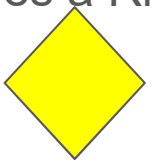

How many vertices does a Rhombus have?

Ans) 4 Vertices.

7)

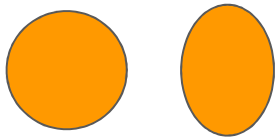

Name two shapes having no sides.

Ans) Circle and Oval.

8)

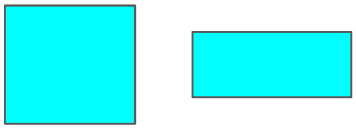

Name two shapes having equal diagonals.

Ans) Square and Rectangle.

Home assignment-_____

ODM EDUCATIONAL GROUP
Changing your Tomorrow

THANKING YOU

ODM EDUCATIONAL GROUP