ODM EDUCATIONAL GROUP
Changing your Tomorrow

CLASS : 2
SESSION NO : 4
SUBJECT : MATHEMATICS
TOPIC: CH-8 GEOMETRY
SUB TOPIC:3-D SHAPES .

Website: www.odmegroup.org
Email: info@odmps.org
Toll Free: **1800 120 2316**
Sishu Vihar, Infocity Road, Patia, Bhubaneswar- 751024

ODM EDUCATIONAL GROUP
Changing your Tomorrow

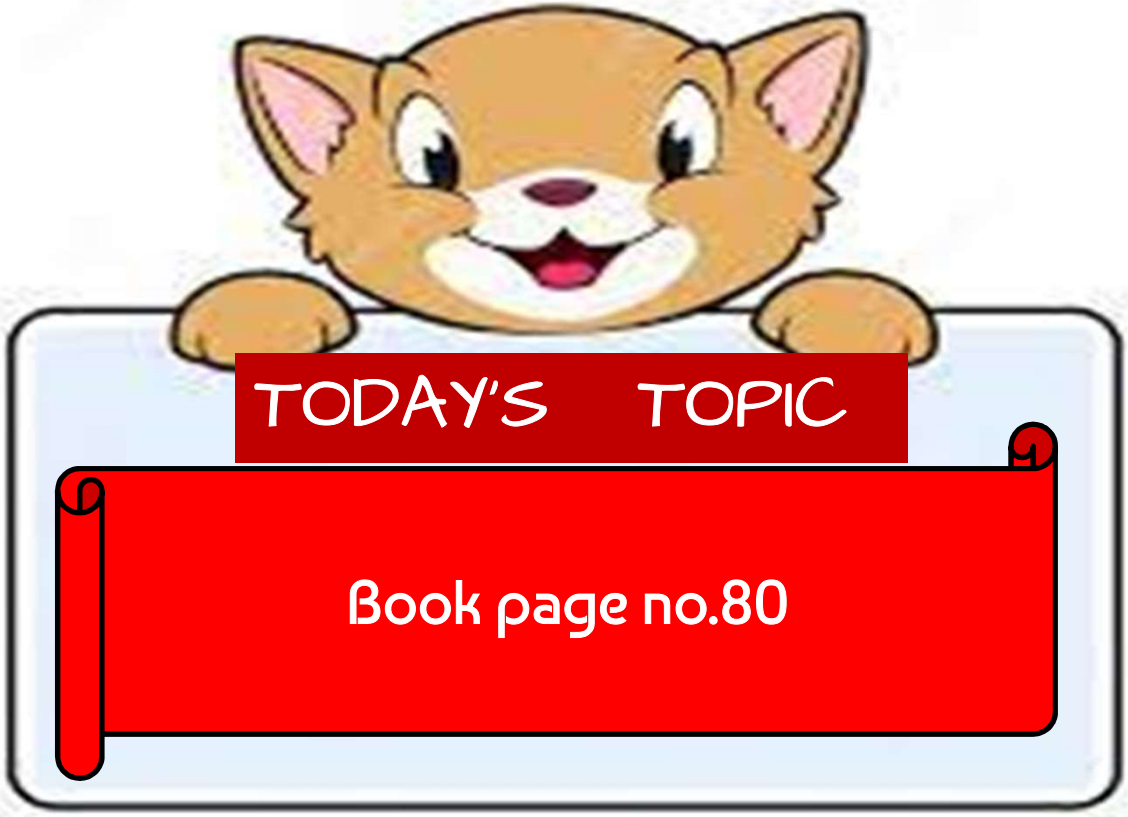

ODM EDUCATIONAL GROUP
Changing your Tomorrow

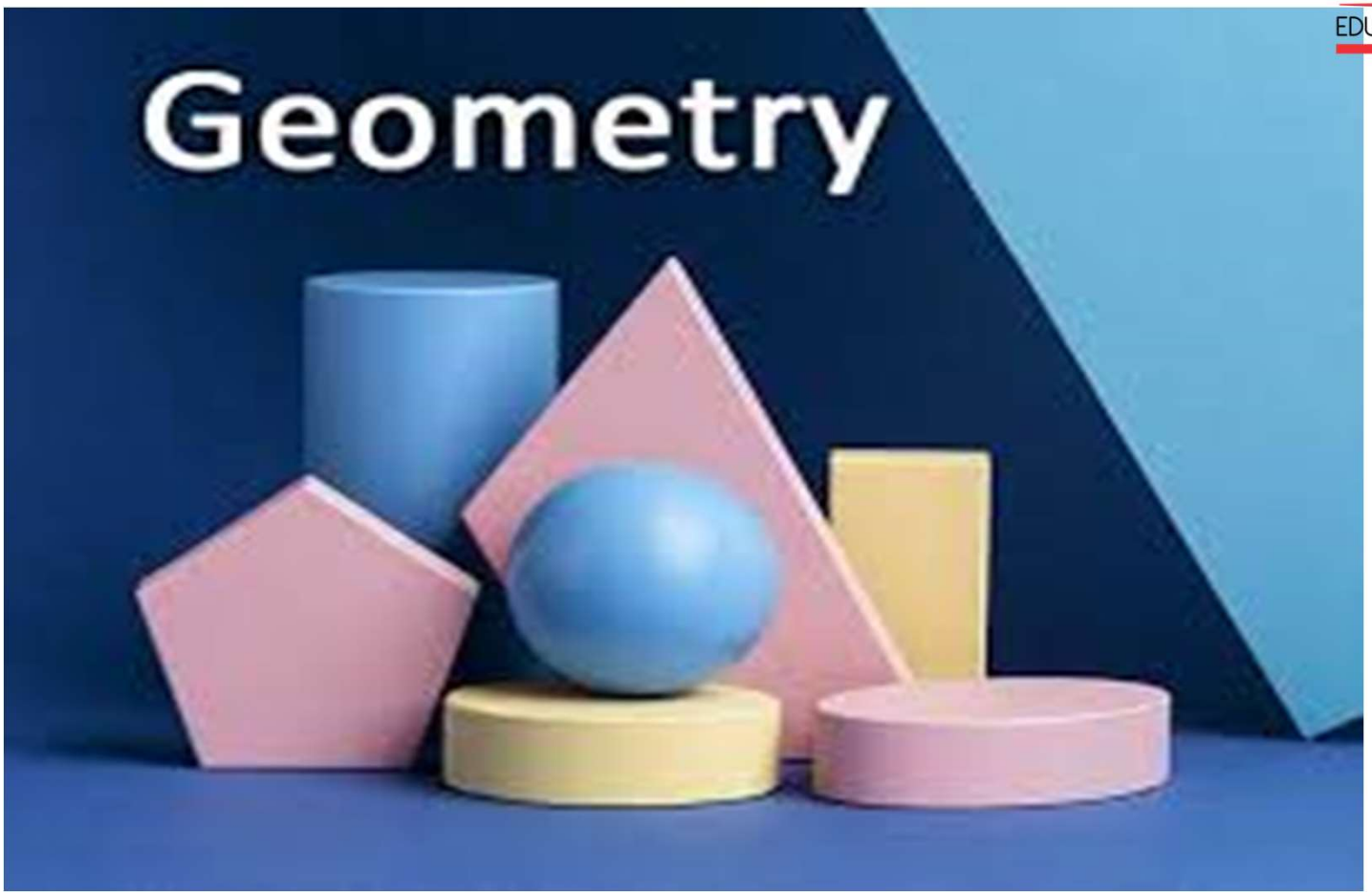

2-D SHAPES

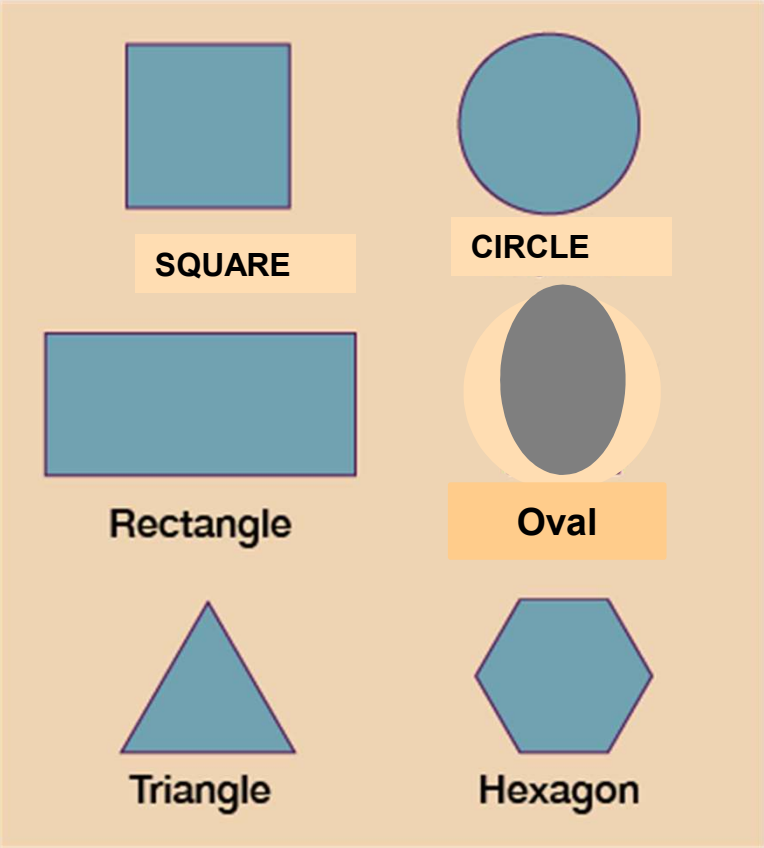

3-D SHAPES

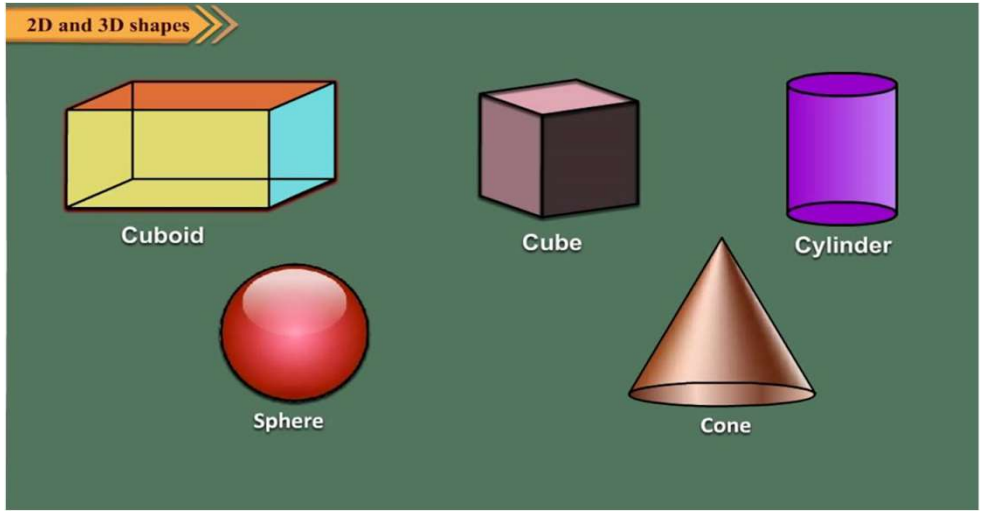

2-D shapes ⟶ length and width

3-D shapes ⟶ length, width and height

Shapes	Cube	Cuboid	Sphere	Cylinder	Cone
	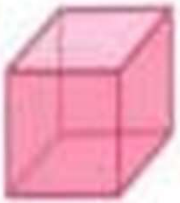	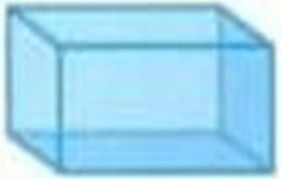	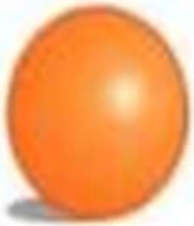	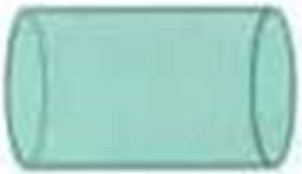	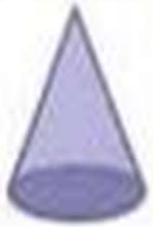
Vertices	8	8	0	0	1
Edges	12	12	0	2	1
Flat faces	6	6	0	2	1
Curved faces	0	0	1	1	1

ACTIVITY

Put the correct shapes in given box.

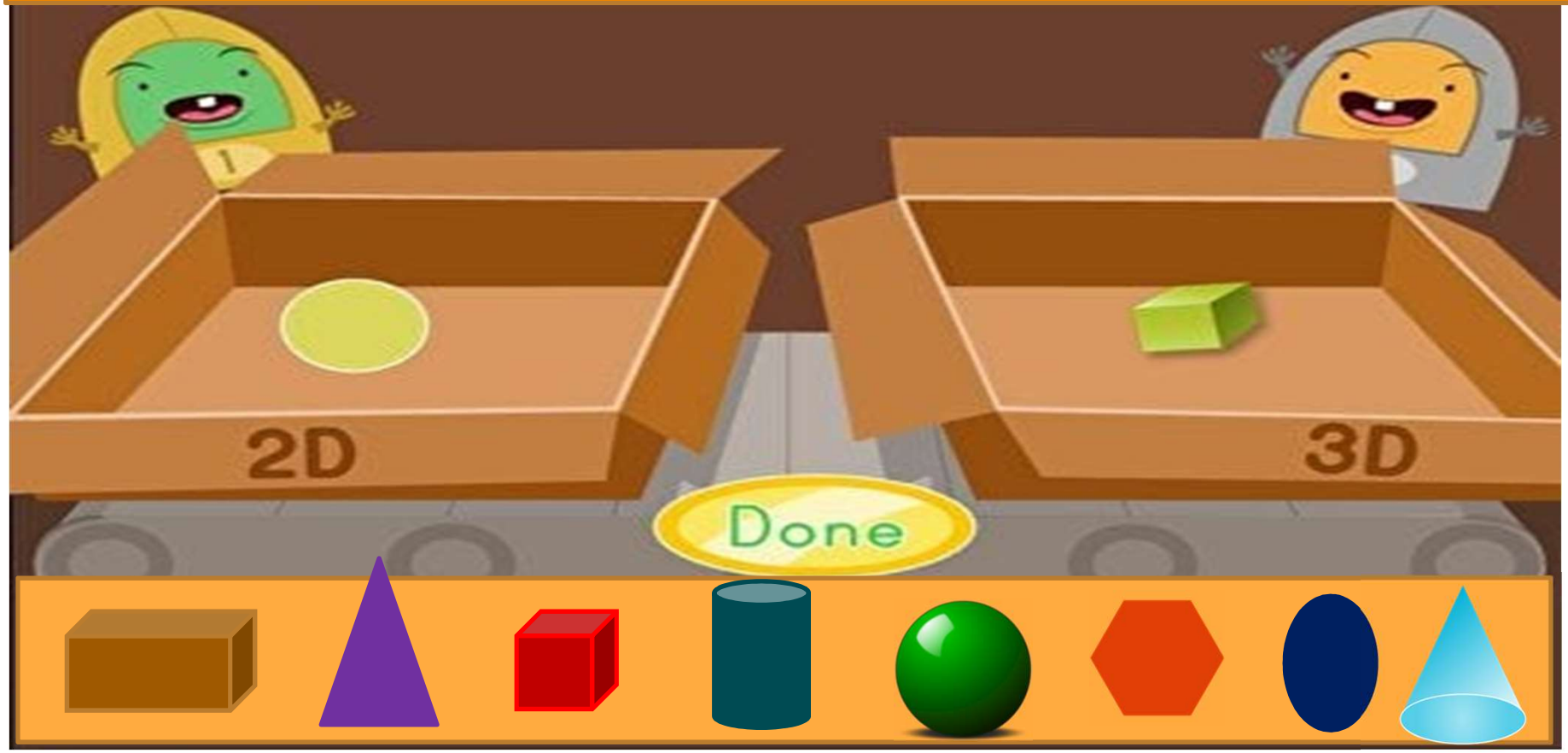

3-

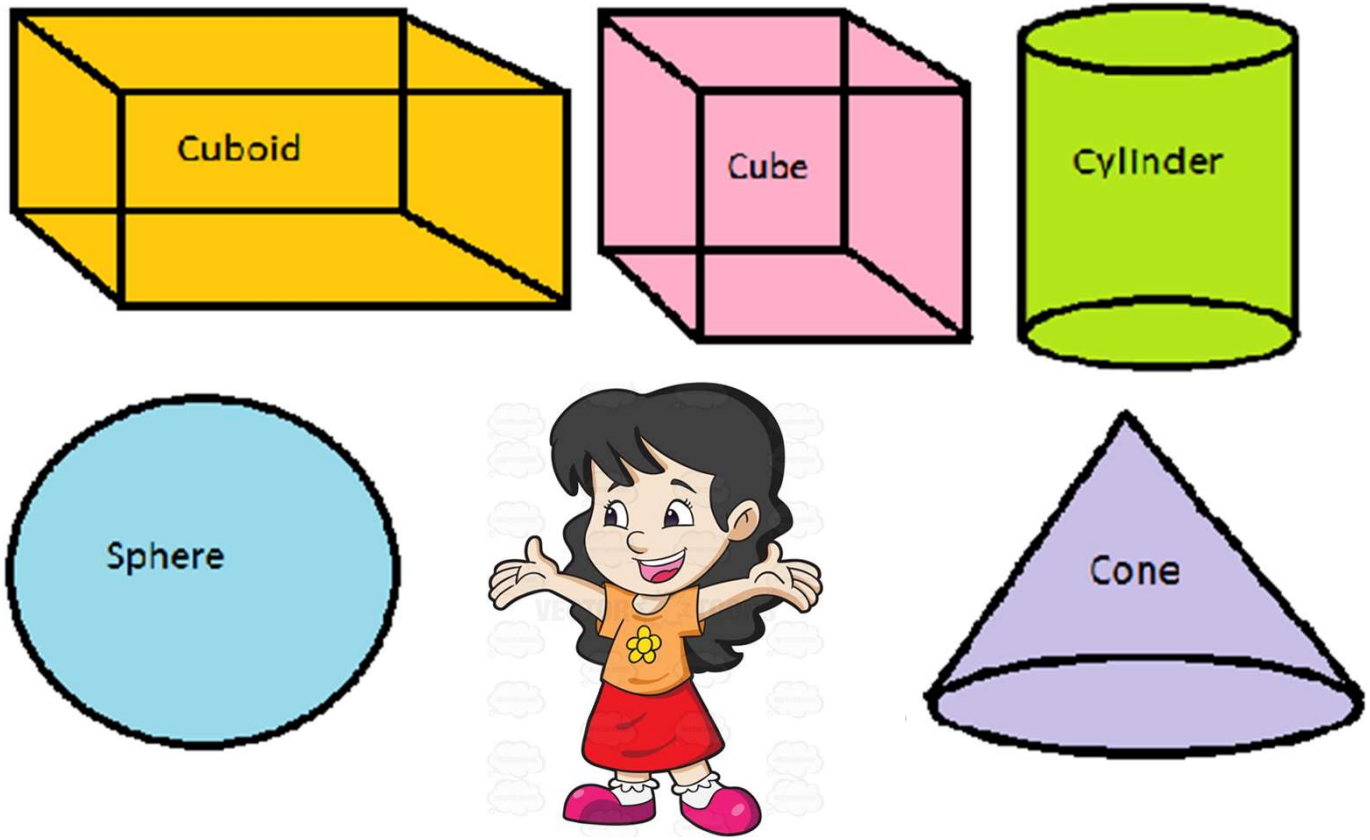

D SHAPES

Today's topic

Objects related to 3-D shape.

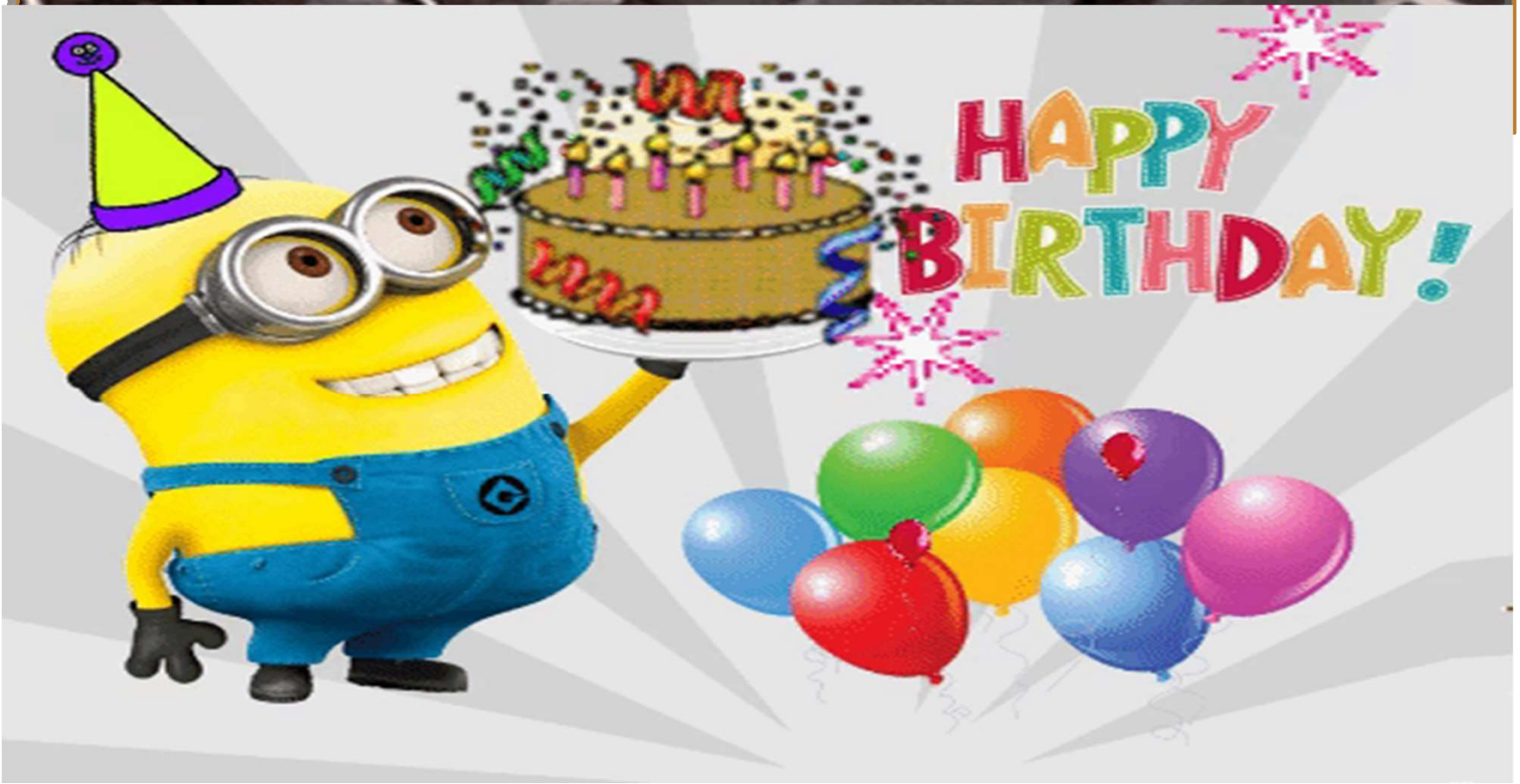

Activity-Drag the correct related objects.

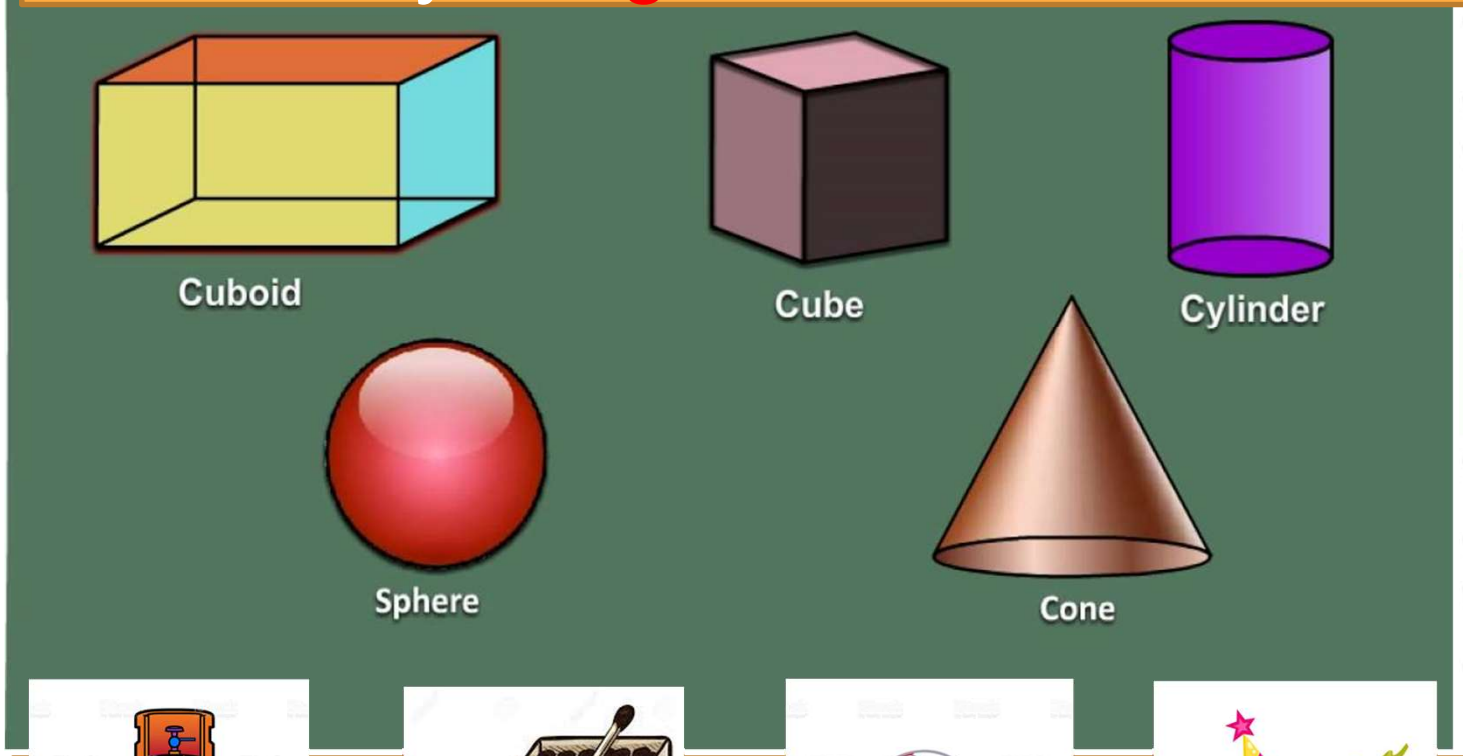

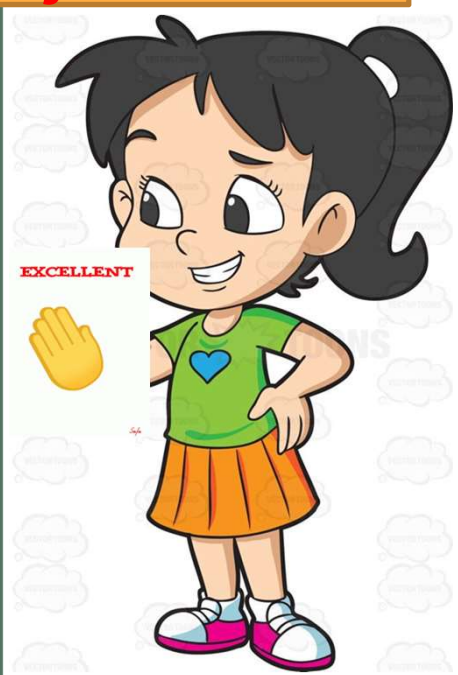

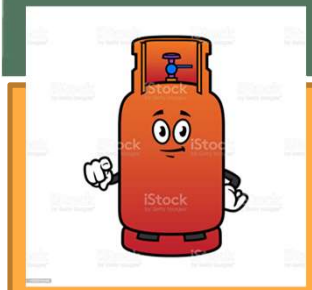

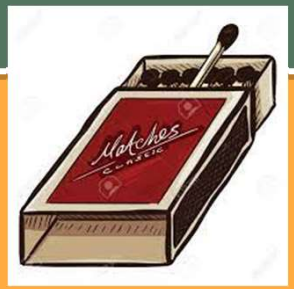

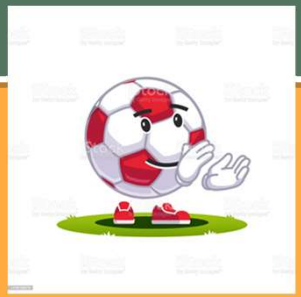

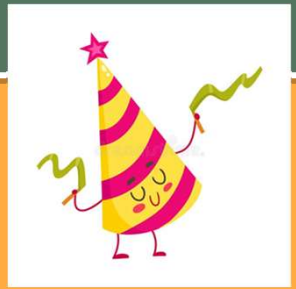

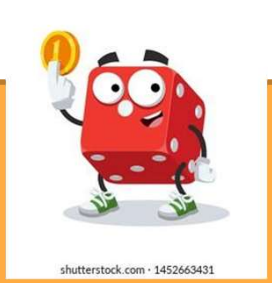

CW

In book page no-80

ODM EDUCATIONAL GROUP
Changing your Tomorrow

A. Circle the correct shape of the following objects.

1. 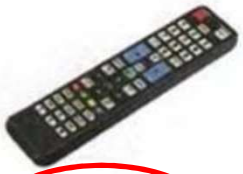

Sphere **Cuboid** Rectangle

2. 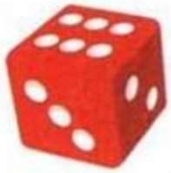

Cube Cuboid Square

3. 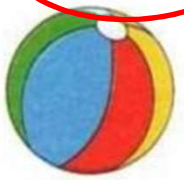

Sphere Circle Cylinder

4. 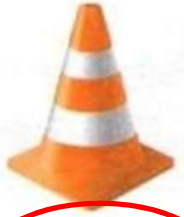

Triangle **Cone** Cylinder

5. 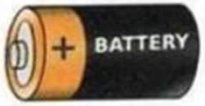

Cylinder Cone Rectangle

B. Circle the object having :

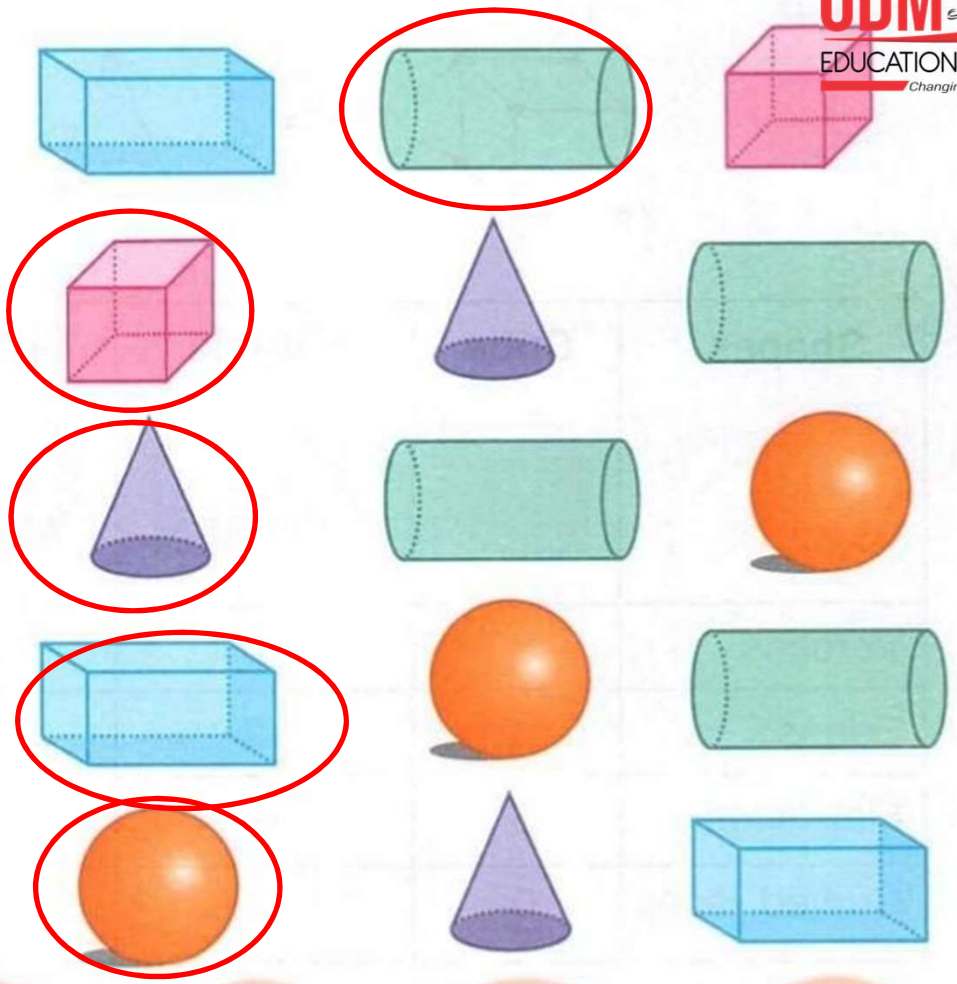

1. A curved surface.
2. 12 edges and 8 vertices.
3. 1 vertex.
4. Only flat faces.
5. No vertex.

ODM EDUCATIONAL GROUP
Changing your Tomorrow

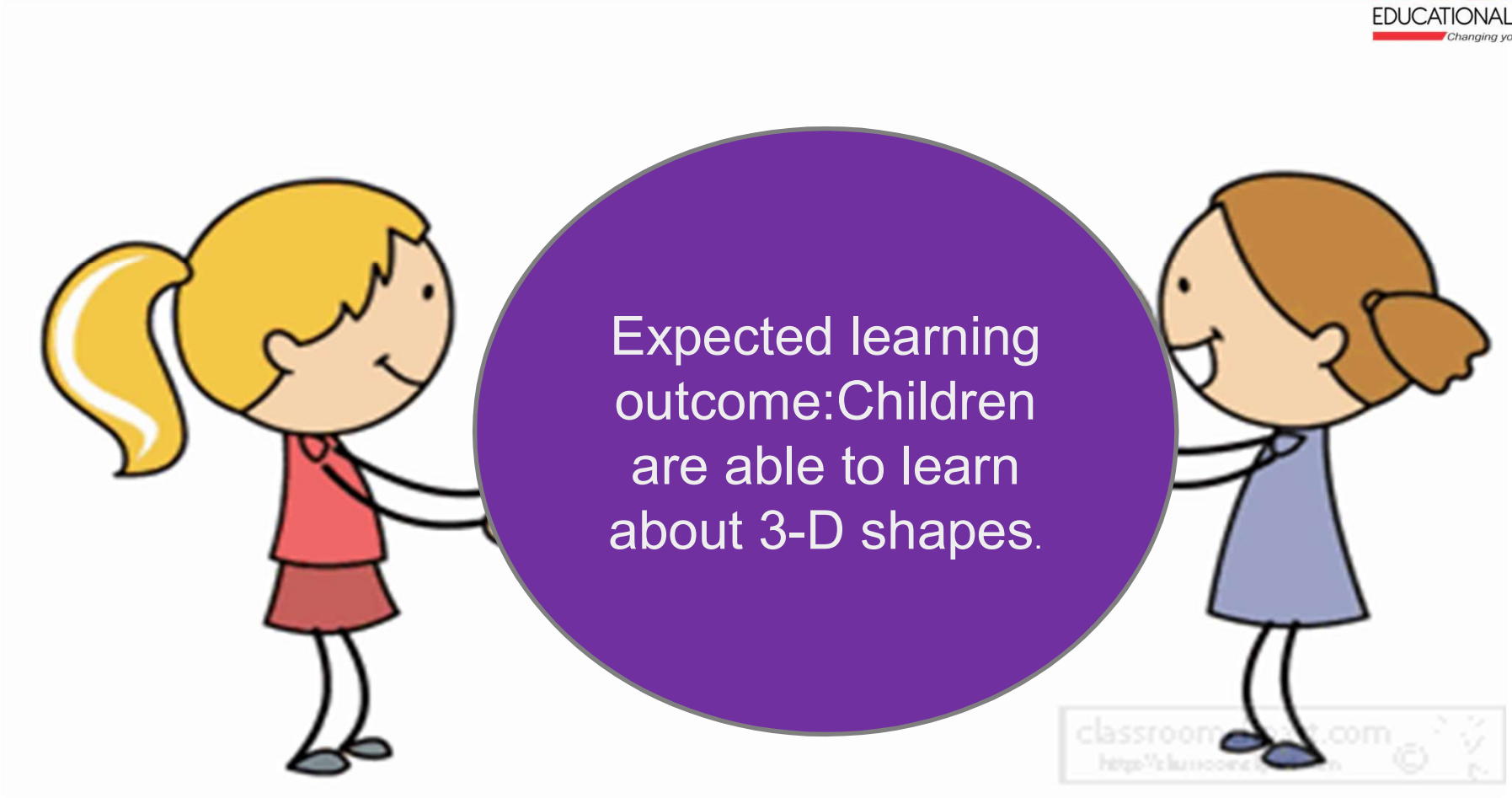

Home assignment-Paste 2 pictures of 3-D shapes in maths note book.

Expected learning outcome:Children are able to learn about 3-D shapes.

ODM EDUCATIONAL GROUP
Changing your Tomorrow

THANKING YOU

ODM EDUCATIONAL GROUP