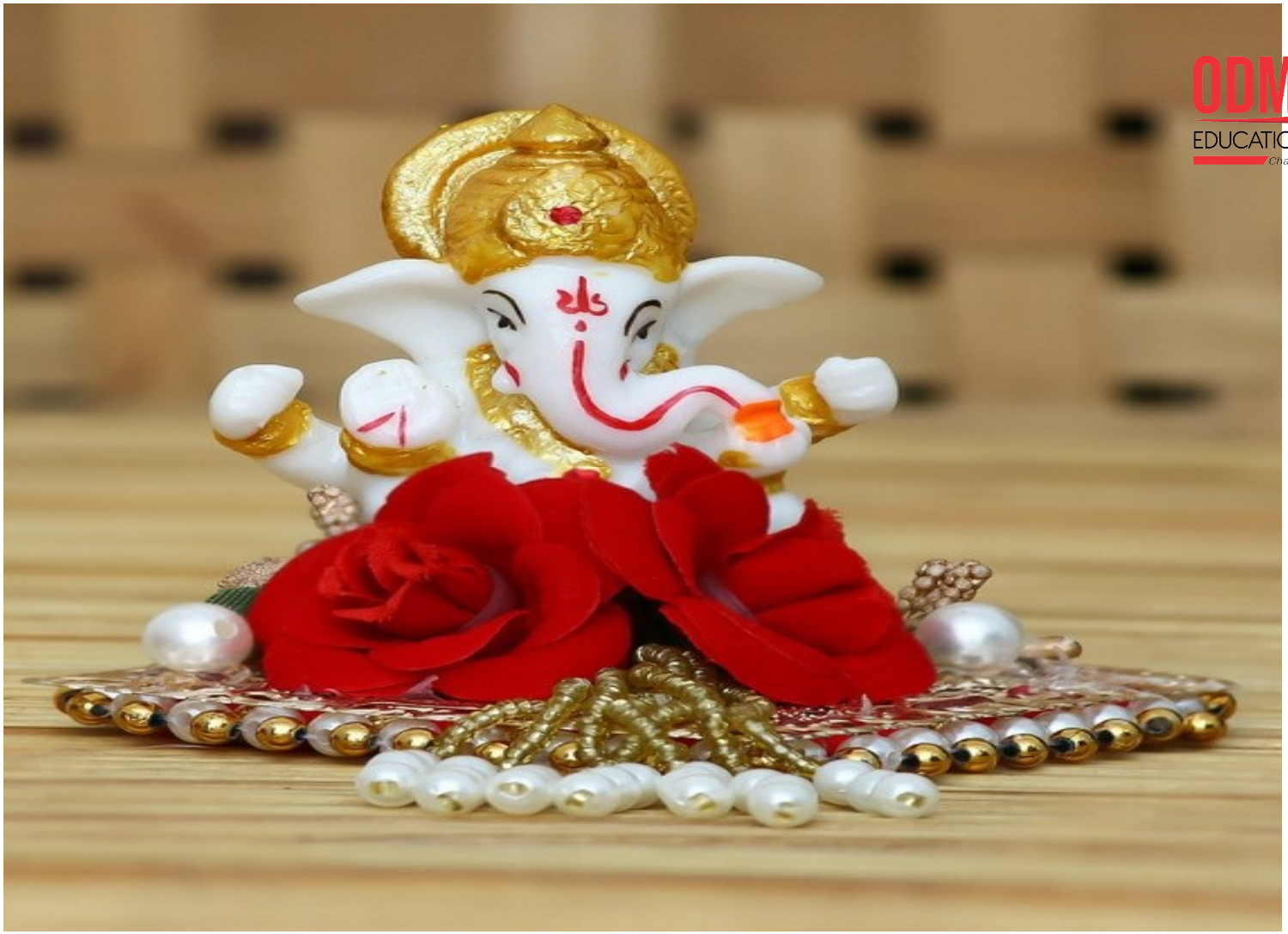

ODM EDUCATIONAL GROUP

Changing your Tomorrow

ODM EDUCATIONAL GROUP
Changing your Tomorrow

CLASS : 2
SESSION NO : 13
SUBJECT : MATHEMATICS
TOPIC: CH-1,2 AND 3
SUB TOPIC:REVISION TEST-1 .

Website: www.odmegroup.org
Email: info@odmps.org
Toll Free: 1800 120 2316
Sishu Vihar, Infocity Road, Patia, Bhubaneswar- 751024

ODM EDUCATIONAL GROUP
Changing your Tomorrow

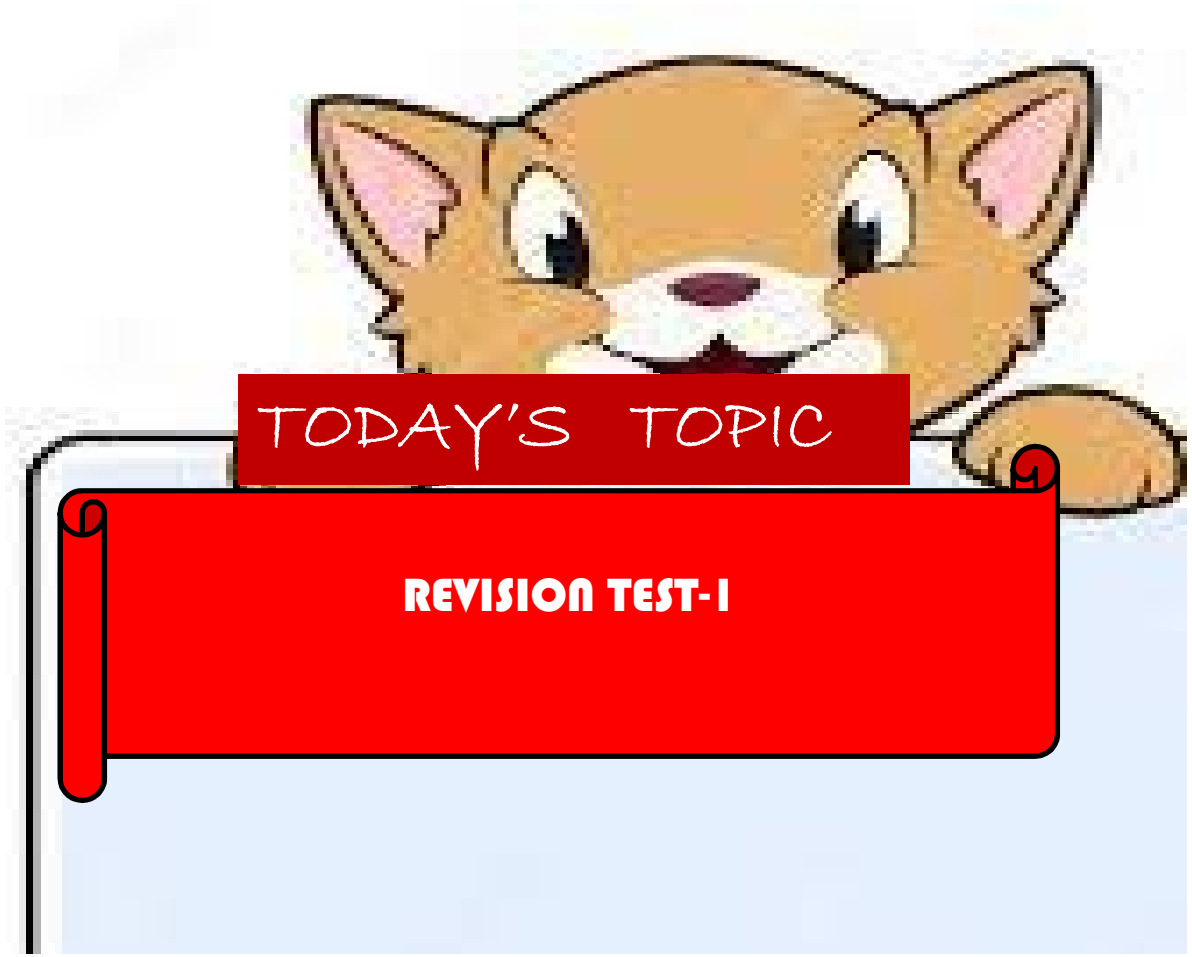

REVISION TEST 1

ODM EDUCATIONAL GROUP
Changing your Tomorrow

Q1.

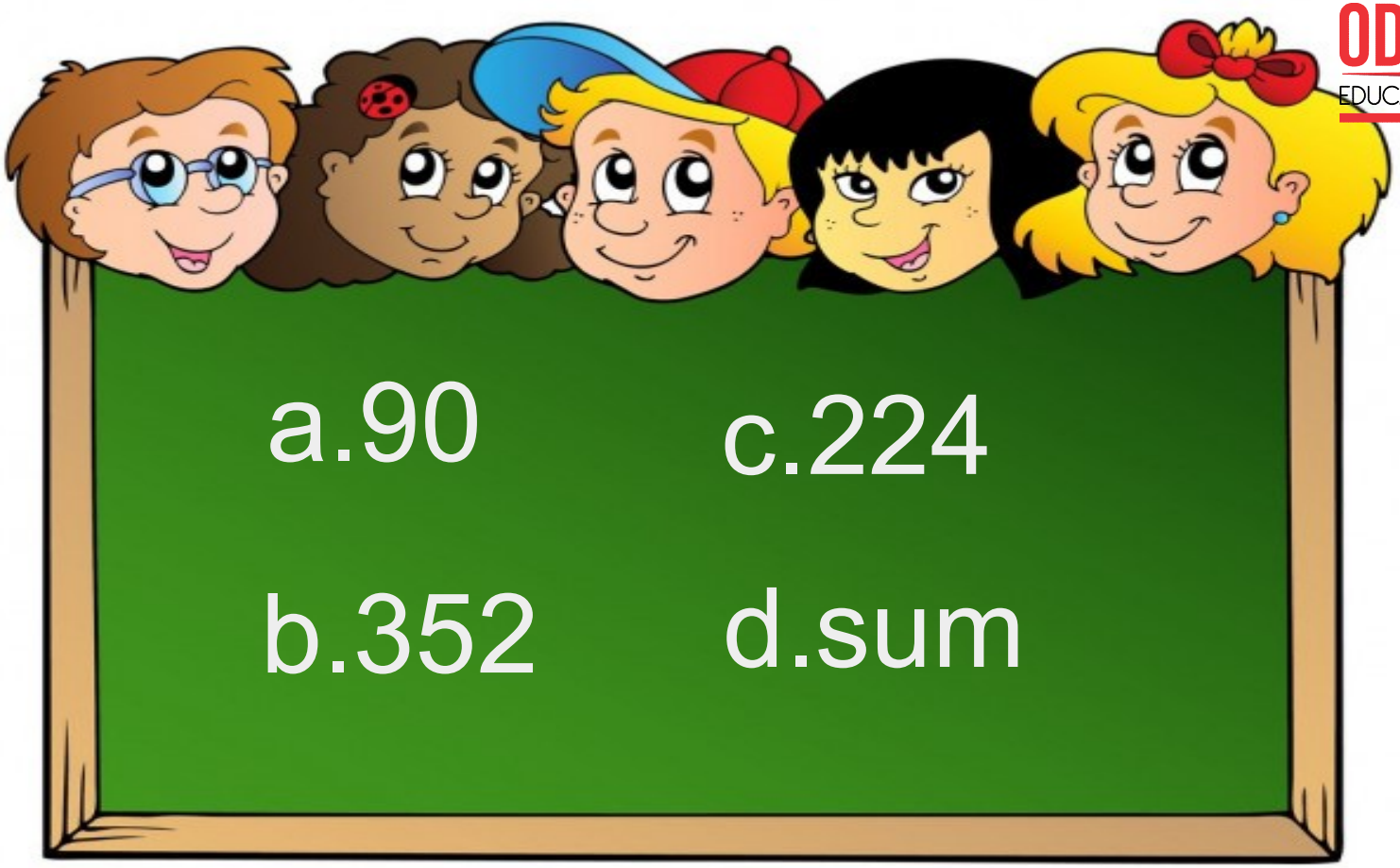

Choose the correct answer and fill in the blanks.

4×1=4

a.The place value of 9 in 398 is_____.(9/90)

b.3 hundreds +5 tens +2 ones =_____.(352/253)

c.225 comes after _____.(223/224)

d.The answer of addition is called _____.(difference/sum)

a.90 c.224

b.352 d.sum

Q2.

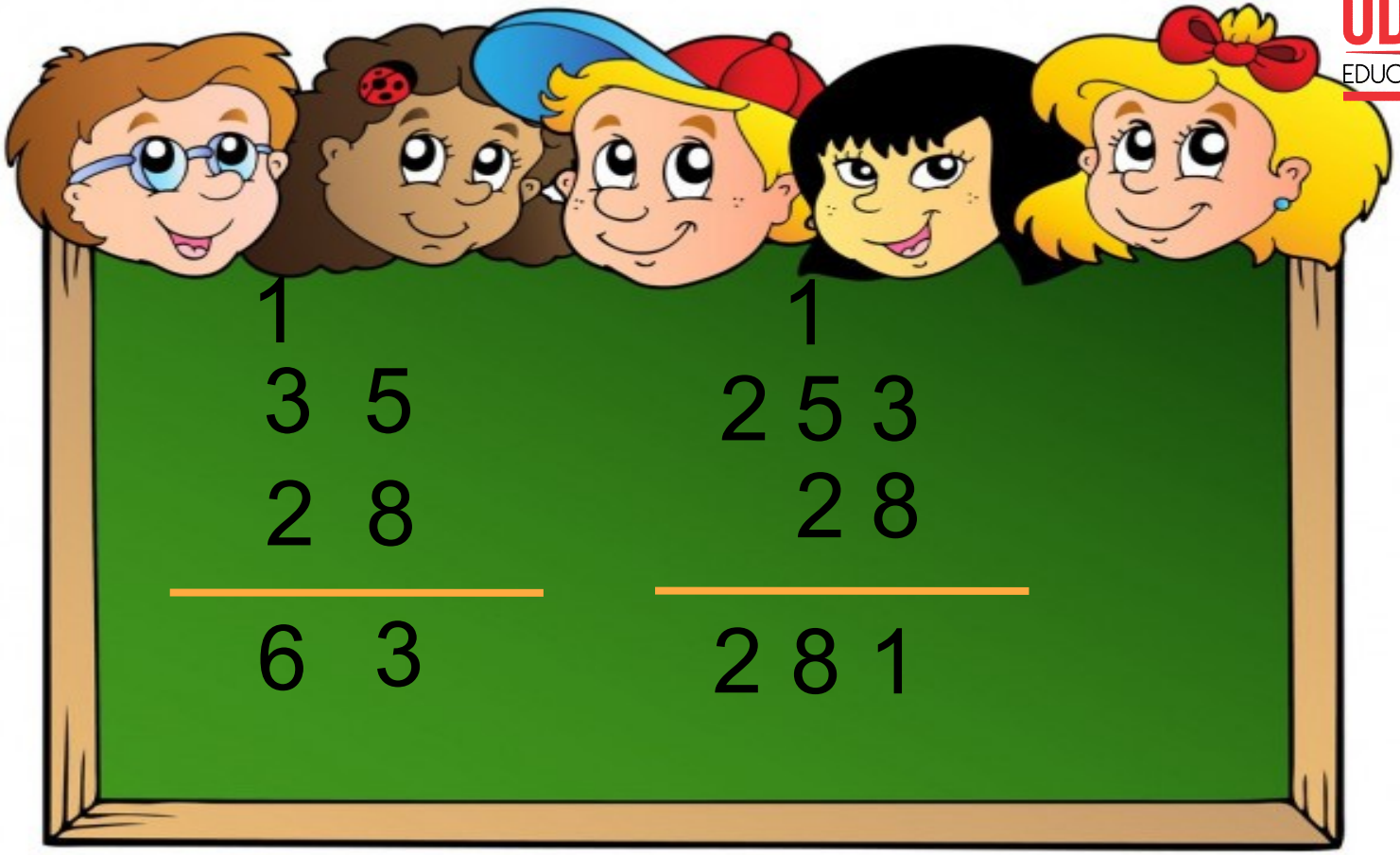

Solve.

2×2=4

ODM EDUCATIONAL GROUP
Changing your Tomorrow

	3	5
+	2	8

	2	5	3
+		2	8

ODM
EDUCATIONAL GROUP
Changing your Tomorrow

Q3.Do as directed.

3×1=3

a.Write in descending order.

415, 550, 260, 330

b.Put the correct >,< or =

825_____ 624

c.

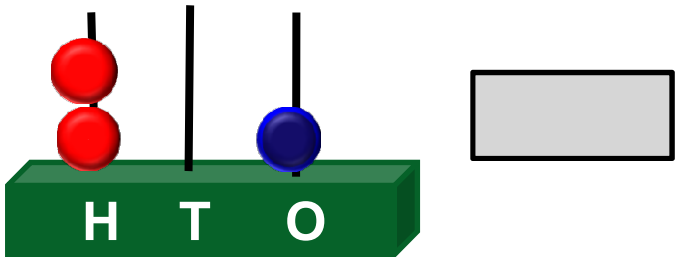

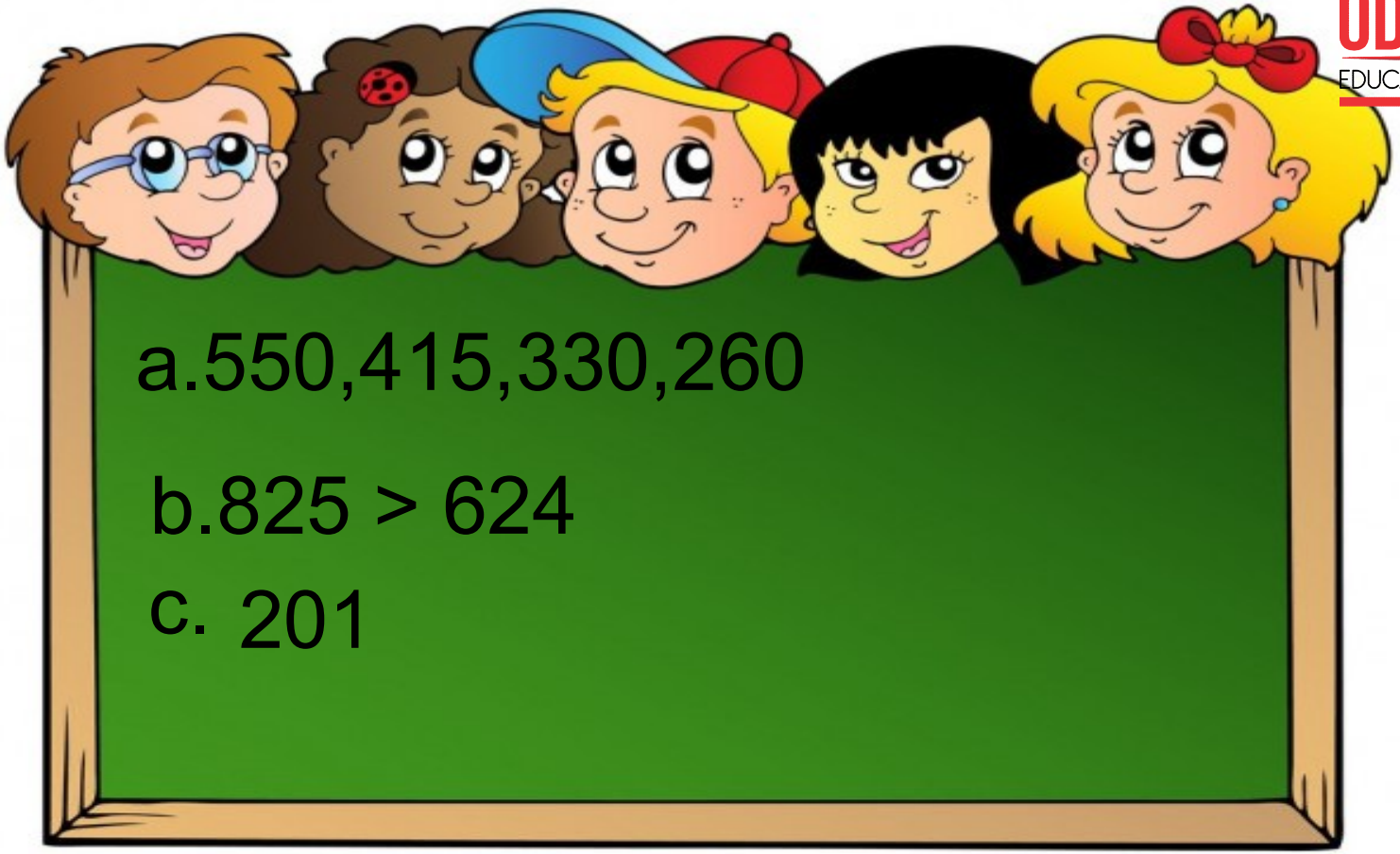

Write the number shown on the abacus.

a.550,415,330,260

b.825 > 624

c. 201

4.

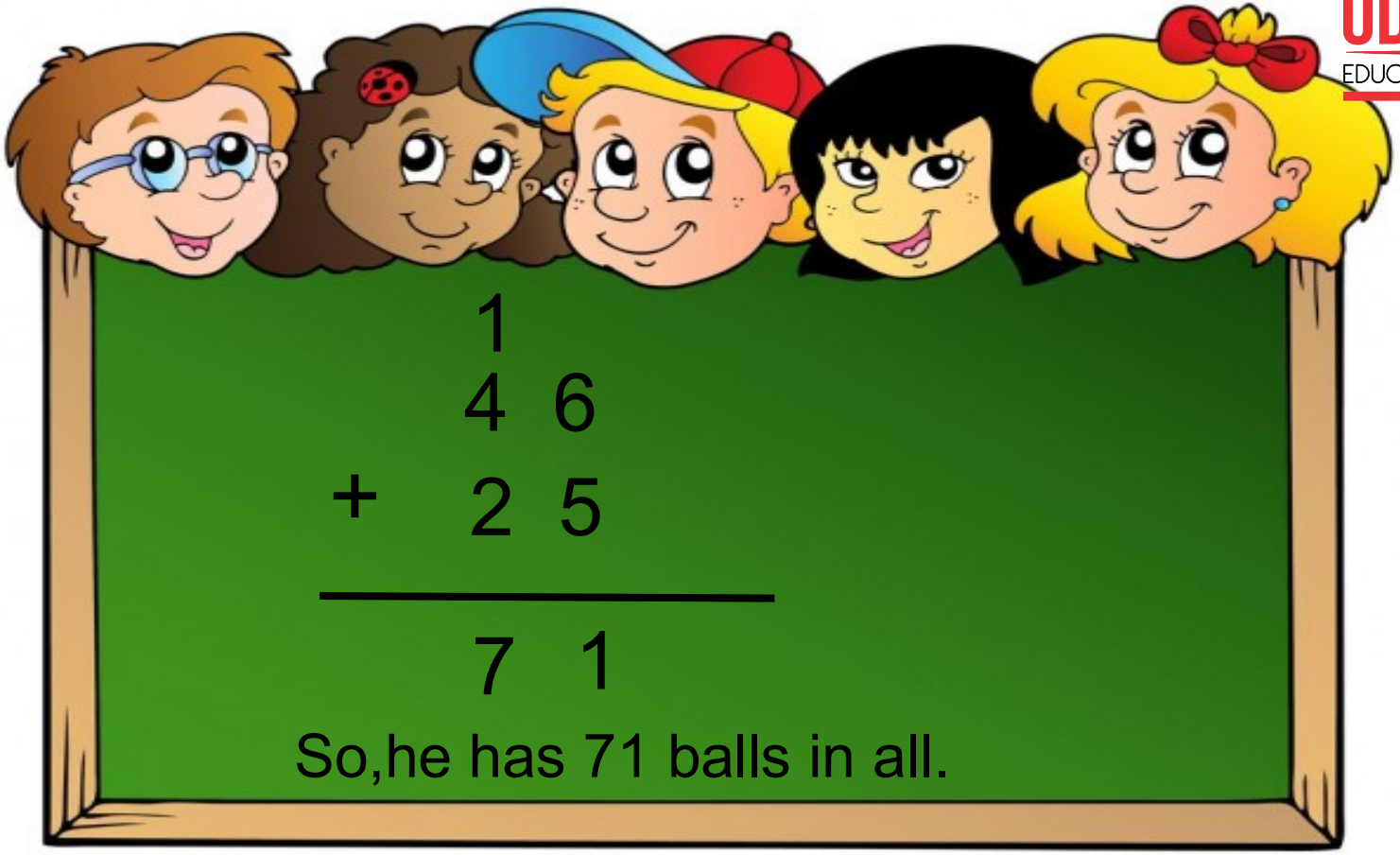

A shop keeper has 46 footballs and 25 cricket balls.How many balls does he have in all?

4

Number of footballs= _____

+

Number of cricket balls= _____

Total balls= _____

So,he has _____ **balls in all.**

$$\begin{array}{r} 1 \\ 46 \\ +\ 25 \\ \hline 71 \end{array}$$

So,he has 71 balls in all.

ODM EDUCATIONAL GROUP
Changing your Tomorrow

SUB	HOME ASSIGNMENT
Mathematics	Revise for half yearly exam.

ODM EDUCATIONAL GROUP
Changing your Tomorrow

THANKING YOU

ODM EDUCATIONAL GROUP