ODM EDUCATIONAL GROUP
Changing your Tomorrow

SESSION	**: 5**
CLASS	**: IV**
SUBJECT	**: MATHEMATICS**
CHAPTER NUMBER	**: 2**
CHAPTER NAME	**: NUMBERS**
SUBTOPIC	**: BIGGER NUMBER ON ABACUS, EXERCISE-2(A)Q.NO. 3 & 4**

Website: www.odmegroup.org
Email: info@odmps.org
Toll Free: 1800 120 2316
Sishu Vihar, Infocity Road, Patia, Bhubaneswar- 751024

LEARNING OBJECTIVE

- Enable the students to understand how to arrange the bigger numbers on abacus.

Example - 1

Write the period and place of 4 in the following numbers according to the Indian Number System.

26,478

Solution

Thousands		Ones		
TTh	Th	H	T	O
2	6,	4	7	8

Clearly, place of the digit **4** is **hundred** and the period of the digit **4** is **ones**.

Example - 2

Separate the periods of the following numbers by putting commas according to the Indian Number System.

472586

Solution

Lakhs	Thousands		Ones		
L	TTh	Th	H	T	O
4	7	2	5	8	6

Ans. 4,72,586

Example - 3

Separate the periods of the following numbers by putting commas according to the International Number System.

5621586

Solution

Millions	Thousands			Ones		
M	HTh	TTh	Th	H	T	O
5	6	2	1	5	8	6

Ans. 5,621,586

Example - 4

Write the following numbers in Figures.

Four lakh twenty seven thousand six hundred twenty four

Solution

Lakhs	Thousands		Ones		
L	TTh	Th	H	T	O
4	2	7	6	2	4

Ans. 4,27,624

Bigger Number On Abacus

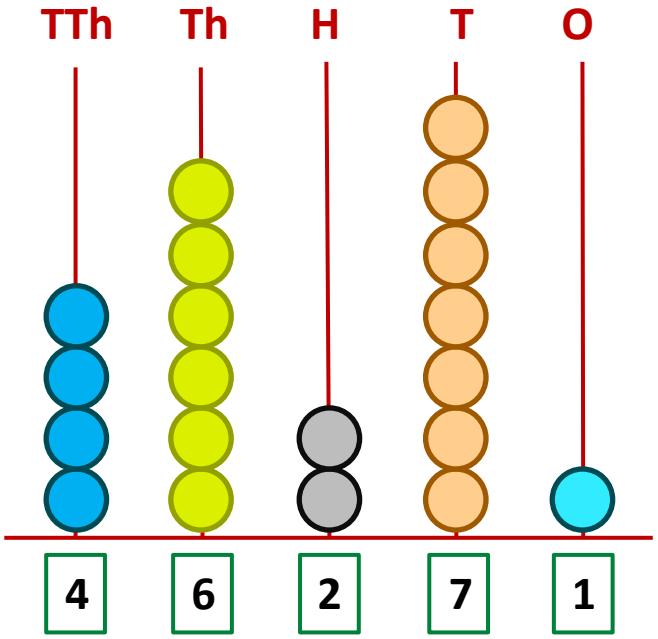

4 6 2 7 1

It is a 5-digit number

Bigger Number On Abacus

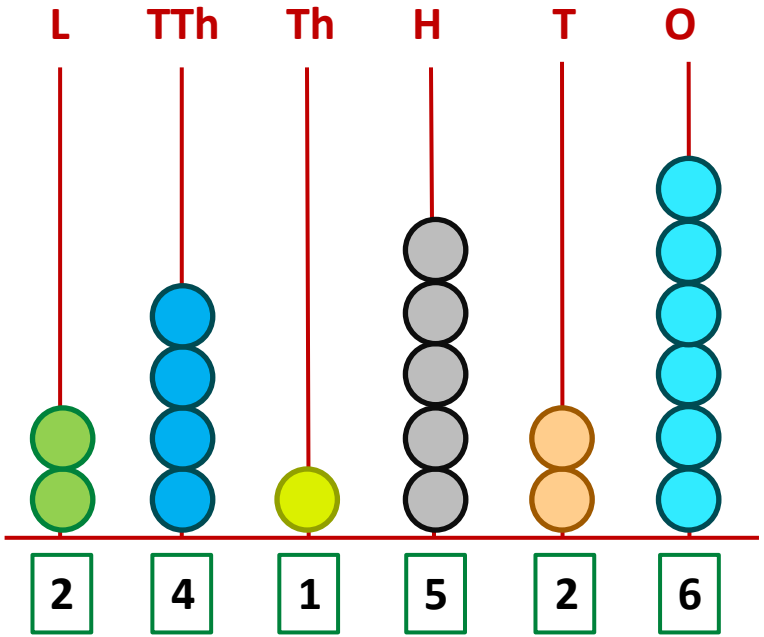

2 4 1 5 2 6

It is a 6-digit number

Bigger Number On Abacus

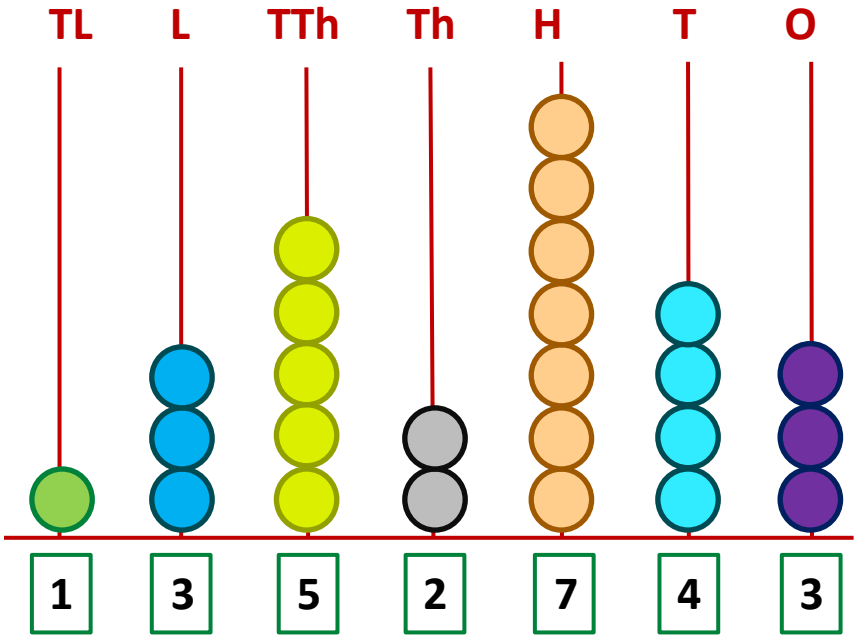

1 3 5 2 7 4 3

It is a 7-digit number

Bigger Number On Abacus

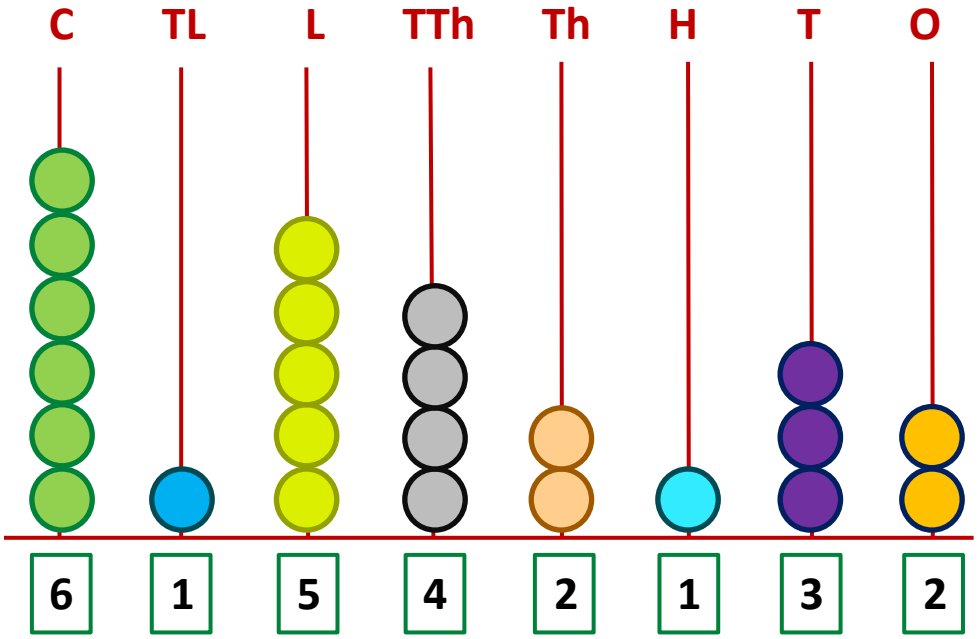

6 1 5 4 2 1 3 2

It is a 8-digit number

Exercise – 2(A)

3. Write the numbers shown on the abacus.

(a)

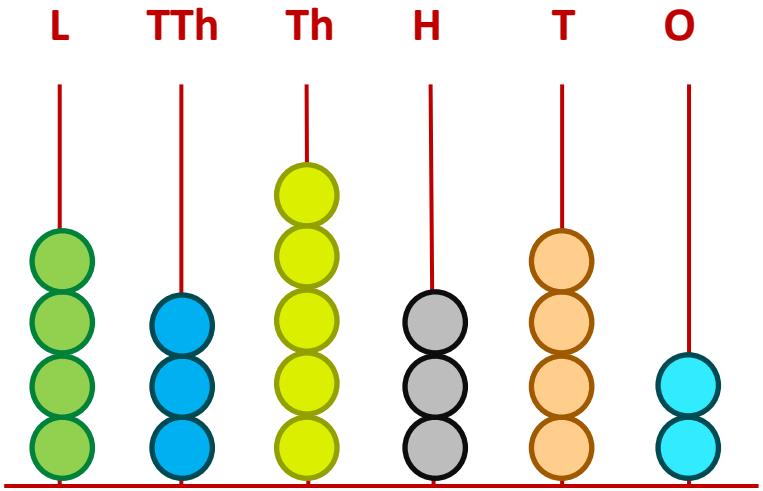

Answer - Numeral - 4,35,342

Number name - Four lakh thirty five thousand three hundred forty two.

Exercise – 2(A)

3. Write the numbers shown on the abacus.

(b)

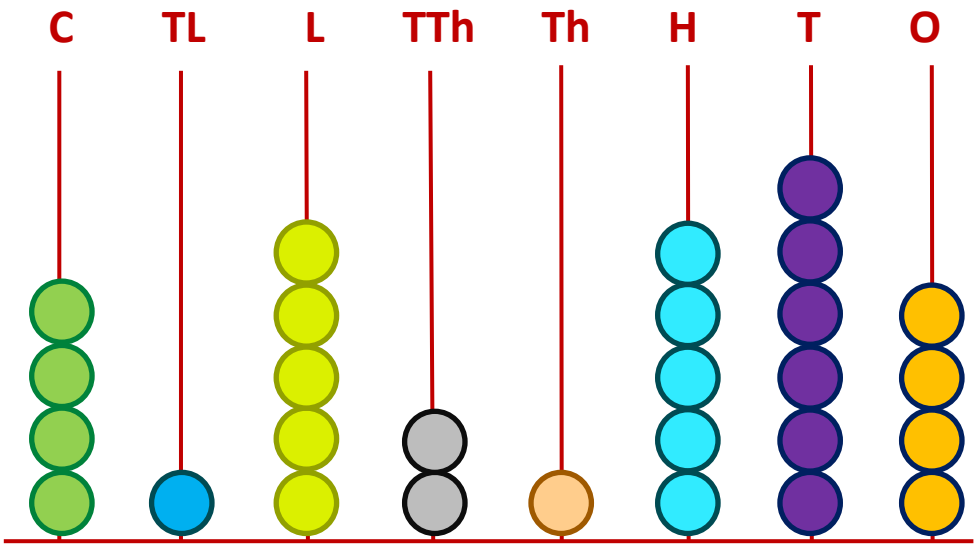

Answer - Numeral - 4,15,21,564

Number name - Four crore fifteen lakh twenty one thousand five hundred sixty four.

Exercise – 2(A)

3. Write the numbers shown on the abacus.

(c)

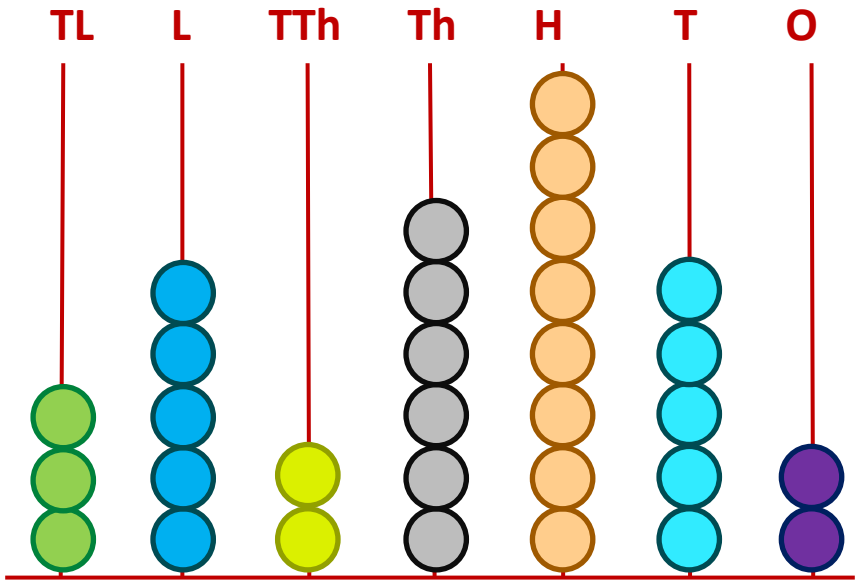

Answer - Numeral - 35,26,852

Number name - Thirty five lakh twenty six thousand eight hundred fifty two.

Exercise – 2(A)

3. Write the numbers shown on the abacus.

(d)

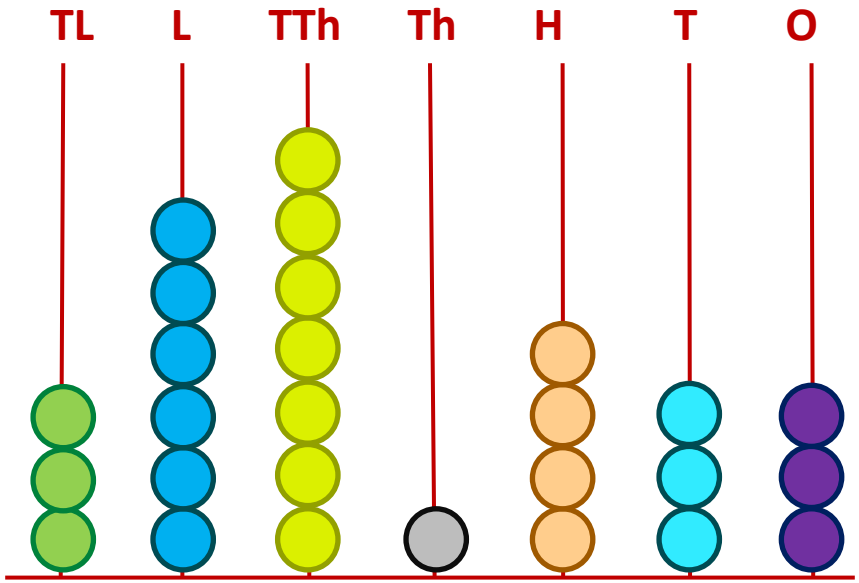

Answer - Numeral - 36,71,433

Number name - Thirty six lakh seventy one thousand four hundred thirty three.

Exercise – 2(A)

4. Represent the following numbers on the abacus.

(a)

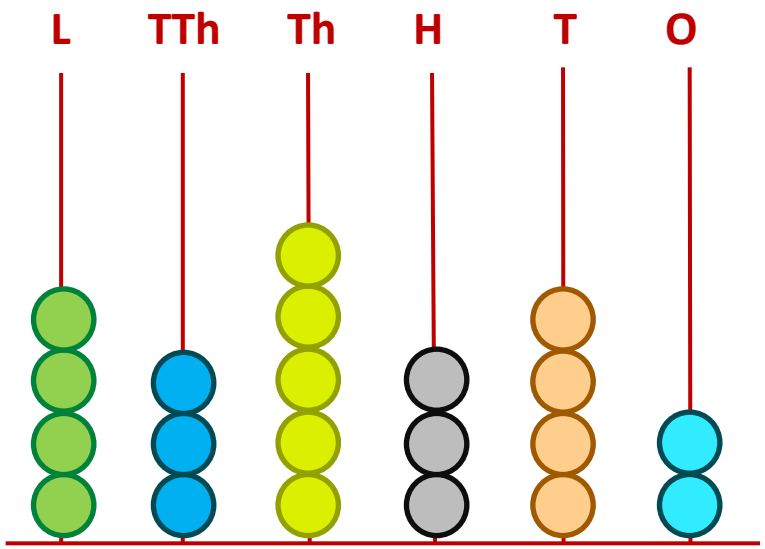

4,35,342

Answer -

Exercise – 2(A)

4. Represent the following numbers on the abacus.

(b)

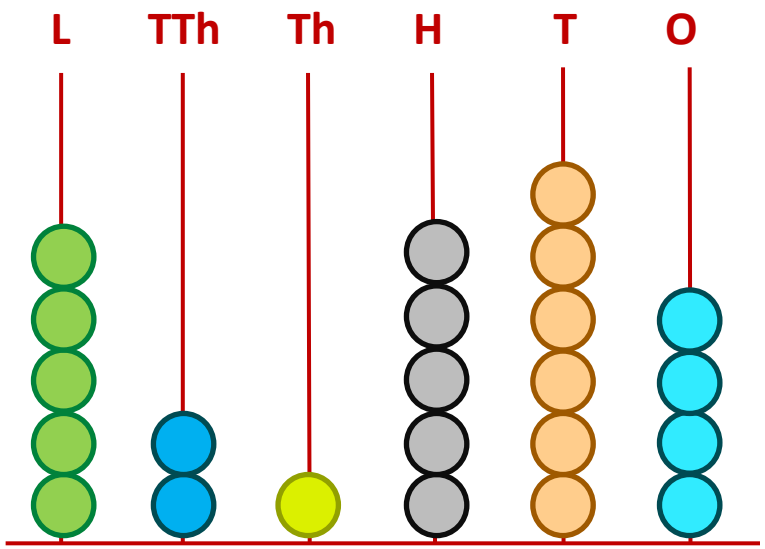

5,21,564

Answer -

Exercise – 2(A)

4. Represent the following numbers on the abacus.

(c)

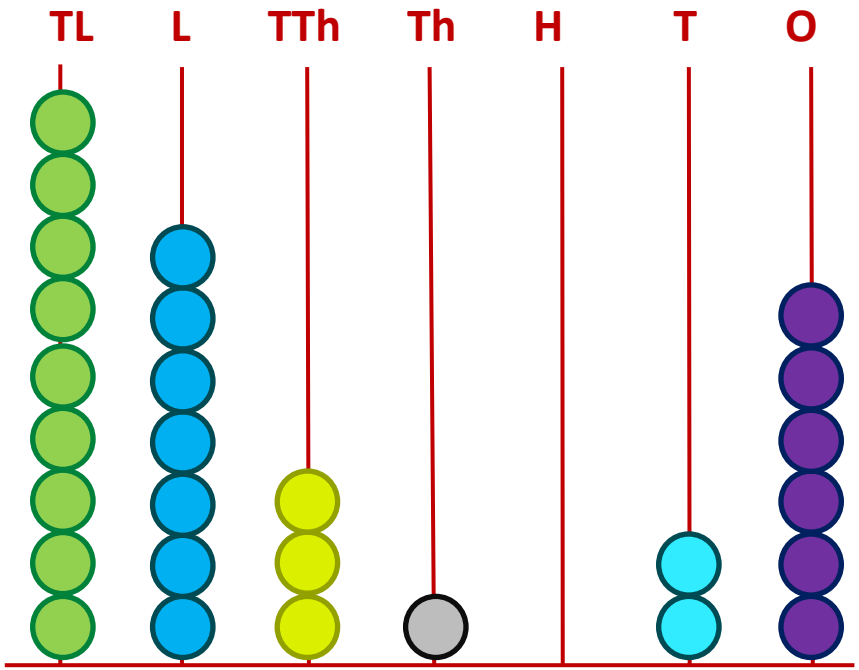

97,31,026

Answer -

Exercise – 2(A)

4. Represent the following numbers on the abacus.

(d)

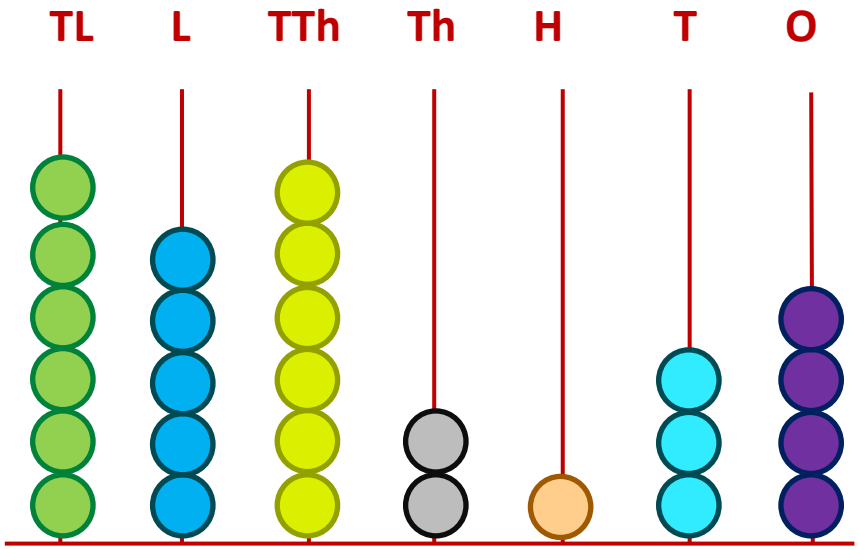

65,62,134

Answer -

HOME ASSIGNMENT:

- **Complete Exercise – 2(A) Question No – 3 and 4 in your note book.**

LEARNING OUTCOME:

Students are able to arrange and represent bigger numbers on abacus.

THANKING YOU

ODM EDUCATIONAL GROUP