SESSION :9
CLASS : I
SUBJECT : MATHEMATICS
CHAPTER NUMBER: 13
CHAPTER NAME : DATA HANDLING
SUBTOPIC : BOOK PAGE 119

Website: www.odmegroup.org
Email: info@odmps.org
Toll Free: 1800 120 2316
Sishu Vihar, Infocity Road, Patia, Bhubaneswar- 751024

Watch the video

https://youtu.be/MlOTp-yu0b0

What is Data handling?

- Data means collection of any information.
- Data handling means to sort the collected information in an organized way.

OBSERVE THE PICTURE AND ANSWER THE FOLLOWING

ODM EDUCATIONAL GROUP
Changing your Tomorrow

EXAMPLE -1

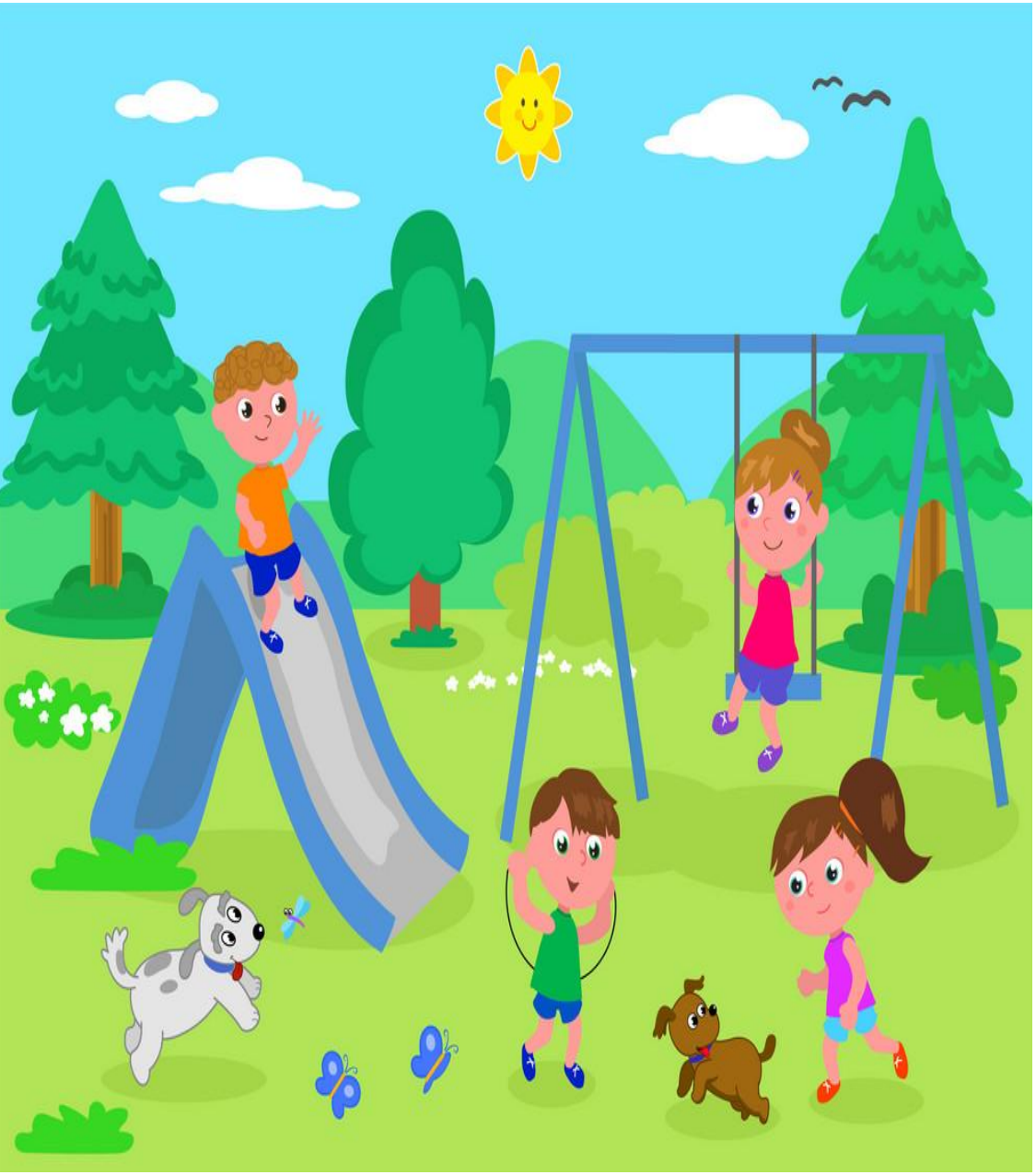

Q1.How many kids are Playing?

Ans: 4 kids

Q2.How many are girls?

Ans: 2 girls.

Q3.How many animals you can see?

Ans: 2 animals.

Q4. Number of birds are More than the dogs.

True / False

Ans: False

Example 2 OBSERVE AND FILL THE GIVEN DATA

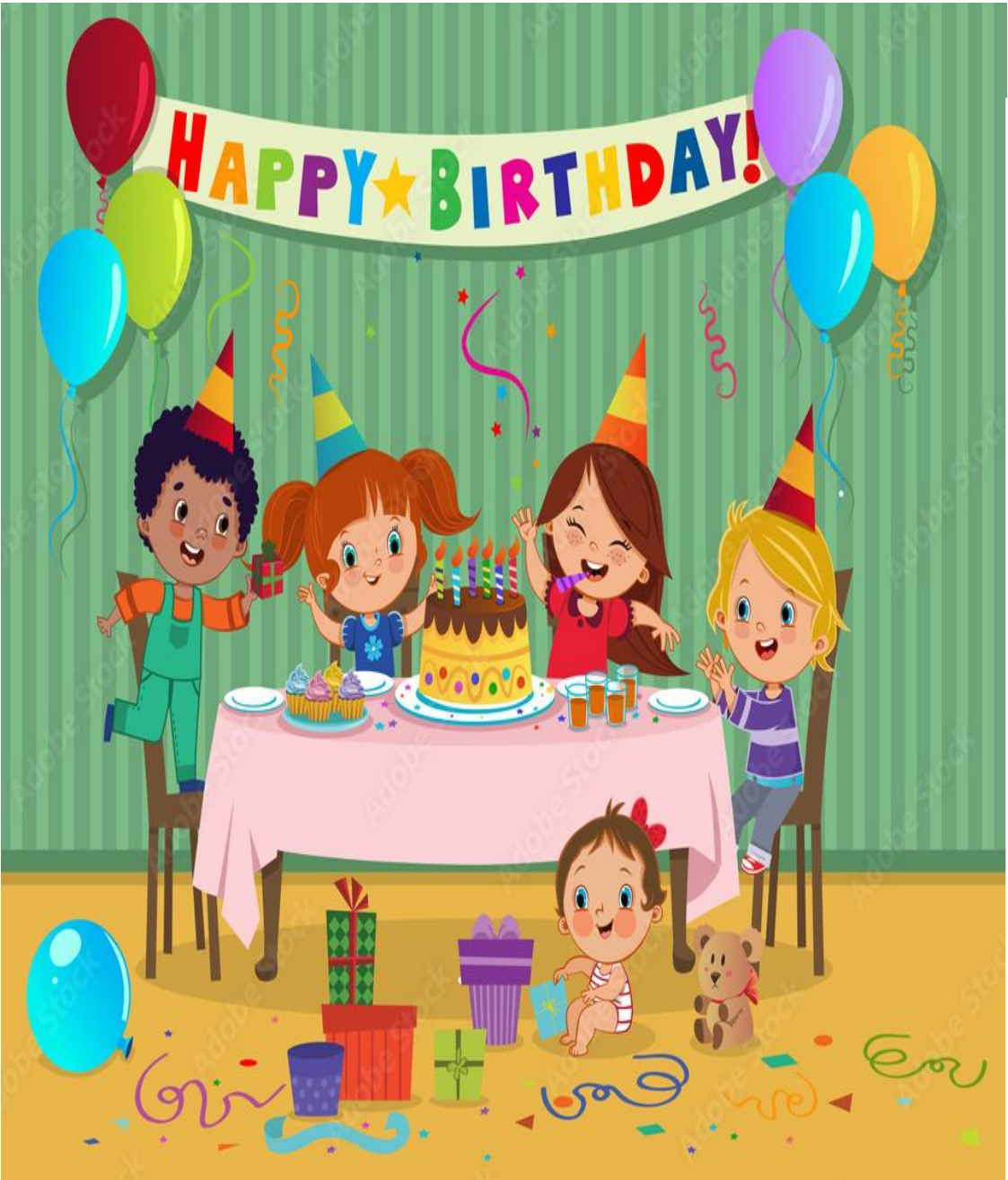

Items	Number
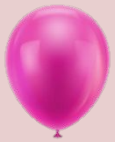	7
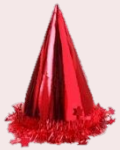	4
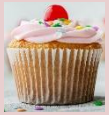	4
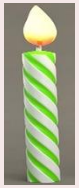	6

ACTIVITY- 1

Complete the Data

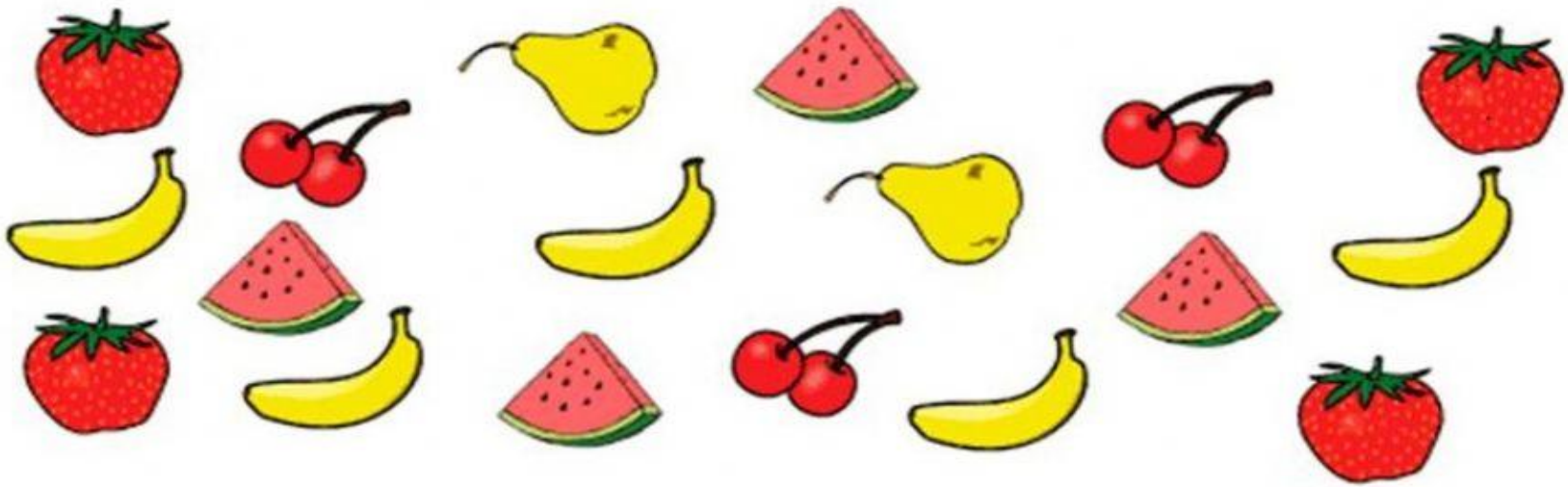

1) Complete the data table

4	6	5	2	4
strawberry	cherries	banana	pear	watermelon

Q1. Which fruit is most in number? **Ans: Cherries**

Q2. Which fruit is least in number? **Ans: Pear**

ACTIVITY- 2

Name: Gandpa's Veggies

PICTURE GRAPH

Study the picture graph. Use the information from the graph to answer the questions below.

Vegetables in Grandpa's Box

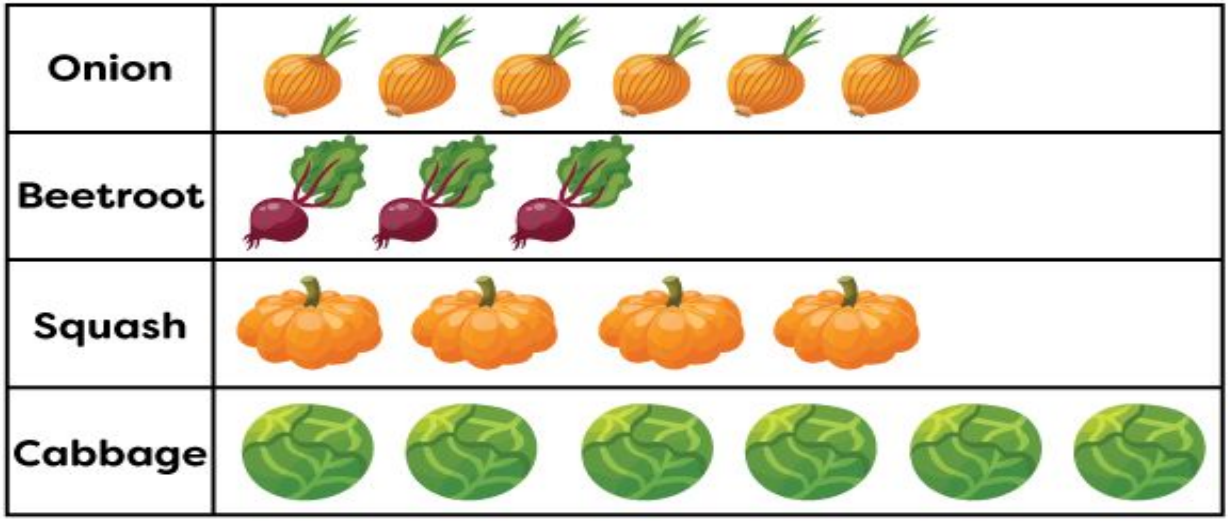

1. How many of each?

6 Onion

4 Squash

3 Beetroot

6 Cabbage

2. Are there more cabbages or onions?

Same

3. Which vegetable counts to 3?

Beetroot

4. What is the total number of vegetables in the box?

6+3+4+6=19

ACTIVITY- 2
GRAPH

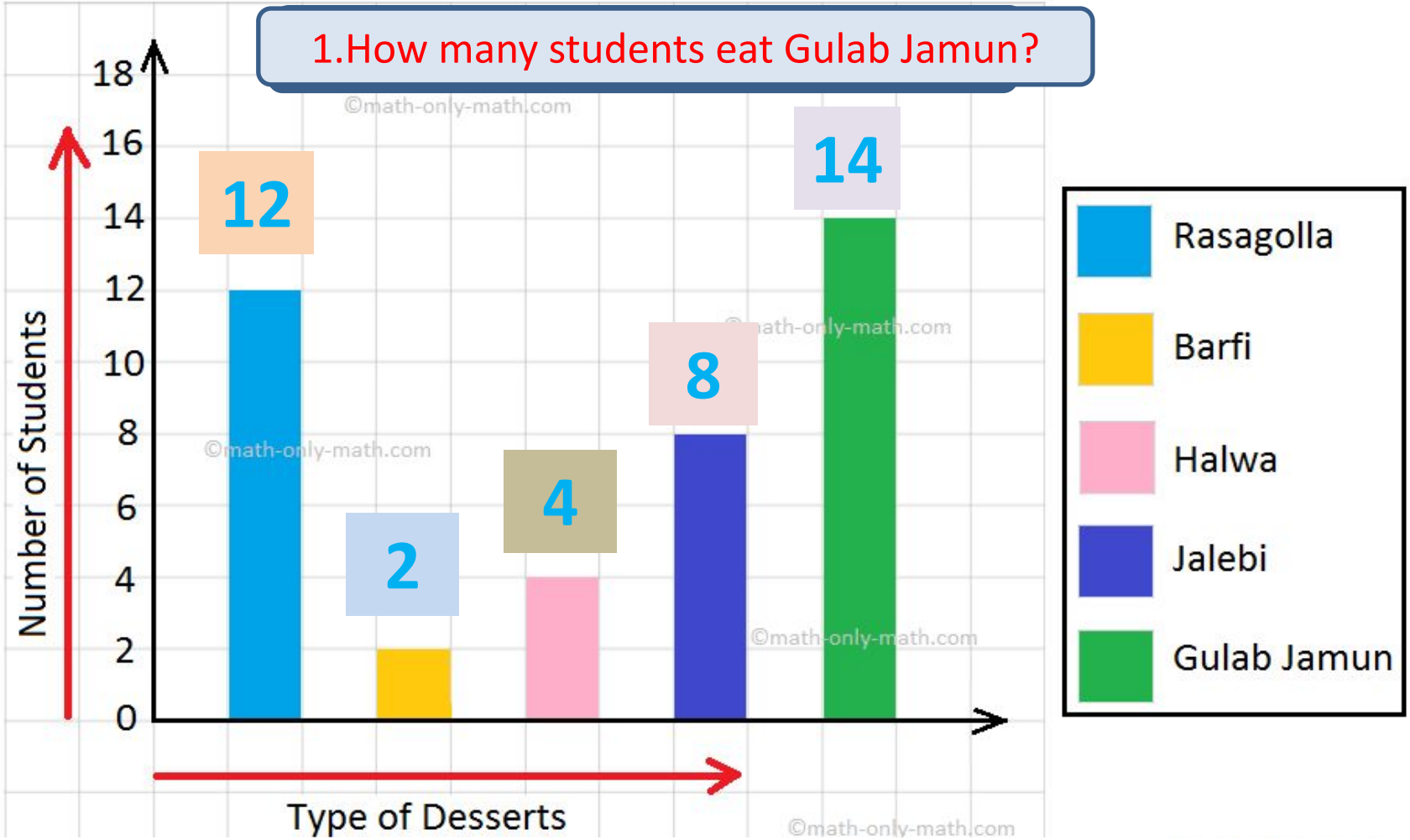

Give the correct information by observing the graph

Which Dessert , students eat the most? Gulab Jamun

C.W

Date

TODAY'S CLASS WORK (IN BOOK)

ODM EDUCATIONAL GROUP
Changing your Tomorrow

Exercise

1.

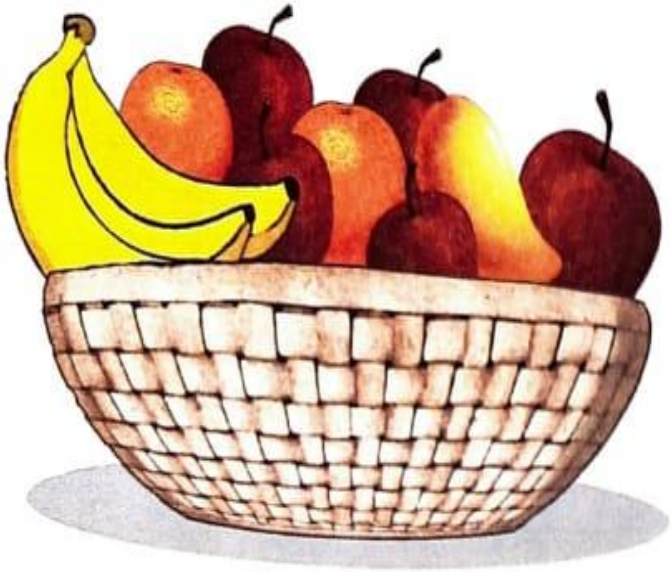

See the picture carefully and fill the circles.

(a) There are 5 apples.

(b) There are 2 oranges.

(c) There are 3 bananas.

(d) There is 1 mango.

TODAY'S CLASS WORK (IN BOOK)

ODM EDUCATIONAL GROUP
Changing your Tomorrow

2.

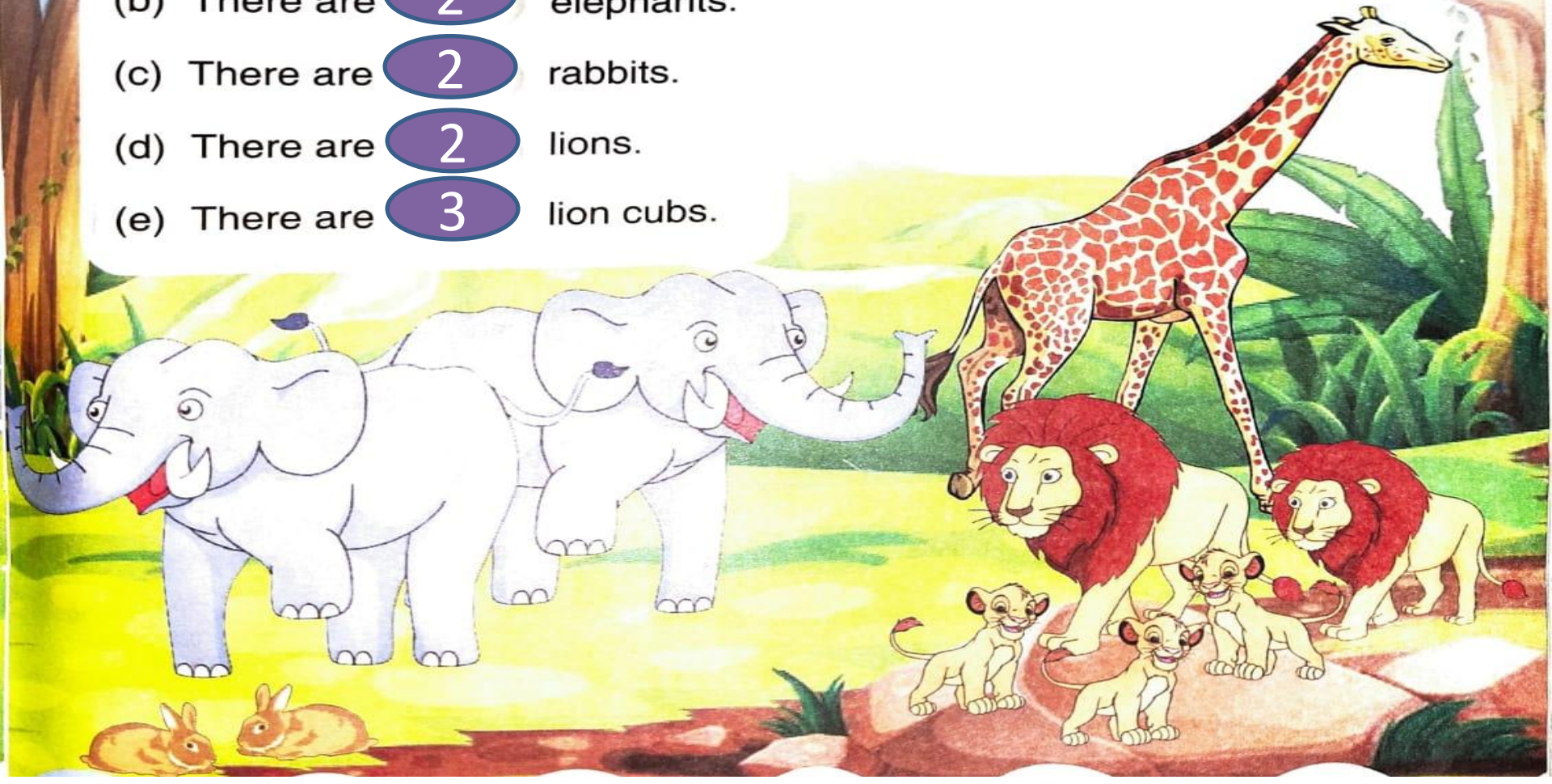

The following picture shows different kinds of animals. Write the number of each kind of animal in the circles.

(a) There is 1 giraffe.

(b) There are 2 elephants.

(c) There are 2 rabbits.

(d) There are 2 lions.

(e) There are 3 lion cubs.

SUB	HOME ASSIGNMENT
Mathematics	

LEARNING OUTCOME :

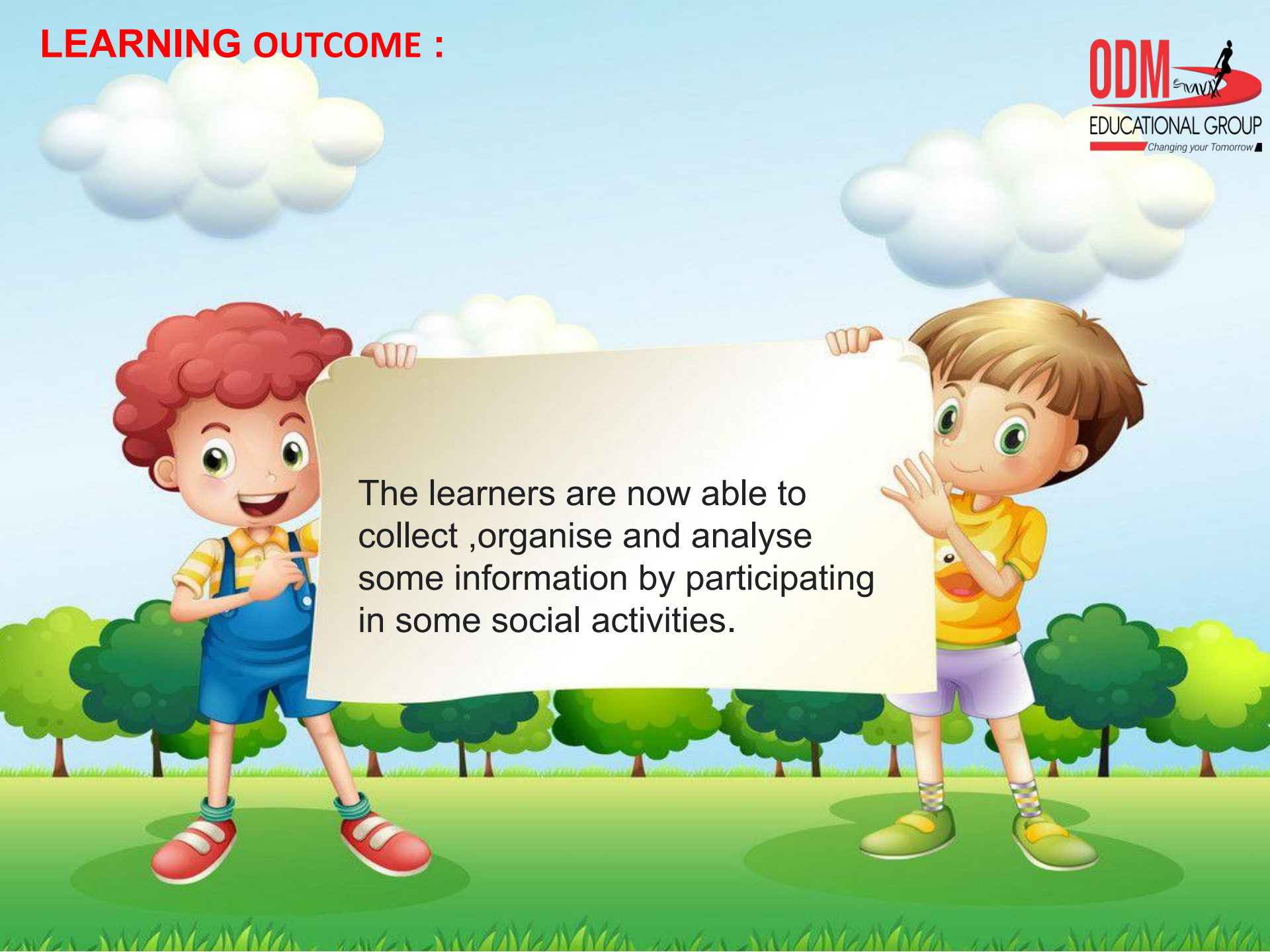

The learners are now able to collect ,organise and analyse some information by participating in some social activities.

ODM EDUCATIONAL GROUP
Changing your Tomorrow

THANKING YOU

ODM EDUCATIONAL GROUP