ODM PUBLIC SCHOOL

CLASS –NURSERY

SUB-MATHS

ASSESSMENT

1.

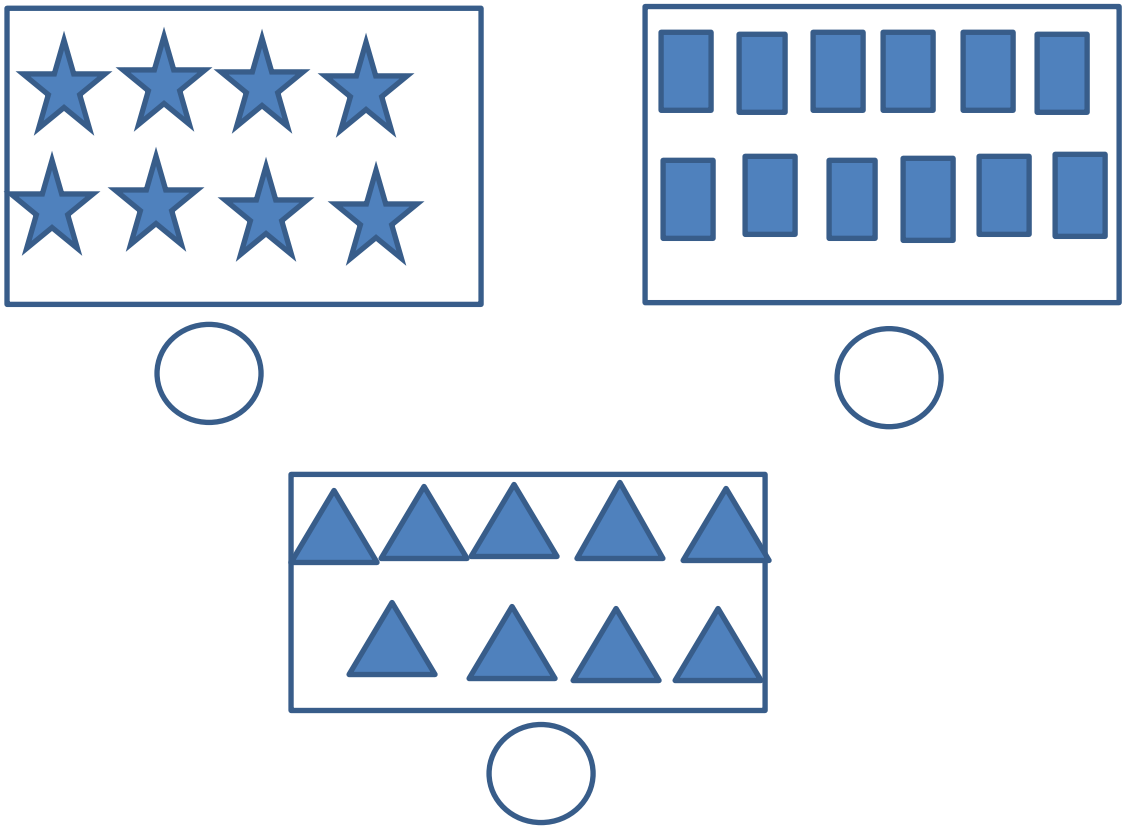

Count and write the correct number in a circle.

2.

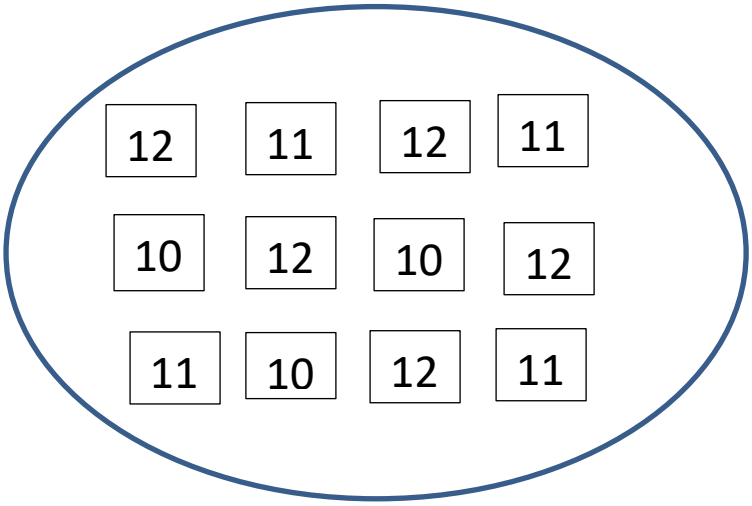

Identify and color number 12