ODM EDUCATIONAL GROUP
Changing your Tomorrow

LIGHT REFLECTION AND REFRACTION

CHAPTER NO.10

SUB: PHYSICS

LIGHT REFLECTION AND REFRACTION

Website: www.odmegroup.org
Email: info@odmps.org
Toll Free: 1800 120 2316
Sishu Vihar, Infocity Road, Patia, Bhubaneswar- 751024

POINTS TO BE COVERED

- Problems based on Mirror formula and magnification.

ODM EDUCATIONAL GROUP
Changing your Tomorrow

LEARNING OUTCOMES

- Students will be able to
- Solve numerical problems based on mirror formula and magnification.
- Predict the different positions of images for different positions of object.

ODM EDUCATIONAL GROUP
Changing your Tomorrow

RECALLING OF PREVIOUS KNOWLEDGE

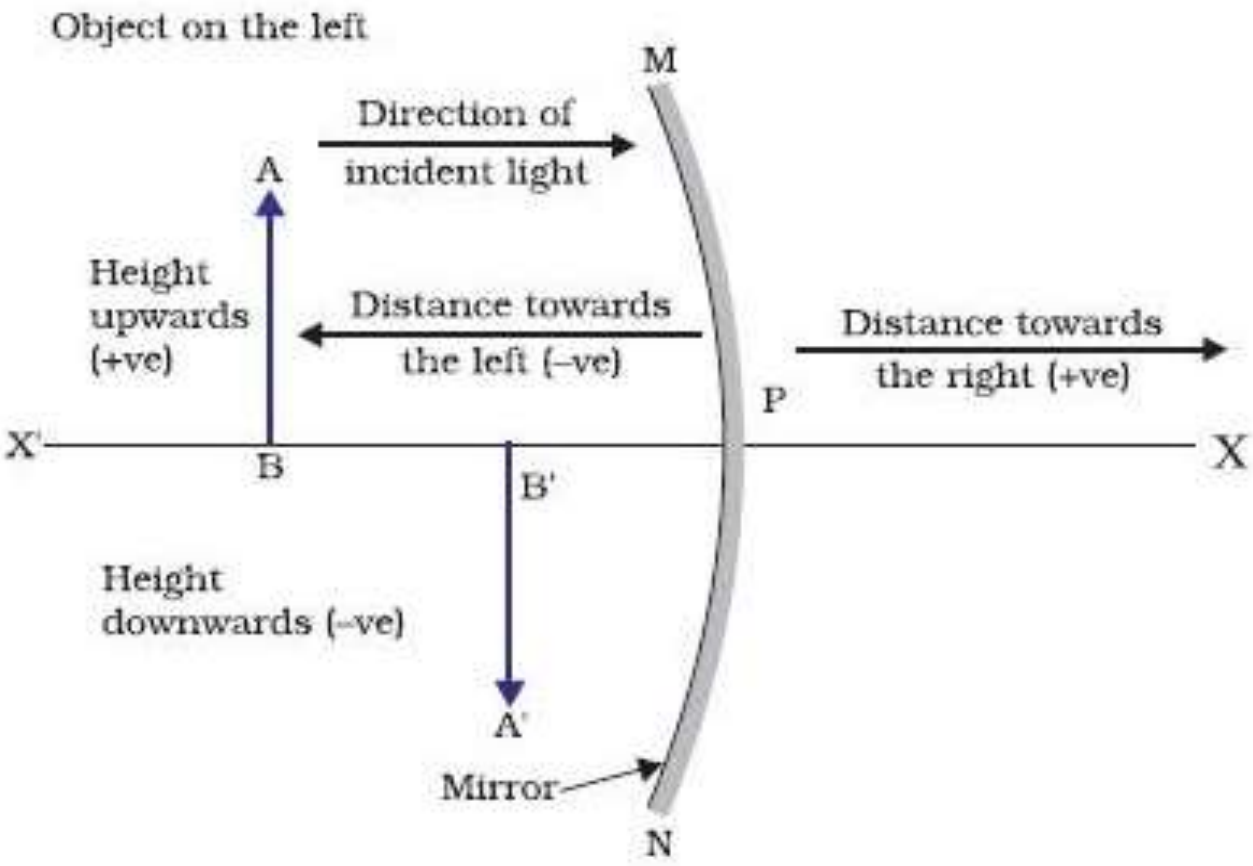

ODM
EDUCATIONAL GROUP
Changing your Tomorrow

$$Magnification(m) = \frac{Height\ of\ image\ (h')}{Height\ of\ object\ (h)}$$

$$Or, \qquad m = \frac{h'}{h}$$

ODM EDUCATIONAL GROUP
Changing your Tomorrow

LETS SOLVE

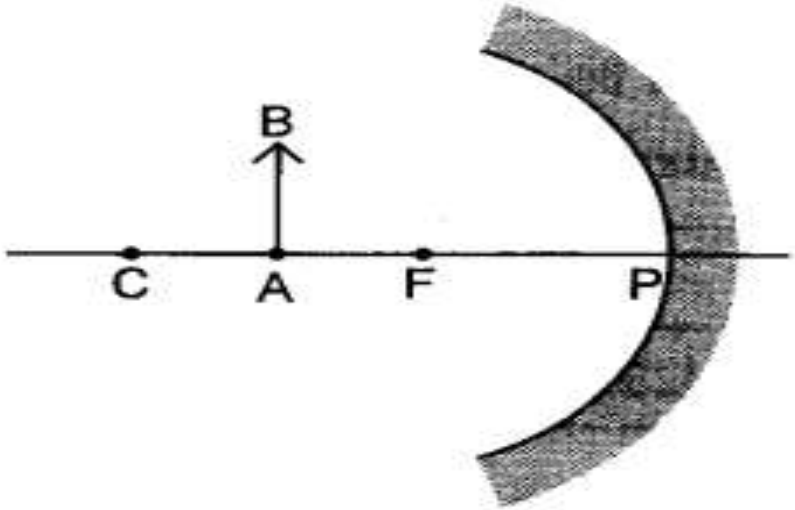

- **Draw the following diagram in your answer book and show the formation of image of the object AB with the help of suitable rays.**

ODM EDUCATIONAL GROUP
Changing your Tomorrow

- **An object 2 cm in size is placed 30 cm in front of a concave mirror of focal length 15 cm. At what distance from the mirror should a screen be placed in order to obtain a sharp image? What will be the nature and the size of the image formed? Draw a ray diagram to show the formation of the image in this case.**

ODM EDUCATIONAL GROUP
Changing your Tomorrow

It is desired to obtain an erect image of an object, using a concave mirror of focal length 20 cm.

(i) What should be the range of distance of the object from the mirror?

(ii) Will the image be bigger or smaller than the object?

(iii) Draw a ray diagram to show the image formation in this case.

ODM EDUCATIONAL GROUP
Changing your Tomorrow

HOME ASSIGNMENT

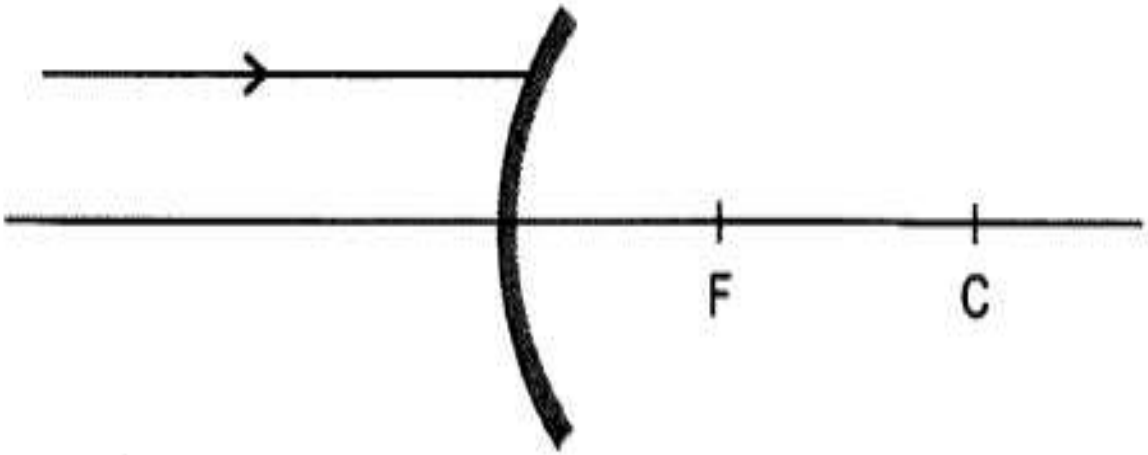

- **Redraw the diagram given below in your answer book and show the direction of the light ray after reflection from the mirror.**

ODM EDUCATIONAL GROUP
Changing your Tomorrow

HOME ASSIGNMENT

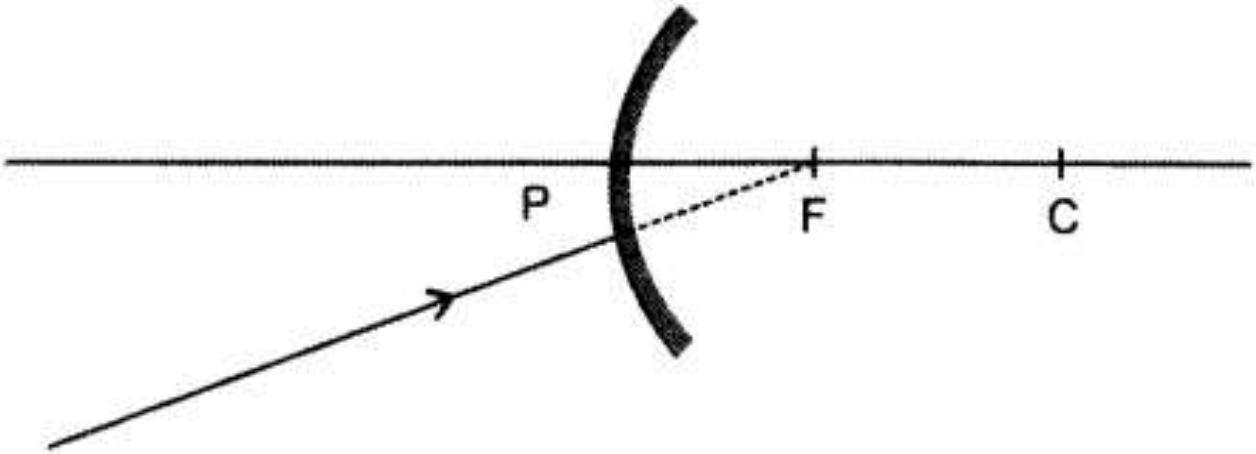

- **Redraw the diagram given below in your answer book and show the direction of the light ray after reflection from the mirror.**

THANKING YOU

ODM EDUCATIONAL GROUP

ODM EDUCATIONAL GROUP

Changing your Tomorrow