SESSION :1
CLASS : I
SUBJECT : MATHEMATICS
CHAPTER NUMBER: 9,10 AND 11
CHAPTER NAME : MULTIPLICATION,DIVISION AND MEASUREMENT
SUBTOPIC : REVISION TEST 1

Website: www.odmegroup.org
Email: info@odmps.org
Toll Free: 1800 120 2316
Sishu Vihar, Infocity Road, Patia, Bhubaneswar- 751024

ODM EDUCATIONAL GROUP
Changing your Tomorrow

LEARNING OBJECTIVE :

- Enable the learners to practice for Annual Assessment.

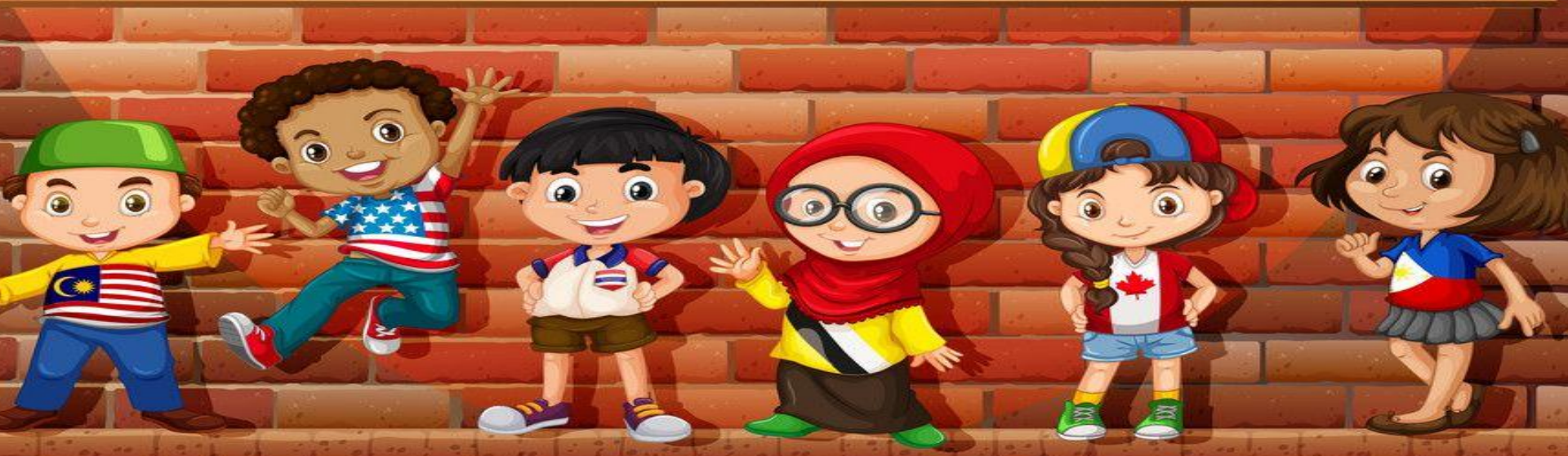

REVISION TEST - 1

Q1) Choose and write the correct answer. [1x5=5]

a) A blue whale is _____ than an elephant.

[heavier/lighter]

b) 5 groups of 4 is _____.

[35 / 20]

c) The last month of a year is _____.

[December/ February]

d) 45 divided by 9 gives ___ as answer.

[5 / 9]

e) Repeated subtraction is _____.

[division/multiplication]

Q2)Do as directed. [2x2=4]

ODM EDUCATIONAL GROUP
Changing your Tomorrow

a)

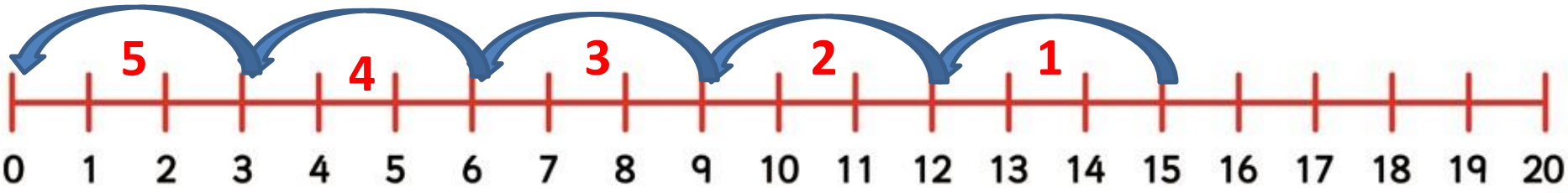

Complete the division using number line..

15 ÷ 3 = 5

b)

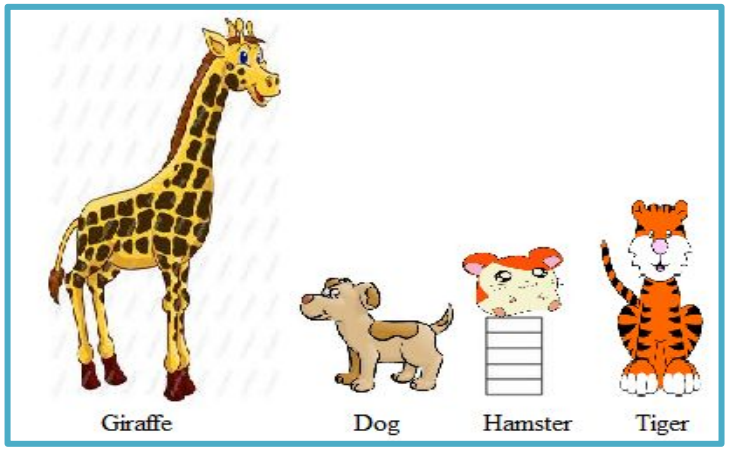

Observe the picture and answer the following:

i.Which animal is the shortest?

Ans: Hamster

ii.Which animal is the tallest?

Ans: Giraffe

Q2) Solve and write the answers [3x2=6]

a)

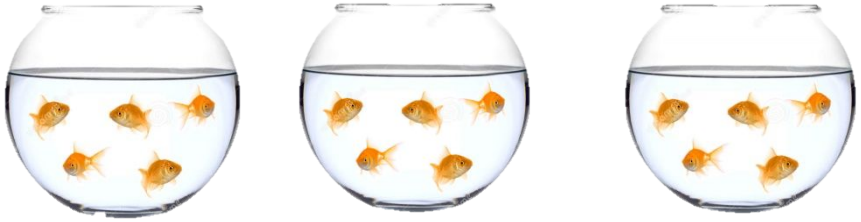

There are 3 fish bowls.
Each bowl has 5 fish.
How many fish are there in all?

5 + 5 + 5 = 15

3 x 5 = 15

There are 15 fish in all.

b)Draw the hands of the clocks to tell the given time.

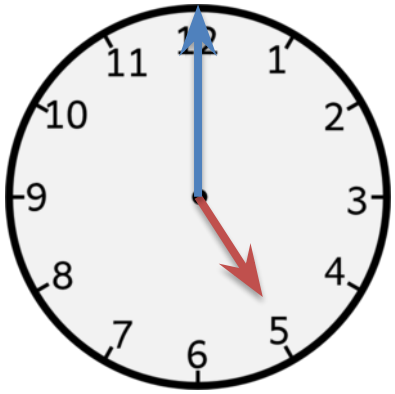

5 O'clock

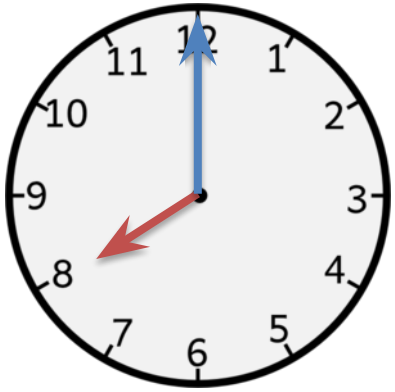

8 O'clock

VBQ:

We should / should not waste time

(Circle the correct answer.)

WORKSHEET ON TIME

https://www.liveworksheets.com/bs1648143ck

SUB	HOME ASSIGNMENT
Mathematics	Practice chapters 9, 10 and 11 for Annual Assessment

LEARNING OUTCOME :

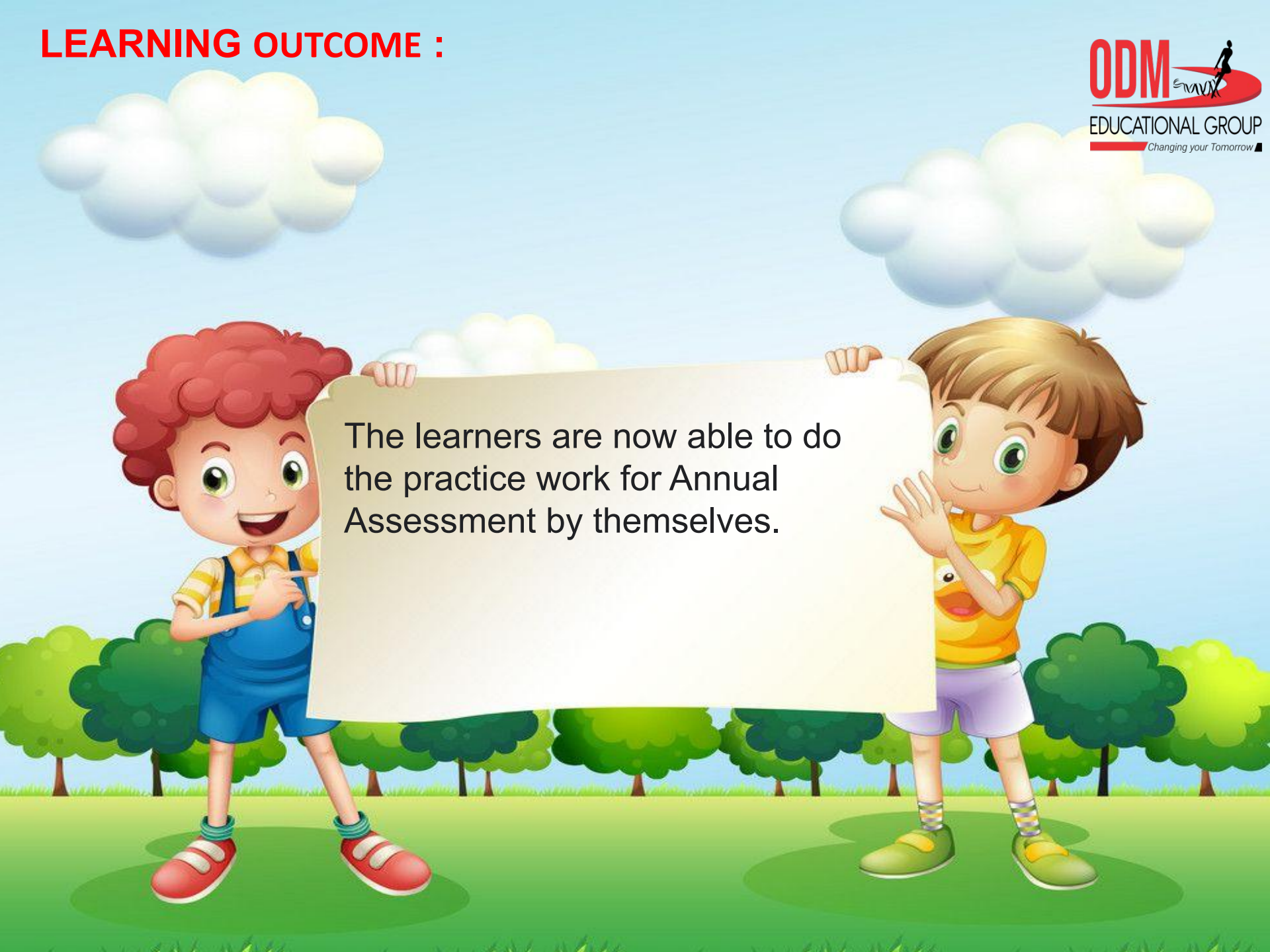

The learners are now able to do the practice work for Annual Assessment by themselves.

ODM EDUCATIONAL GROUP
Changing your Tomorrow

THANKING YOU

ODM EDUCATIONAL GROUP