SESSION :1
CLASS : I
SUBJECT : MATHEMATICS
CHAPTER NUMBER: 9,10 AND 11
CHAPTER NAME : MULTIPLICATION,DIVISION AND MEASUREMENT
SUBTOPIC : REVISION WORK 1

Website: www.odmegroup.org
Email: info@odmps.org
Toll Free: 1800 120 2316
Sishu Vihar, Infocity Road, Patia, Bhubaneswar- 751024

ODM EDUCATIONAL GROUP
Changing your Tomorrow

LEARNING OBJECTIVE :

- Enable the learners to practice for Annual Assessment.

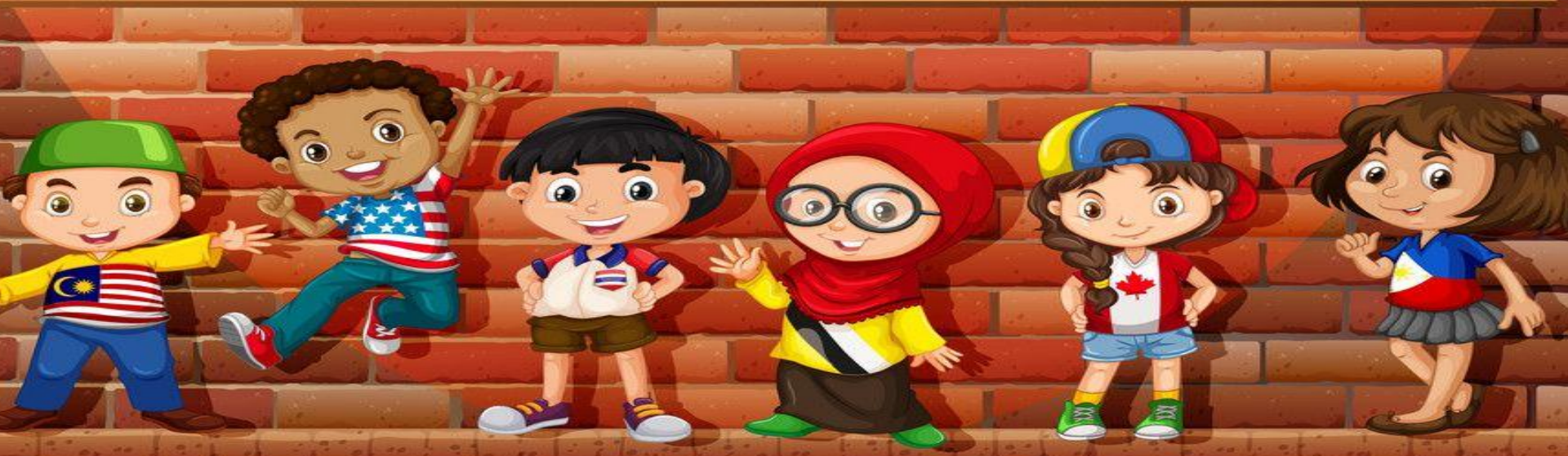

REVISION WORK 1

ODM EDUCATIONAL GROUP
Changing your Tomorrow

Q1) Choose and tick the correct answer.

a) Repeated addition is _____.

[division/multiplication]

b) Symbol of division is _____.

[÷ / ×]

c) The second month of the year is _____.

[March/ February]

d) 27 divided by 3 gives ___ as answer.

[7/ 9]

e) A giraffe is _____ than a deer.

[taller/shorter]

Q2) Write ‘True’ or ‘ False’.

a)There are 12 days in a week._____

b)Hand span is a measuring unit of length._____

c)7 taken 6 times is 35._____

d) 56 ÷ 8 = 7._____

e) Saturday comes just after Friday._____

Q3)Do as directed.

a)

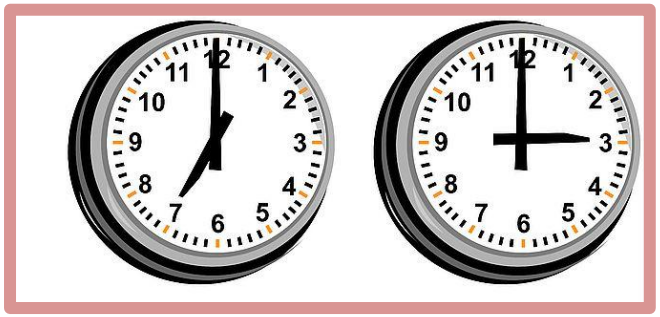

Write the time shown in the clock.

_____ _____

b) 3 girls share 21 balloons. The facts are:

21 ÷ 3 = _____

7 x 3 = _____

c) Name 2 months having 31 days.

_____ _____

d)Multiply the following.

T	O
3	4
x	2

T	O
2	5
x	4

e) Fill in the blanks.

i.

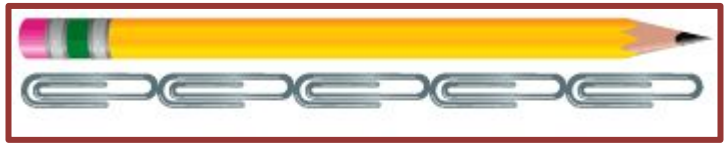

The length of the pencil is _____ pins long.

ii.

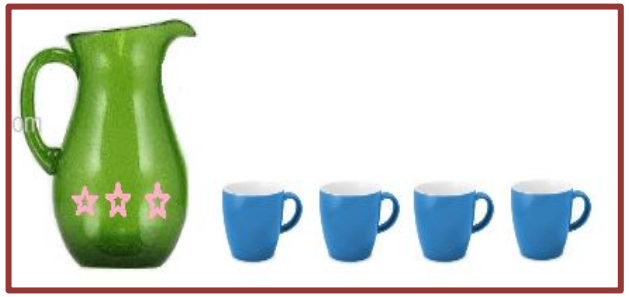

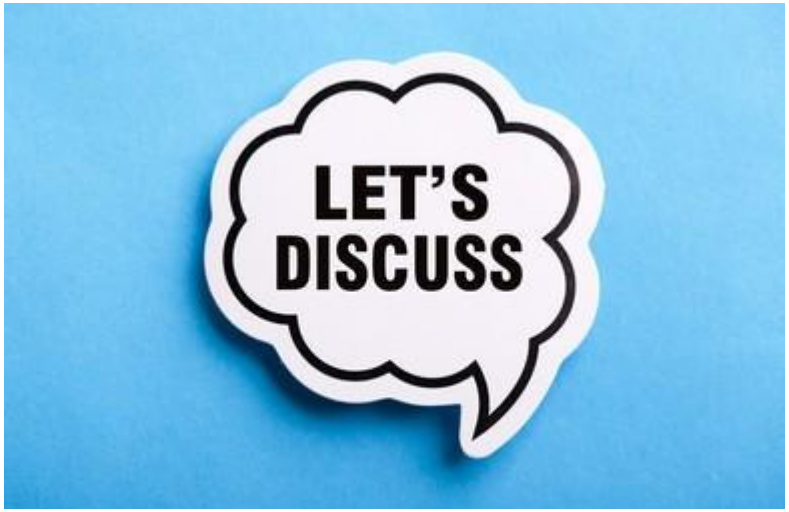

The capacity of the jug is _____ cups.

The answers

REVISION WORK 1

Q1) Choose and tick the correct answer.

a) Repeated addition is multiplication.

[division/multiplication]

b) Symbol of division is ÷.

[÷ / ×]

c) The second month of the year is February.

[March/ February]

d) 27 divided by 3 gives 9 as answer.

[7/ 9]

e) A giraffe is taller than a deer.

[taller/shorter]

Q2) Write ‘True’ or ‘ False’.

a)There are 12 days in a week._____ False

7 days

b)Hand span is a measuring unit of length._____ True

c)7 taken 6 times is 35._____ False

42

d) 56 ÷ 8 = 7._____ True

e) Saturday comes just after Friday._____ True

Q3)Do as directed.

a)

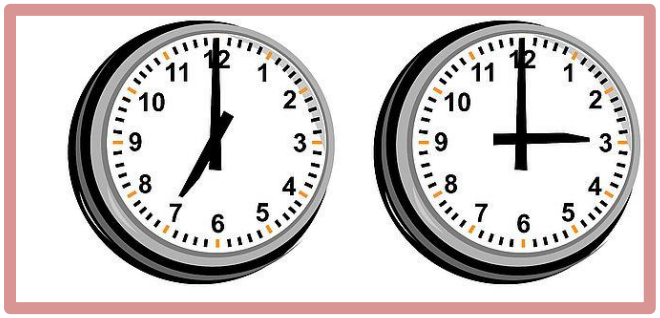

Write the time shown in the clock.

7 O'clock _____ 3 O'clock _____

b) 3 girls share 21 balloons. The facts are:

21 ÷ 3 = 7

7 x 3 = 21

c) Name 2 months having 31 days.

January _____ March _____

d)Multiply the following.

T	O
3	4
x	2
6	8

T	O
2	
2	5
x	4
10	0

e) Fill in the blanks.

i.

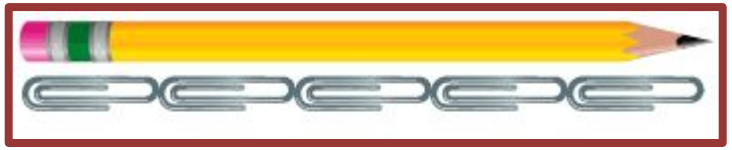

The length of the pencil is __5__ pins long.

ii.

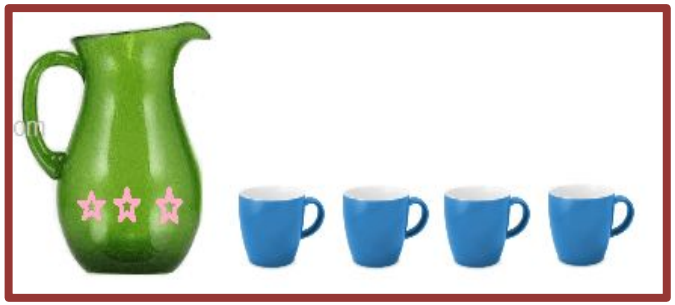

The capacity of the jug is __4__ cups.

SUB	HOME ASSIGNMENT
Mathematics	Practice chapters 9, 10 and 11 for Annual Assessment

LEARNING OUTCOME :

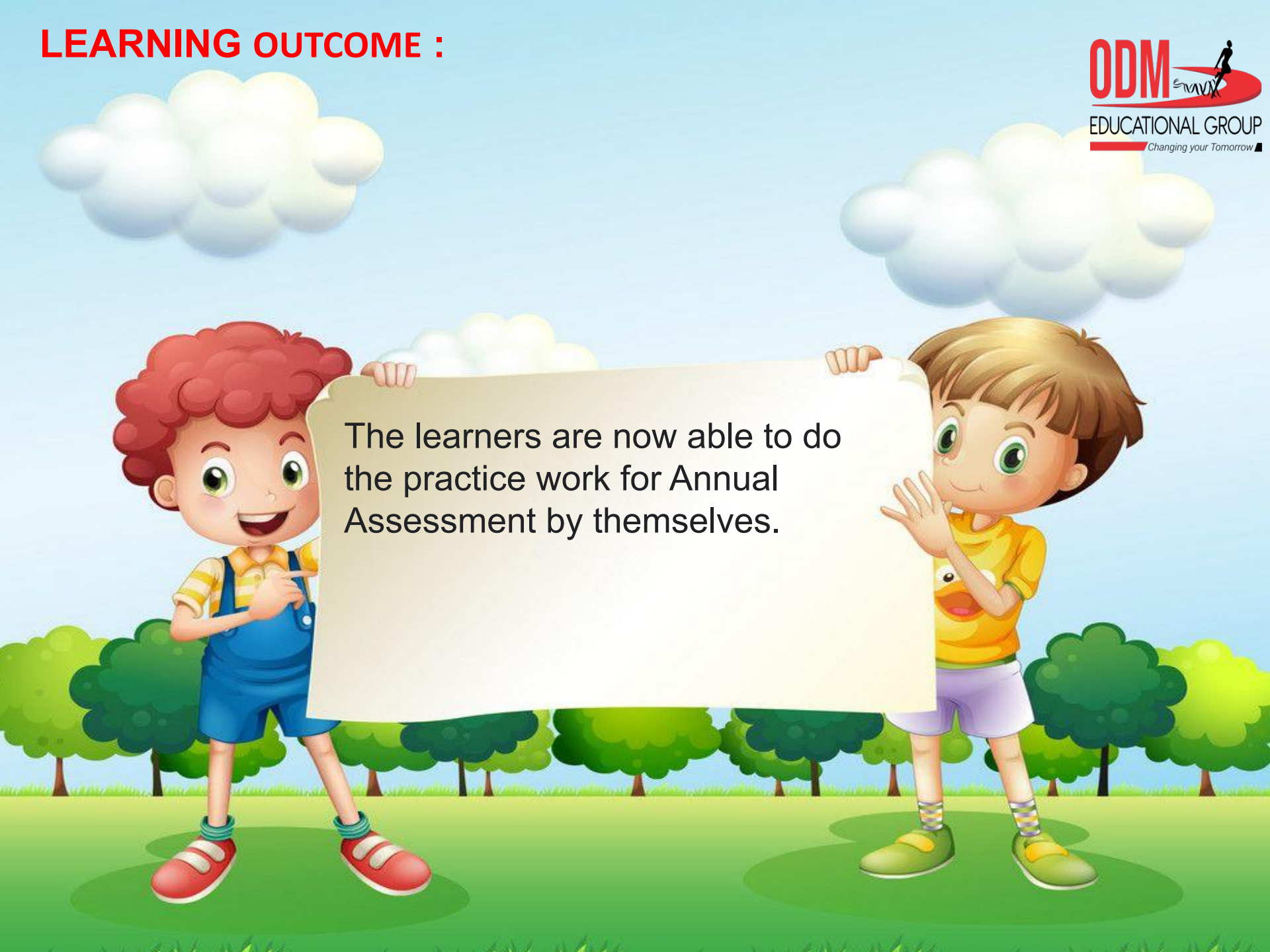

The learners are now able to do the practice work for Annual Assessment by themselves.

ODM EDUCATIONAL GROUP
Changing your Tomorrow

THANKING YOU

ODM EDUCATIONAL GROUP