ODM EDUCATIONAL GROUP
Changing your Tomorrow

SESSION :1
CLASS : I
SUBJECT : MATHEMATICS
CHAPTER NUMBER: 9,10 AND 11
CHAPTER NAME : MULTIPLICATION,DIVISION AND MEASUREMENT
SUBTOPIC : REVISION WORK 2

Website: www.odmegroup.org
Email: info@odmps.org
Toll Free: 1800 120 2316
Sishu Vihar, Infocity Road, Patia, Bhubaneswar- 751024

ODM EDUCATIONAL GROUP
Changing your Tomorrow

LEARNING OBJECTIVE :

- Enable the learners to practice for Annual Assessment.

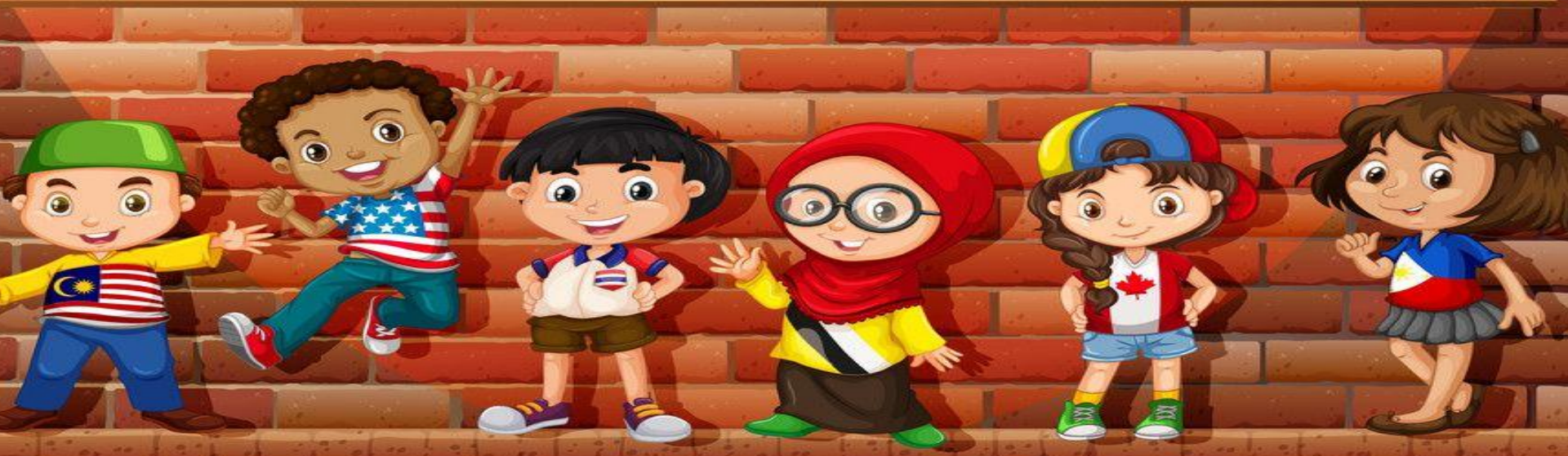

REVISION WORK 2

Q1) Match the following.

a) 6 taken 8 times

b) Division

c) Leap Year

d) Long Hand

e)14 divided 2

Repeated subtraction

366 days

Minute hand

Seven

48

Q2) Solve and write the answers

a) Multiply and fill in blanks.

A horse has 4 legs. 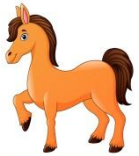

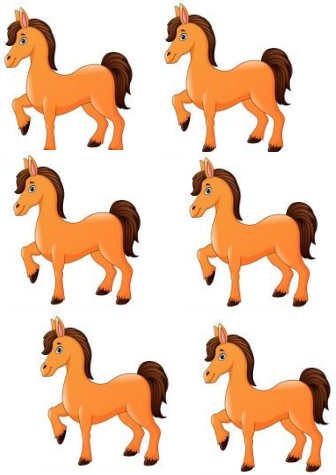

6 horses have 6 x 4 = 24 legs.

b) Solve it

Aditi shares 32 marbles among 4 friends. How many marbles does each friend get?

Number of marbles = 32

Number of friends = 4

Number of marbles each friend gets = 32÷4 = 8

Ans: Each friend gets 8 marbles.

VBQ: Is sharing a good habit? Yes/No

c)

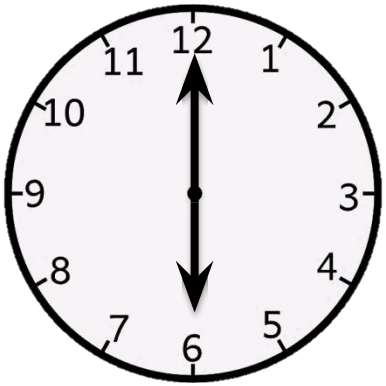

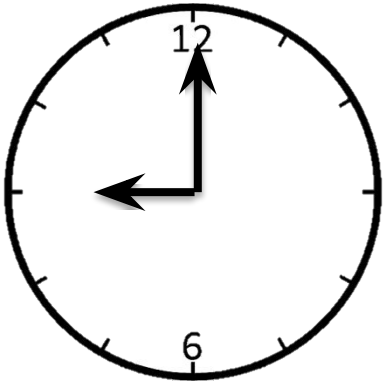

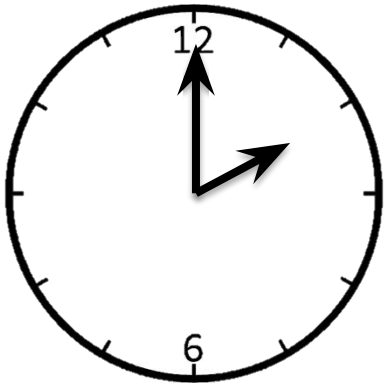

Draw the hands of the clock to tell the given time.

6 O'clock

9 O'clock

2 O'clock

Q3)Multiplication Tables activity

Colour the answer in the grid and fill in the blanks

6 x 4	=24
7 x 5	=35
8 x 9	=72
9 x 2	=18
10 x 6	=60

60	15	35
22	24	23
72	90	18

https://www.liveworksheets.com/tu1368321bo

SUB	HOME ASSIGNMENT
Mathematics	Practice chapters 9, 10 and 11 for Annual Assessment

LEARNING OUTCOME :

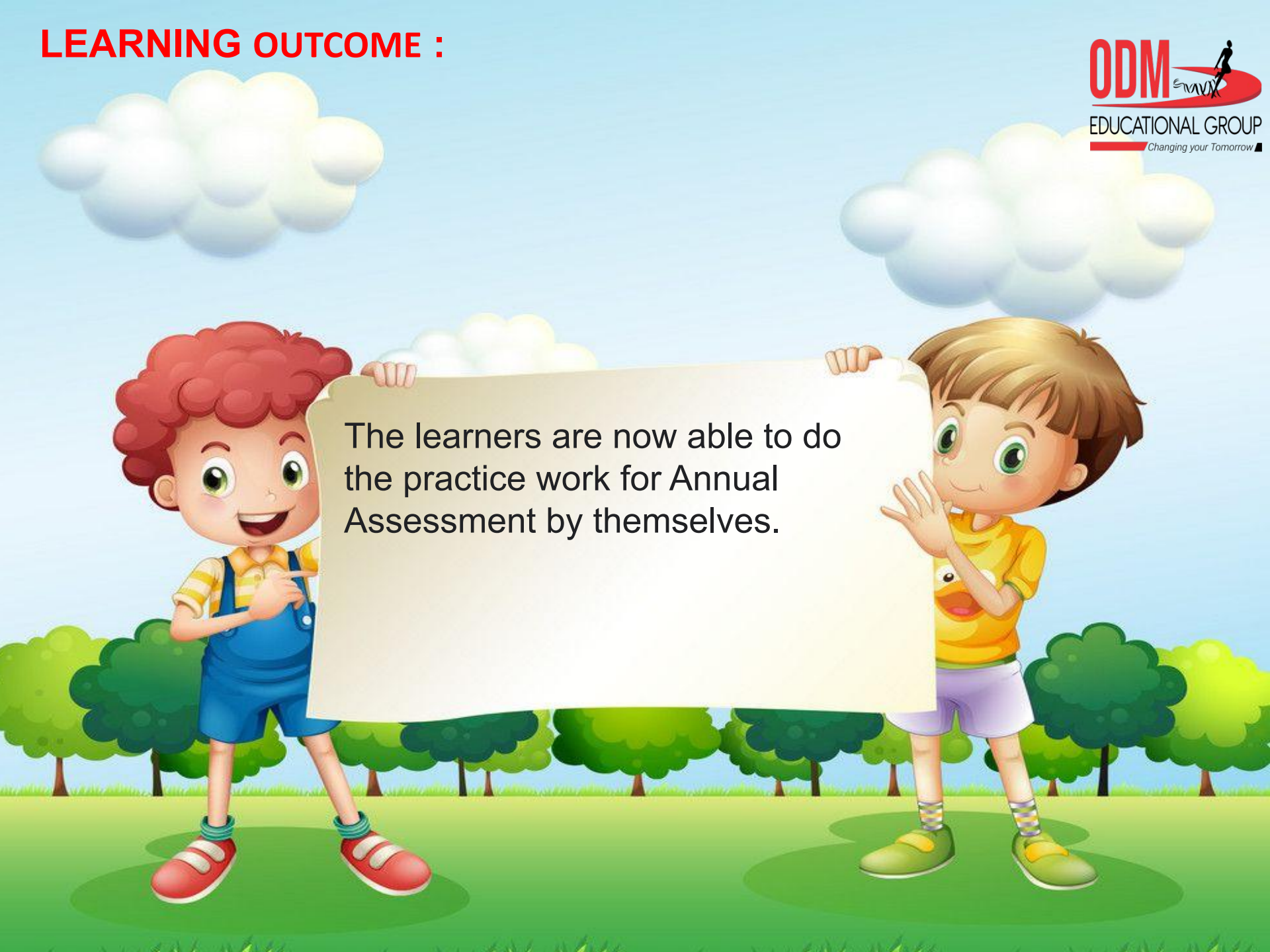

The learners are now able to do the practice work for Annual Assessment by themselves.

ODM EDUCATIONAL GROUP
Changing your Tomorrow

THANKING YOU

ODM EDUCATIONAL GROUP