ODM EDUCATIONAL GROUP
Changing your Tomorrow

SESSION :4
CLASS : I
SUBJECT : MATHEMATICS
CHAPTER NUMBER: 12,13 AND 15
CHAPTER NAME : GEOMETRY,DATA HANDLING AND MONEY
SUBTOPIC : REVISION WORK 3

Website: www.odmegroup.org
Email: info@odmps.org
Toll Free: 1800 120 2316
Sishu Vihar, Infocity Road, Patia, Bhubaneswar- 751024

ODM EDUCATIONAL GROUP
Changing your Tomorrow

LEARNING OBJECTIVE :

- Enable the learners to practice for Annual Assessment.

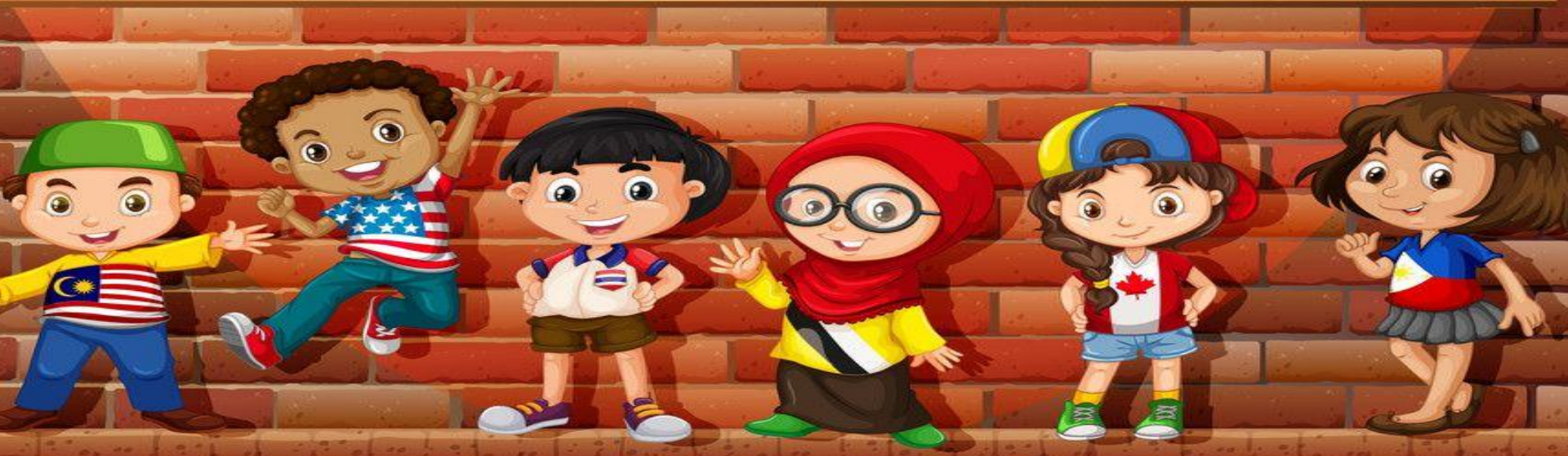

REVISION WORK 3

Q1.Fill in thhe blanks

a)A shape having 3 sides and 3 corners is triangle_____.

b) Currency notes are made of paper_____.

c) The information we collect about things is called data____.

d) A cube_____ look like a dice.

Q2)

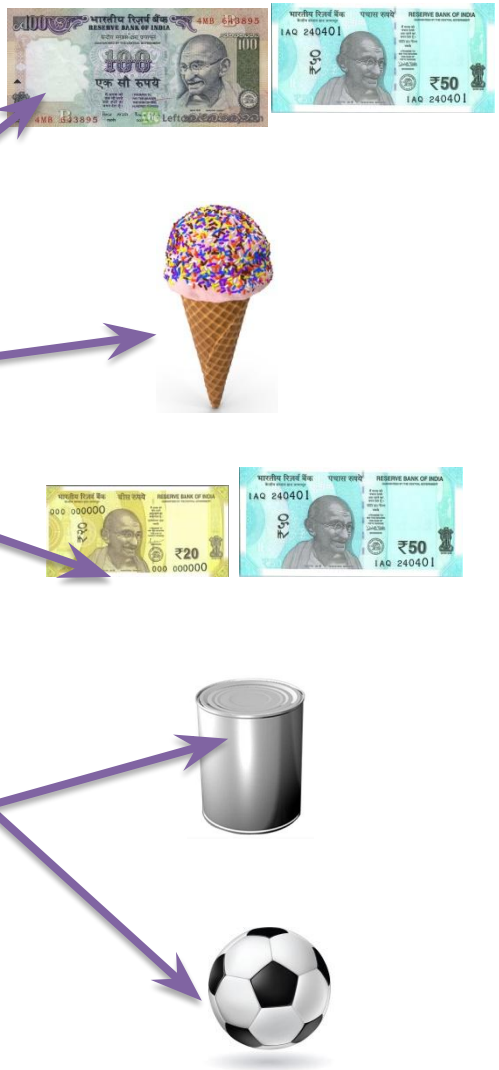

Match the following.

a) Sphere

b) 70 rupees

c) Cone

d) 150 rupees

e) Cylinder

Q3)Do as directed.

a) Name the shapes.

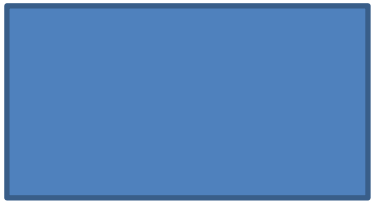

Rectangle

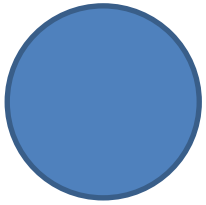

Circle

b)

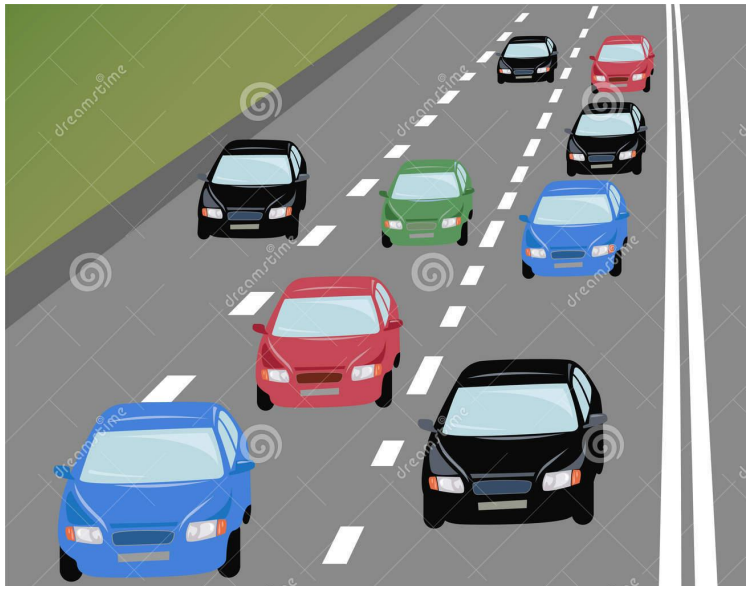

Look at the picture and answer:

Cars	Number
Red cars	2
Black cars	4
Green car	1
Blue cars	2

c)Find the total value of the given amount.

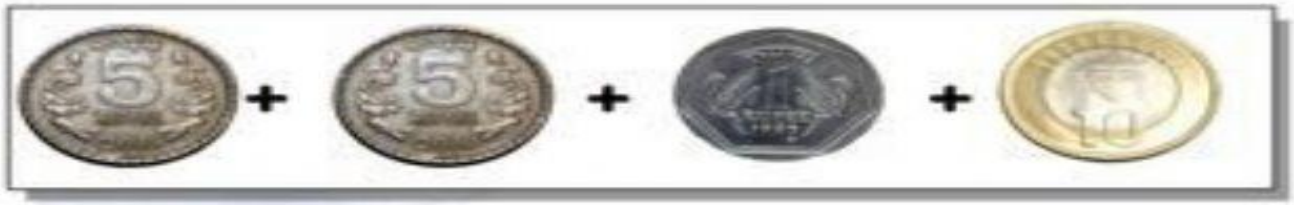

= ₹ 21

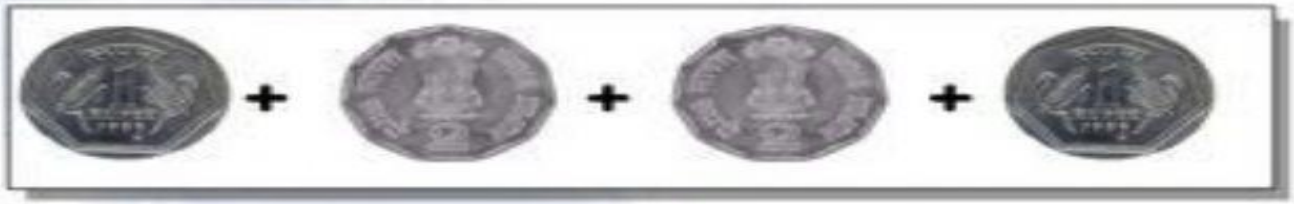

= ₹ 6

d)

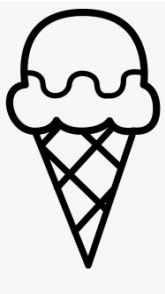

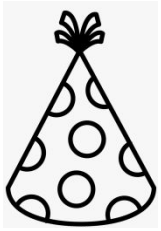

Draw two pictures related to the given shape.

cone

https://www.liveworksheets.com/by1632829yj

Money

https://www.liveworksheets.com/se1237880ke

Geometry

https://www.liveworksheets.com/dq1550115sc

Data Handling

SUB	HOME ASSIGNMENT
Mathematics	Practice chapters 12, 13 and 15 for Annual Assessment

LEARNING OUTCOME :

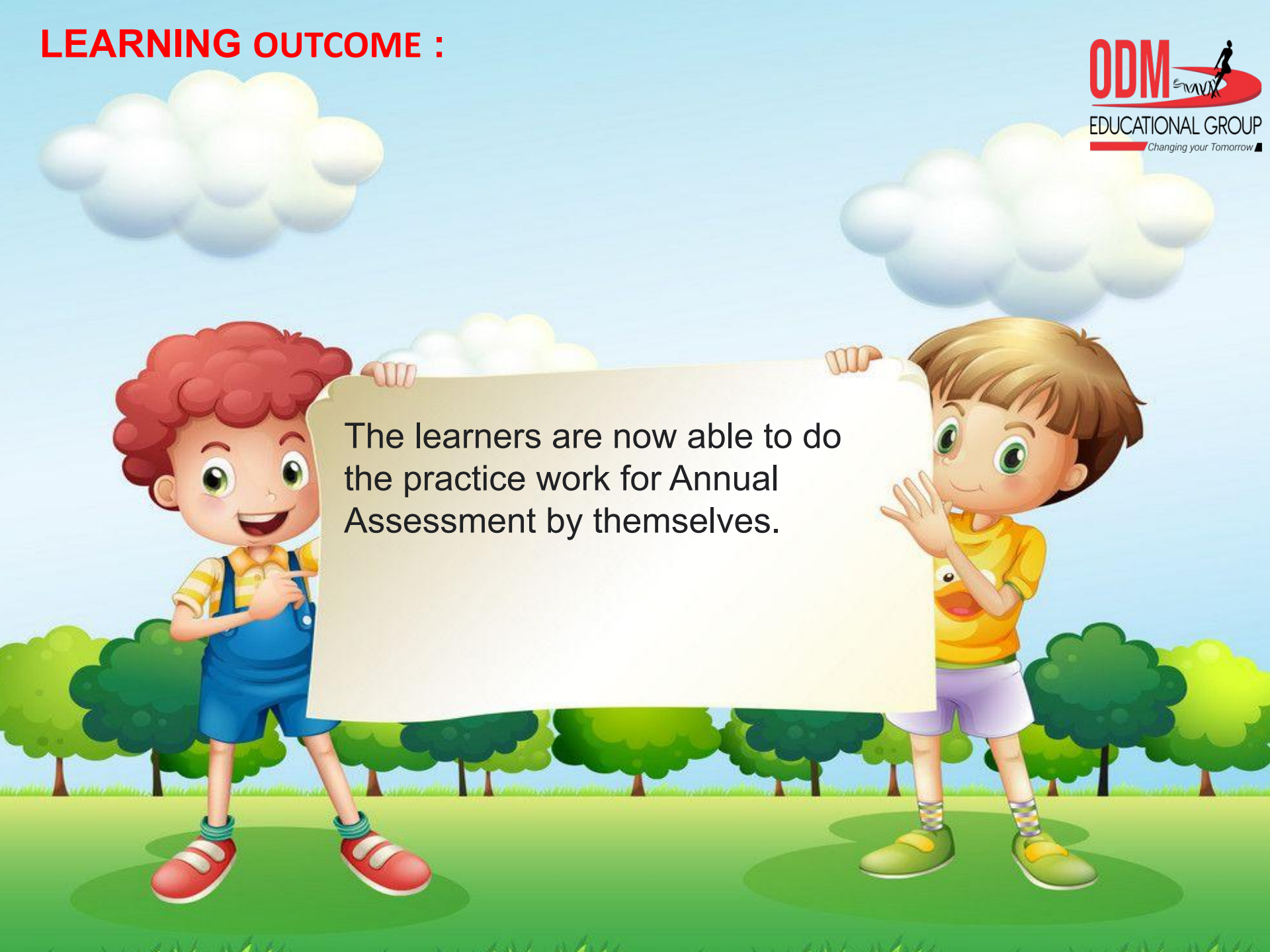

The learners are now able to do the practice work for Annual Assessment by themselves.

ODM EDUCATIONAL GROUP
Changing your Tomorrow

THANKING YOU

ODM EDUCATIONAL GROUP