PRAYER

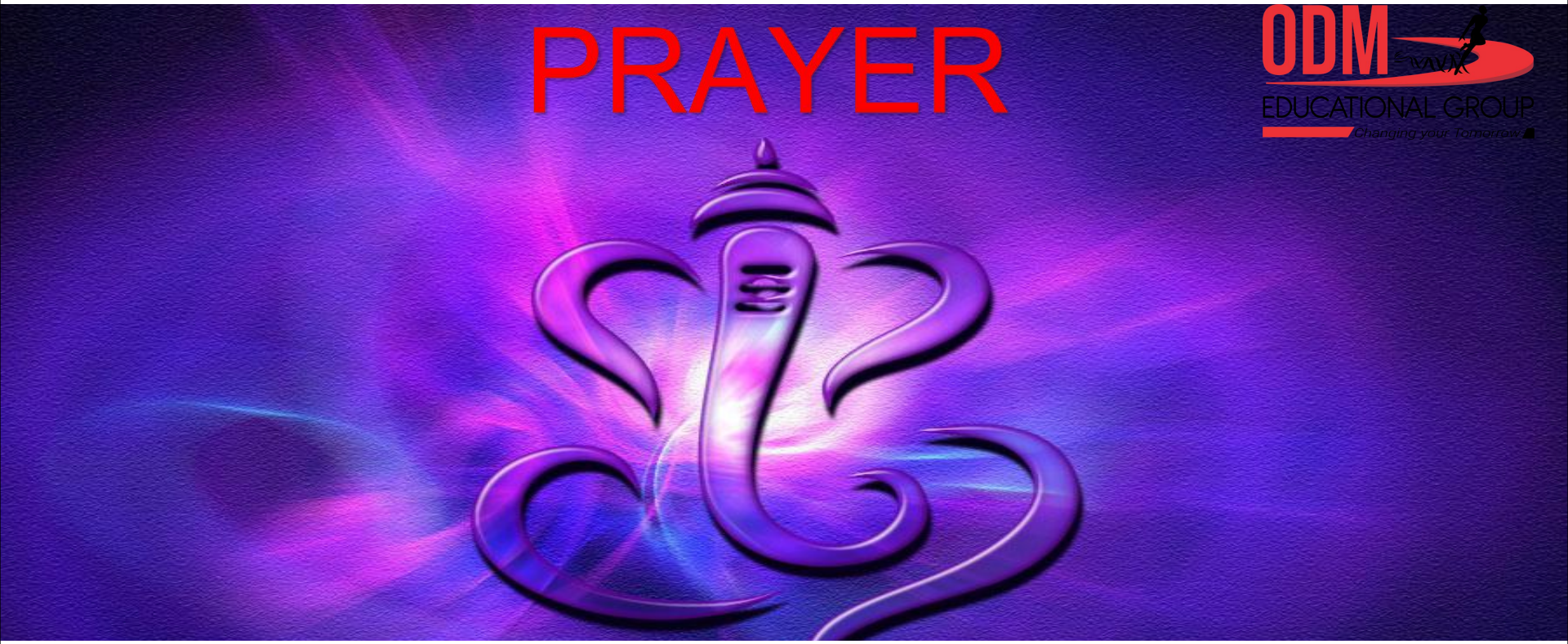

ODM EDUCATIONAL GROUP
Changing your Tomorrow

CHANGING YOUR TOMORROW

Website: www.odmegroup.org
Email: info@odmps.org

Toll Free: **1800 120 2316**
Sishu Vihar, Infocity Road, Patia, Bhubaneswar- 751024

ODM EDUCATIONAL GROUP
Changing your Tomorrow

SESSION : 2
CLASS : I
SUBJECT : MATHEMATICS
CHAPTER NUMBER: 1
CHAPTER NAME : MEASUREMENT
SUBTOPIC :LENGTH
BOOK PAGE 98 - 100

Website: www.odmegroup.org
Email: info@odmps.org
Toll Free: 1800 120 2316
Sishu Vihar, Infocity Road, Patia, Bhubaneswar- 751024

LEARNING OBJECTIVE :

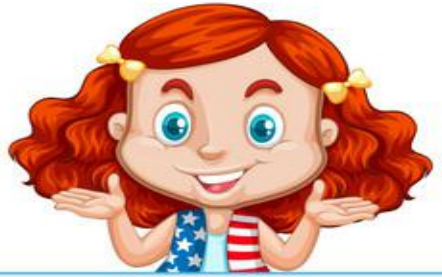

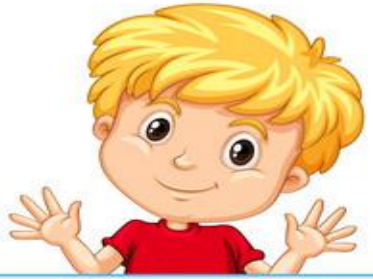

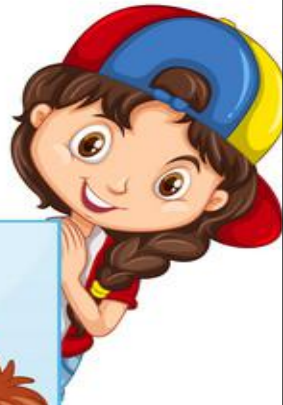

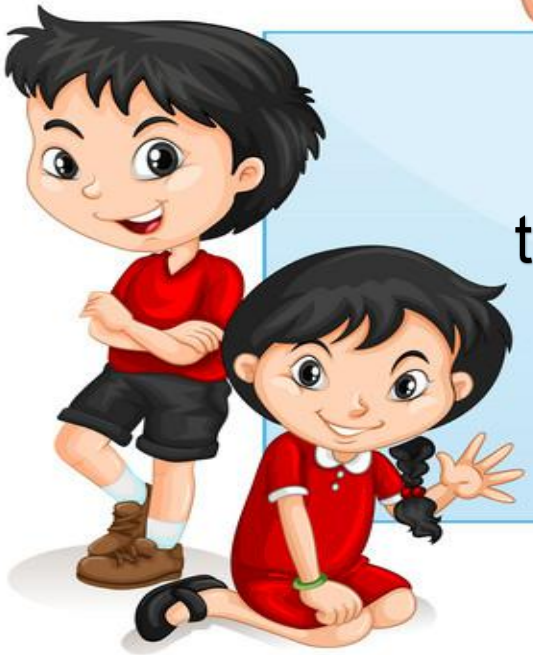

Enable the learners
to have a knowledge about
Thick/Thin and Near/Far

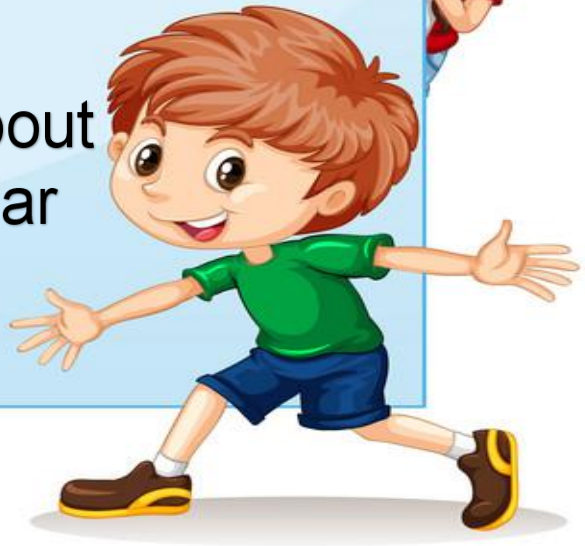

VIDEO ON LENGTH

LENGTH

(Thick/Thin,Near/Far)

https://youtu.be/J9jnyYzOucY

https://youtu.be/25NWsJvlY4c

Recapitulation

TALL ,TALLER ,TALLEST

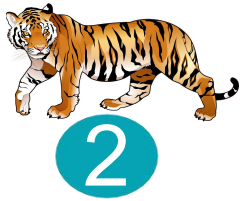

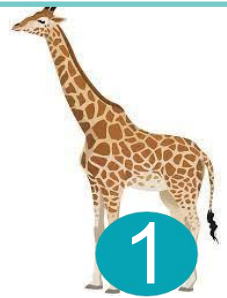

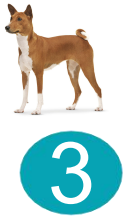

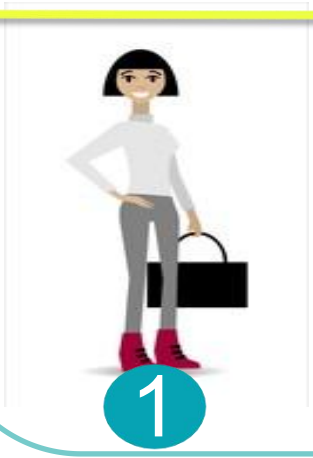

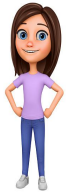

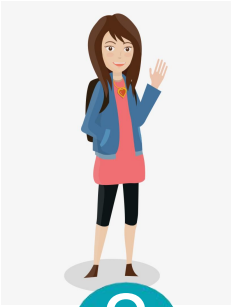

Number the animals from tallest to tall.

Tall/Short

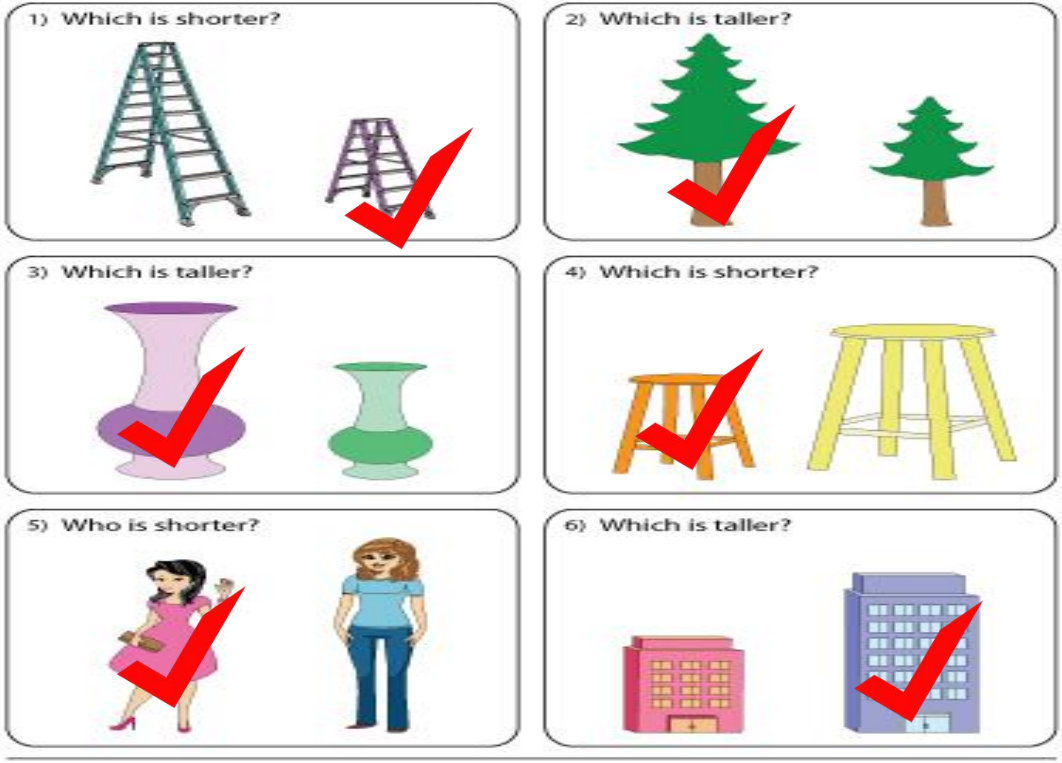

Tick the correct answer.

High, Higher, Highest

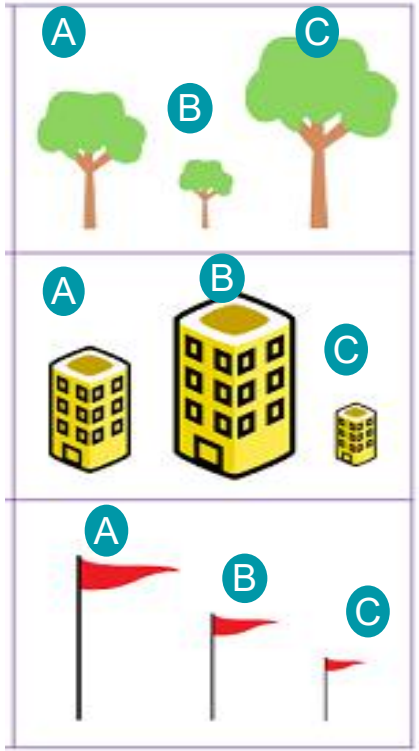

Answer the following.

Q1. Which tree is higher than tree A?

Ans: Tree C.

Q2. Which building is the highest one?

Ans: Building B.

Q3. Which flag is the higher than flag C but lower than flag A?

Ans: Flag B.

Example 1

THIN AND THICK

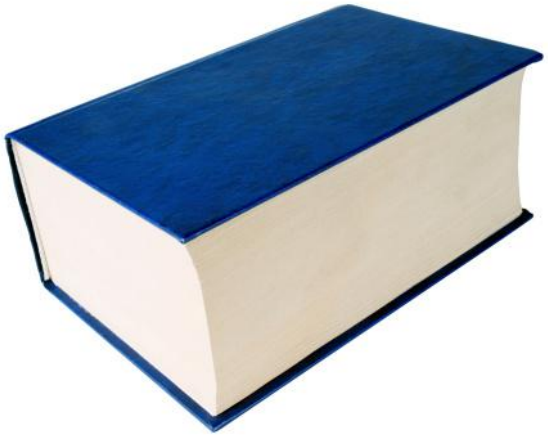

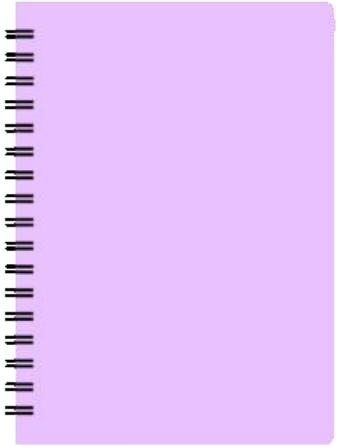

The book is thick

The note book is thin.

Example 2

THIN AND THICK

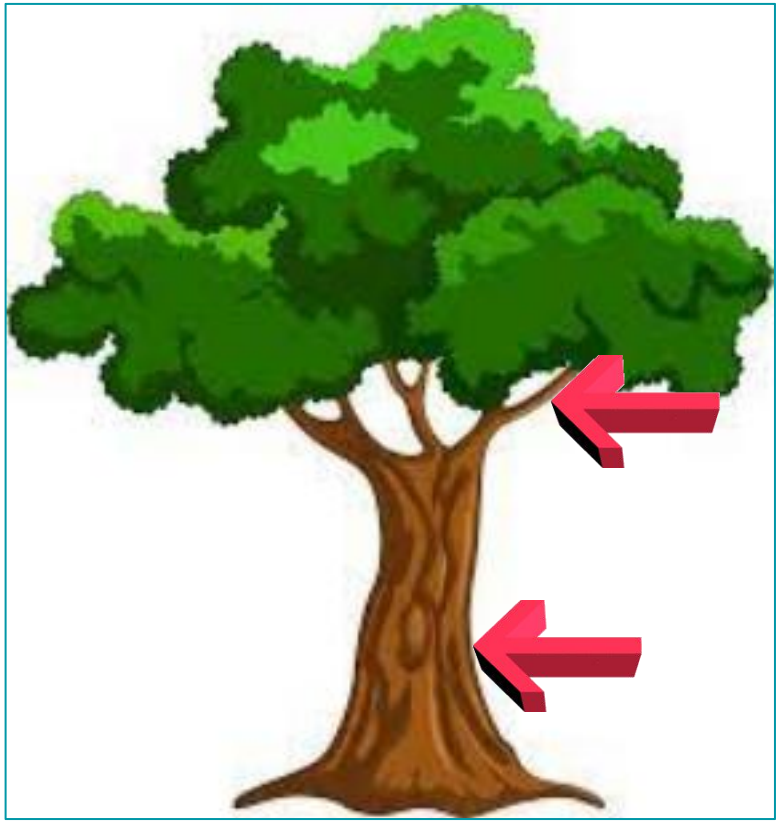

The branches are thin.

The trunk is thick

Activity 1

THICK AND THIN

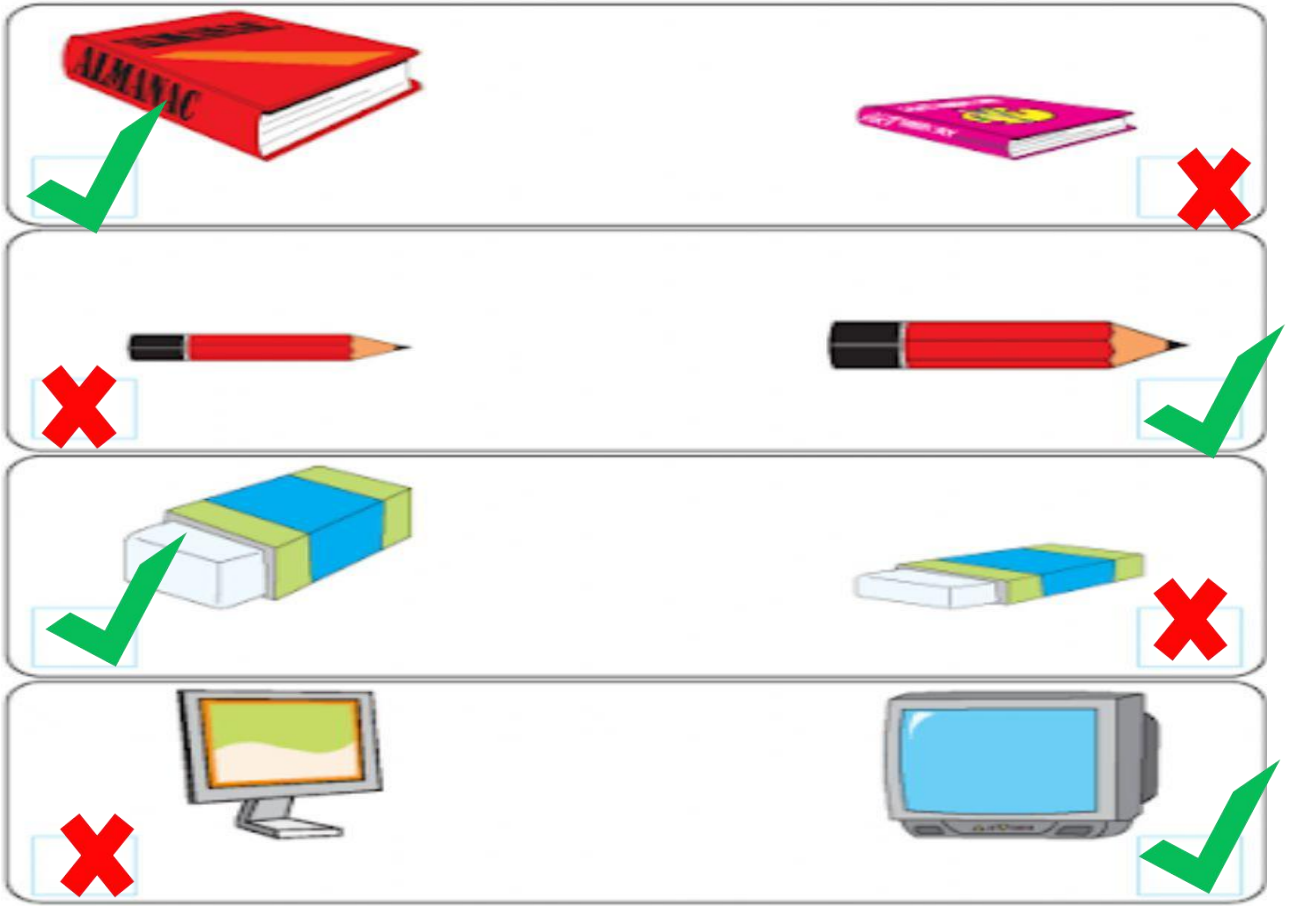

Q. Tick the thick and cross the thin?

NEAR AND FAR

Example 1

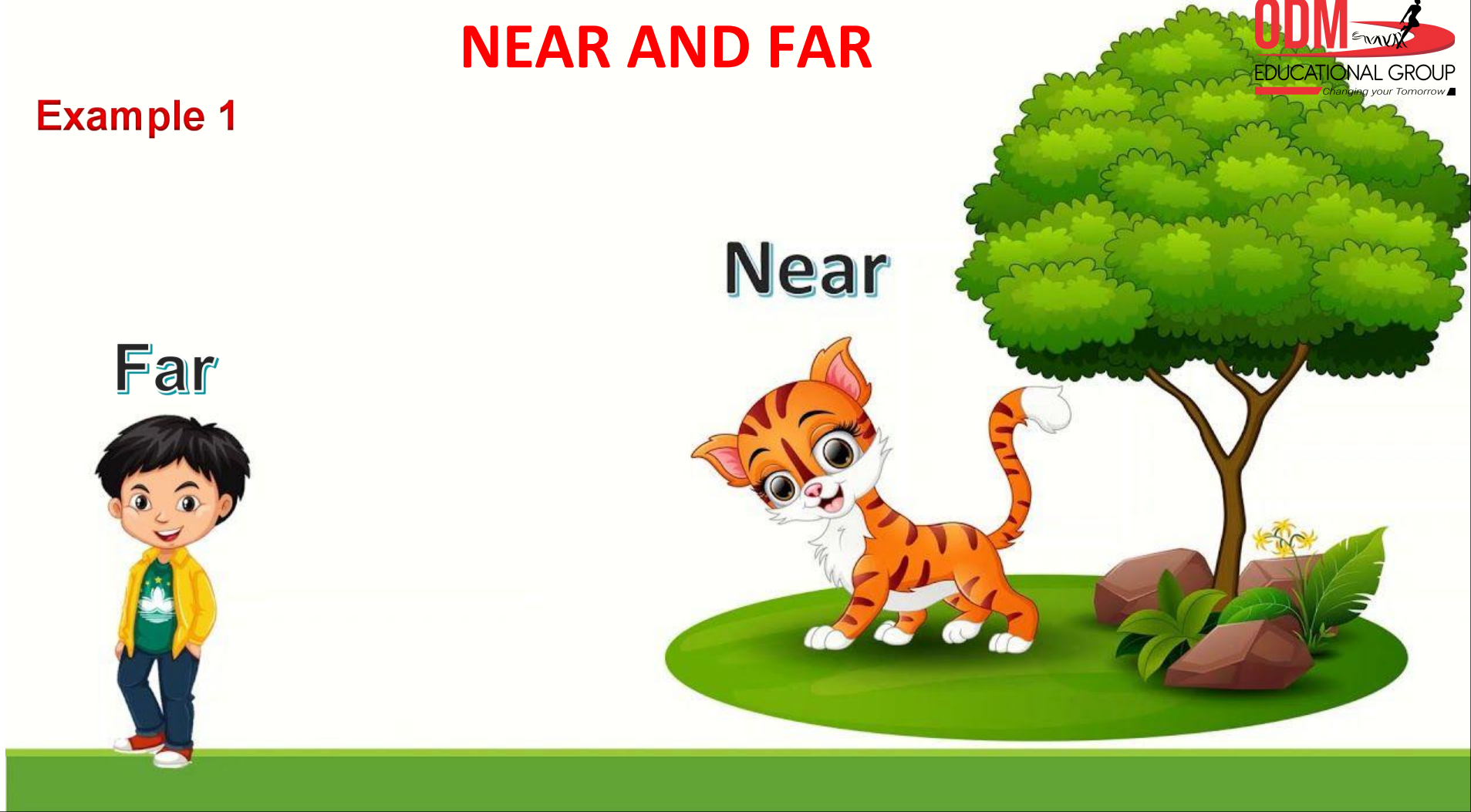

NEAR AND FAR

Example 2

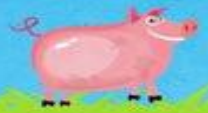

Far

Near

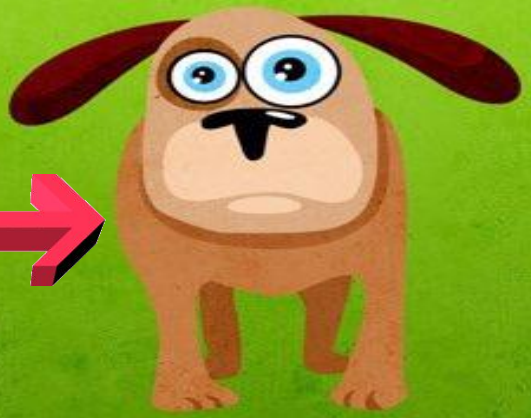

Activity 1

NEAR AND FAR

ODM EDUCATIONAL GROUP
Changing your Tomorrow

Observe the boy and write Near or Far in correct box.

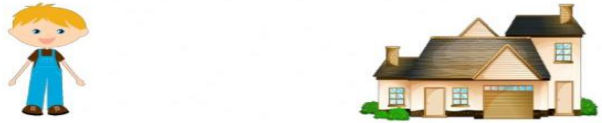

Far

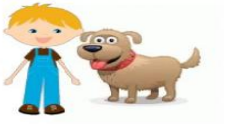

Near

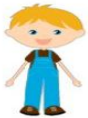

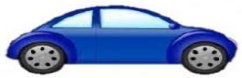

Far

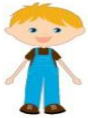

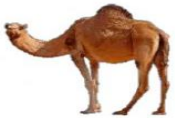

Near

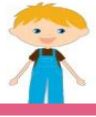

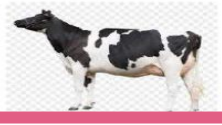

Far

The boy is far from the house..

The boy is near the dog.

The boy is far from the car.

The boy is near the camel.

The boy is far from the cow.

Activity 2

NEAR AND FAR

ODM EDUCATIONAL GROUP
Changing your Tomorrow

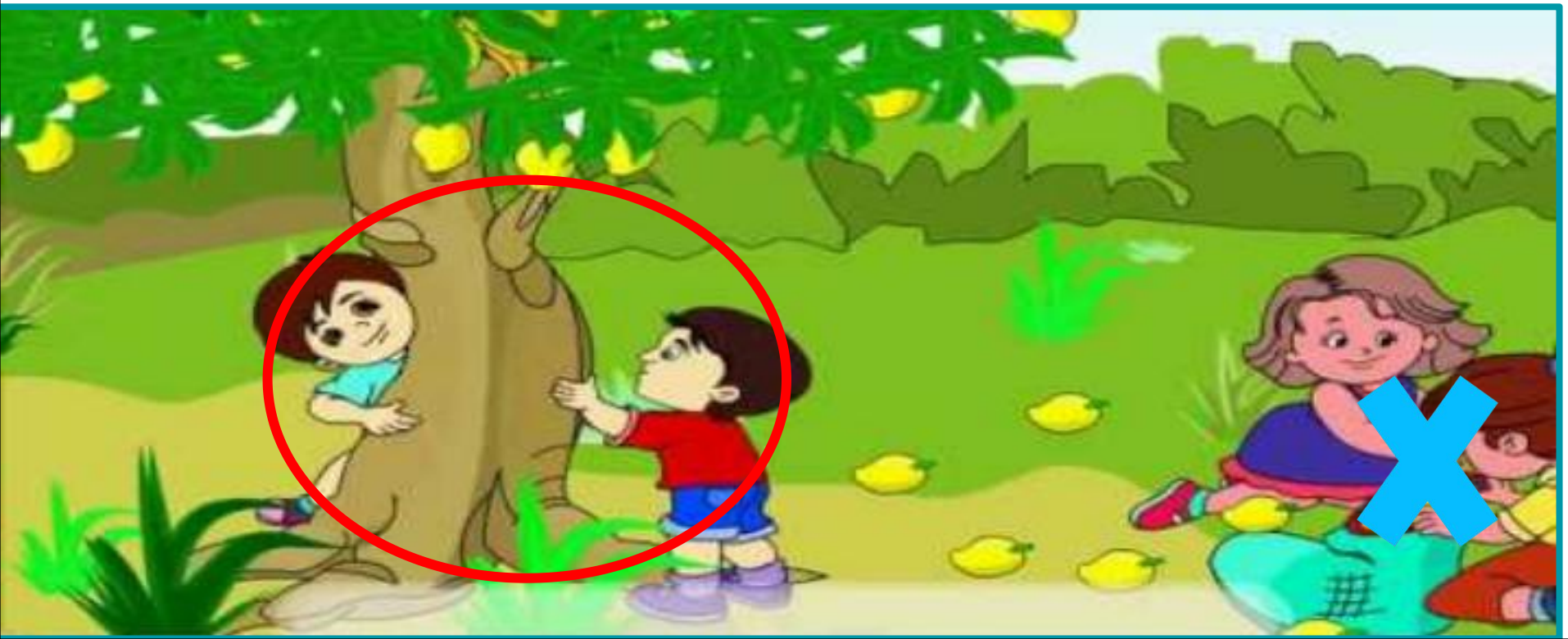

Observe and circle the children those are near the tree and cross those are far from the tree..

CW

DATE

Today's class work (in book)

ODM EDUCATIONAL GROUP
Changing your Tomorrow

Exercise

Colour the thick object red and thin object green in each group.

(a)

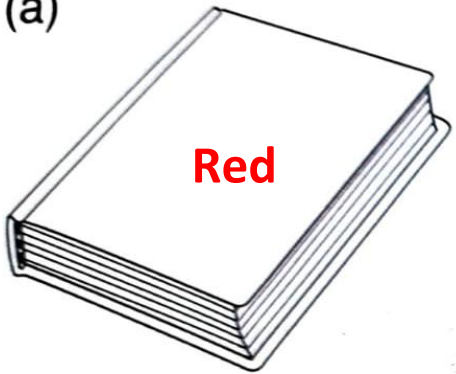

Thick .....

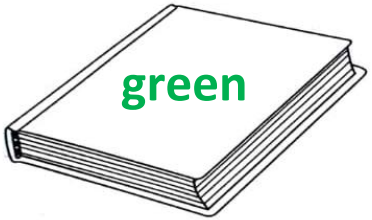

Thin .....

(b)

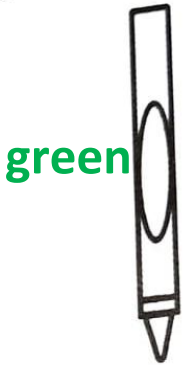

Thin .....

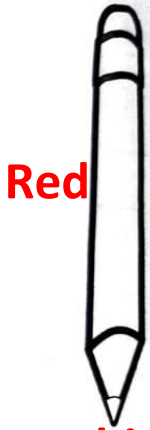

Thick .....

Today’s class work (in book)

ODM EDUCATIONAL GROUP
Changing your Tomorrow

Exercise

1. Circle the following :

(a)

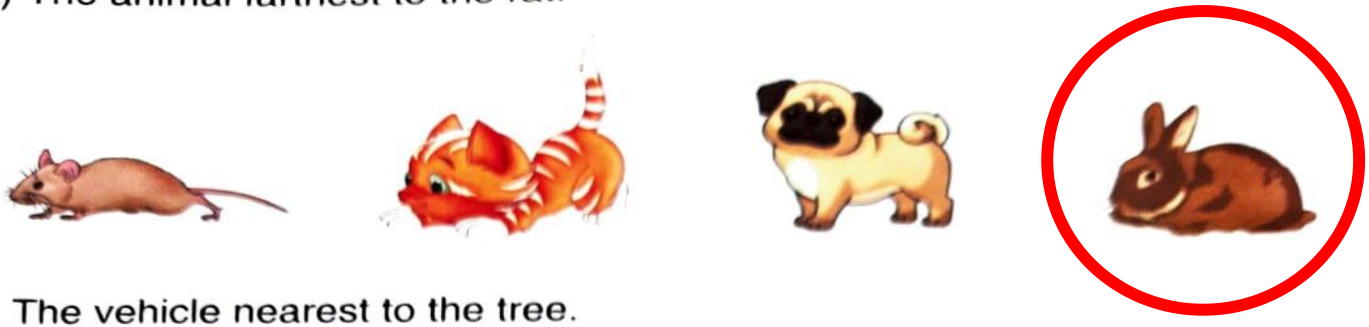

The animal farthest to the rat.

(b)

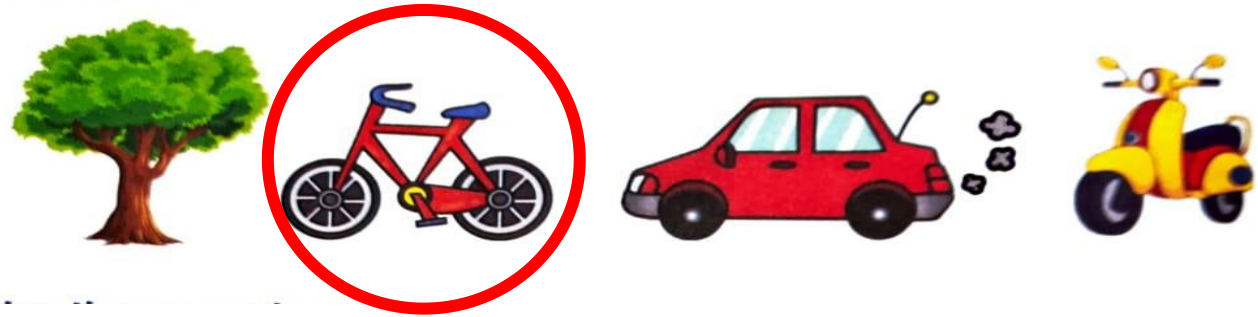

The vehicle nearest to the tree.

Today's class work (in book)

ODM EDUCATIONAL GROUP
Changing your Tomorrow

2.

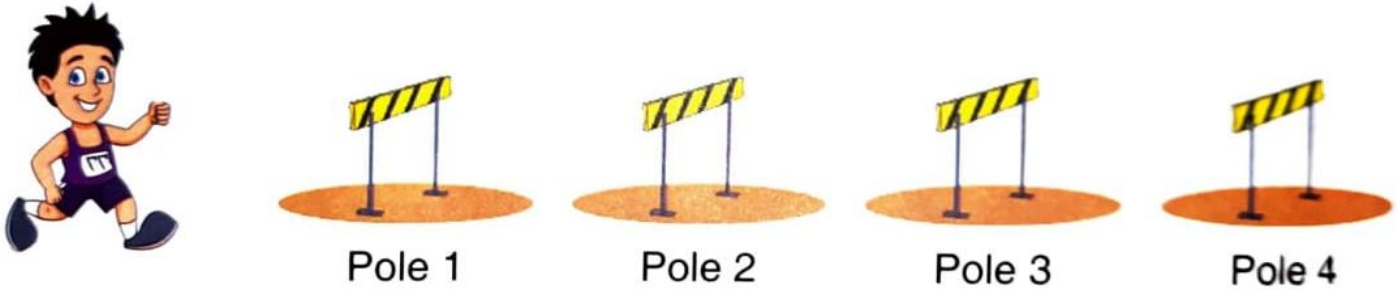

Give the correct answer.

(a) Which pole is nearest to the boy ? Pole 1 .

(b) Which pole is farthest to the boy ? Pole 4 .

(c) Which pole is farther than pole 2 ? Pole 3 .

(d) Which pole is farthest to pole 1 ? Pole 4 .

(e) Which pole is nearest to pole 4 ? Pole 3 .

(f) Which pole is nearest to pole 1 ? Pole 2 .

ODM EDUCATIONAL GROUP
Changing your Tomorrow

SUB	HOME ASSIGNMENT
Mathematics	_____

LEARNING OUTCOME :

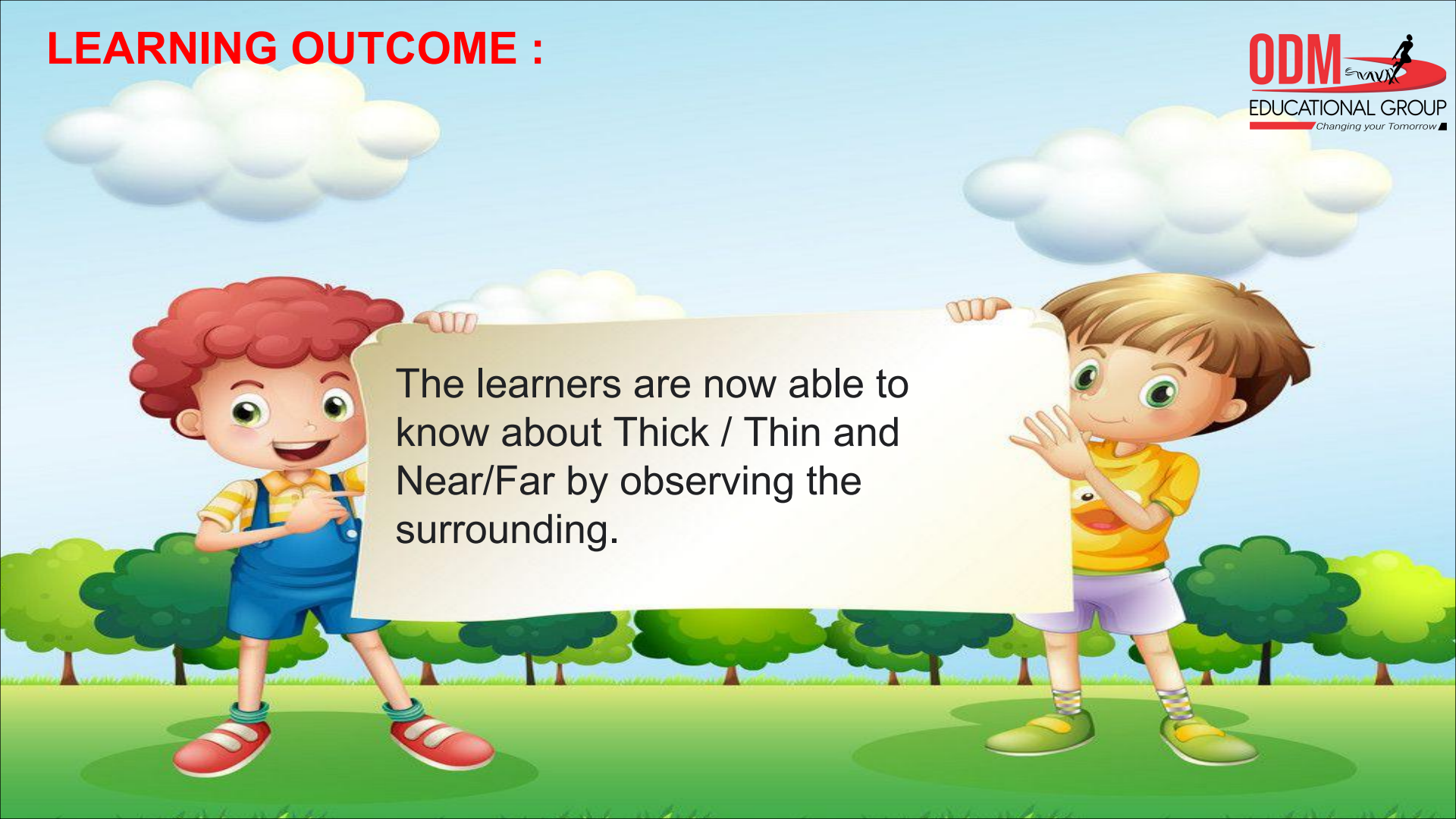

The learners are now able to know about Thick / Thin and Near/Far by observing the surrounding.

ODM EDUCATIONAL GROUP
Changing your Tomorrow

THANKING YOU

ODM EDUCATIONAL GROUP