ODM EDUCATIONAL GROUP
Changing your Tomorrow

SESSION : 1
CLASS : I
SUBJECT : MATHEMATICS
CHAPTER NUMBER:4
CHAPTER NAME :COMPARISON OF NUMBERS
SUBTOPIC : 4.1 EQUAL AND UNEQUAL

Website: www.odmegroup.org
Email: info@odmps.org
Toll Free: 1800 120 2316
Sishu Vihar, Infocity Road, Patia, Bhubaneswar- 751024

LET’S LEARN ABOUT EQUAL AND UNEQUAL

EQUAL

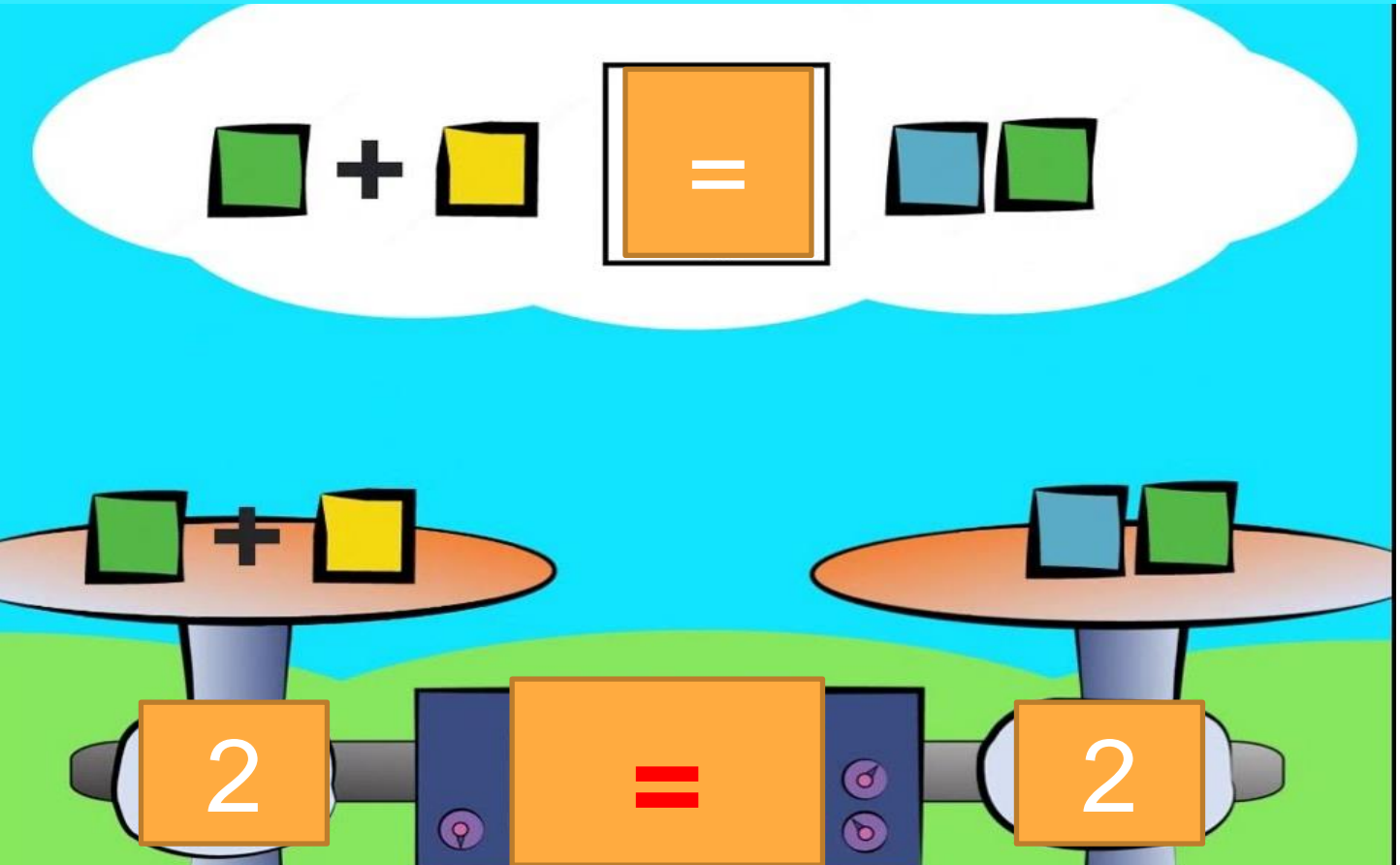

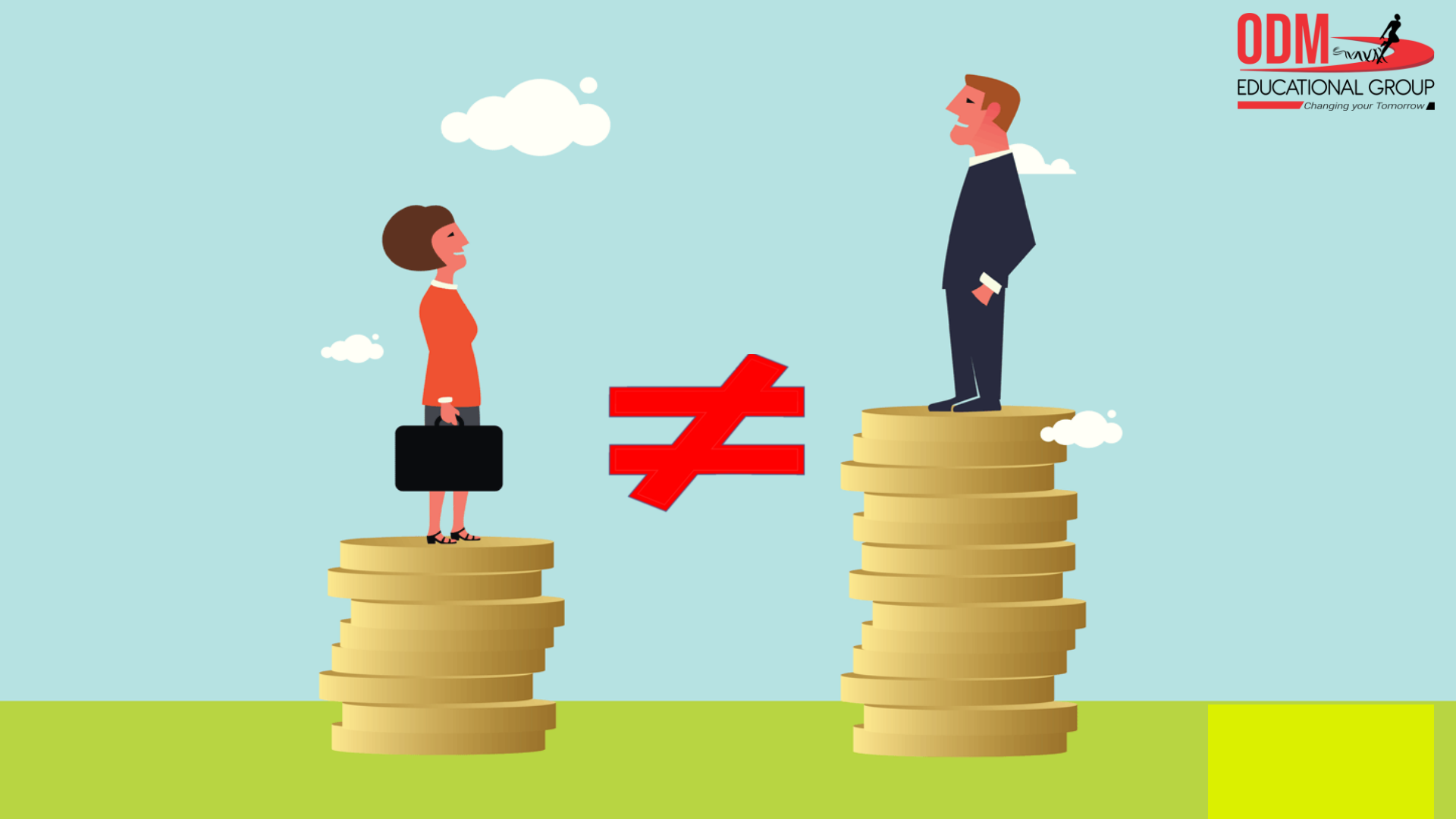
ODM
EDUCATIONAL GROUP
Changing your Tomorrow

Equal

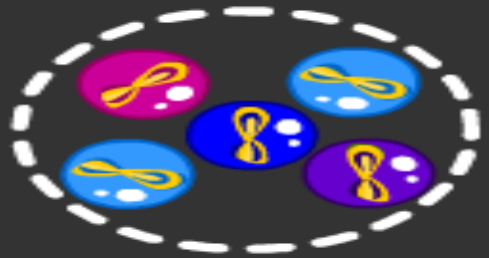

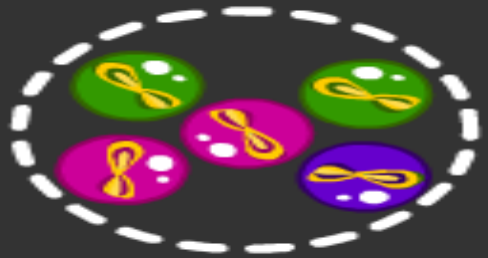

5 = 5

Unequal

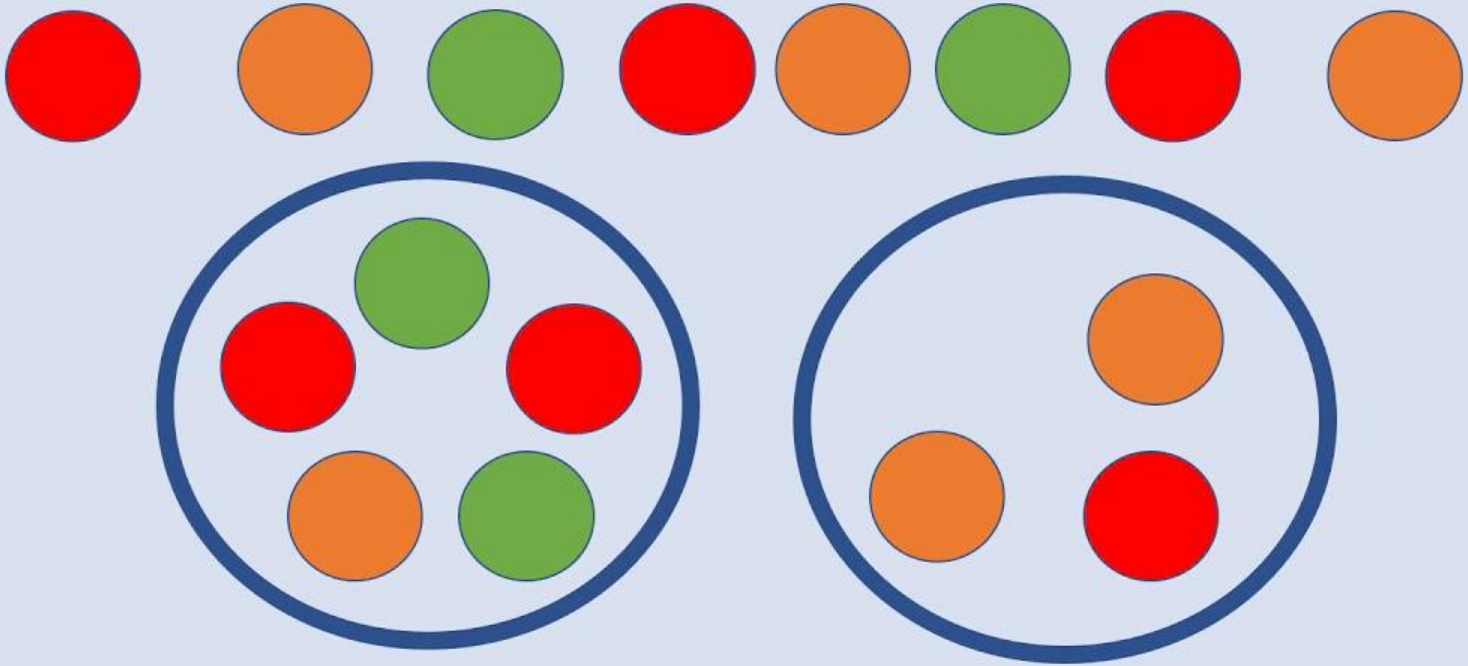

5 ≠ 3

Chutki collects equal apples

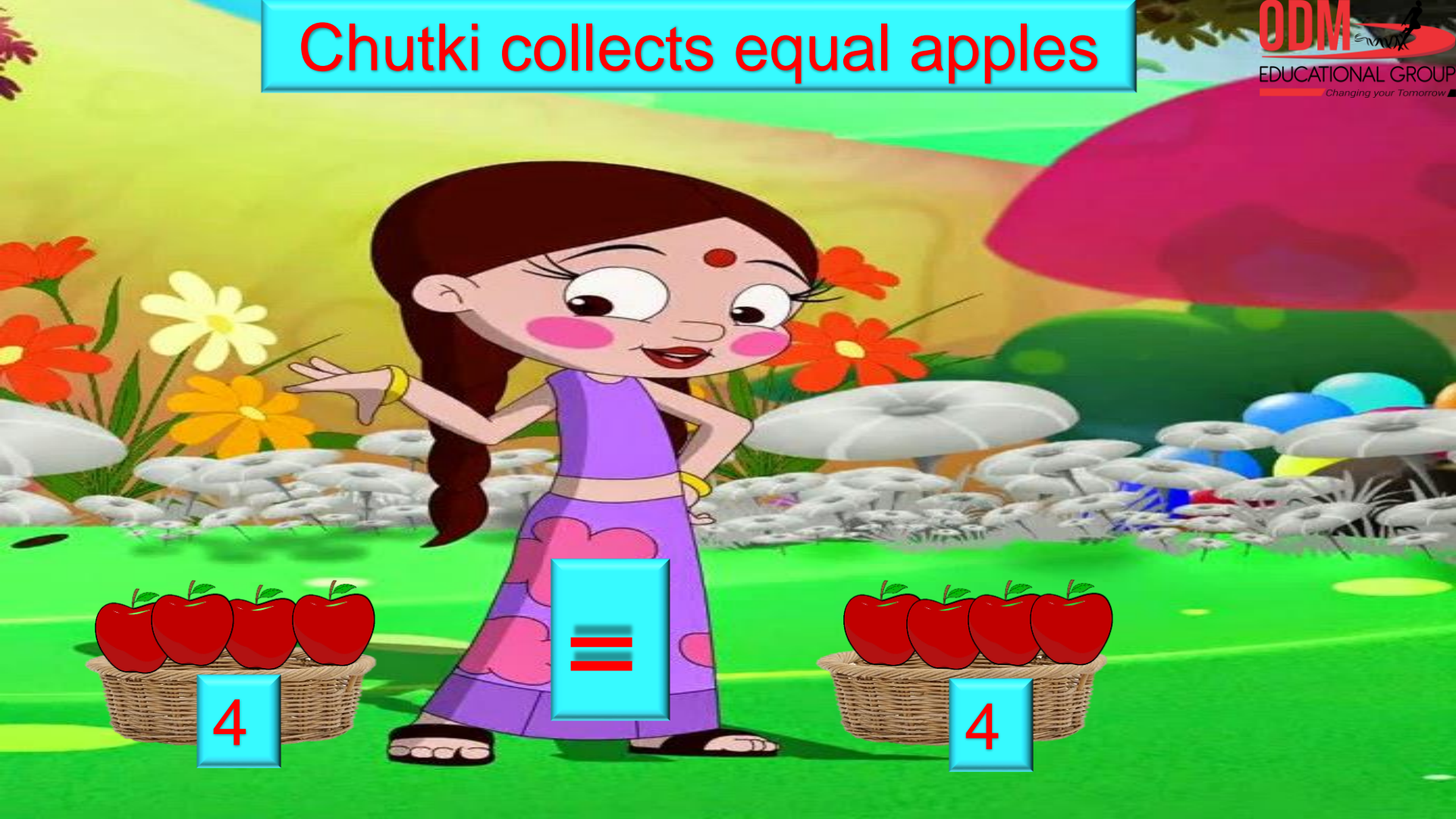

Tun tun Mausi sells laddoos

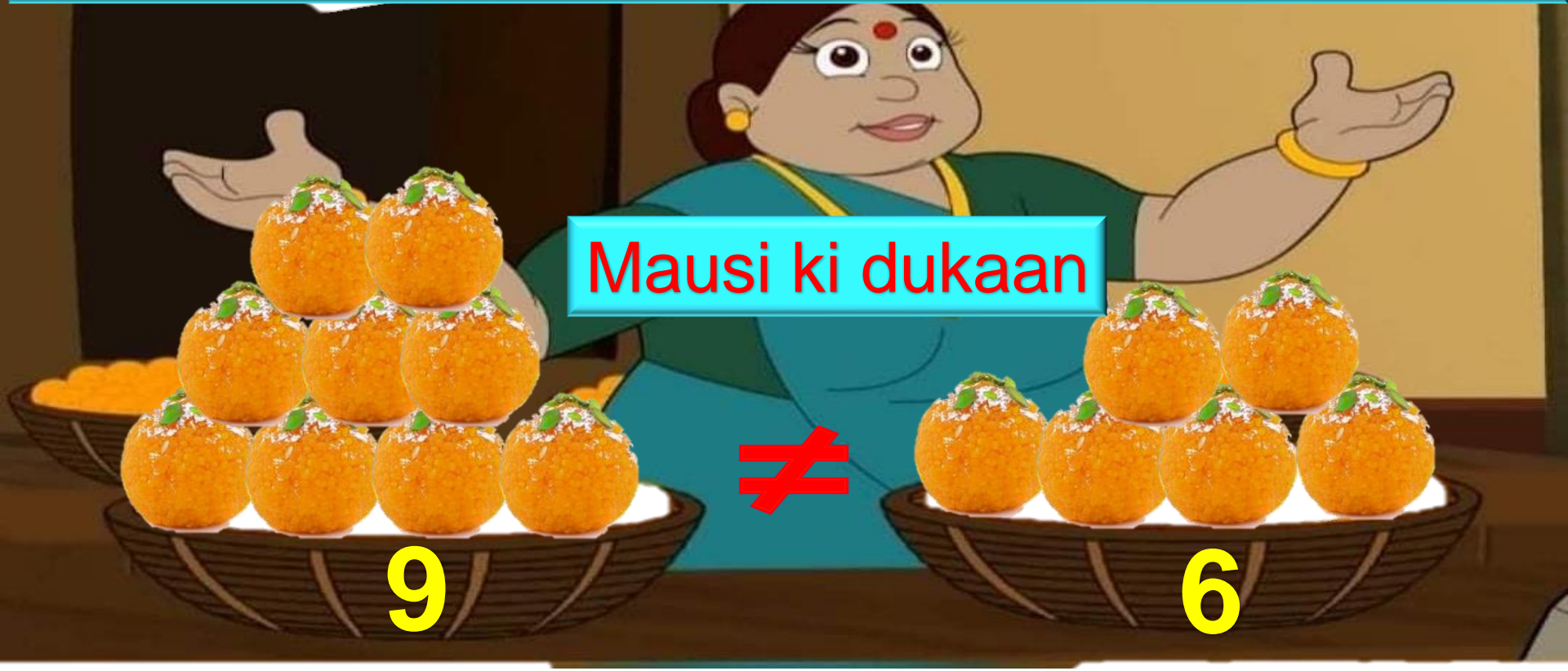

Counting Exercise

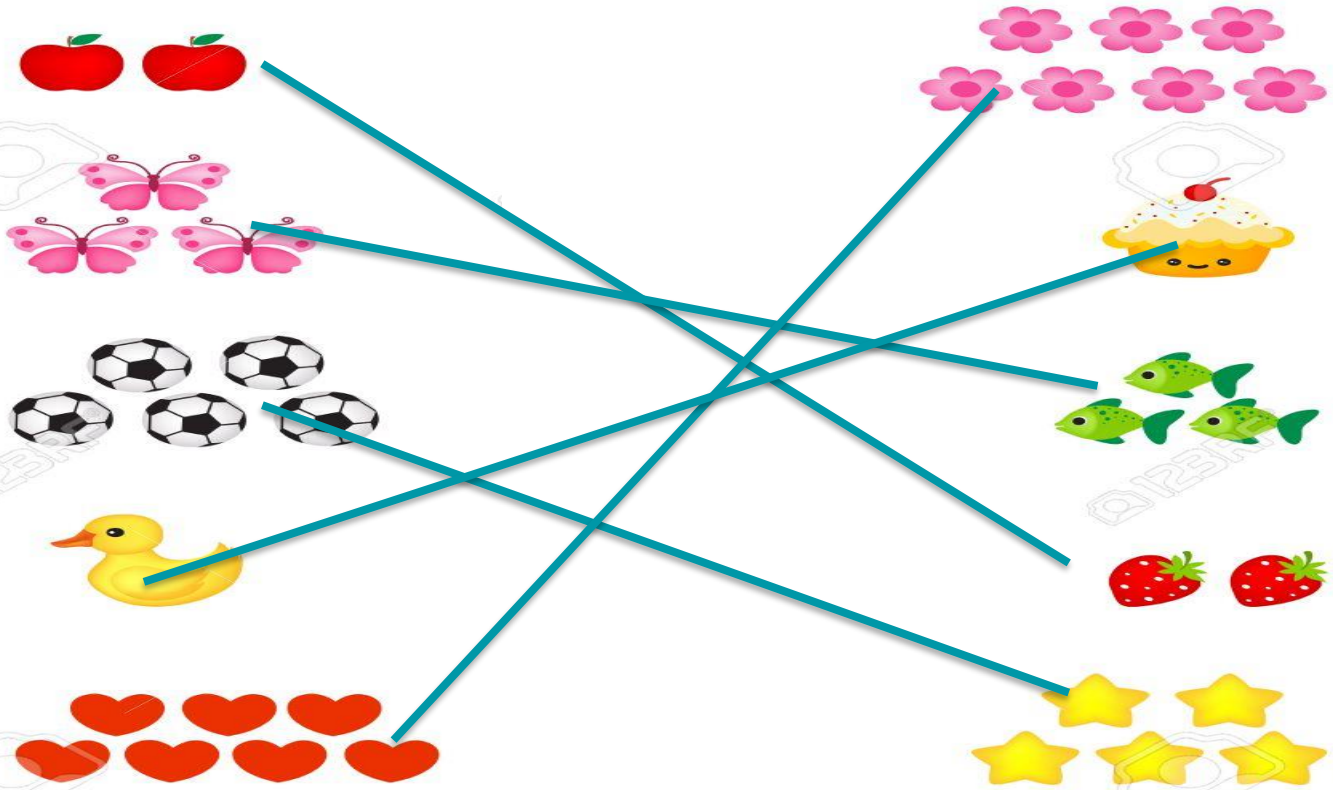

Join the groups which have the equal numbers of pictures

ODM EDUCATIONAL GROUP
Changing your Tomorrow

Circle the group which has unequal objects

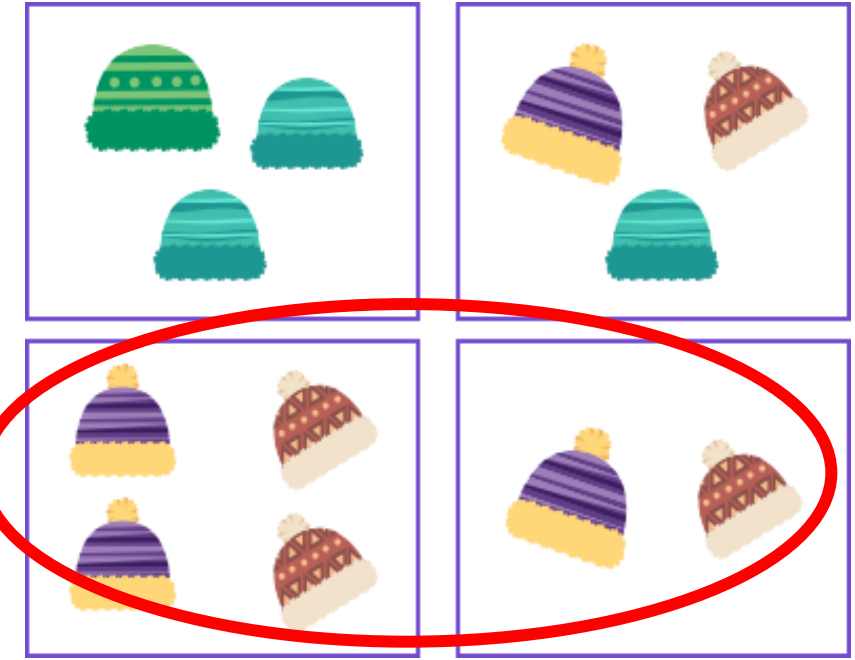

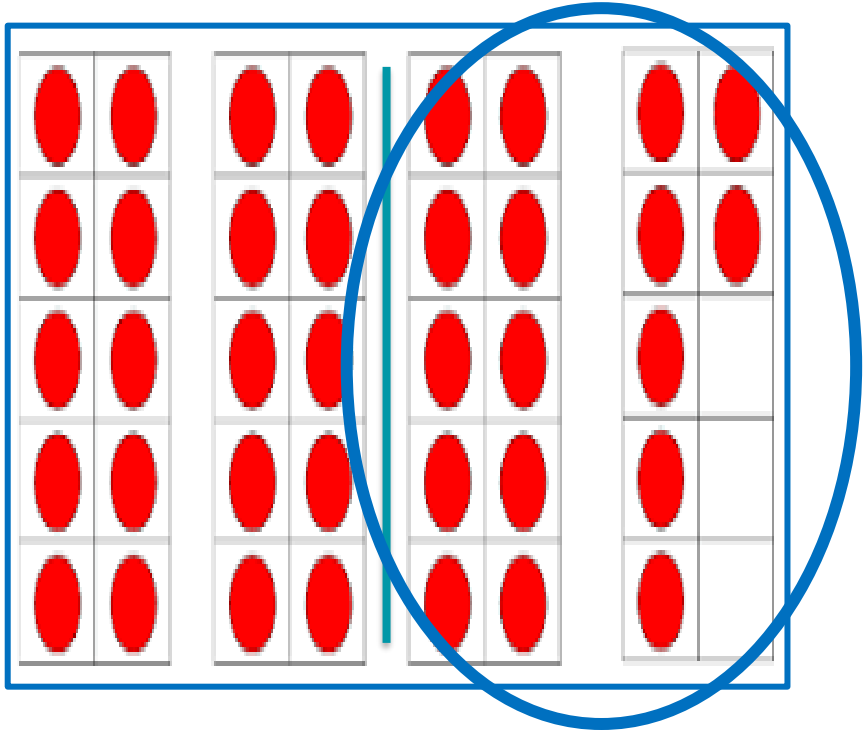

Cw Do in Note book

Exercise

Put the sign '=' or '≠'.

(a) 12 ≠ 17

(b) 33 = 33

(c) 57 ≠ 51

(d) 70 ≠ 80

(e) 64 ≠ 44

(f) 92 = 92

SUB	HOME ASSIGNMENT
Mathematics	Practice book page 21

LEARNING OUTCOME :

The learner learns the concept equal and unequal.

THANKING YOU

ODM EDUCATIONAL GROUP