SESSION :5
CLASS : I
SUBJECT : MATHEMATICS
CHAPTER NUMBER: 12,13 AND 15
CHAPTER NAME : GEOMETRY,DATA HANDLING AND MONEY
SUBTOPIC : REVISION WORK 4

Website: www.odmegroup.org
Email: info@odmps.org
Toll Free: 1800 120 2316
Sishu Vihar, Infocity Road, Patia, Bhubaneswar- 751024

ODM EDUCATIONAL GROUP
Changing your Tomorrow

LEARNING OBJECTIVE :

- Enable the learners to practice for Annual Assessment.

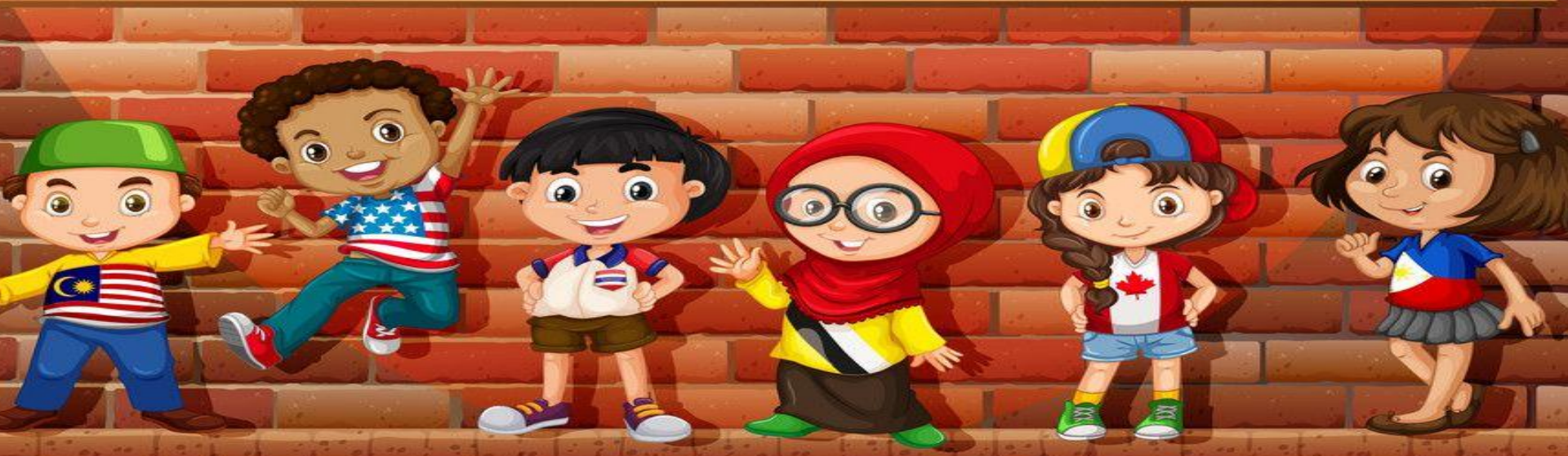

REVISION WORK 4

Q1.Write ‘T’ for true and ‘F’ for false

a)A square has 4 sides and 4 corners. ___T___

b) Coins are made of paper. ___F___.

c) A circle is round in shape. ___T___.

d) 1 rupee = 10 paise. ___F___

e) The symbol of rupee is ₹. ___T___

Q2)Solve and answer.

a)

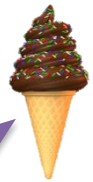

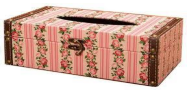

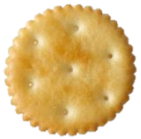

Match the following.

Cuboid

Circle

Cone

ODM EDUCATIONAL GROUP
Changing your Tomorrow

b)

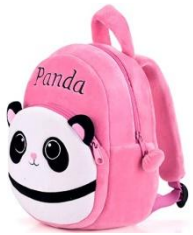

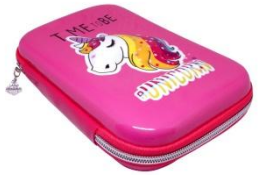

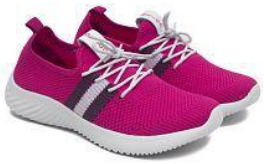

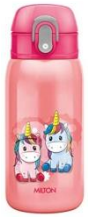

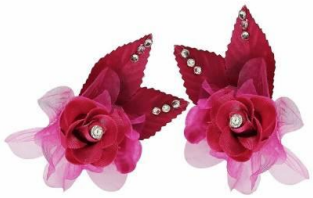

Rita has ₹150 . Which 2 items can she buy?

Bag ₹ 100	Pencil box ₹ 20	Shoes ₹ 200	Bottle ₹ 50	Hair clips ₹ 70

Name of the item	Price ₹
Bag	100
Water bottle	50
Total price	150

Is it good to save money? Yes

c. The following is the data collection of bananas eaten in 5 days.(1 ☆ = 1 banana)

Days	Number of bananas eaten
Sunday	☆
Monday	☆ ☆ ☆
Tuesday	☆ ☆
Wednesday	☆ ☆ ☆ ☆
Thursday	☆ ☆ ☆ ☆ ☆

i) Which day most bananas eaten?

Ans: Thursday

ii) Which day least bananas eaten?

Ans: Sunday

iii) Total bananas eaten in 5 days?

Ans: 15

Q3)Activity on multiplication tables.

Multiply, colour and write the correct answer.

6 x 9=__ 54

8 x 5=__ 40

9 x 8=__ 72

72 54 36

40 45 49

98 63 72

https://www.liveworksheets.com/se1237880ke

Geometry

SUB	HOME ASSIGNMENT
Mathematics	Practice chapters 12, 13 and 15 for Annual Assessment

LEARNING OUTCOME :

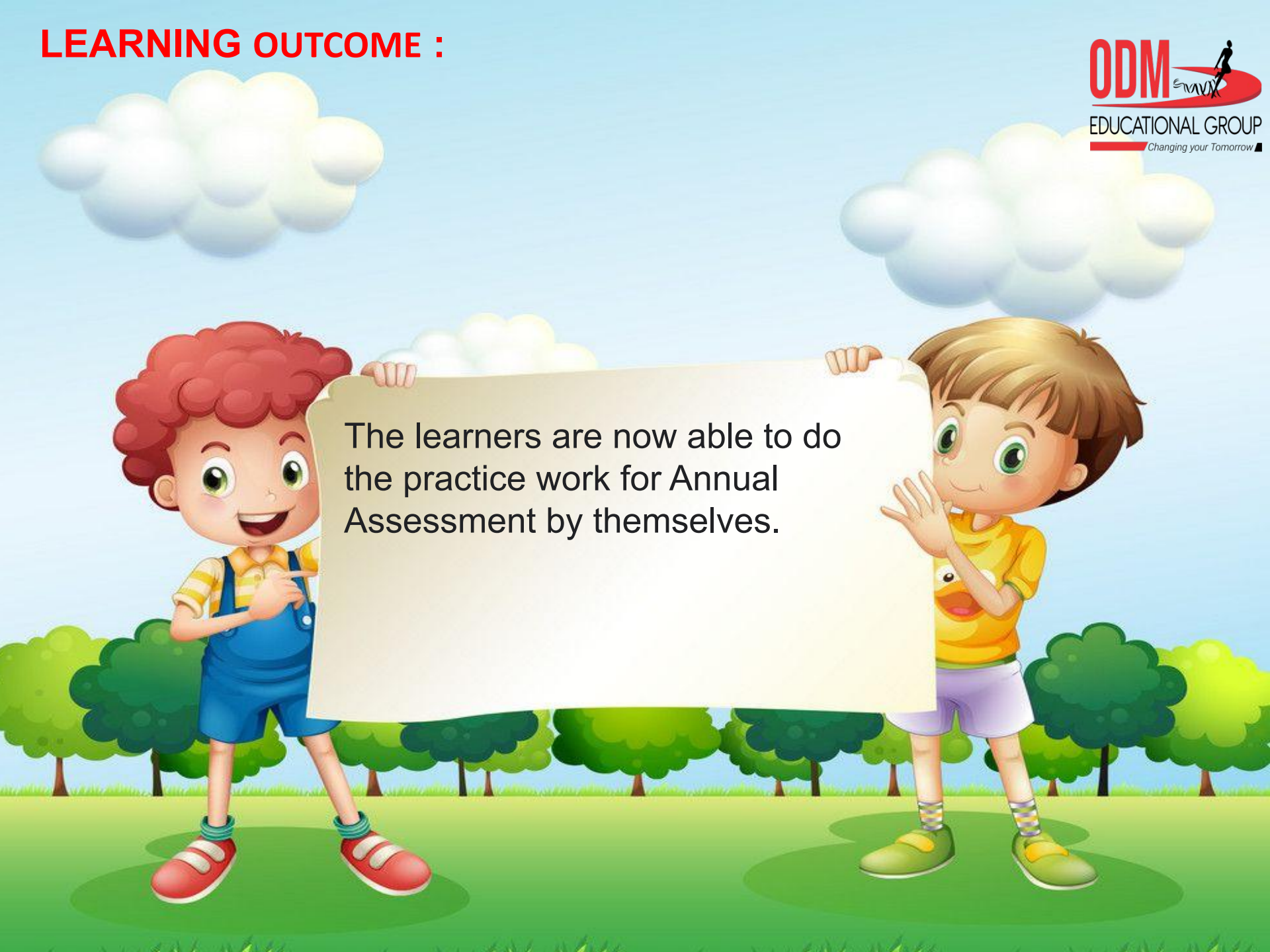

The learners are now able to do the practice work for Annual Assessment by themselves.

ODM EDUCATIONAL GROUP
Changing your Tomorrow

THANKING YOU

ODM EDUCATIONAL GROUP