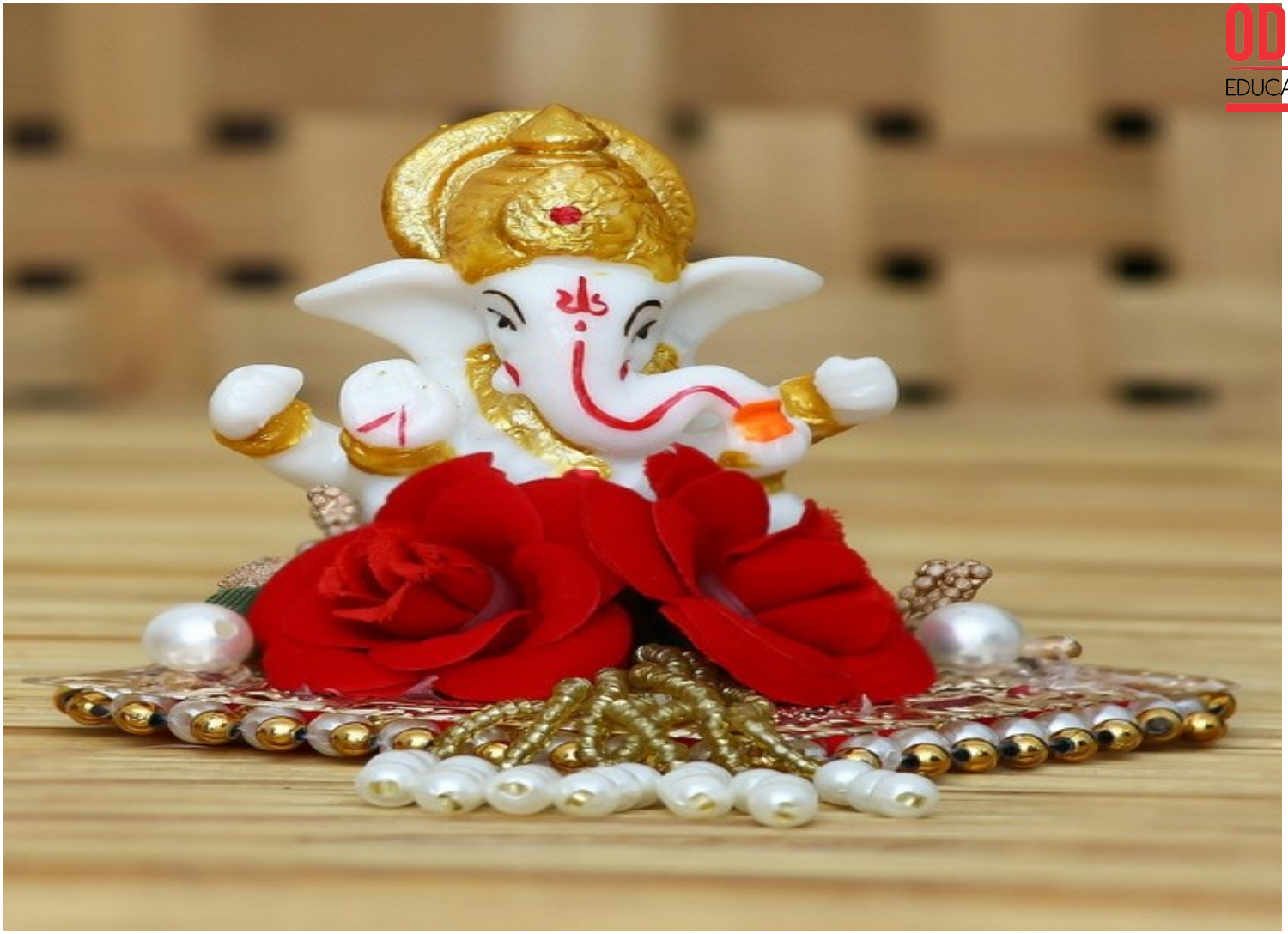

ODM EDUCATIONAL GROUP
Changing your Tomorrow

ODM EDUCATIONAL GROUP
Changing your Tomorrow

CLASS : 2
SESSION NO : 5
SUBJECT : MATHEMATICS
TOPIC: CH-13 TIME AND MULTIPLICATION TABLES 9-15
SUB TOPIC:REVISION WORK - 4.

Website: www.odmegroup.org
Email: info@odmps.org
Toll Free: 1800 120 2316
Sishu Vihar, Infocity Road, Patia, Bhubaneswar- 751024

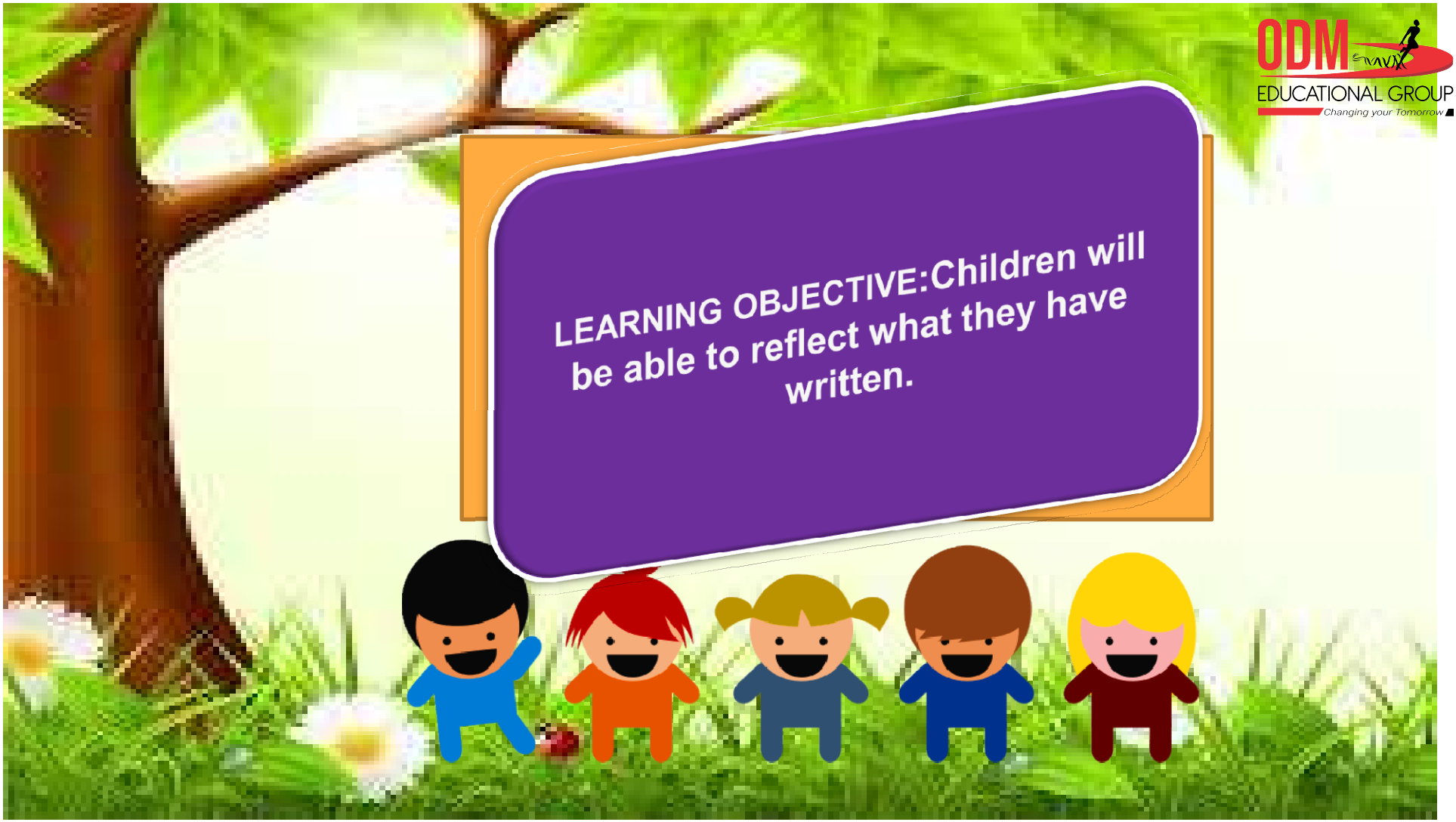
ODM
EDUCATIONAL GROUP
Changing your Tomorrow
LEARNING OBJECTIVE:Children will be able to reflect what they have written.

ODM EDUCATIONAL GROUP
Changing your Tomorrow

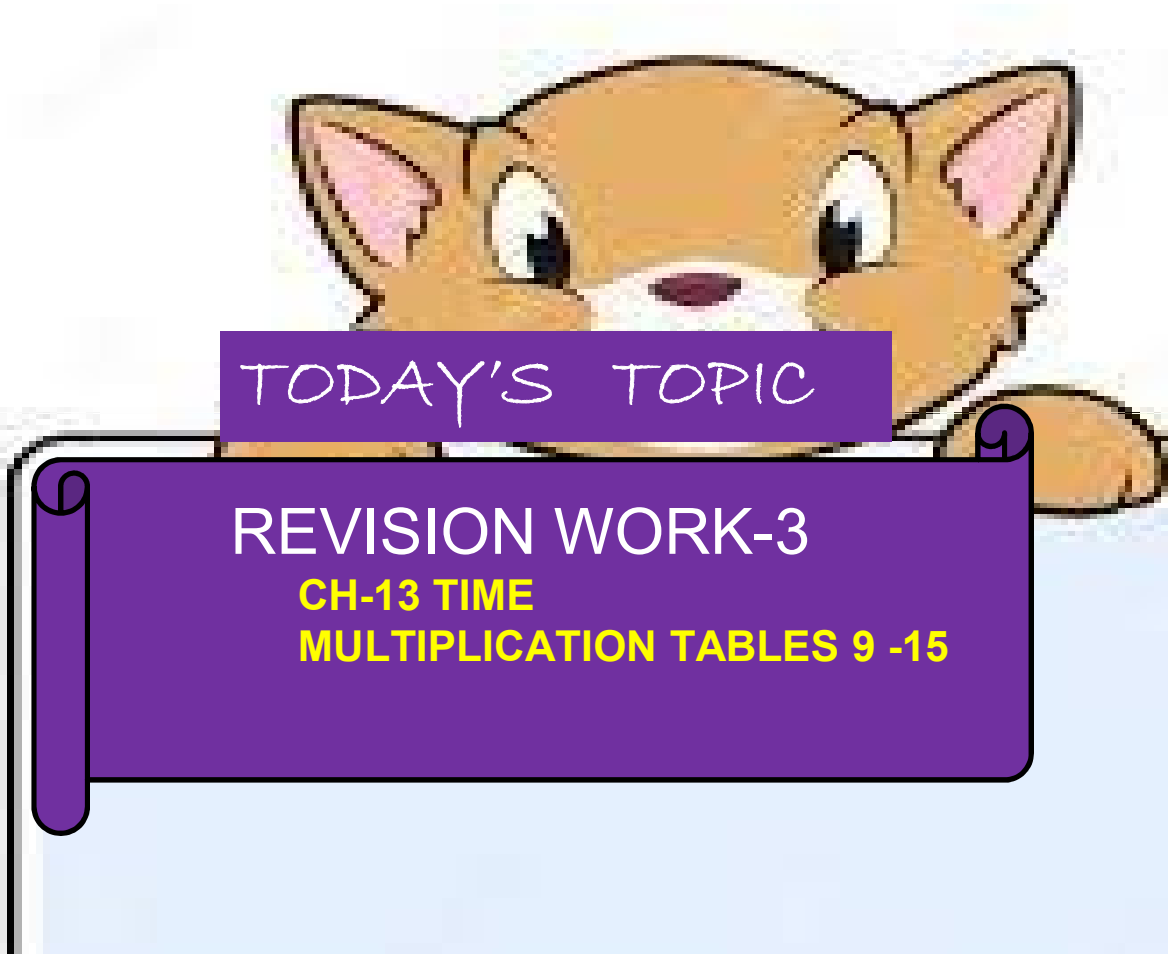

TODAY'S TOPIC

REVISION WORK-3

CH-13 TIME

MULTIPLICATION TABLES 9 -15

REVISION WORK-4

1.Do as directed.

a. Choose the correct answer and fill in the blanks.

i.There are 7 days in a week.

i.6 ii. 7 iii. 8

ii.February comes between January and March.

i.January ii. April iii. December

iii.The shorter hand is the hour hand.

i.hour ii. minute

a.Draw the hands according to the given time.

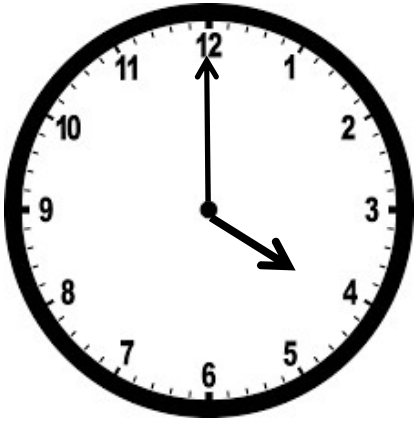

4 o’clock

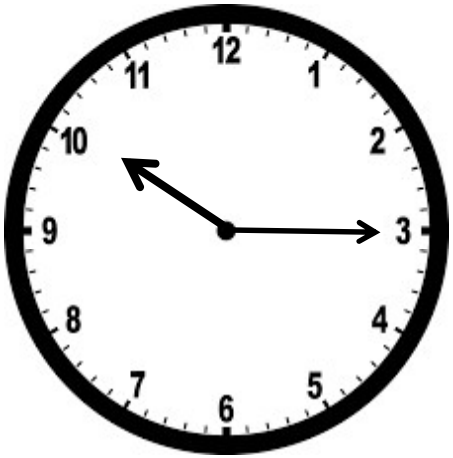

Quarter past 10

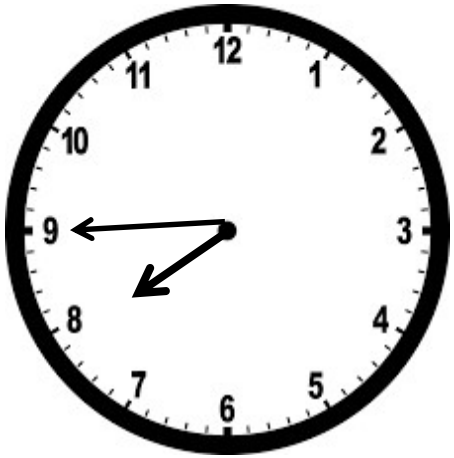

Quarter to 8

b.Write the time shown by each clock .

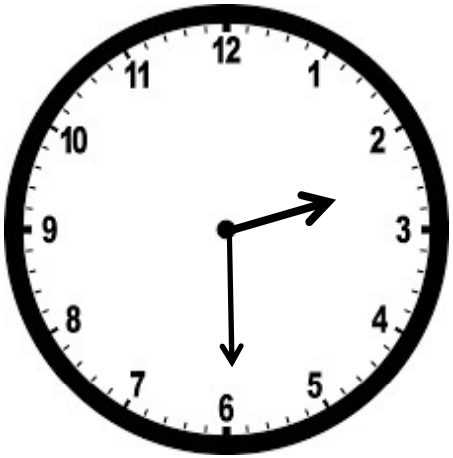

Half past 2
or 2:30

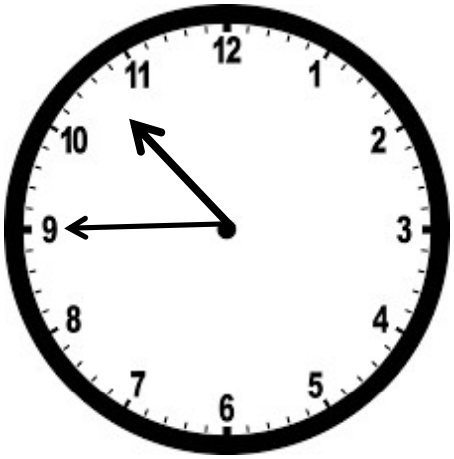

Quarter to 11
or 10:45

c.Calculate the time and fill in the blanks.

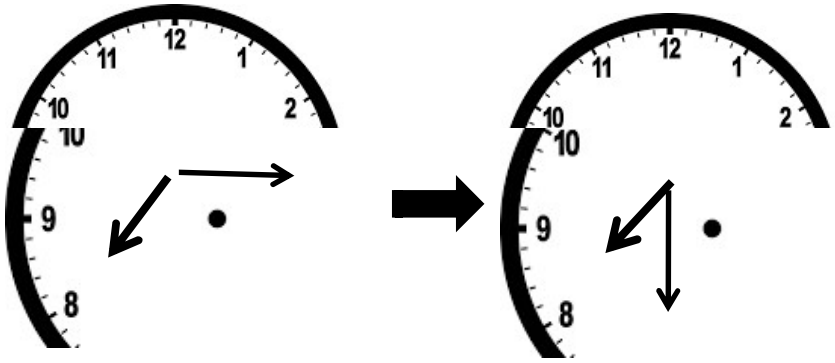

Rohit starts doing his English homework at 7:15 am in the morning. He completes it in 15 minutes.What time is it when he finished his homework?

7:15

7:30

ACTIVITY

Find out and colour the correct product from the given grid.

9x5= **45**

12x3= **36**

15x6= **90**

13x2= **26**

14x10= **140**

		56	**48**
80	**40**		**30**
25	**56**		

ODM EDUCATIONAL GROUP
Changing your Tomorrow

SUB	HOME ASSIGNMENT
Mathematics	_____

Expected learning outcome:Children are able to **reflect what they have written.**

ODM EDUCATIONAL GROUP
Changing your Tomorrow

THANKING YOU

ODM EDUCATIONAL GROUP