ODM EDUCATIONAL GROUP
Changing your Tomorrow

**CLASS : I**
**SUBJECT : MATHEMATICS**
**CHAPTER NUMBER: 12**
**CHAPTER NAME : GEOMETRY**
**SUBTOPIC : PLANE SHAPES(BOOK PAGE 114 )**



Website: www.odmegroup.org
Email: info@odmps.org
Toll Free: 1800 120 2316
Sishu Vihar, Infocity Road, Patia, Bhubaneswar- 751024

# CHAPTER- 12
# GEOMETRY

## TODAY'S TOPIC:

- RECTANGLE
- SQUARE
- CIRCLE
- TRIANGLE

# Let’s have a recap QUIZ TIME

CHOOSE THE CORRECT OPTION.

IF YOU CLICK ON THE CORRECT OPTION IT WILL SHOW YOU **GREAT JOB**

AND

IF YOU CLICK ON THE WRONG OPTION IT WILL SHOW YOU **TRY AGAIN.**

ODM EDUCATIONAL GROUP
Changing your Tomorrow

choose the correct option

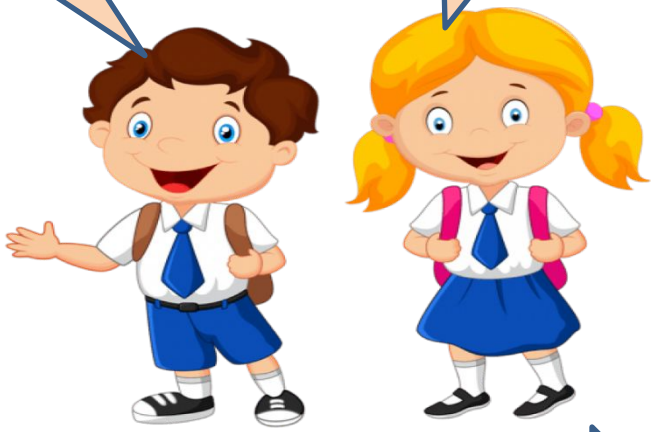

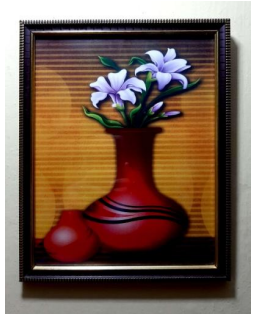

What shape is this ?

rectangle

square

CLICK HERE TO GO NEXT

ODM EDUCATIONAL GROUP
Changing your Tomorrow

choose the correct option

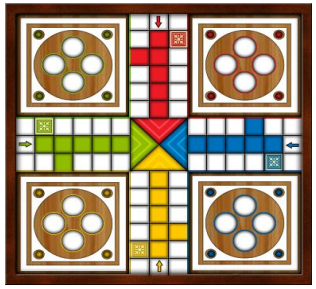

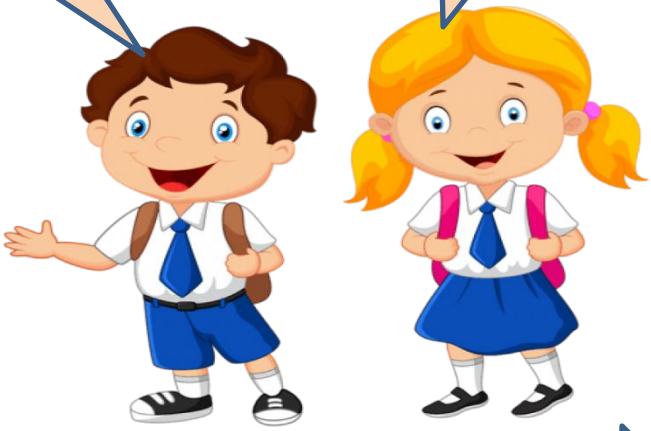

What shape is this ?

circle

square

CLICK HERE TO GO NEXT

ODM EDUCATIONAL GROUP
Changing your Tomorrow

choose the correct option

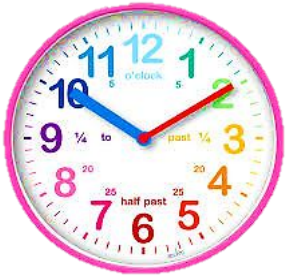

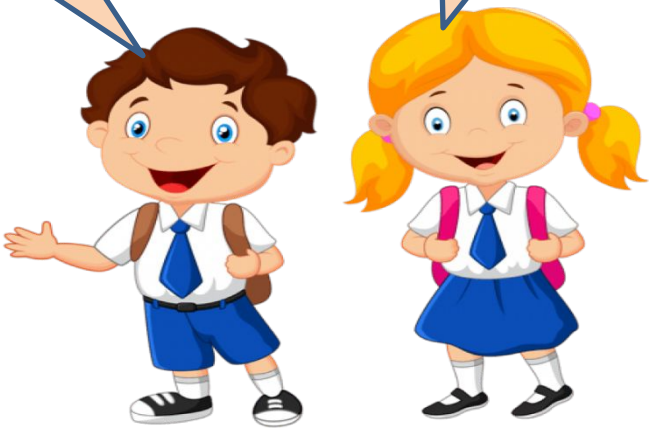

What shape is this ?

circle

triangle

CLICK HERE TO GO NEXT

ODM EDUCATIONAL GROUP
Changing your Tomorrow

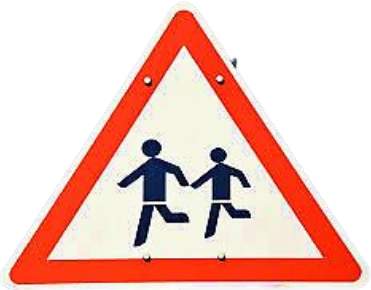

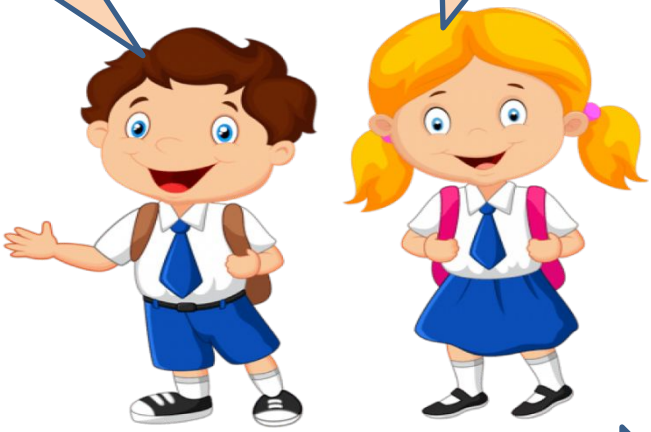

*choose the correct option*

**What shape is this ?**

triangle

rectangle

CLICK HERE TO GO NEXT

# RECTANGLE

## WHAT IS A RECTANGLE ?

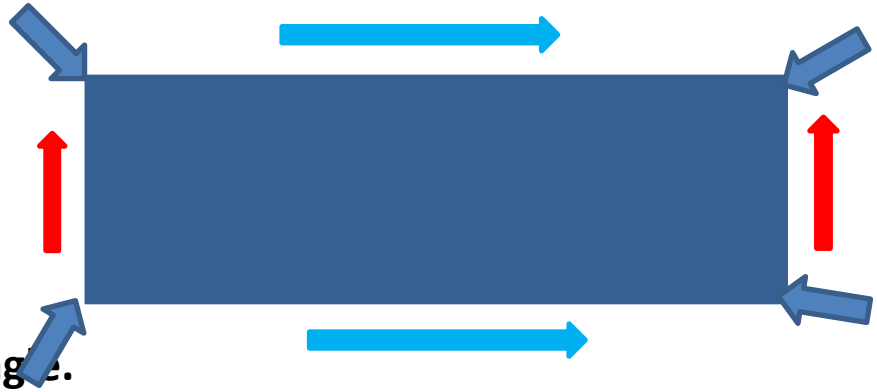

**This is a rectangle.**

**It has 4 sides.**

**It has two short sides and two long sides.**

**It has 4 corners.**

# Tick 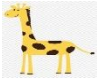 the objects that are rectangles.

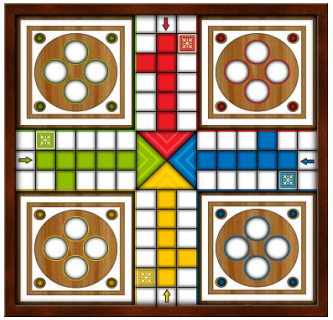

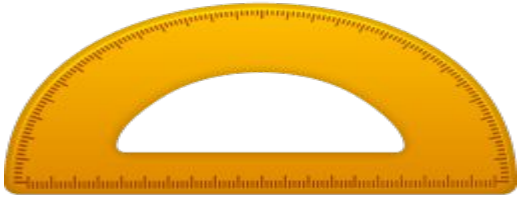

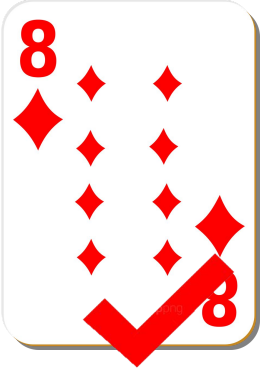


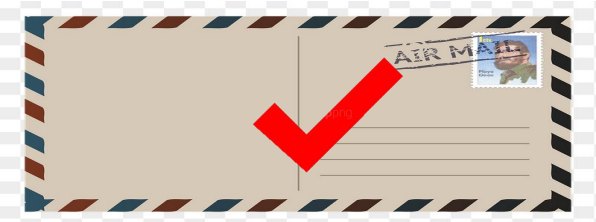


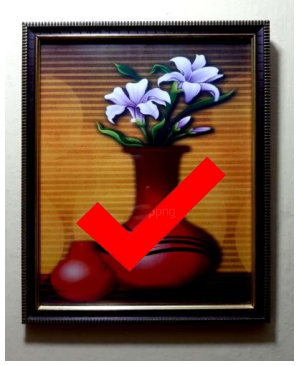

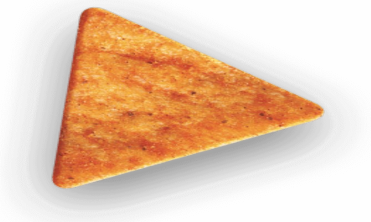

# SQUARE

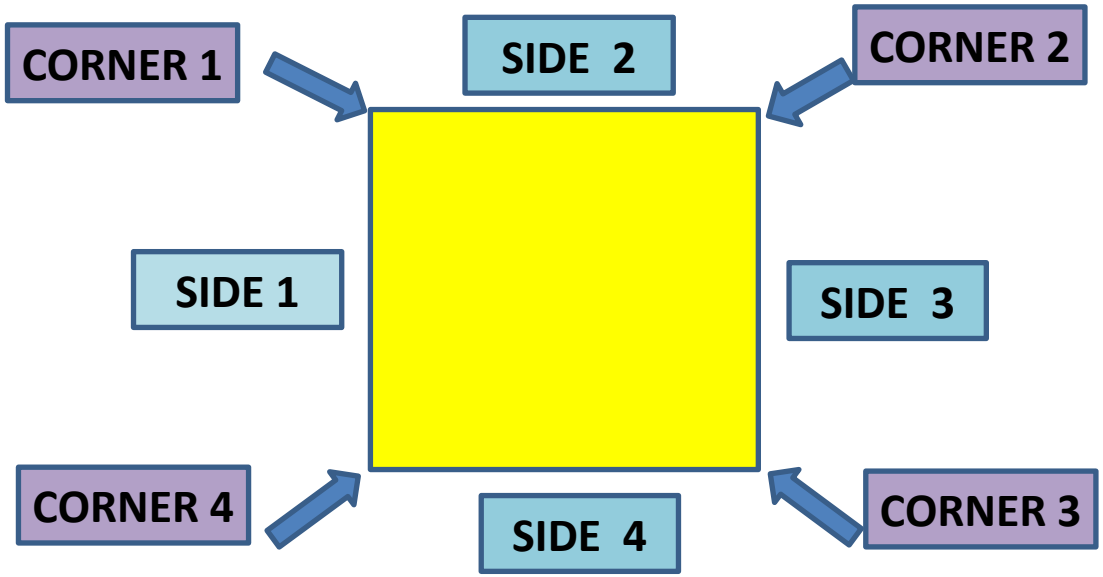


**This is a SQUARE.**

**It has 4 sides.**

**All sides are equal in a square.**

**It has 4 corners.**

# Tick the objects that are SQUARE.

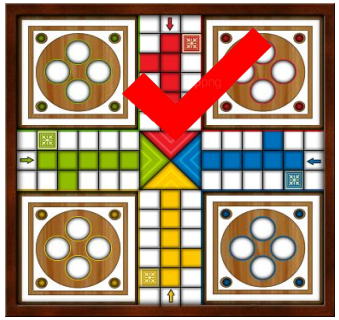

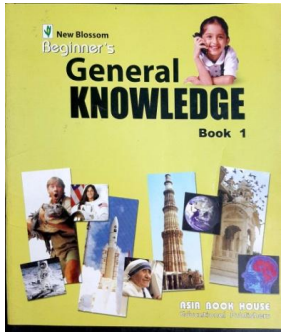


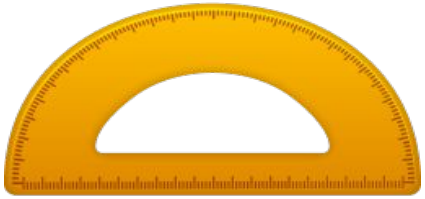

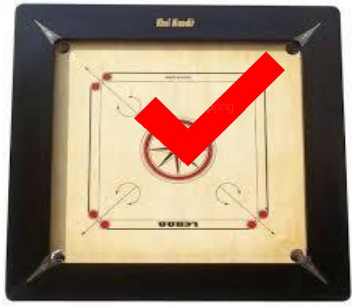

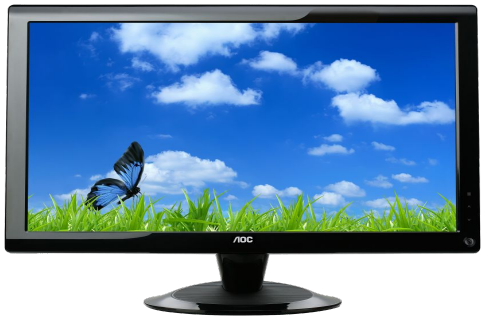


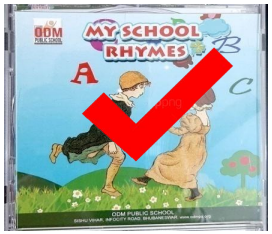


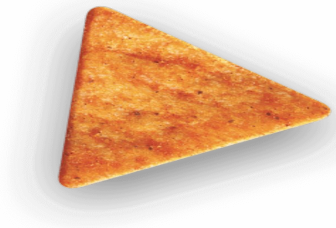

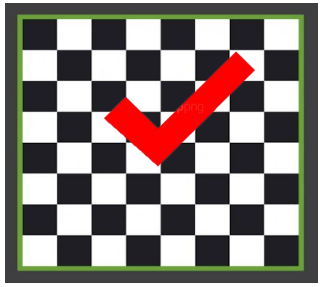

## FUN ACTIVITY

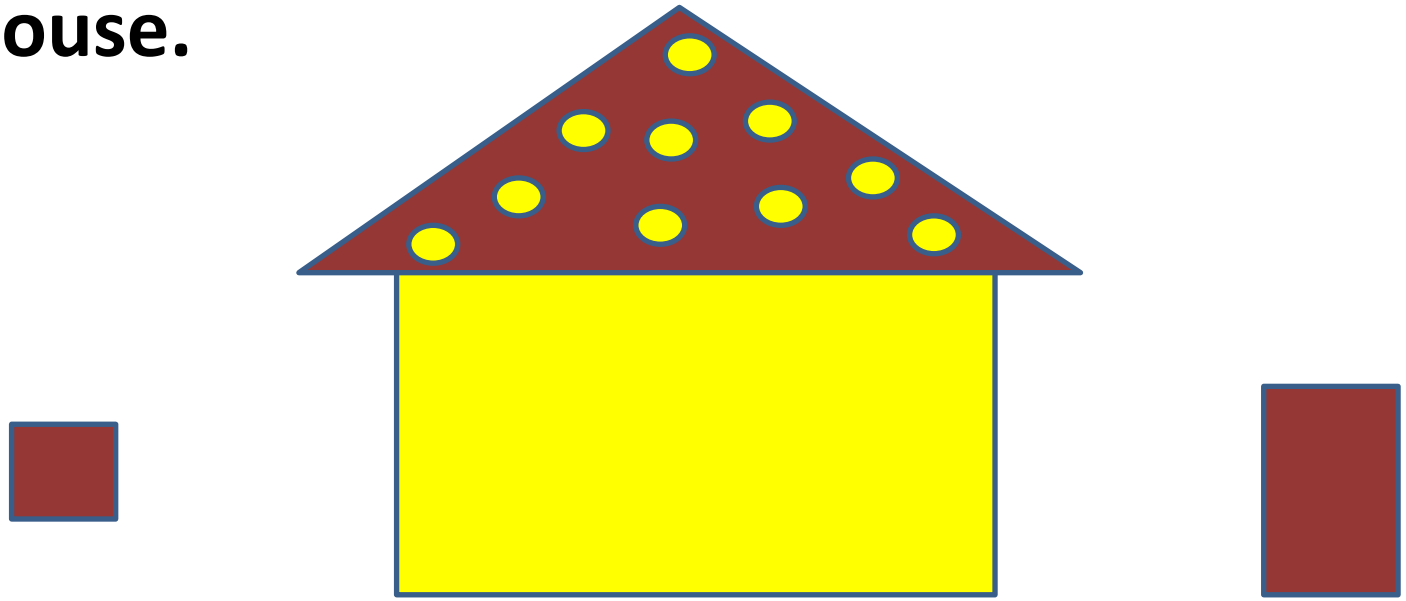

**Find the two missing things in the house and Put the correct shape in the proper place of the house.**

# CIRCLE

## LET’S LEARN MORE ABOUT CIRCLE

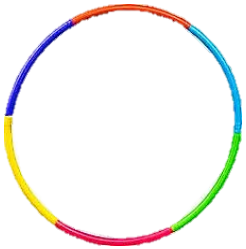

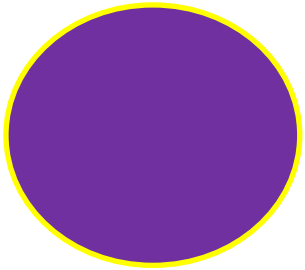

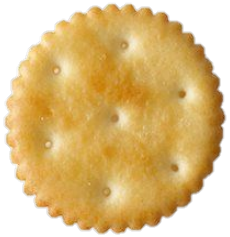

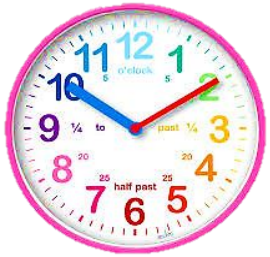

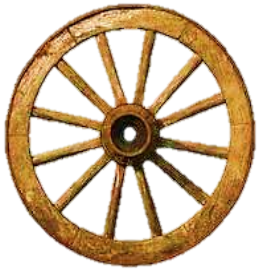

- **This is a circle**
- **It has no sides**
- **It has no corners**
- **It is round.**

**LET’S SEE WHICH OBJECTS LOOK LIKE CIRCLE.**

# NOW IDENTIFY THE CIRCLES ONLY

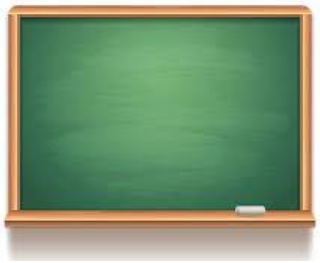

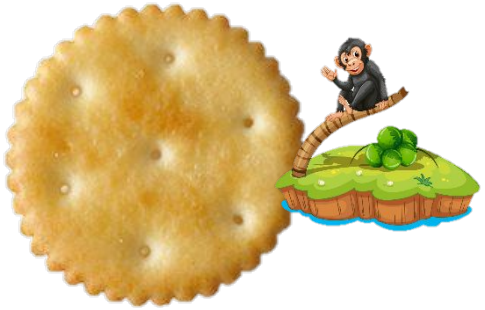

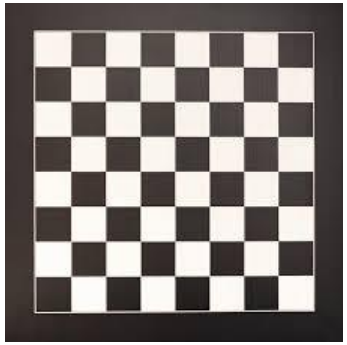

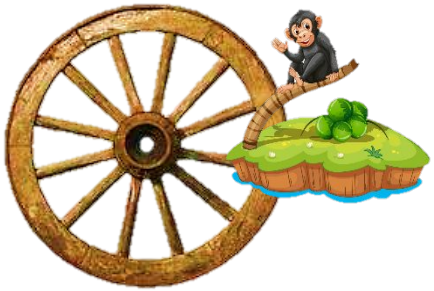

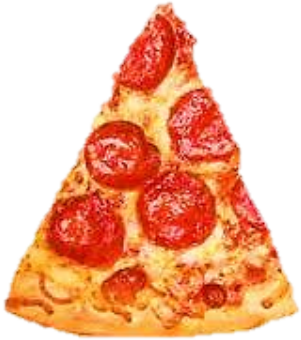

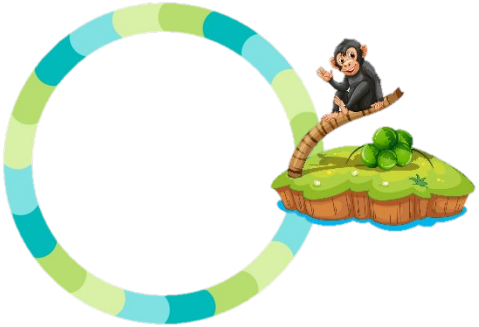

# A FUN ACTIVITY ON CIRCLE

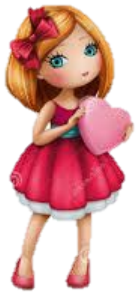

NIMI LIKES BANGLES ,SO
SHE COLLECTS ALL THE OBJECTS WHICH LOOK LIKE BANGLES

NOW TELL WHICH OBJECTS SHE WILL COLLECT?

ODM EDUCATIONAL GROUP
Changing your Tomorrow

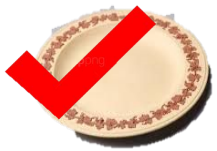
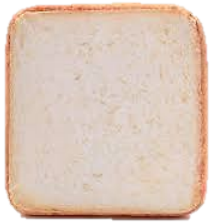
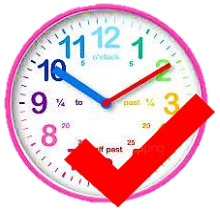
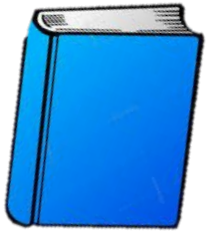
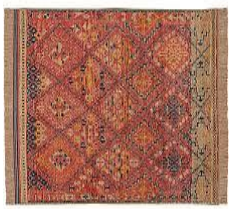
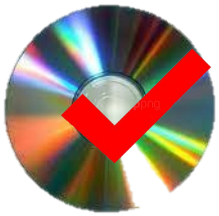
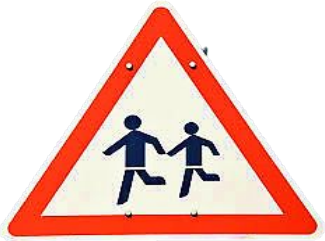
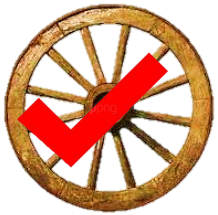
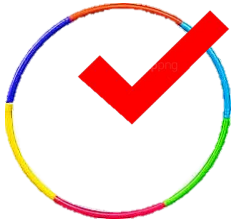
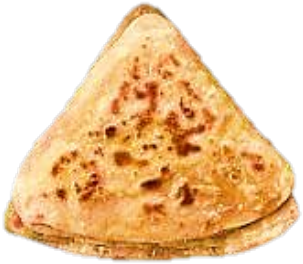
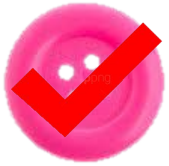
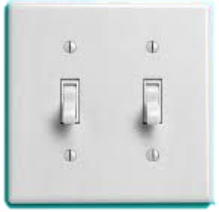

**Draw eyes ,ears and mouth shaped like circles in the face.**

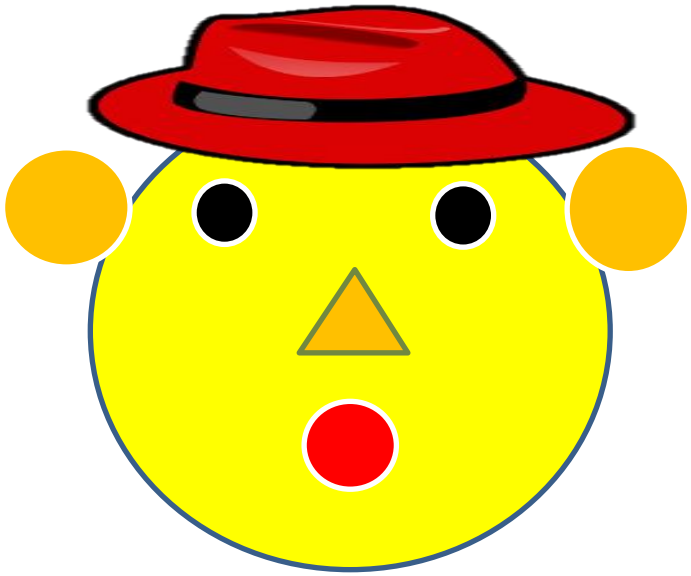

# TRIANGLE

## A TRIANGLE HAS 3 SIDES

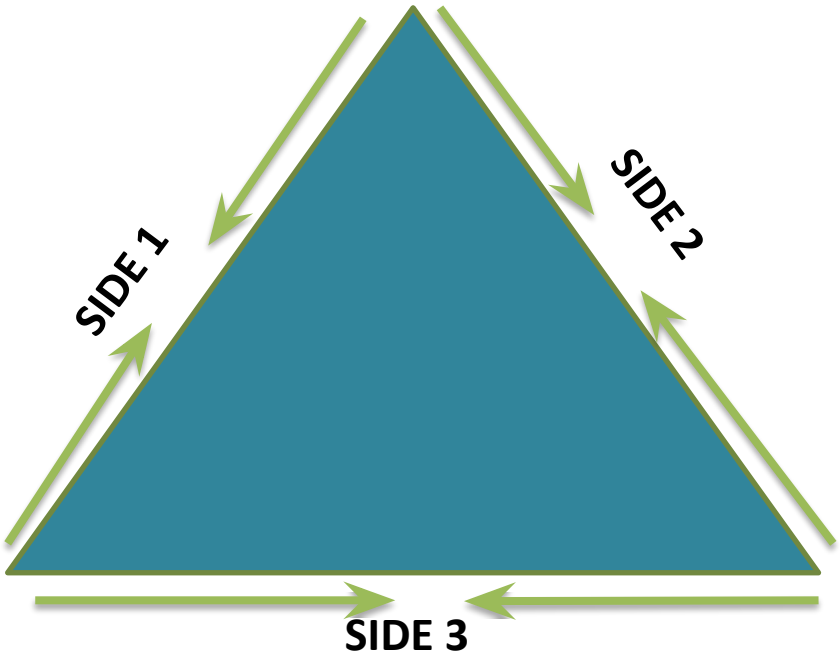

# A TRIANGLE HAS 3 CORNERS

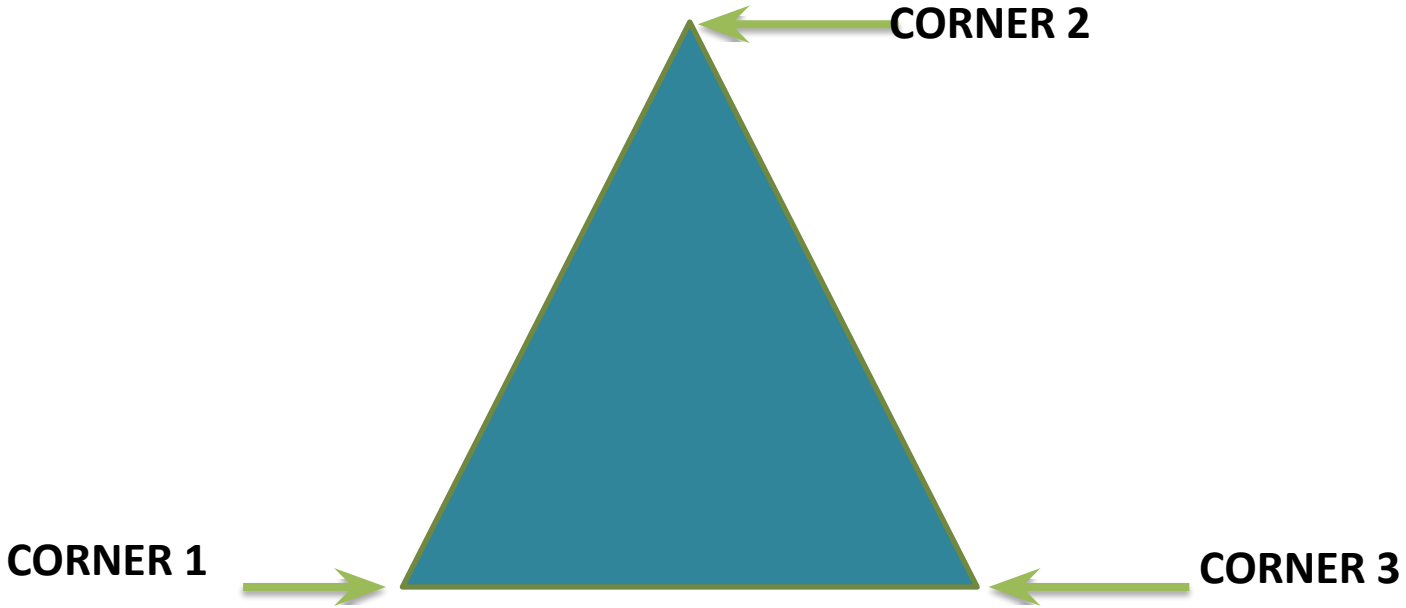


**CORNER IS A POINT WHERE TWO SIDES MEET EACH OTHER**

# LET’S LEARN MORE ABOUT TRIANGLE

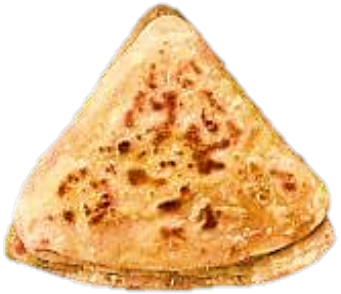

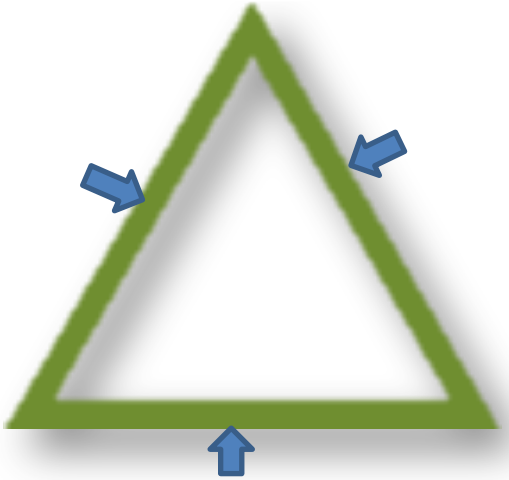

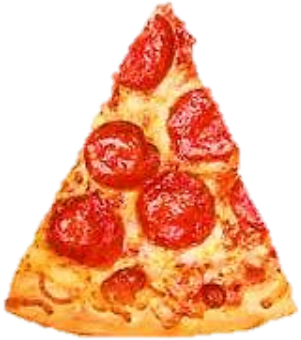

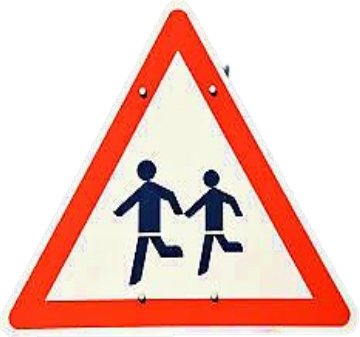

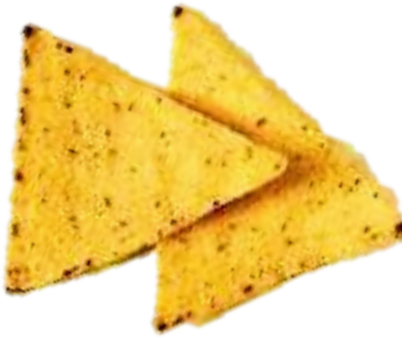

- This is a triangle.
- It has 3 sides .
- It has 3 corners.

# DRAG THE OBJECTS TO THE TRIANGLE

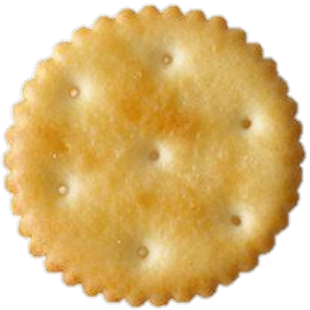

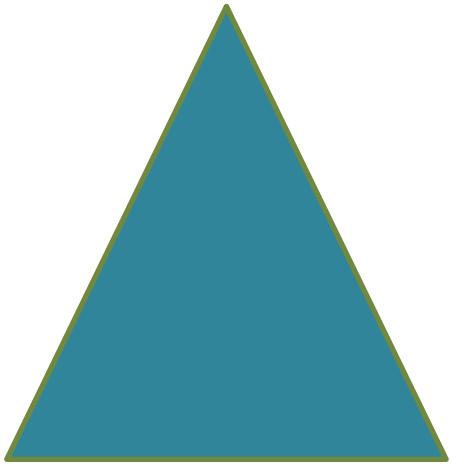

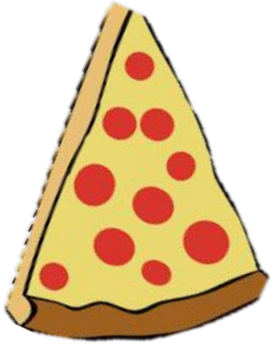

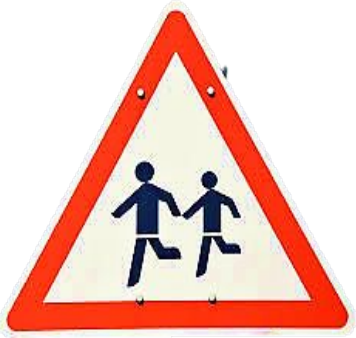

TRIANGLE

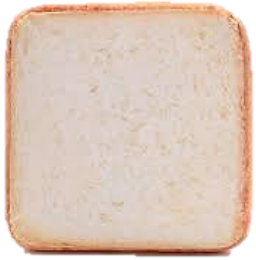

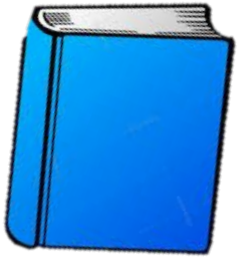

C.W

Date

# TODAY'S CLASS WORK ( IN NOTE BOOK)

ODM EDUCATIONAL GROUP
Changing your Tomorrow

## Exercise

1.

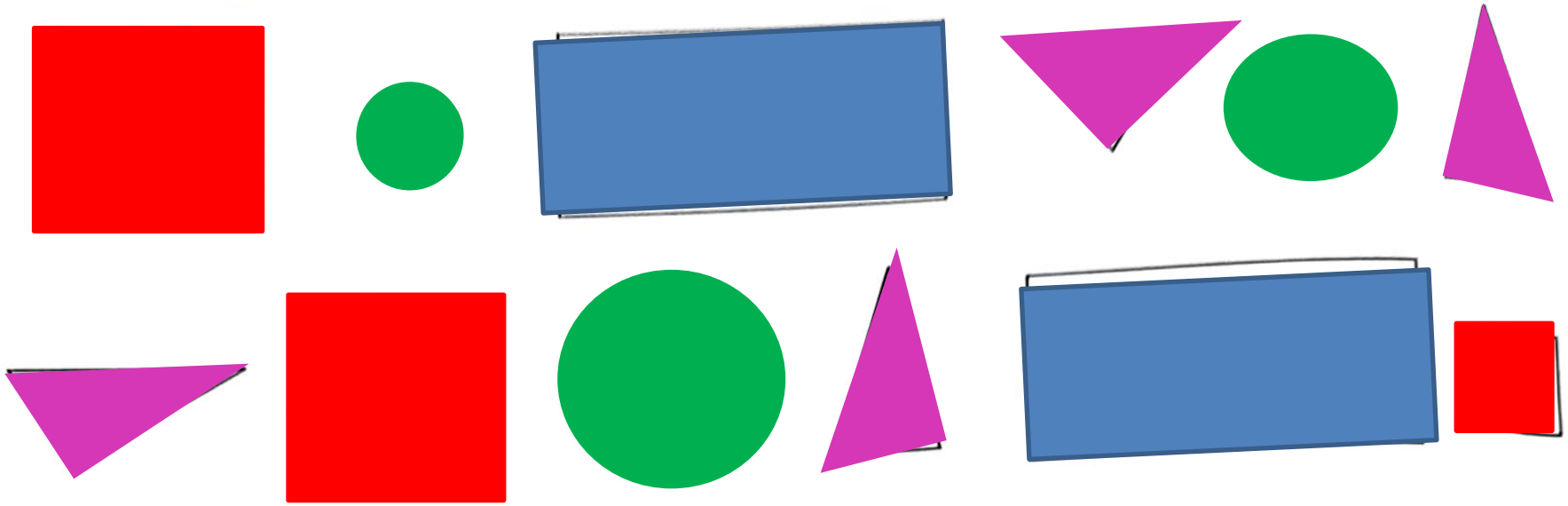

Colour the square with red, rectangle with blue, circle with green and triangle with pink colour.

## 2.

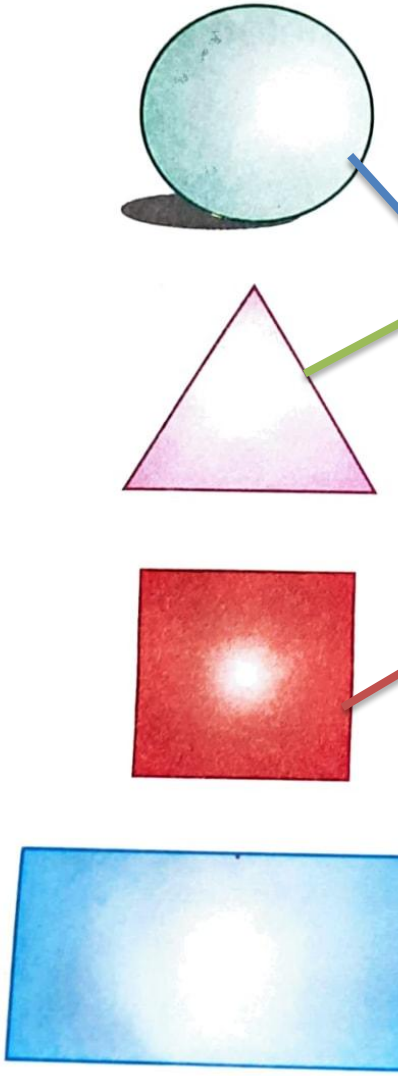

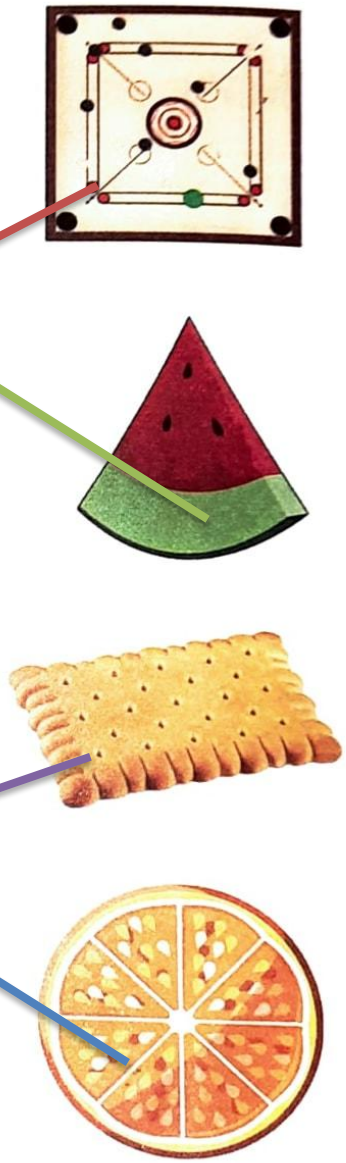

Match the same shapes with their names.

(a) Triangle

(b) Square

(c) Circle

(d) Rectangle

SUB HOME ASSIGNMENT

**Mathematics**

# LEARNING OUTCOME :

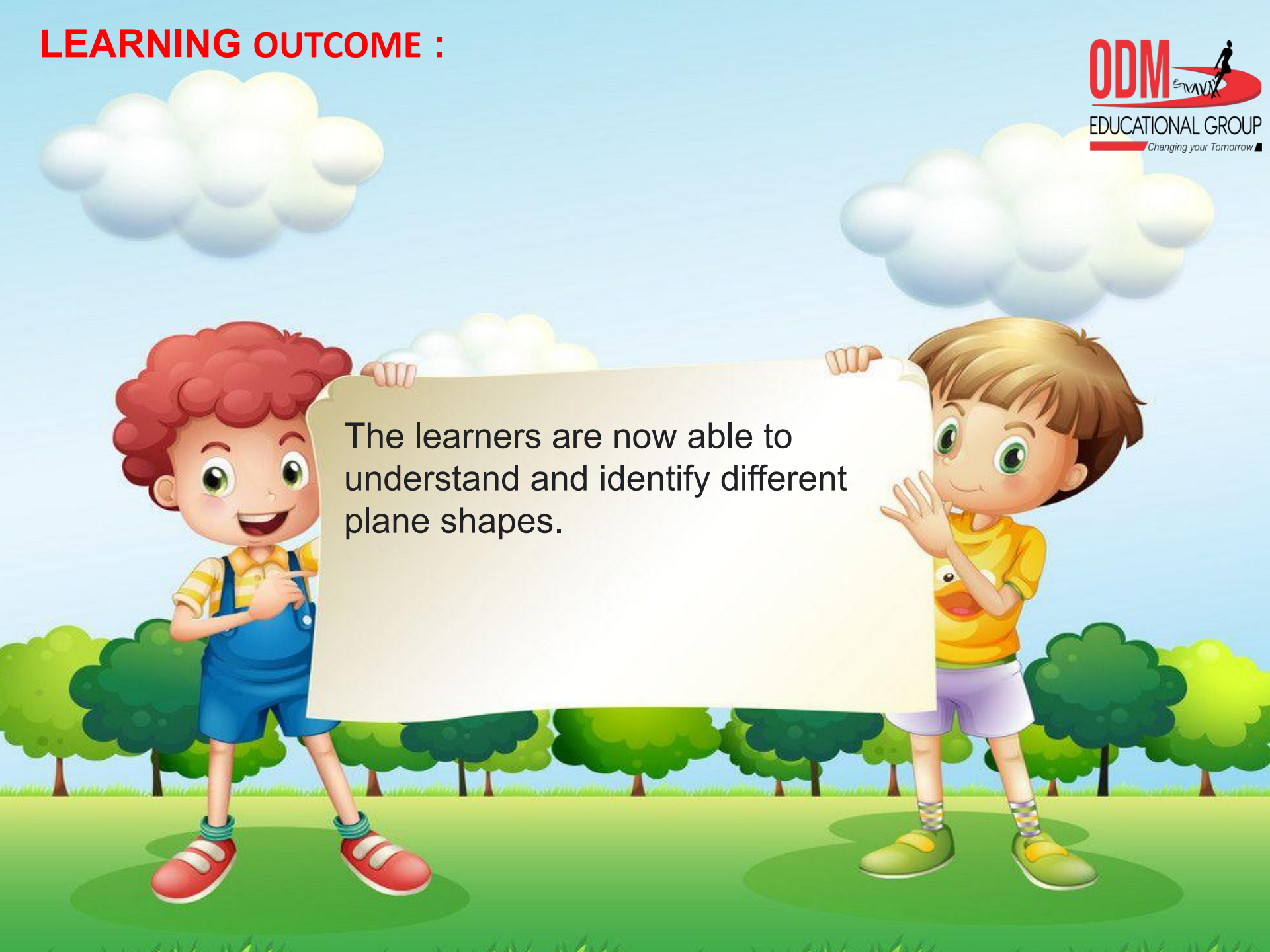

The learners are now able to understand and identify different plane shapes.

ODM EDUCATIONAL GROUP
Changing your Tomorrow

# THANKING YOU

# ODM EDUCATIONAL GROUP