ODM EDUCATIONAL GROUP
Changing your Tomorrow

SESSION : 5
CLASS : I
SUBJECT : EVS
CHAPTER NUMBER: 10
CHAPTER NAME : PLANTS AROUND US
SUBTOPIC : TEXTUAL QUESTIONS- MARK THE SENTENCES AS TRUE OR NOT TRUE, TICK THE CORRECT WORD, WORD GRID.

Website: www.odmegroup.org
Email: info@odmps.org
Toll Free: 1800 120 2316
Sishu Vihar, Infocity Road, Patia, Bhubaneswar- 751024

LEARNING OBJECTIVE :

- Students will be able to think which sentence is true and which is not true and choose the correct word to get the answer.
- They will also be able to solve the word grid.

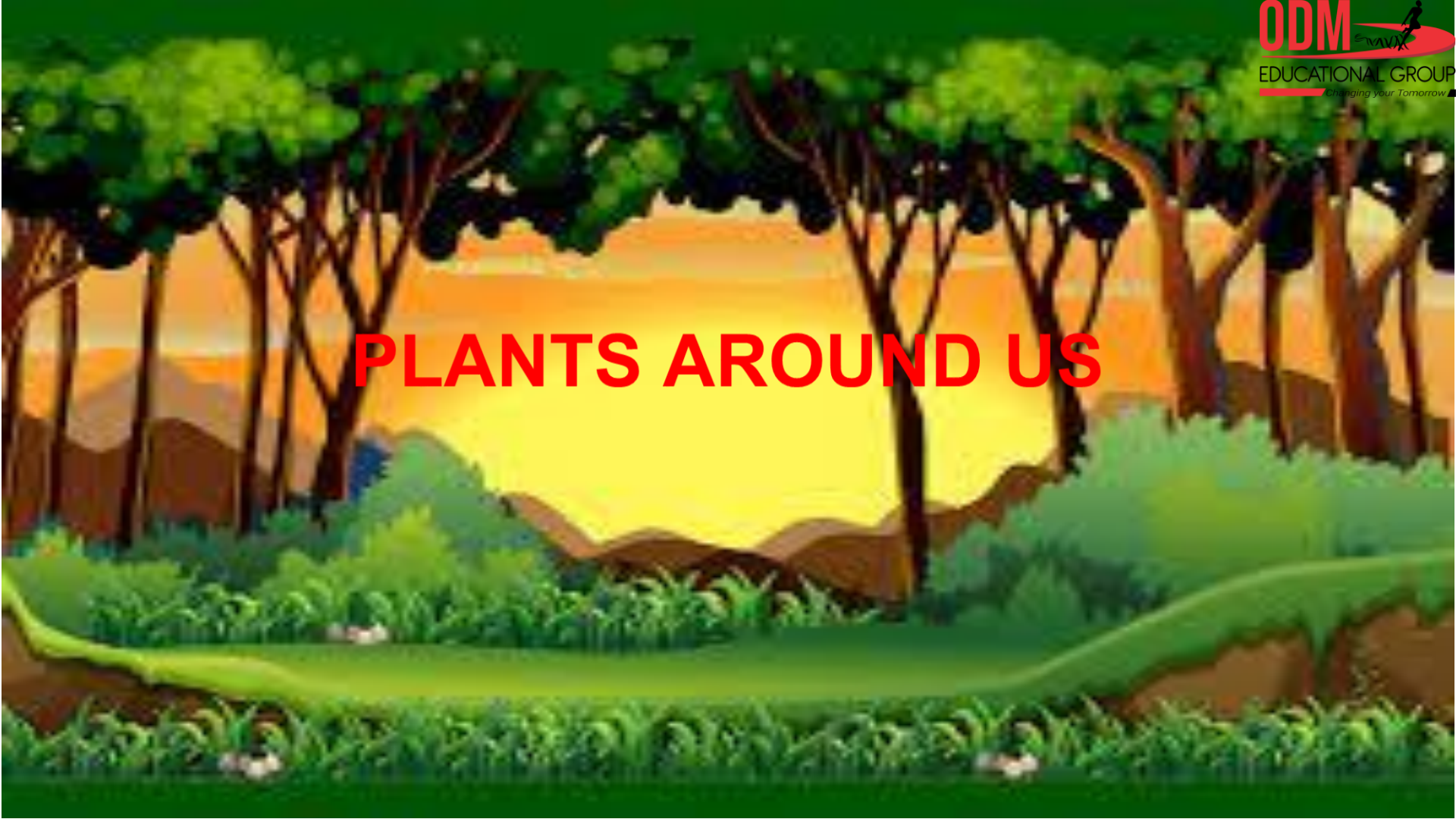

ODM EDUCATIONAL GROUP
Changing your Tomorrow

Activity

Choose the correct word.

PLANTS

PLENTS

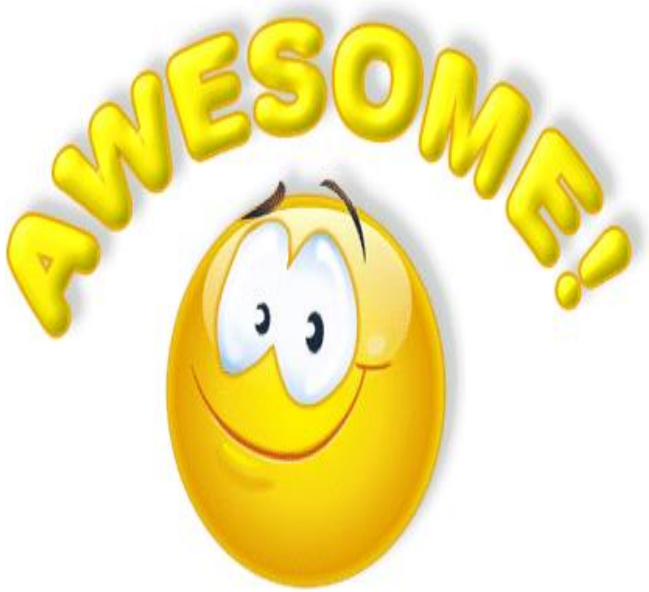

Activity

Choose the correct word.

CACTAS

CACTUS

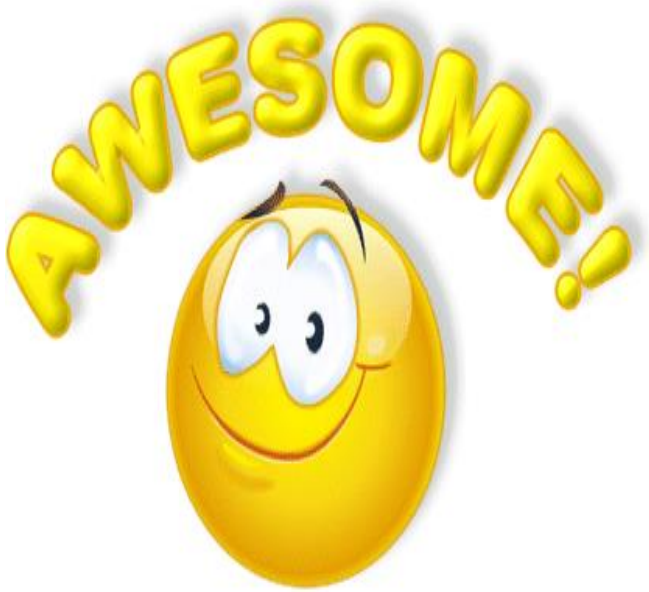

Activity

Choose the correct word.

SHRUBS

SHRABS

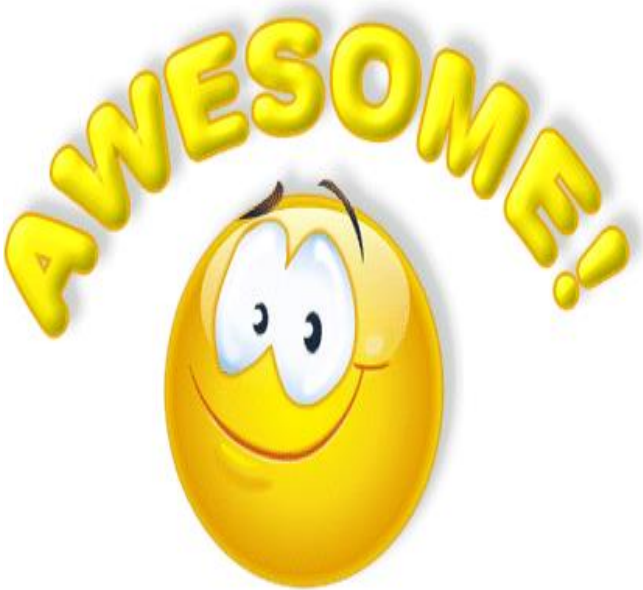

Activity

Choose the correct word.

COTON

COTTON

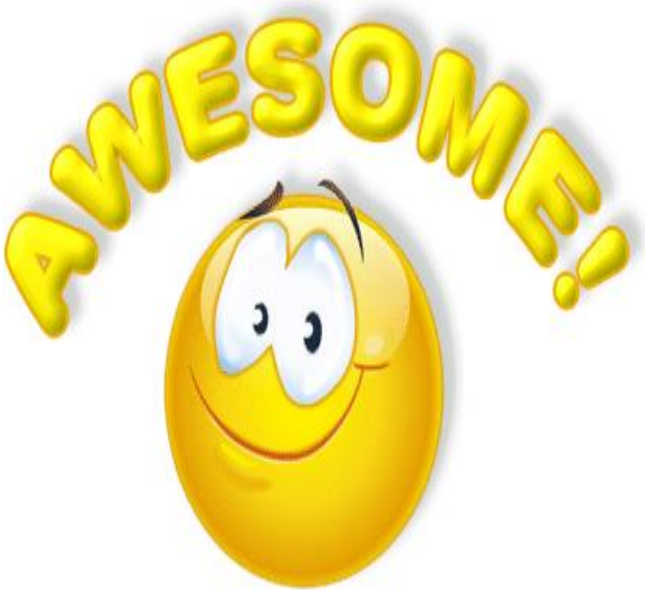

Activity

Choose the correct word.

PUMPKIN

POMPKIN

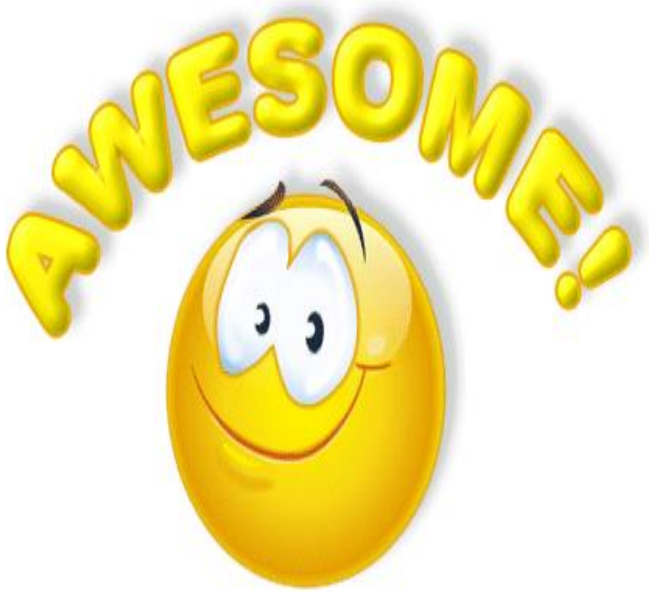

Activity

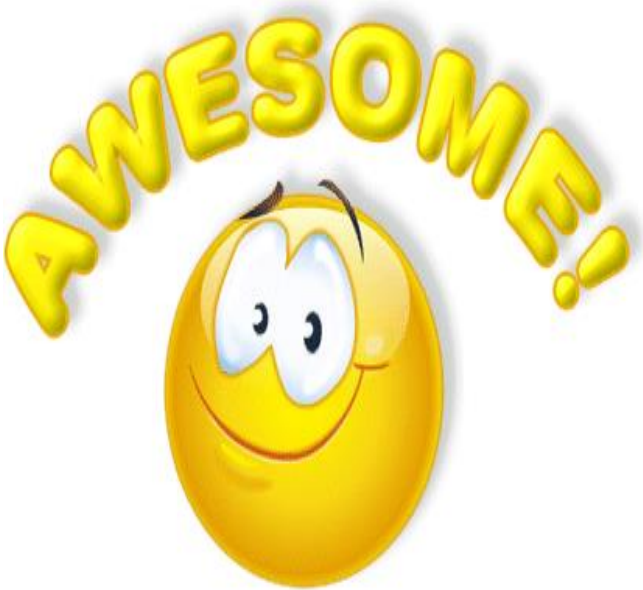

Choose the correct word.

MENT

MENT

Activity

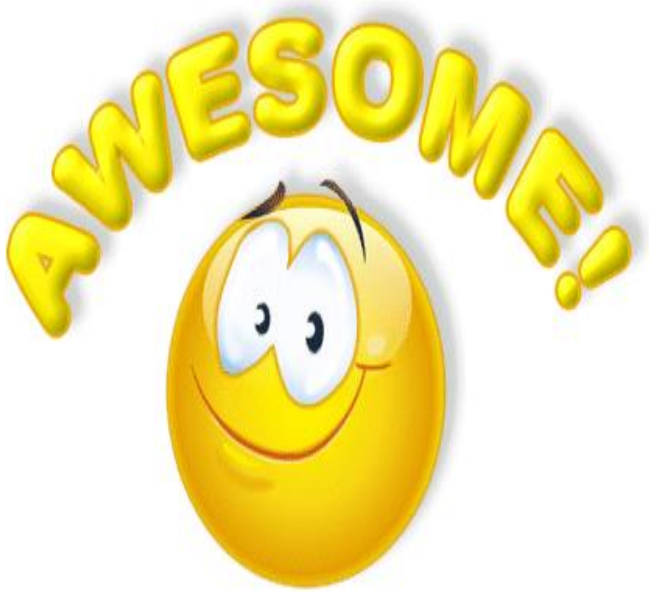

Choose the correct word.

CLIMBER

KLIMBER

Plants grow in hot places

- Some plants grow in hot and dry places like deserts.
- They need less water to grow.
- Example- Cactus

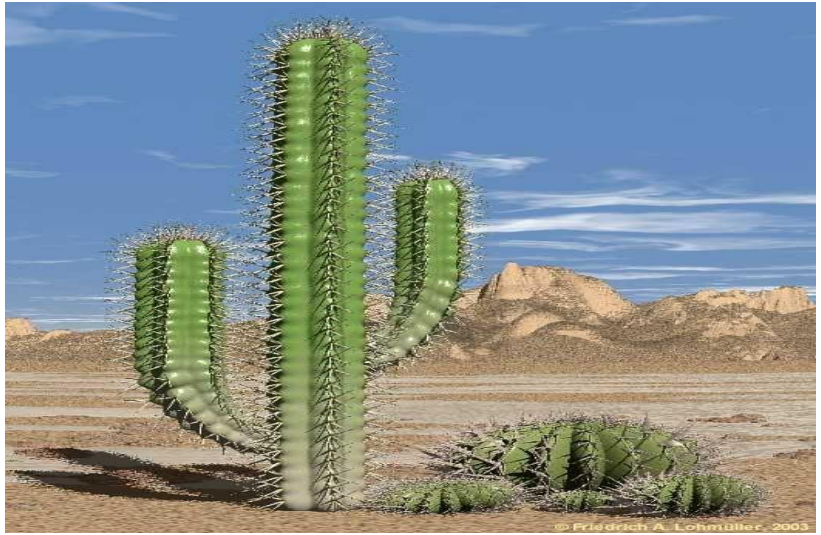

Cactus

Plants grow in cold places

- Some plants grow in the cold places like hills or mountains.
- Example – Fir tree.

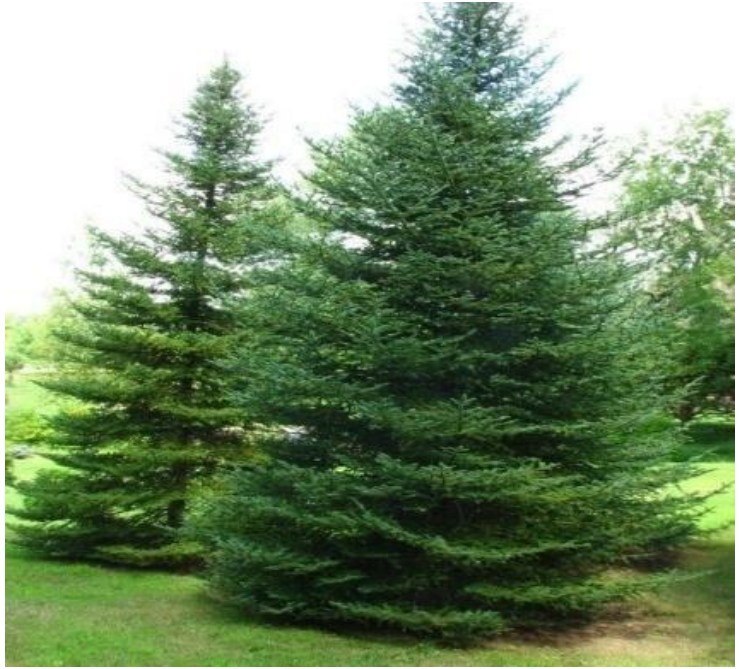

Fir tree

Water plants

- Some plants grow in the water in lakes and ponds.
- Examples — Lotus, Water lily.

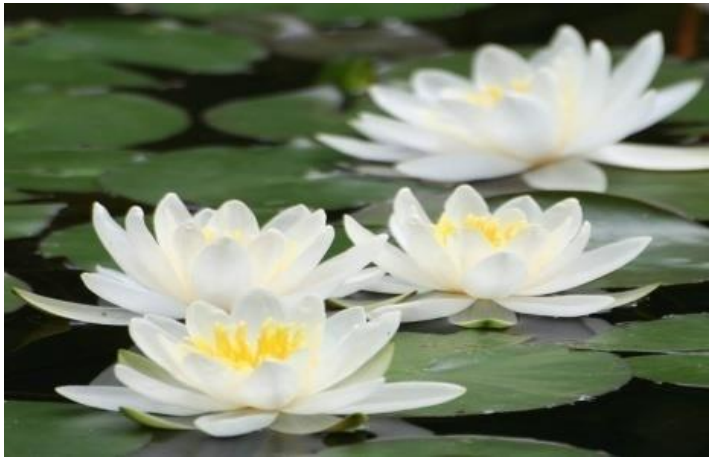

Water lily

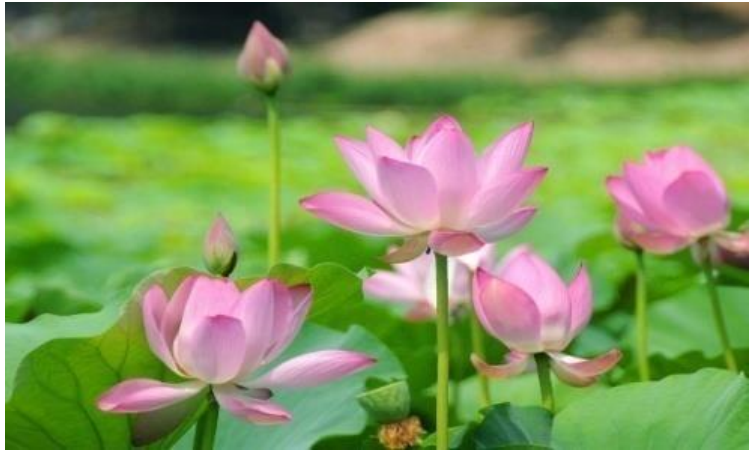

Lotus

C.W

Dt.

Q1.

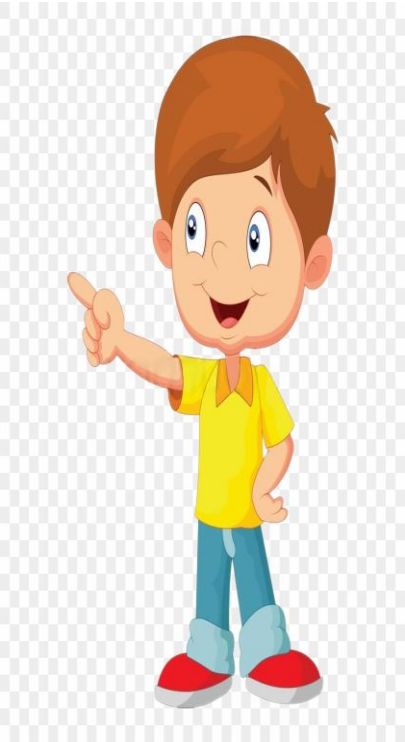

Mark the sentences as true or not true.

1. Big and strong plants are called shrubs. ✗

2. The mango and neem plants are big plants. ✓

3. We find the cactus plant in hilly areas. ✗

4. The mint plant is a herb. ✓

5. The pea plant is a climber. ✓

Q2.

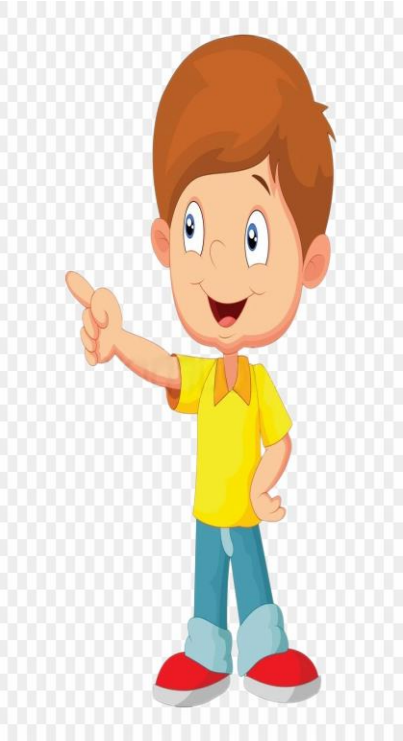

Tick the correct word

1.Herbs are (soft and green/ hard and brown) plants.

2. The (rose plant/ mint plant) is a shrub.

3. The (pea plant/ pumpkin plant) is a creeper.

4. Climbers have (weak/strong) stems.

5. The (cactus/ fir) grows in hilly areas.

Q3. Find the names of these trees in the word grid and circle them.

M	A	N	G	O	J	O	C
X	T	E	T	Z	W	Z	O
Y	Y	E	O	V	E	F	C
Z	O	M	I	U	R	I	O
K	P	O	E	Q	A	L	N
V	L	E	M	O	N	Q	U
C	D	Q	X	Q	Y	L	T
P	E	E	P	A	L	S	R

MANGO

FIR

COCONUT

LEMON

PEEPAL

NEEM

Q3. Find the names of these trees in the word grid and circle them.

M	A	N	G	O	J	O	C
X	T	E	T	Z	W	Z	O
Y	Y	E	O	V	E	F	C
Z	O	M	I	U	R	I	O
K	J	X	K	Y	T	R	N
V	L	E	M	O	N	Q	U
C	D	Q	X	Q	Y	L	T
P	E	E	P	A	L	S	R

MANGO

FIR

COCONUT

LEMON

PEEPAL

NEEM

Home assignment

ODM EDUCATIONAL GROUP
Changing your Tomorrow

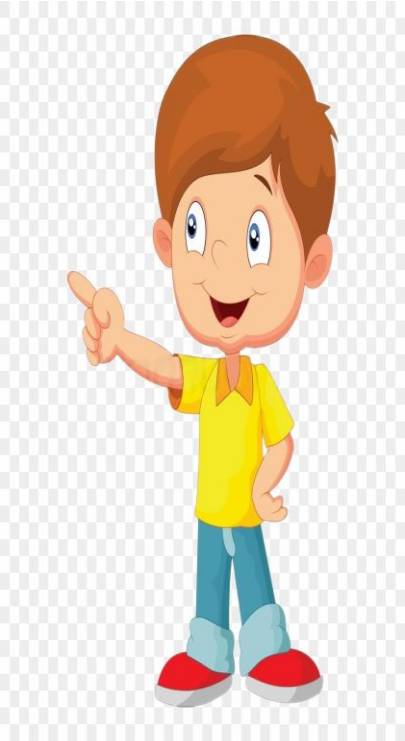

❖ Draw or paste the picture of one plant which grows in hot places, one water plant and one plant which grows in cold places in your notebook and write their names.

LEARNING OUTCOME:

ODM EDUCATIONAL GROUP
Changing your Tomorrow

- Students are able to think about the sentences which are true or not true and choose the correct option to get the answer. They are also able to solve the word grid.

THANKING YOU

ODM EDUCATIONAL GROUP