ODM EDUCATIONAL GROUP
Changing your Tomorrow

CLASS : 2
SESSION NO. : 9
SUBJECT : MATHEMATICS
TOPIC: CH-3 ADDITION
SUB TOPIC:WORD PROBLEMS

Website: www.odmegroup.org
Email: info@odmps.org
Toll Free: **1800 120 2316**
Sishu Vihar, Infocity Road, Patia, Bhubaneswar- 751024

Learning objective:-
Students will be able to solve the problems in their daily life.s.

ODM EDUCATIONAL GROUP
Changing your Tomorrow

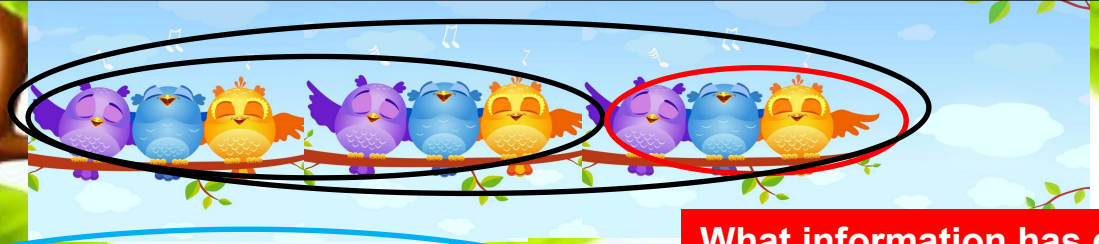

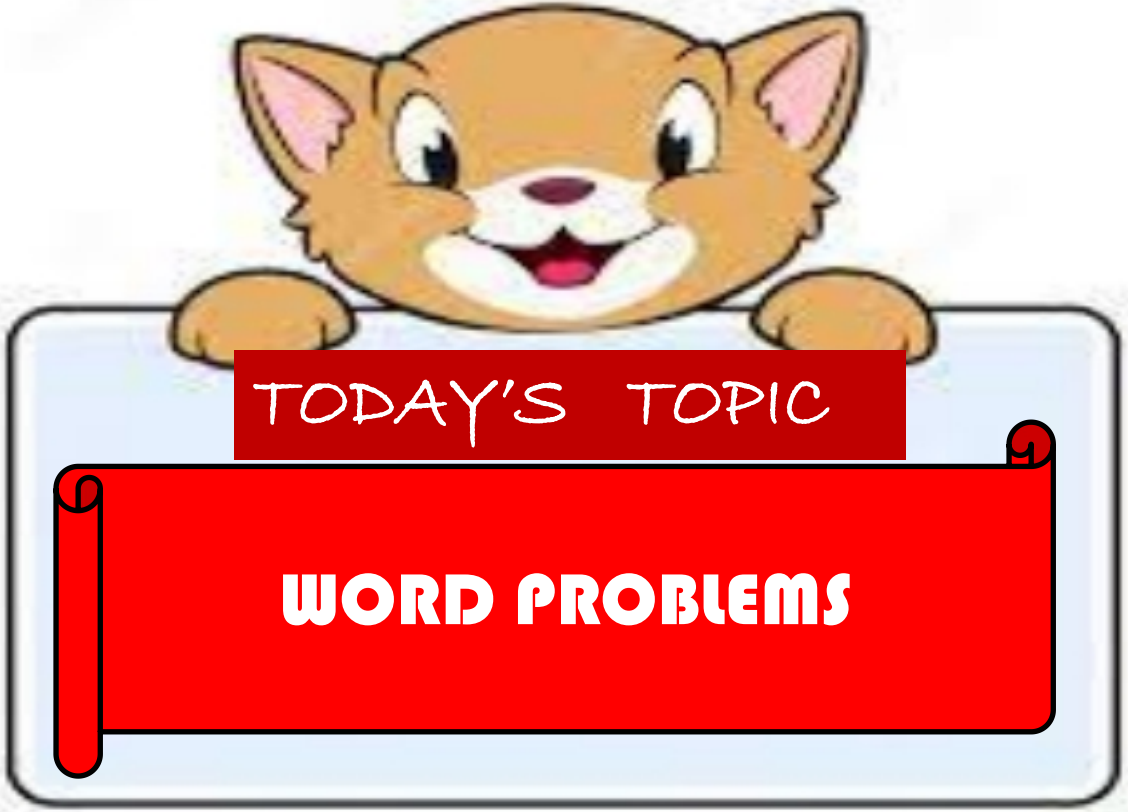

What information has given…

There are 6 birds sitting on a tree.

3 more joined there.

What we have to find out….

How many birds are there in all?

Number of birds sitting on the tree		6
Number of more birds	+	3
Total number of birds		9

So,there are 9 birds in all.

TODAY'S TOPIC

WORD PROBLEMS

ODM EDUCATIONAL GROUP
Changing your Tomorrow

Read the problem carefully.Study what is given and what is asked for.
Write the steps clearly and then solve the problems.

KEY WORDS

together

total

in all

more than

all total

ODM
EDUCATIONAL GROUP
Changing your Tomorrow

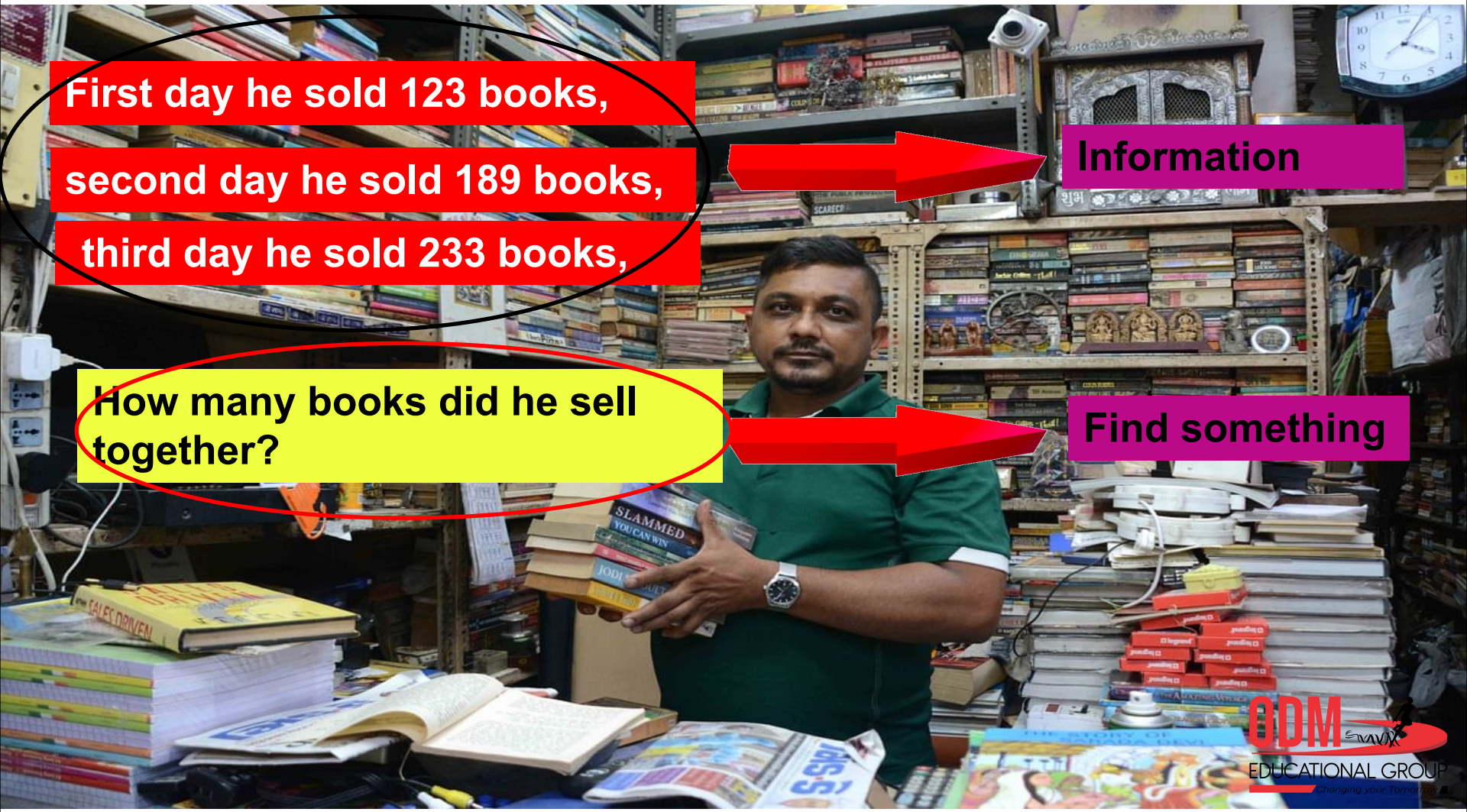
First day he sold 123 books,
second day he sold 189 books,
third day he sold 233 books,
Information
How many books did he sell together?
Find something
SLAMMED
YOU CAN WIN
SALES DRIVEN
ODM
EDUCATIONAL GROUP
Changing your Tomorrow

A shopkeeper sold 123 books on the first day,189 books on the second day and 233 books on the third day.How many books did he sell together?

What is the problem?

Number of books sold by the shopkeeper.

What are we asked to find out?

Total number of books the shopkeeper sold on three days.

How can we find out?

By adding

	1 1
Books sold on first day=	1 2 3
Books sold on second day=	1 8 9 +
Books sold on third day=	2 3 3
Total number of books sold in 3 days	5 4 5

Altogether 545 books were sold.

ODM EDUCATIONAL GROUP
Changing your Tomorrow

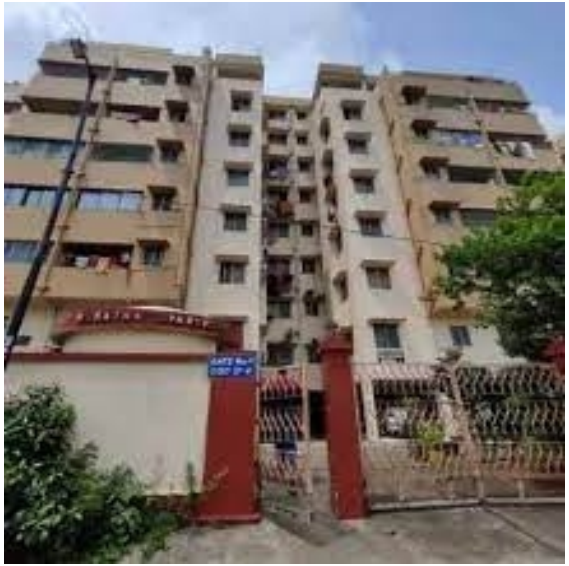

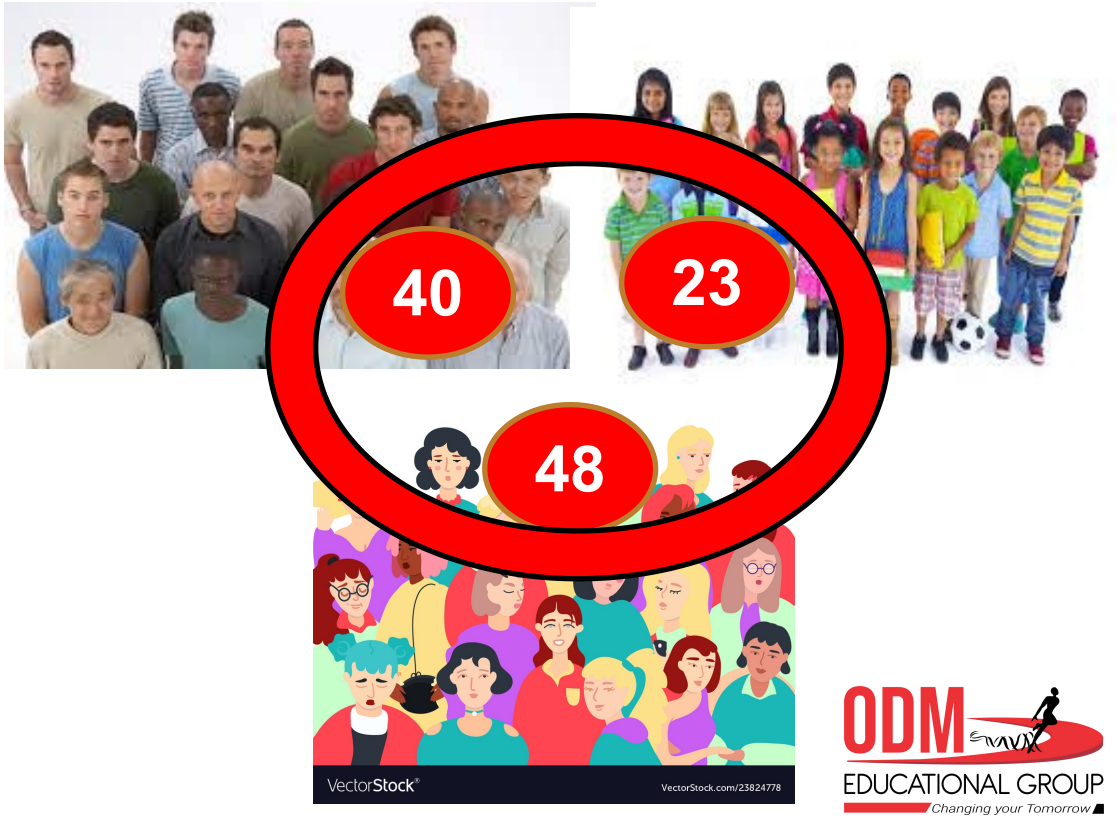

40 men,48 women and 23 children live in a building.How many people live there altogether? **By adding**

ODM EDUCATIONAL GROUP
Changing your Tomorrow

40 men,48 women and 23 children live in a building.How many people live there altogether.

		1
Number of men=		4 0
Number of women=	+	4 8
Number of children=		2 3
		1 1 1

111 people live there altogether.

ODM EDUCATIONAL GROUP
Changing your Tomorrow

CW

Word Problems

3.

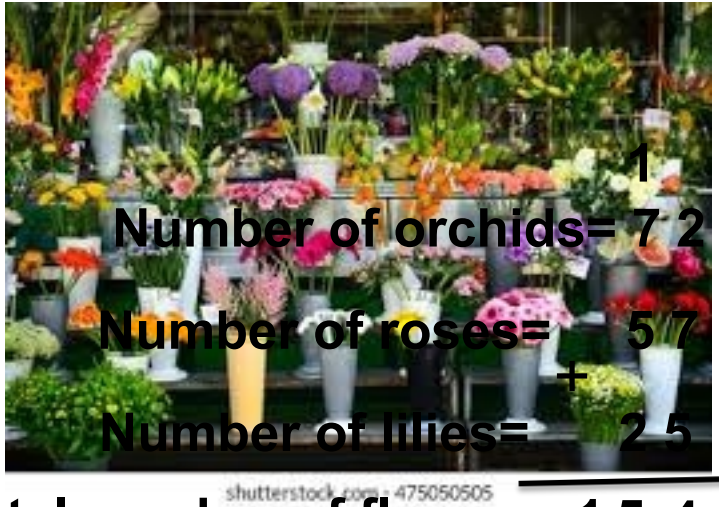

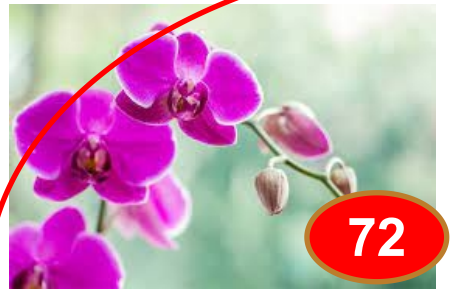

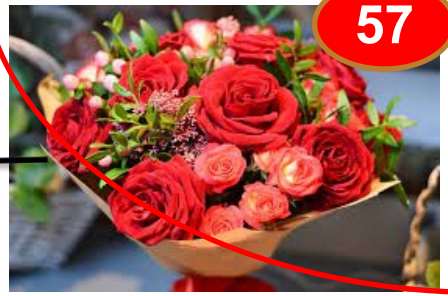

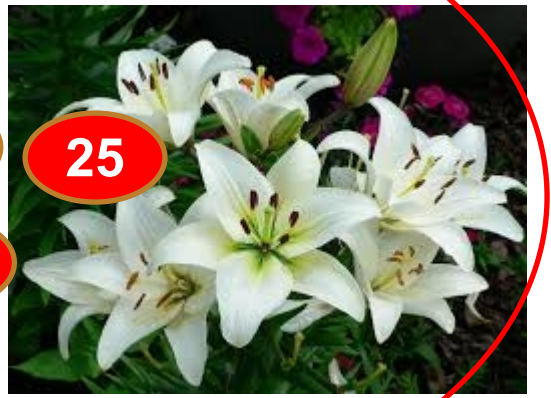

In a flower shop,there are 72 orchids,57 roses and 25 lilies.How many flowers are there in the shop?

By adding

1

Number of orchids= 7 2

Number of roses= 5 7

\+

Number of lilies= 2 5

Total number of flowers=1 5 4

There are 154 flowers in the shop.

ODM EDUCATIONAL GROUP
Changing your Tomorrow

5.

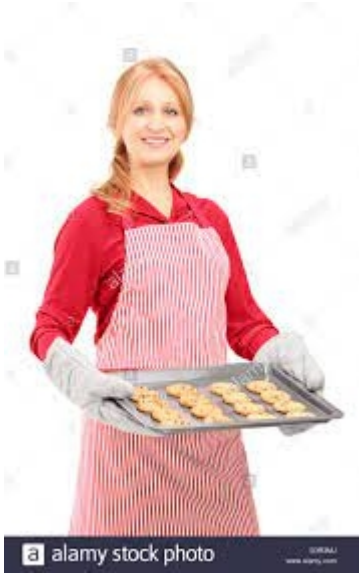

Mom baked some cookies.She gave 436 cookies to my aunt and 250 cookies to the neighbour.She had 75 cookies remaining.How many cookies did mom bake?

	1	1	
Cookies given to aunt=	4	3	6
Cookies given to neighbour=	2	5	0
+			
Cookies she had=		7	5
	7	6	1

Mom baked 761 cookies.

ODM EDUCATIONAL GROUP
Changing your Tomorrow

7.

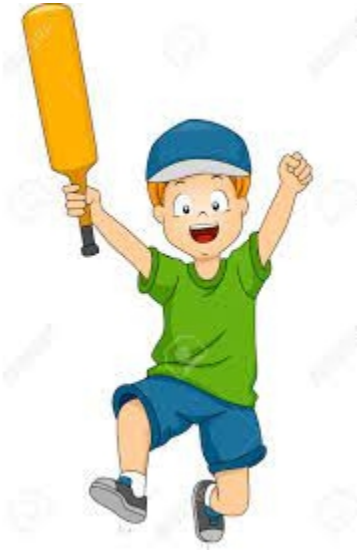

Harsh scored 65 runs in the first cricket match and 27 runs in the second cricket match.How many runs did he score in total?

		1	
Runs scored in first match=		6	5
	+		
Runs scored in second match=		2	7
Total runs scored =		9	2

He scored 92 runs in total.

ODM EDUCATIONAL GROUP
Changing your Tomorrow

9.In a garden,there are 23 red flowers,34 yellow flowers and 21 white flowers.What is the total number of flowers in the garden?

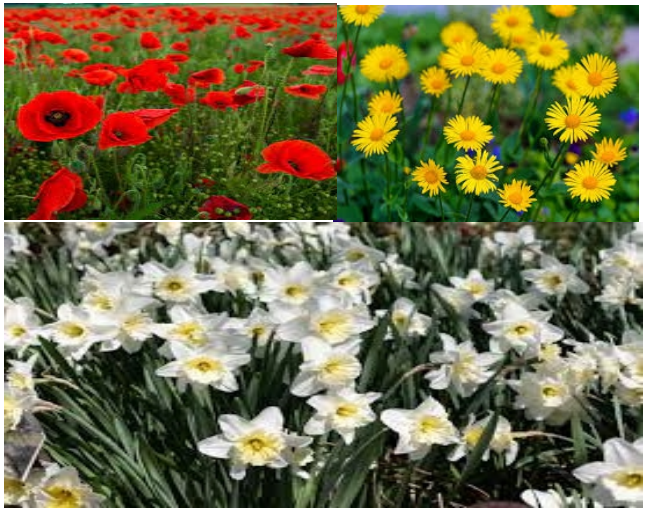

Number of red flowers=	2	3
Number of yellow flowers=	3	4
Number of white flowers= +	2	1
Total number of flowers	7	8

78 flowers in the garden.

ODM EDUCATIONAL GROUP
Changing your Tomorrow

SUB	HOME ASSIGNMENT
Mathematics	_____

ODM EDUCATIONAL GROUP
Changing your Tomorrow

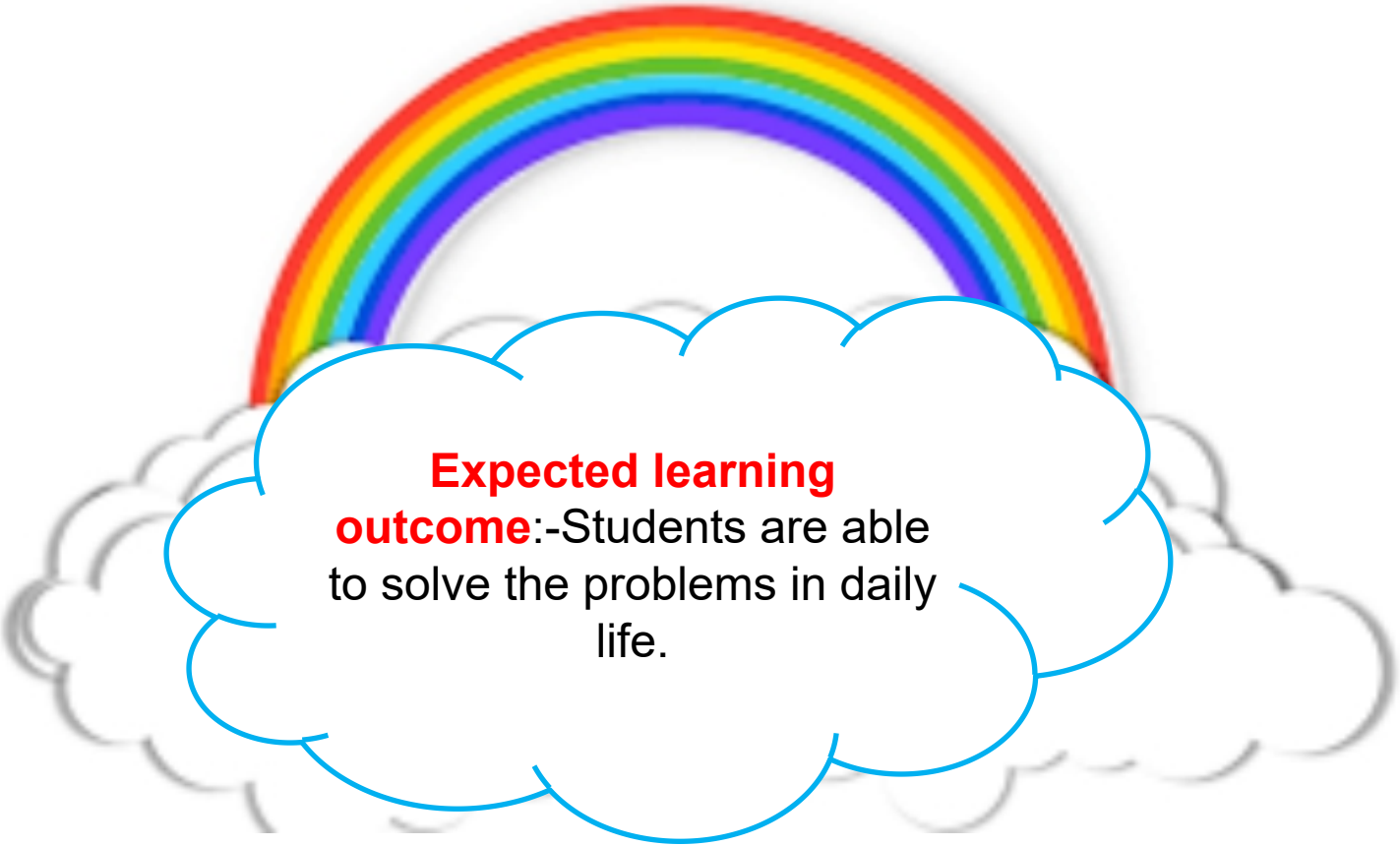

Expected learning outcome:-Students are able to solve the problems in daily life.

ODM EDUCATIONAL GROUP
Changing your Tomorrow

THANKING YOU

ODM EDUCATIONAL GROUP

ODM EDUCATIONAL GROUP
Changing your Tomorrow