ODM EDUCATIONAL GROUP
Changing your Tomorrow

SESSION : 1
CLASS : 3
SUBJECT : MATHEMATICS
CHAPTER NUMBER: 9
CHAPTER NAME : DATA HANDLING
SUBTOPIC : PICTOGRAPH

Website: www.odmegroup.org
Email: info@odmps.org
Toll Free: **1800 120 2316**
Sishu Vihar, Infocity Road, Patia, Bhubaneswar- 751024

DATA HANDLING

PICTOGRAPH

A pictograph is a way to represent data using images. Each image in the pictograph represents a certain number of things. In other words, a pictograph uses pictures and symbols to convey information about the provided data.

DATA HANDLING

PICTOGRAPH

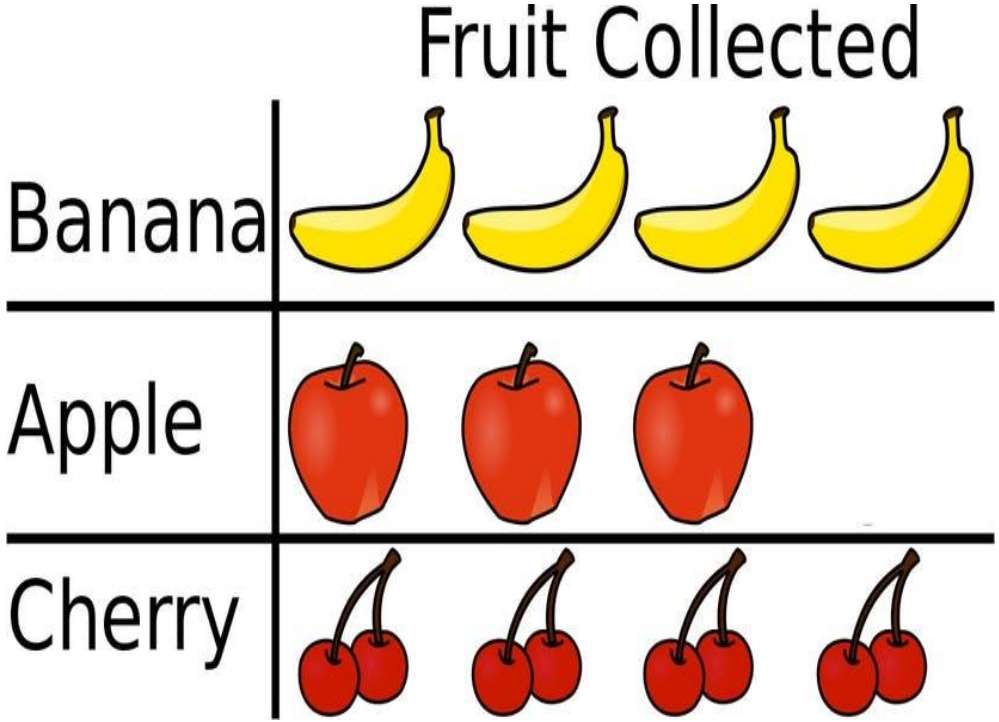

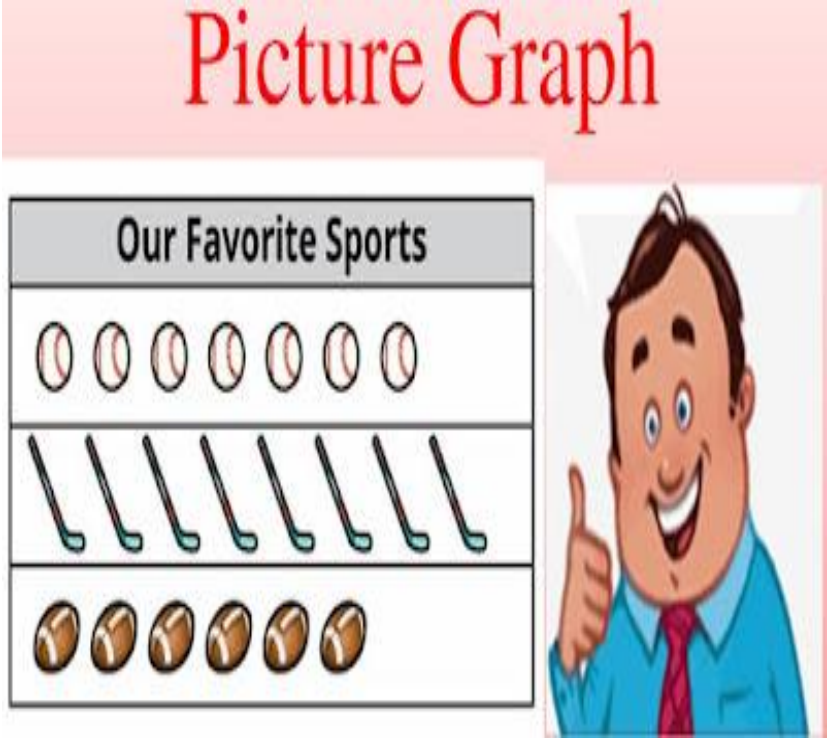

EXAMPLE

DATA HANDLING

PICTOGRAPH

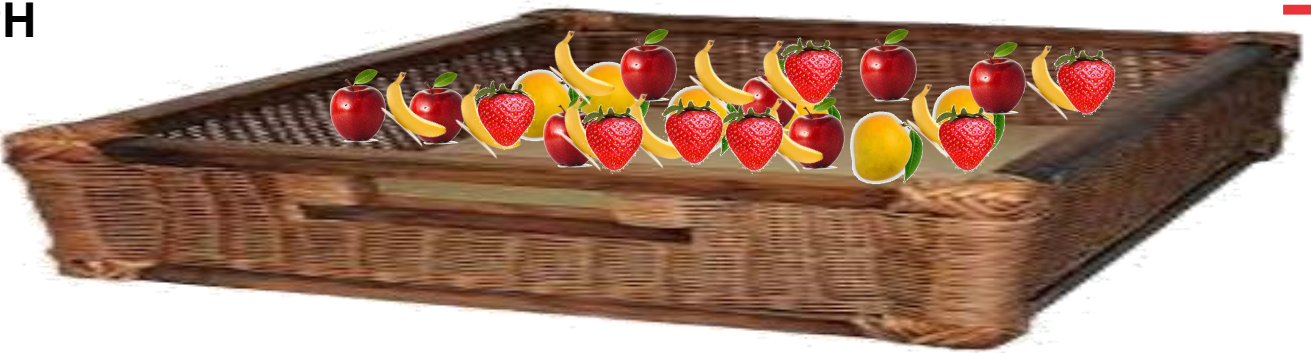

ACTIVITY

APPLES	
MANGOES	
BANANAS	
STRAWBERRIES	

DATA HANDLING

PICTOGRAPH

ODM EDUCATIONAL GROUP
Changing your Tomorrow

Exercise - 9 A Q.No A and B
book page - 114
in the notebook.

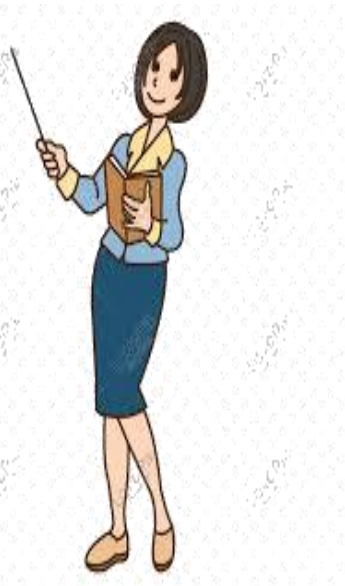

MATHS

DATA HANDLING

PICTOGRAPH

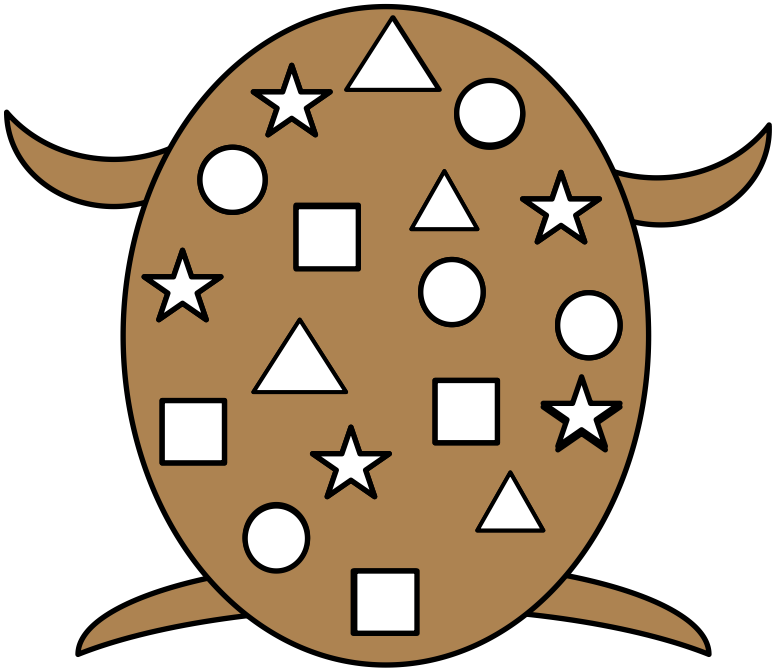

A. Count the different shapes from each figure and colour them.

△ = 4

○ = 5

☆ = 5

□ = 4

DATA HANDLING

PICTOGRAPH

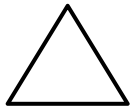 = 3

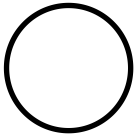 = 3

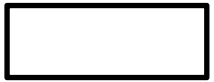 = 1

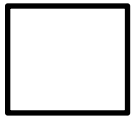 = 5

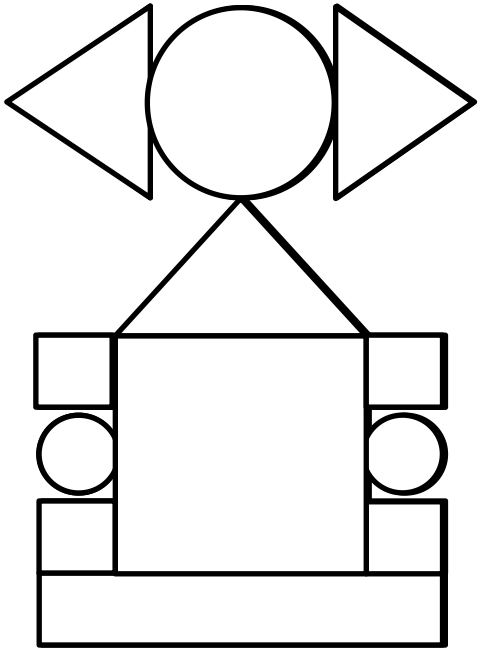

DATA HANDLING

PICTOGRAPH

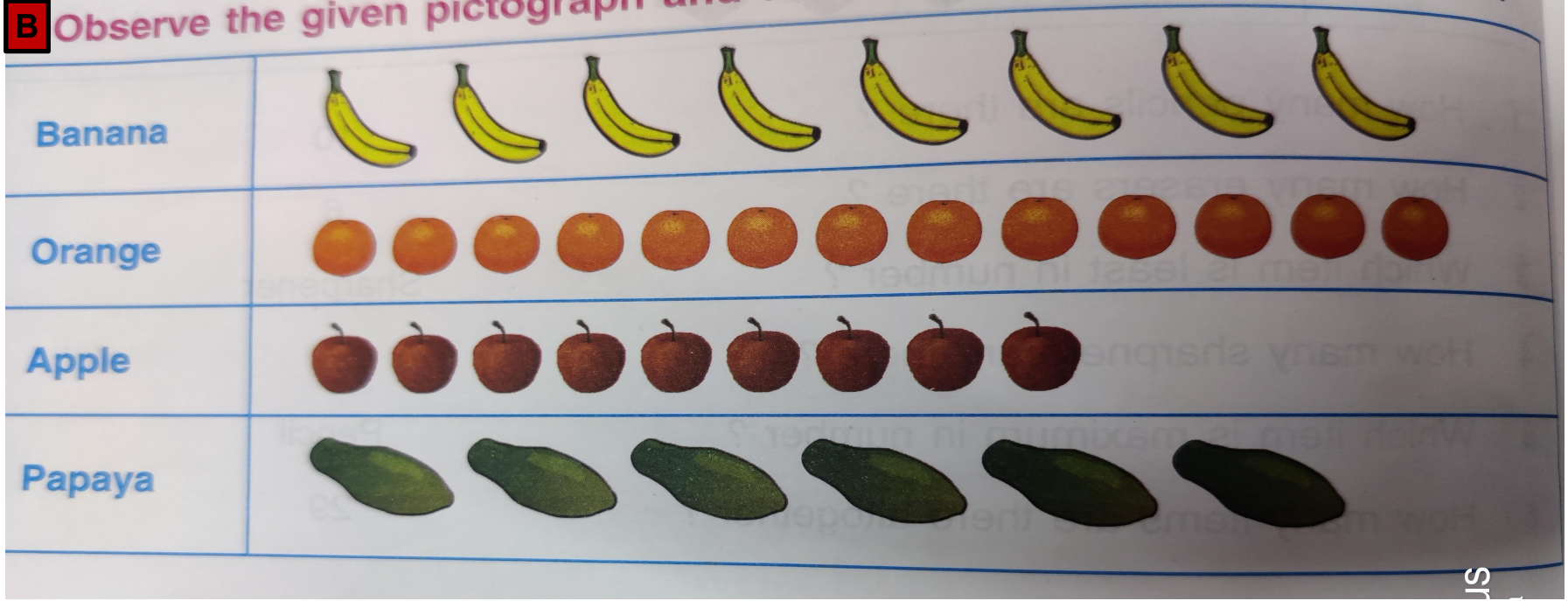

B Observe the given pictograph and answer the questions that follow.

DATA HANDLING

PICTOGRAPH

1. How many oranges are there ? **13**
2. How many bananas are there ? **8**
3. How many bananas and apples are there altogether ? **17**
4. How many papayas are there ? **6**
5. How many papayas and oranges are there altogether ? **19**
6. How many apples are there ? **9**
7. How many fruits are there altogether ? **36**
8. Write the names of the fruits in ascending order of their quantity. **Papaya, Banana, Apple, Orange**

DATA HANDLING

PICTOGRAPH

ACTIVITY

Six red balloons
Four blue balloons
Five yellow balloons
Six green balloons
Show the picture graph of Fatima`s balloons to the students.

Red Balloons	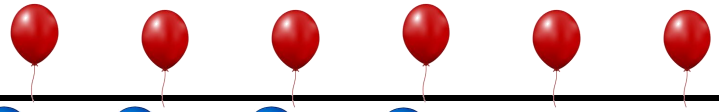
Blue Balloons	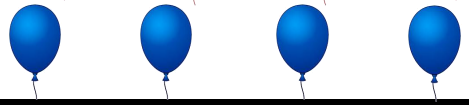
Yellow Balloons	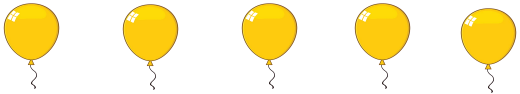
Green Balloons	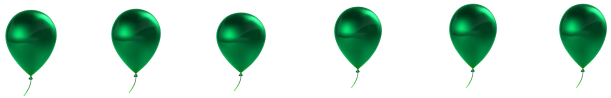

DATA HANDLING

PICTOGRAPH

Now answer the questions:

a) Fatima has _____6_____ red balloons.

b) She has _____6_____green balloons.

She has _____2_____ more red balloons than blue balloons.

She has same number of _____red_____ and _____green_____ balloon.

She has _____21_____balloons, altogether.

DATA HANDLING

PICTOGRAPH

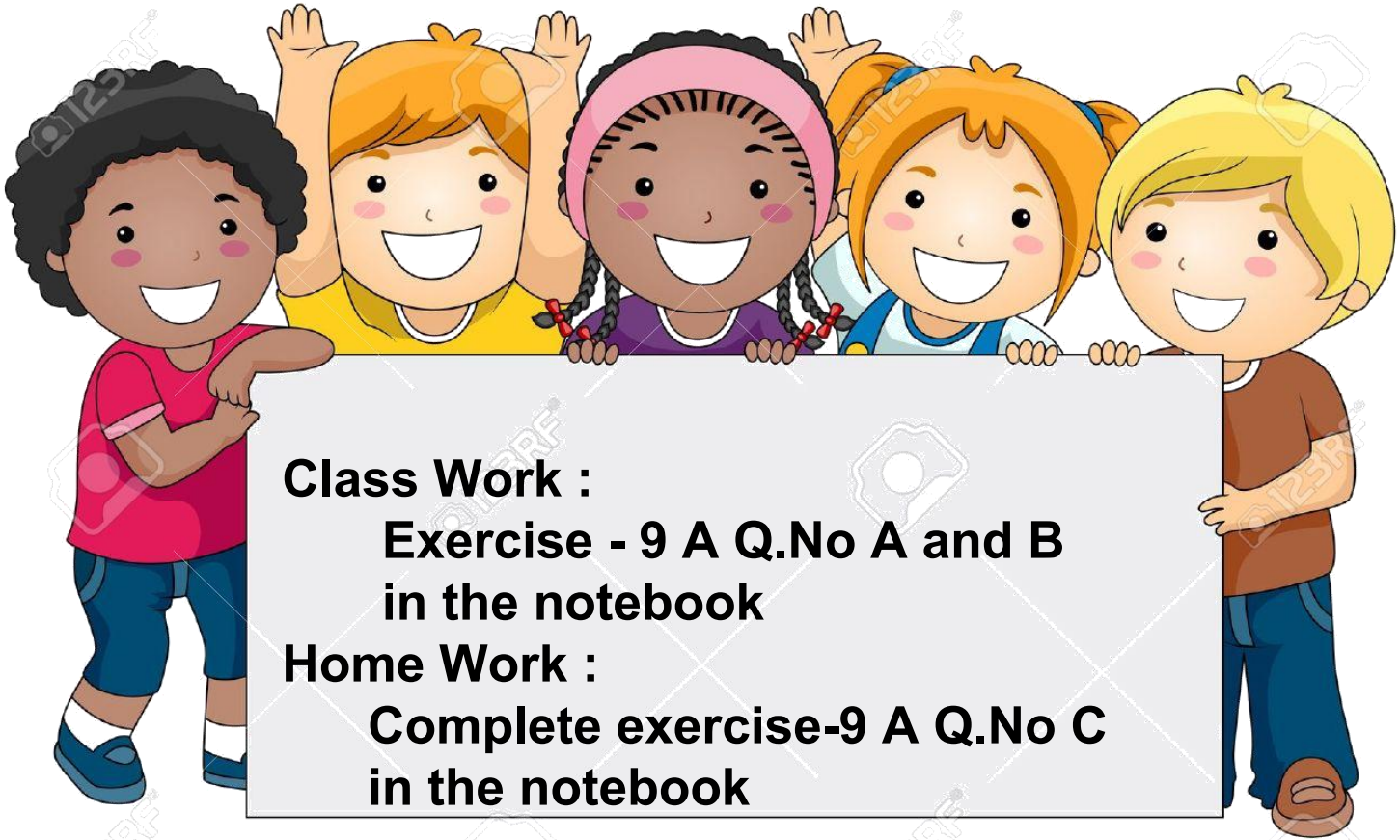

Class Work :

Exercise - 9 A Q.No A and B in the notebook

Home Work :

Complete exercise-9 A Q.No C in the notebook

LEARNING OUTCOME:

Children will be able to develop the skills to collect, organise, display, analyse and interpret the information collected. Collect and record data in their own way and use pictograph to represent it. Will be able to interpret pictographs from magazines or newspapers which can be displayed in the classroom.

ODM EDUCATIONAL GROUP
Changing your Tomorrow

THANKING YOU

ODM EDUCATIONAL GROUP