ODM EDUCATIONAL GROUP
Changing your Tomorrow

SESSION : 1
CLASS : 3
SUBJECT : MATHEMATICS
CHAPTER NUMBER: 7 , 8
CHAPTER NAME : CH - 7 GEOMETRY , CH - 8 MEASUREMENT
SUBTOPIC : REVISION WORK - 1

Website: www.odmegroup.org
Email: info@odmps.org
Toll Free: 1800 120 2316
Sishu Vihar, Infocity Road, Patia, Bhubaneswar- 751024

CH - 7 GEOMETRY, CH - 8 MEASUREMENT

REVISION WORK 1

ODM EDUCATIONAL GROUP
Changing your Tomorrow

Fill in the blanks :

1) Litre is the standard unit of _____.

2) The figures with length and width are called _____ shapes.

3) 100 cm = _____ m

4) _____ is used to measure weight.

5) A Tangram puzzle has _____ pieces.

CH - 7 GEOMETRY, CH - 8 MEASUREMENT

REVISION WORK 1

Find out:

6)

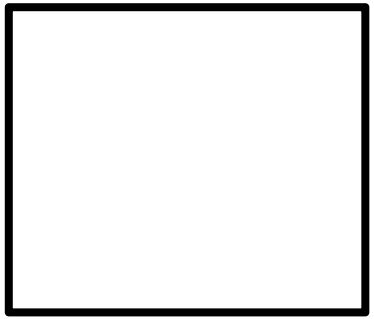

Number of Vertices = _____ and

Diagonals = _____ in

CH - 7 GEOMETRY, CH - 8 MEASUREMENT

REVISION WORK 1

7)

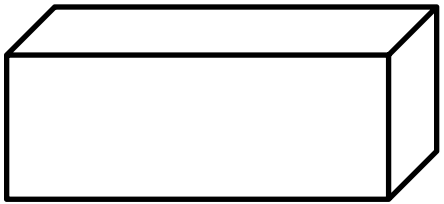

Two things we use in everyday life that look the same

_____ , _____

CH - 7 GEOMETRY, CH - 8 MEASUREMENT

REVISION WORK 1

8)

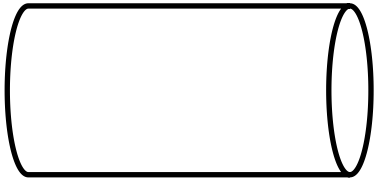

The edge, flat surface and curved surface in

Edge _____ , Flat surface _____ ,

curved surface _____

CH - 7 GEOMETRY, CH - 8 MEASUREMENT

REVISION WORK 1

ODM EDUCATIONAL GROUP
Changing your Tomorrow

9)

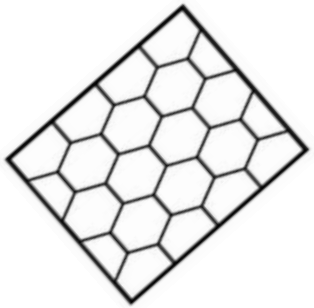

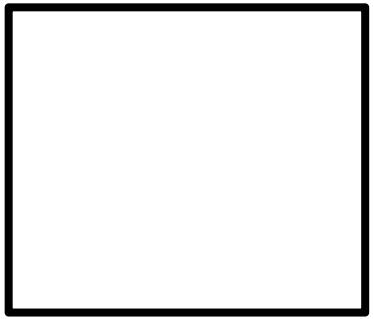

Unit Shape of

CH - 7 GEOMETRY, CH - 8 MEASUREMENT

REVISION WORK 1

ODM EDUCATIONAL GROUP
Changing your Tomorrow

10)

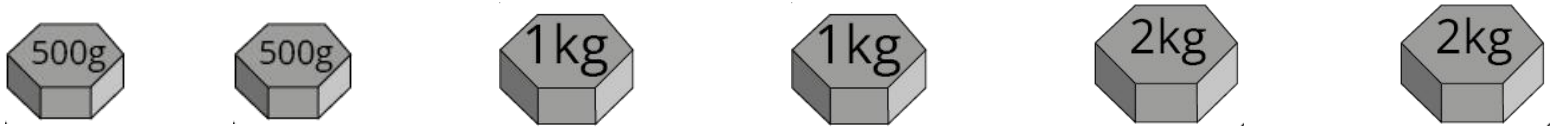

5 kg and tick

CH - 7 GEOMETRY, CH - 8 MEASUREMENT

REVISION WORK 1

ODM EDUCATIONAL GROUP
Changing your Tomorrow

Fill in the blanks :

1) Litre is the standard unit of ___capacity___.

2) The figures with length and width are called ___2 D___ shapes.

3) 100 cm = ___1___ m

4) ___Weighing balance___ is used to measure weight.

5) A Tangram puzzle has ___7___ pieces.

CH - 7 GEOMETRY, CH - 8 MEASUREMENT

REVISION WORK 1

Find out:

6)

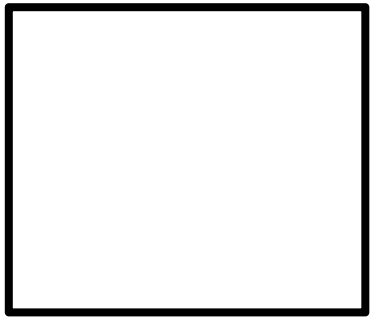

Number of Vertices = 4 and

Diagonals = 2 in

CH - 7 GEOMETRY, CH - 8 MEASUREMENT

REVISION WORK 1

7)

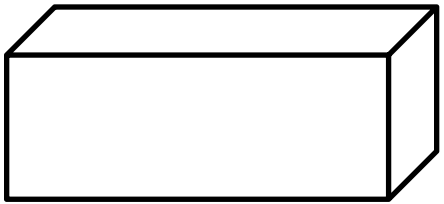

Two things we use in everyday life that look the same

pencil box , tiffin box

CH - 7 GEOMETRY, CH - 8 MEASUREMENT

REVISION WORK 1

8)

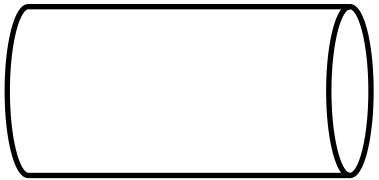

The edge, flat surface and curved surface in

Edge ___2___ , Flat surface ___2___ ,

curved surface ___1___

CH - 7 GEOMETRY, CH - 8 MEASUREMENT

REVISION WORK 1

ODM EDUCATIONAL GROUP
Changing your Tomorrow

9)

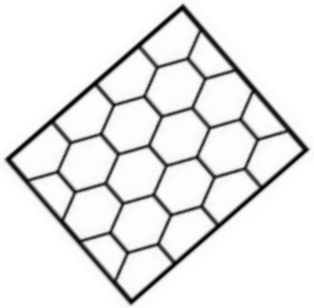

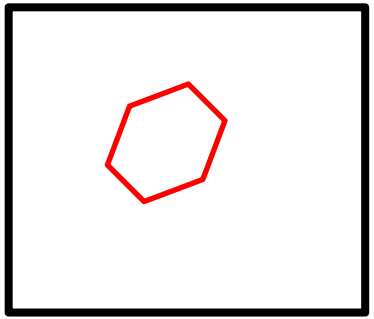

Unit Shape of

CH - 7 GEOMETRY, CH - 8 MEASUREMENT

REVISION WORK 1

ODM EDUCATIONAL GROUP
Changing your Tomorrow

10)

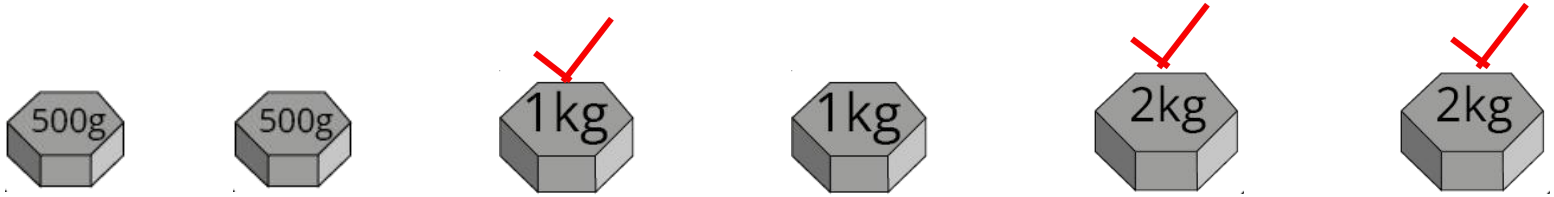

5 kg and tick

CH - 7 GEOMETRY, CH - 8 MEASUREMENT

REVISION WORK 1

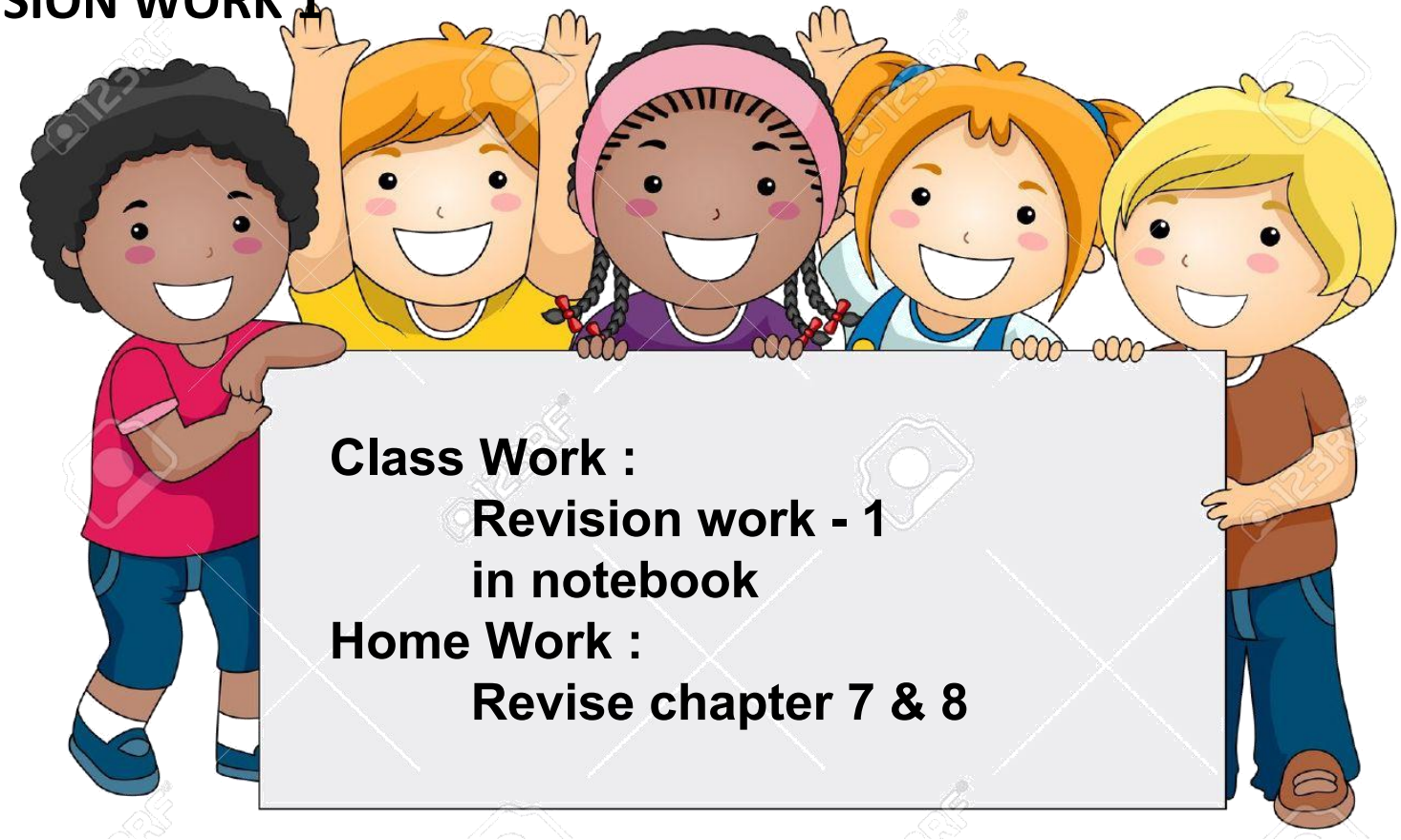

Class Work :

Revision work - 1

in notebook

Home Work :

Revise chapter 7 & 8

LEARNING OUTCOME:

ODM EDUCATIONAL GROUP
Changing your Tomorrow

Cildren are able to solve a sum related to the chapters and we are able to know the understanding ability of the students and how far they are ready to appear for their test.

ODM EDUCATIONAL GROUP
Changing your Tomorrow

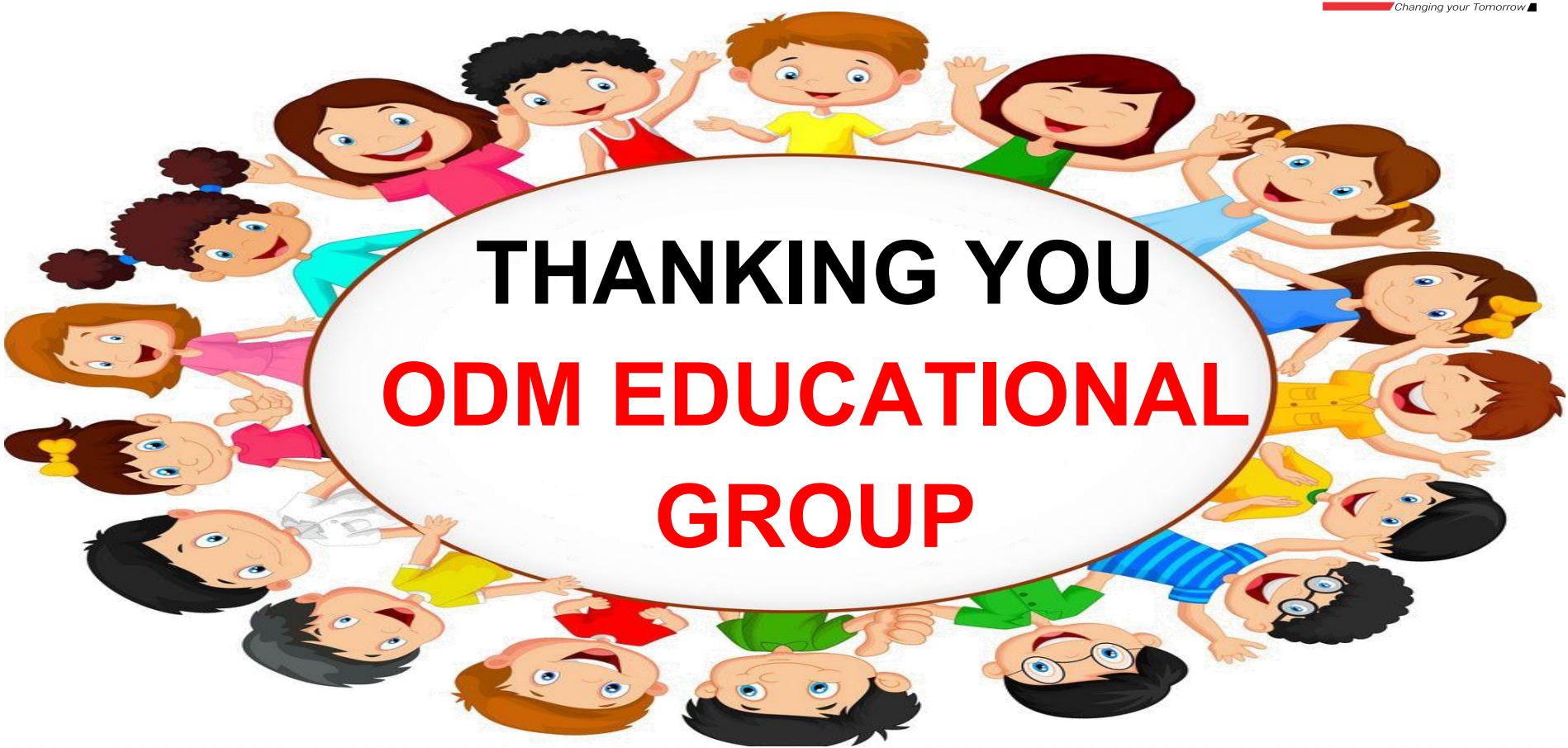

THANKING YOU

ODM EDUCATIONAL GROUP