ODM EDUCATIONAL GROUP
Changing your Tomorrow

WELCOME TO ONLINE CLASS

SESSION : 8
CLASS : III
SUBJECT- SOCIAL SCIENCE
CHAPTER NUMBER: 04
CHAPTER NAME :OUR COUNTRY INDIA
SUBTOPIC : Map skill and activity

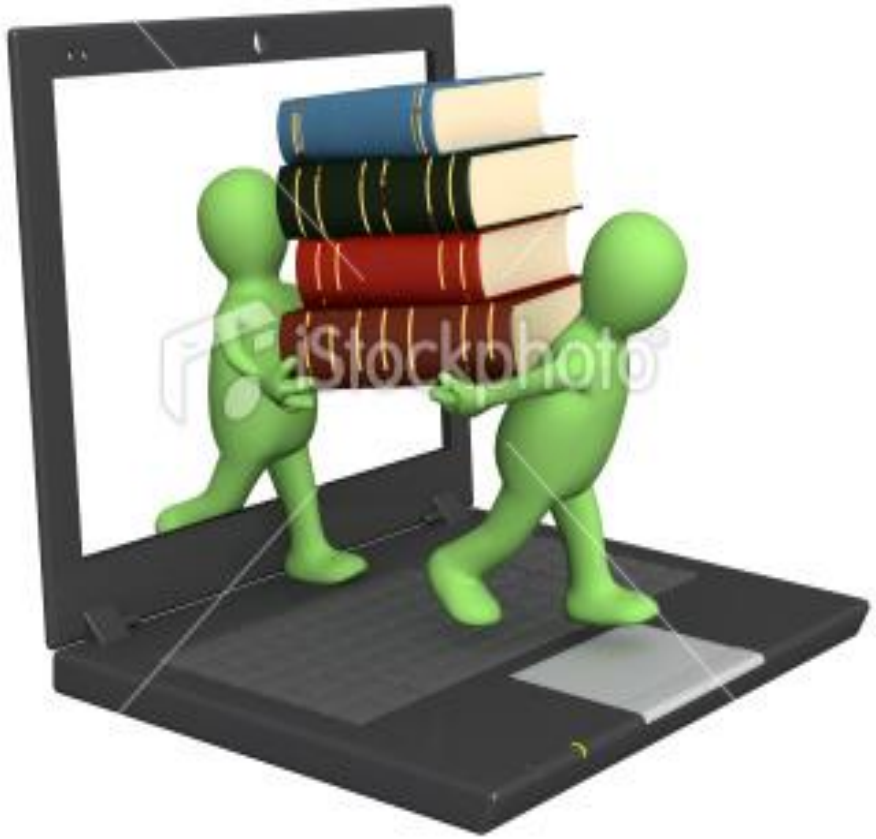

CHANGING YOUR TOM

LEARNING OBJECTIVE :

TO ENABLE THE CHILDREN TO MAP WORK

ODM EDUCATIONAL GROUP
Changing your Tomorrow

Answer the following.

1. Name any five rivers of India.

Ans-Rivers in India are Ganga, Yamuna, Krishna, Kaveri, Godavari.

2. Name any two groups of islands, which are parts of India.

Ans-Two groups of Island are Andaman and Nicobar Island and Lakshadweep Island.

3. Why are the northern plains thickly populated?

Ans- Northern Plains are thickly populated because the soils are very fertile and fertile soils provide a good place for cultivating crops. Also, the plains are surrounded by rivers like Ganga and Yamuna.

4. In which region of India do you live? What kind of climate do you have in the place that you live in?

Ans- We live in coastal region. In this place we have moderate climate neither too hot nor too cold.

ODM EDUCATIONAL GROUP
Changing your Tomorrow

MAP SKILL

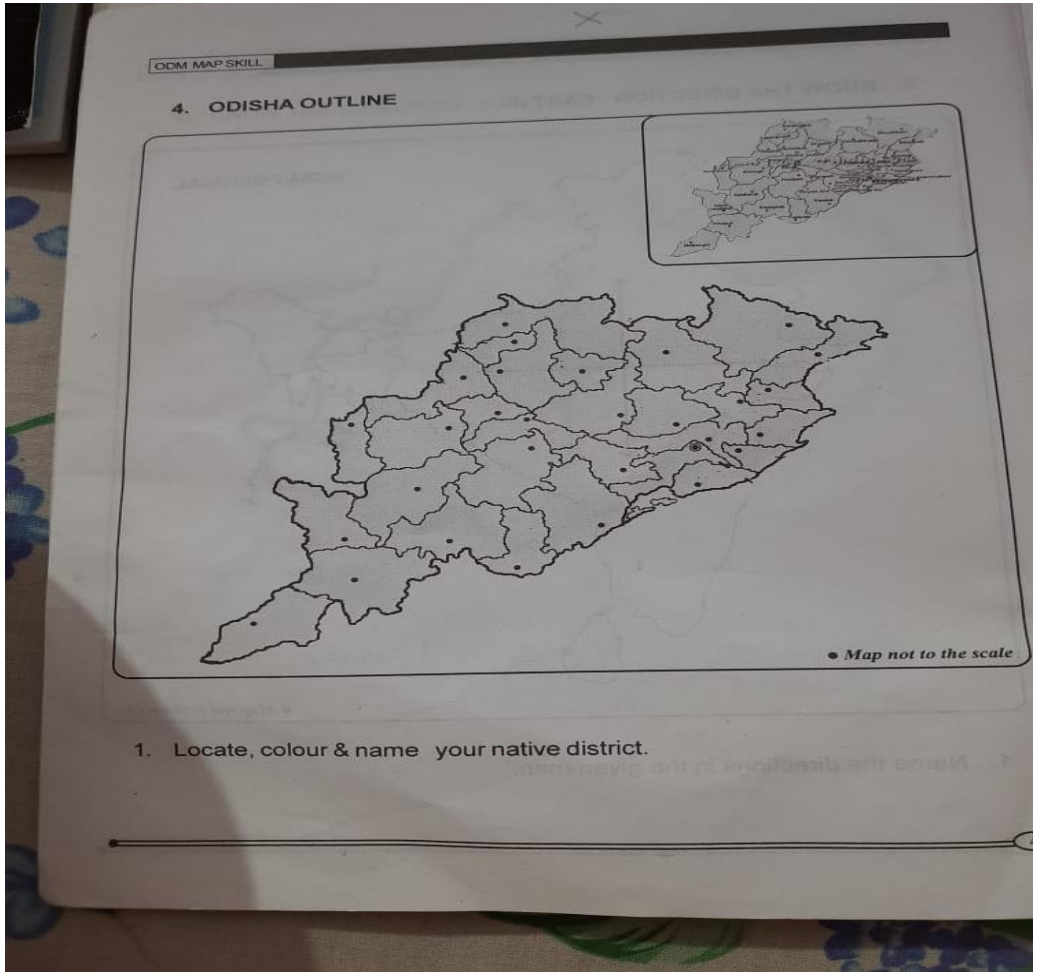

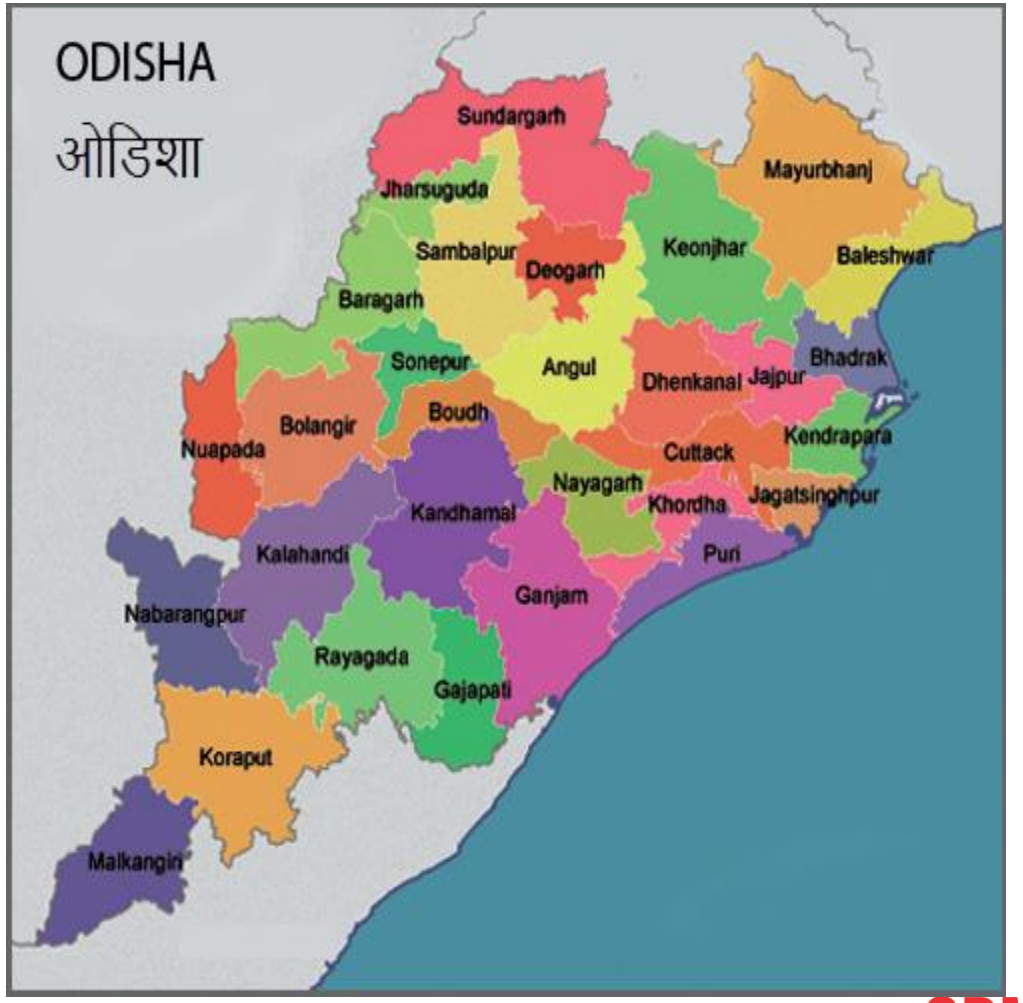

ODM EDUCATIONAL GROUP
Changing your Tomorrow

MAP SKILL

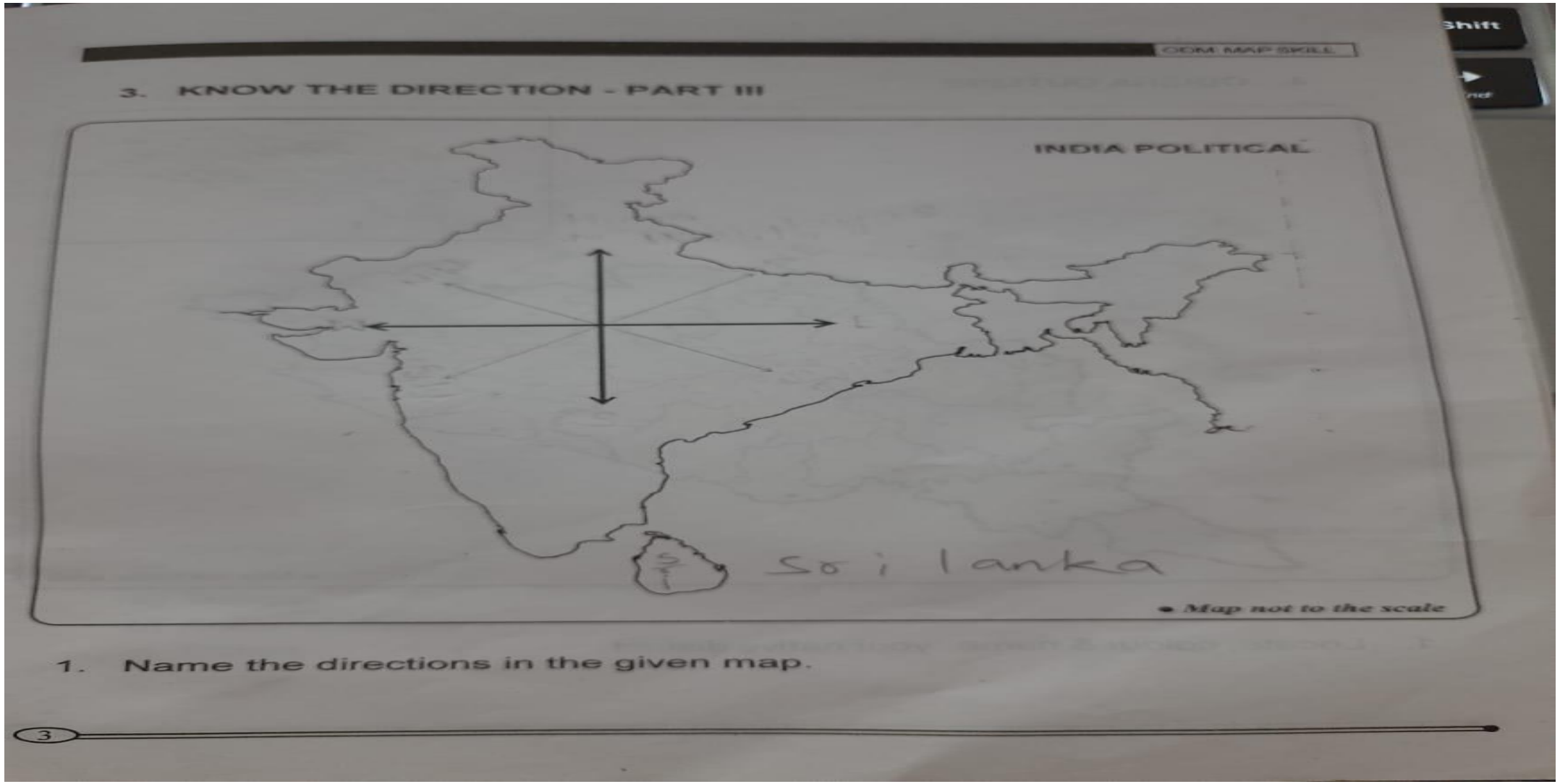

ODM MAP SKILL

3. KNOW THE DIRECTION - PART III

INDIA POLITICAL

Sri lanka

• Map not to the scale

1.

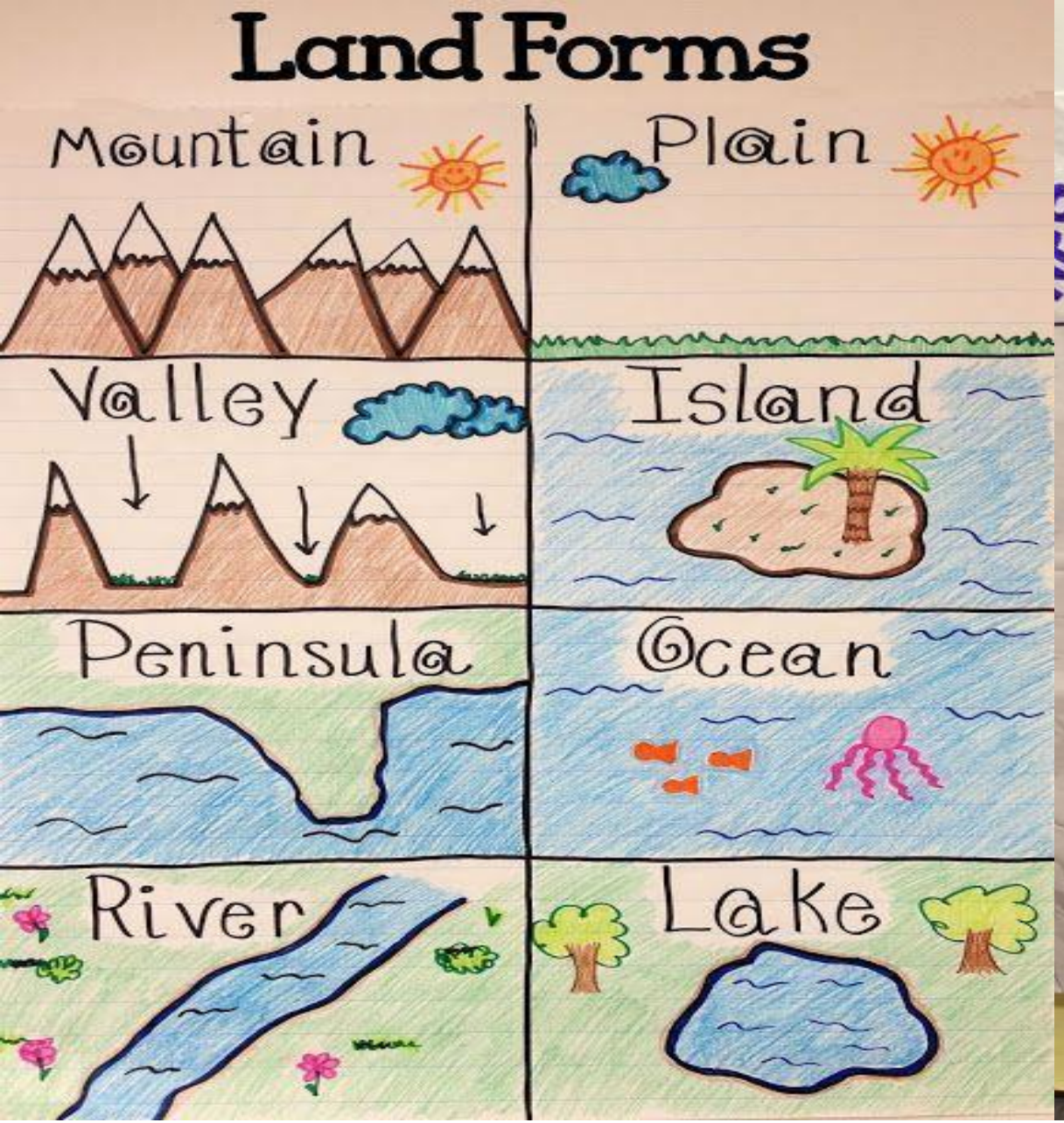

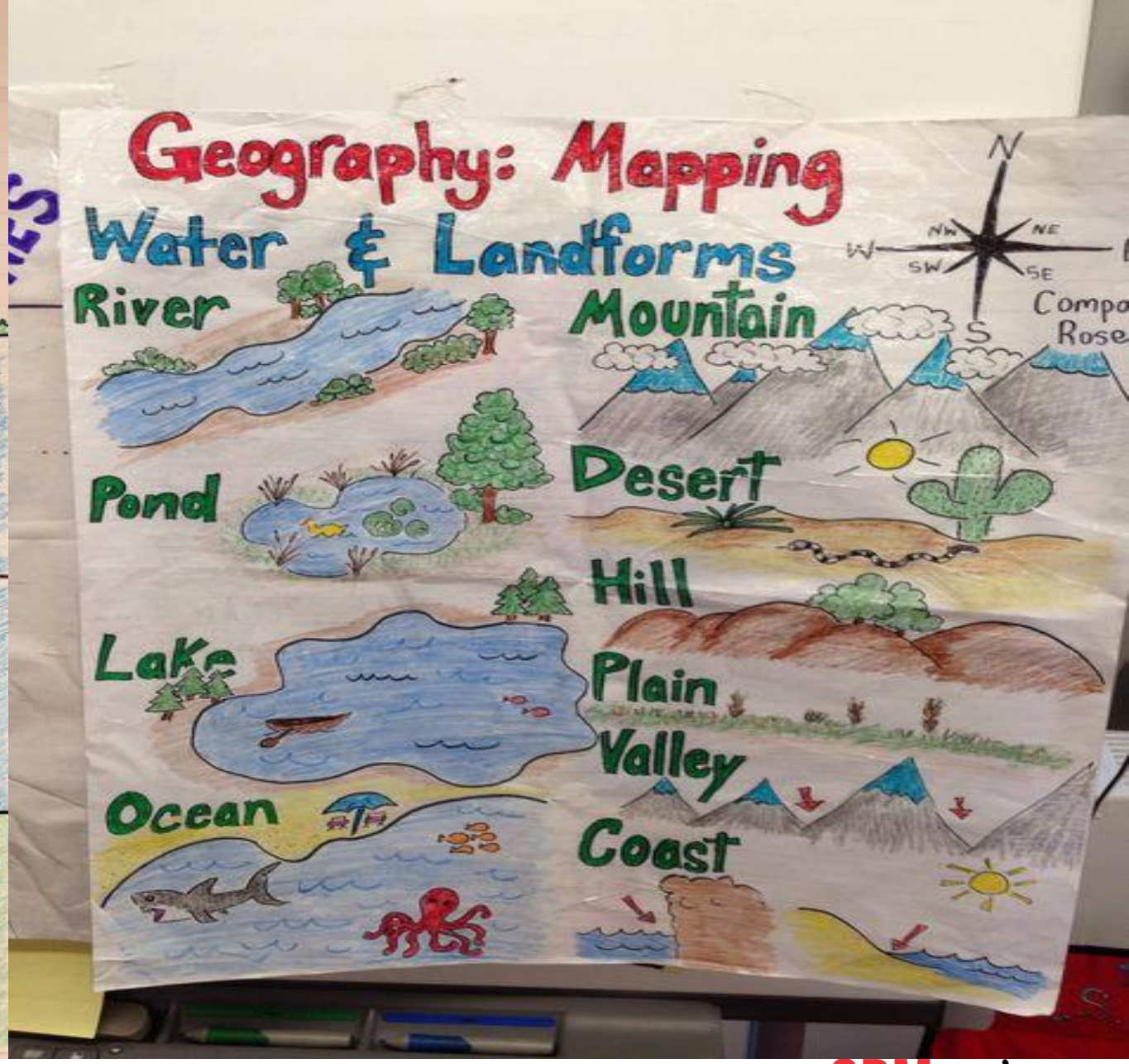

Name the directions in the given map.

3

ODM EDUCATIONAL GROUP
Changing your Tomorrow

ODM
EDUCATIONAL GROUP
Changing your Tomorrow

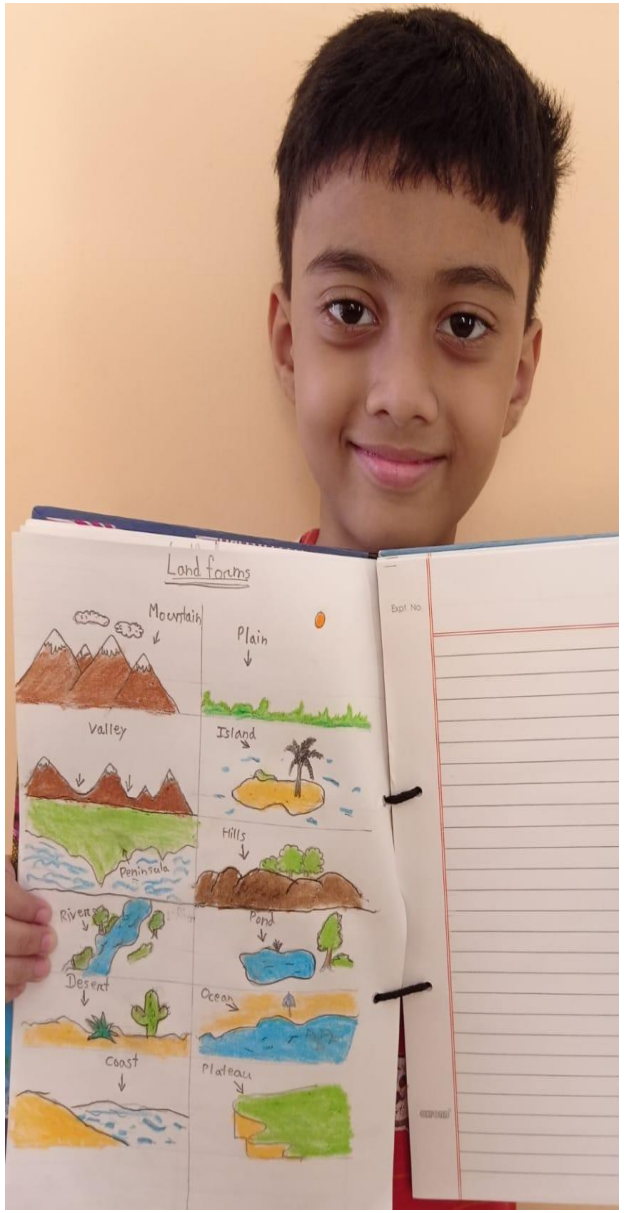

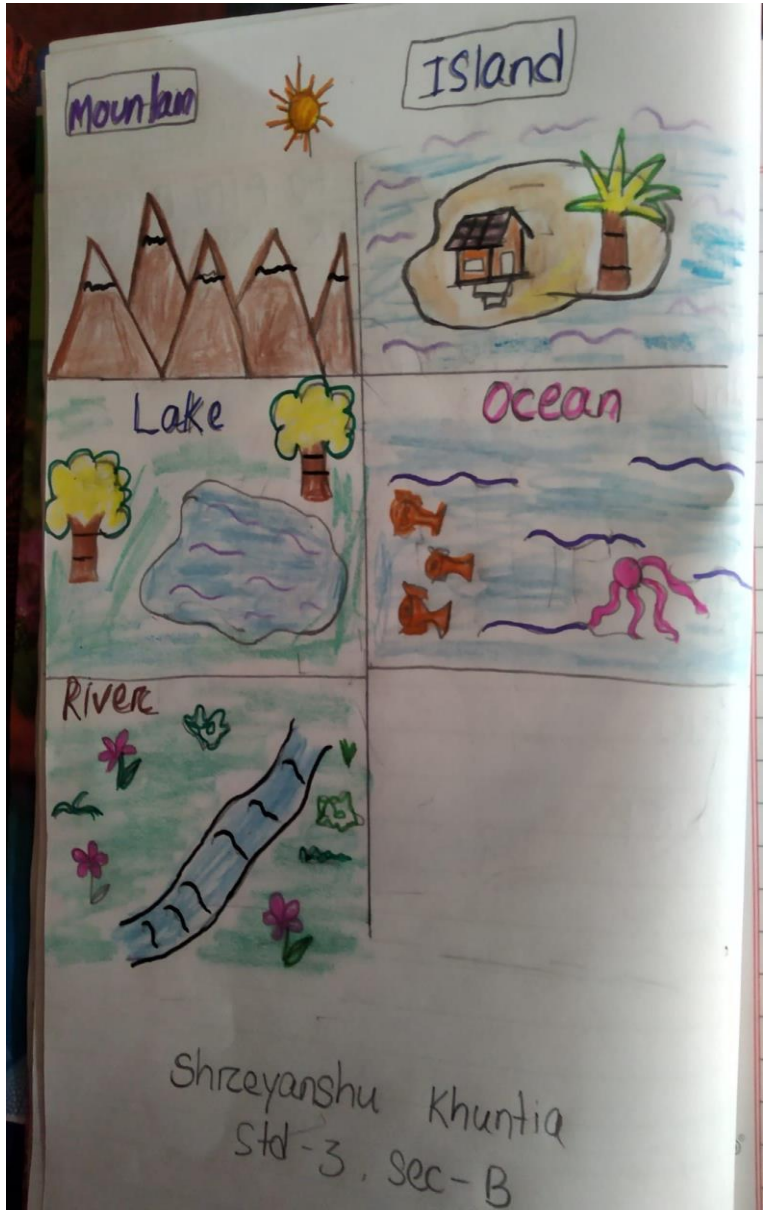

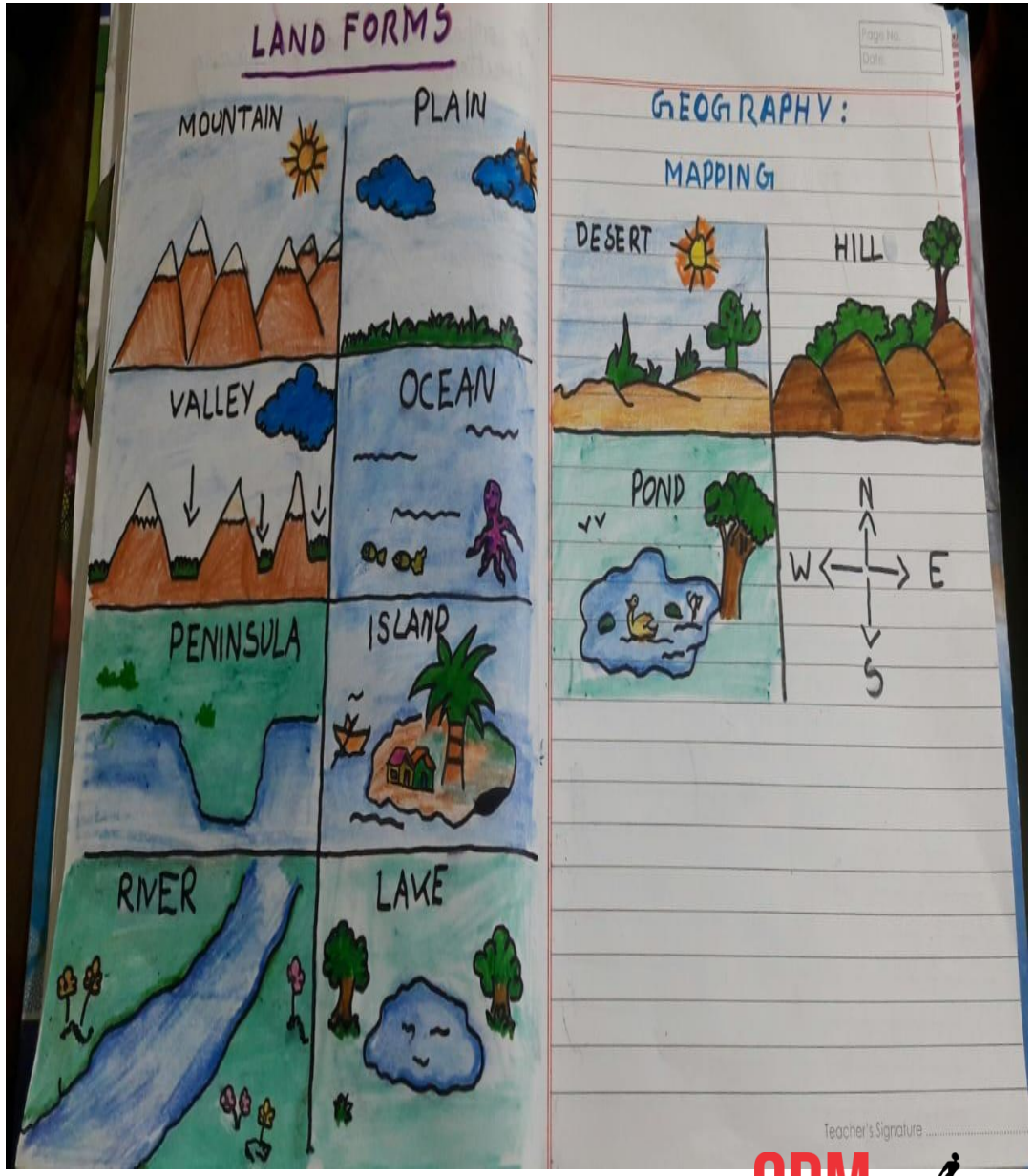

ODM EDUCATIONAL GROUP
Changing your Tomorrow

LEARNING OUTCOME :

Students will be able identify states in India map

ODM
EDUCATIONAL GROUP
Changing your Tomorrow

THANKING YOU

ODM EDUCATIONAL GROUP

ODM EDUCATIONAL GROUP
Changing your Tomorrow