ODM EDUCATIONAL GROUP
Changing your Tomorrow

CLASS : 2
SESSION NO. : 3
SUBJECT : MATHEMATICS
TOPIC: CH-1 REVISION
SUB TOPIC:FILL IN THE BLANKS ,CIRCLE THE LARGEST NUMBER AND CROSS THE SMALLEST NUMBER.

Website: www.odmegroup.org
Email: info@odmps.org
Toll Free: 1800 120 2316
Sishu Vihar, Infocity Road, Patia, Bhubaneswar- 751024

LEARNING OBJECTIVE

Students will be able to find the before,between and after numbers to fill in the blanks,able to identify the greatest & smallest number.

ODM
EDUCATIONAL GROUP
Changing your Tomorrow

Answer the following.

70+3

Fifty one

20 +5

52

80+0

20 + 10

6 tens and 0 ones

60 + 5

30 + 8

80+9

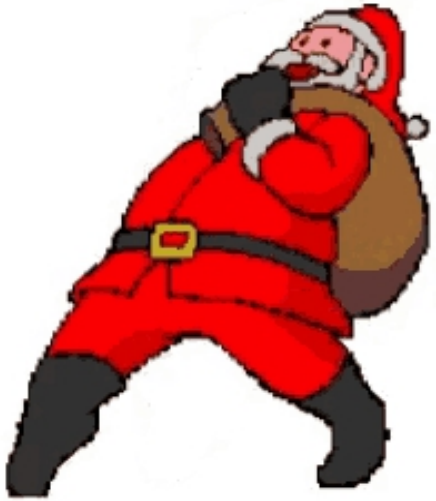

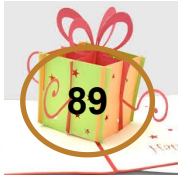

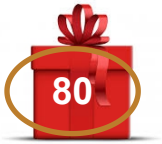

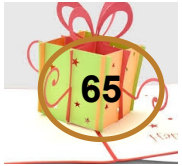

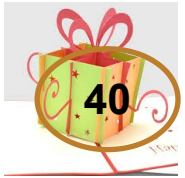

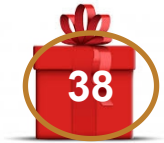

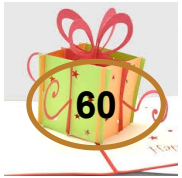

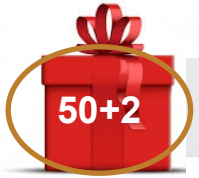

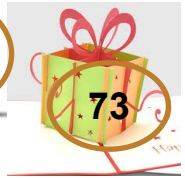

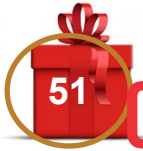

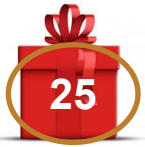

HAPPYCHRISTMAS

ODM
EDUCATIONAL GROUP
Changing your Tomorrow

After number

0 1 2 3 4 5 6 7 8 9

Before number

0 1 2 3 4 5 6 7 8 9

F.Fill in the blanks.

a.The number before 31 is ___30___.

b.The number after 58 is___59___ .

c.27 is in between ___26___ and 28.

d.The number after ___11___ is 12.

F.Circle the largest number and cross the smallest number in each row. .

a.25	36	89	35	~~15~~	99
b.96	69	78	99	~~26~~	85
c.~~30~~	78	65	73	86	46

SUB	HOME ASSIGNMENT
Mathematics	_____

ODM EDUCATIONAL GROUP
Changing your Tomorrow

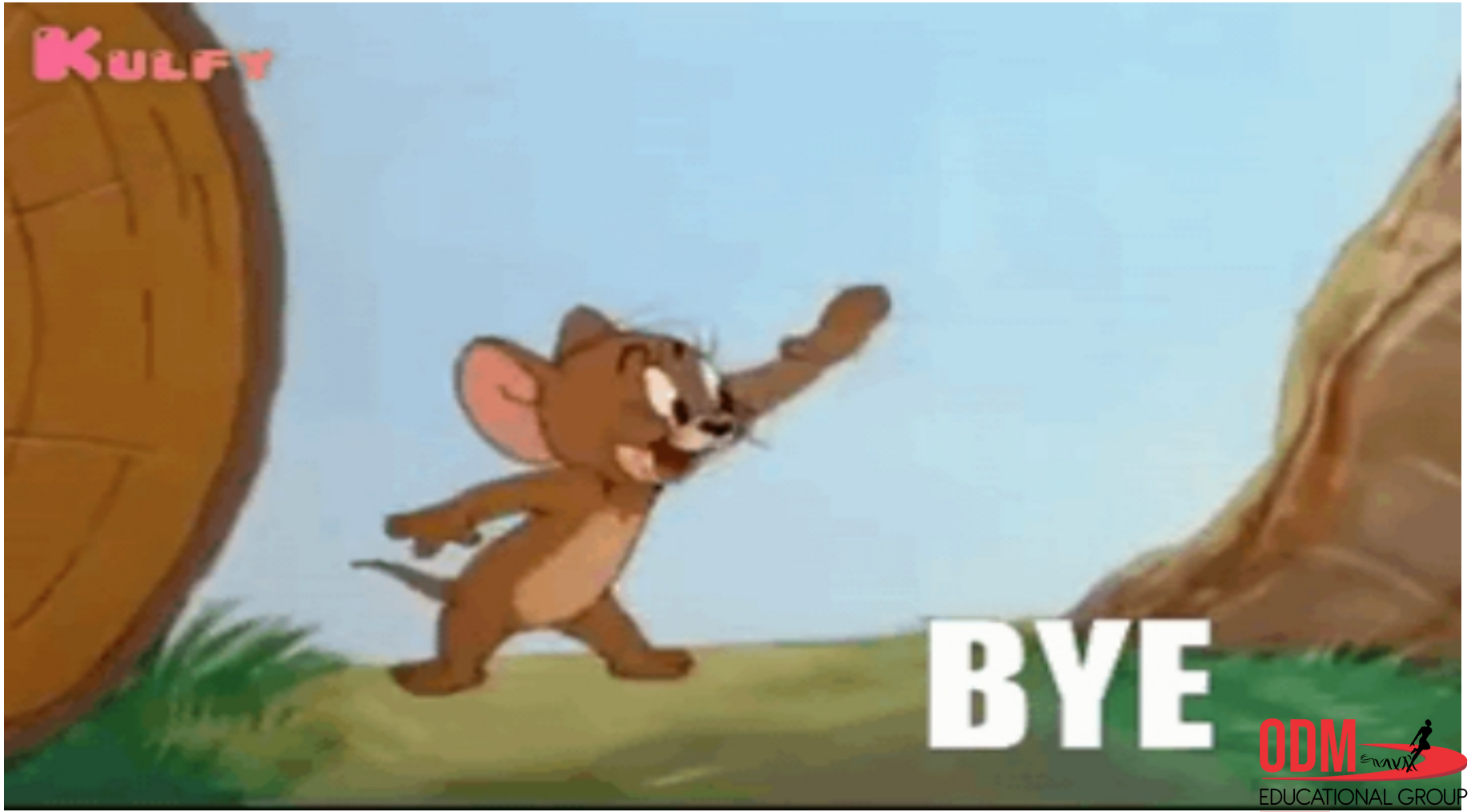

ODM EDUCATIONAL GROUP
Changing your Tomorrow

LEARNING OUTCOME

Students are able to find the before, between and after numbers to fill in the blanks, able to identify the greatest & smallest number.

ODM
EDUCATIONAL GROUP
Changing your Tomorrow

THANKING YOU

ODM EDUCATIONAL GROUP

ODM EDUCATIONAL GROUP
Changing your Tomorrow