Chapter- 9

Measurement

WORKSHEET

1.Choose the correct answer and fill in the blanks.

a.The body parts are the _____ units of length.

i.arbitrary ii.non-standard

b.Length of an object may be measured by some other _____ objects.

i.smaller ii.bigger

c.Objects which are used to measure the length of other objects are called _____.

i.arbitrary ii.standard

d.The pan having more weight moves _____.

i. up ii.down

e. _____ gives us an idea of whether an object is heavy or light.

i.length ii.weight

2.Do as directed

i.

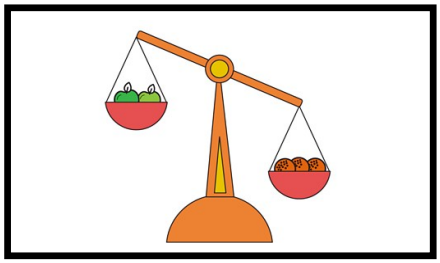

Tick the heavier object.

ODM EDUCATIONAL GROUP Changing your Tomorrow

ii.Circle the lighter object

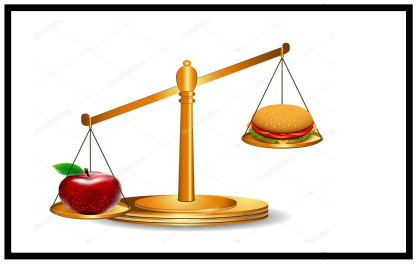

iii.Colour the heaviest object.

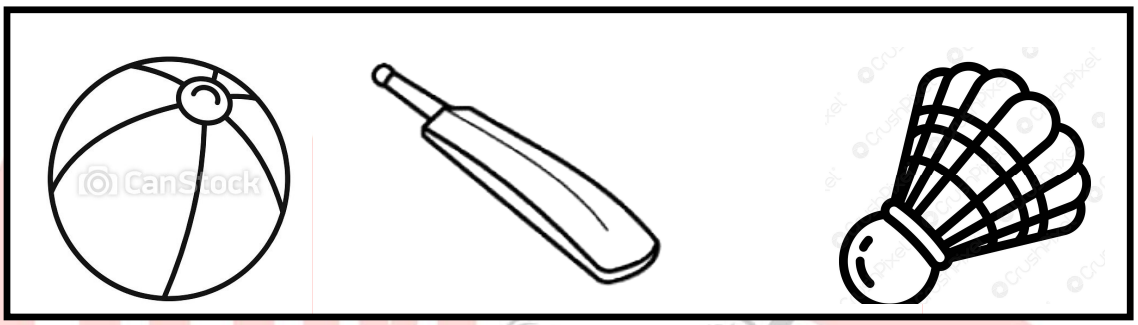

iv.

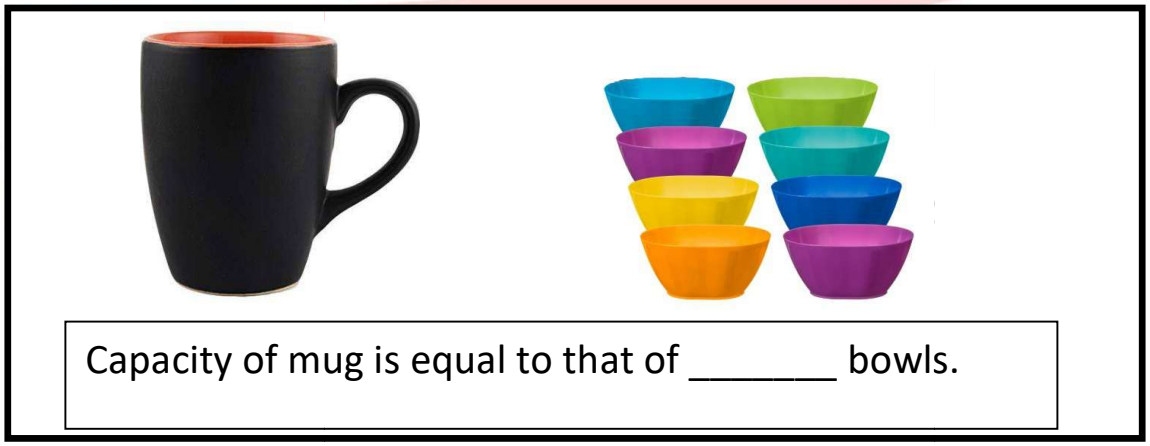

v.

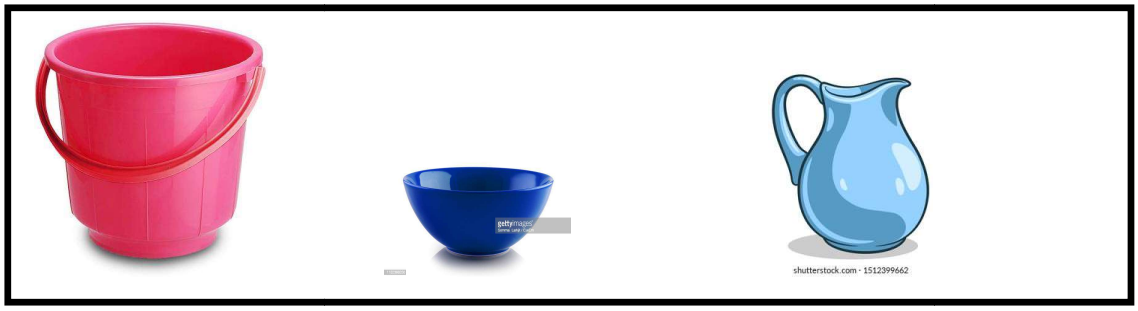

Cross the container whose capacity is maximum.

3.i.Fill in the blanks after measuring the objects using given arbitrary and non-standard units.

a.Your pencil box is _____ erasers long.

b.Width of the door is_____ cubits long.

c.My room's length is _____ steps long.

ii.Draw the pictures.

A cubit

A handspan

_____ x _____