ODM EDUCATIONAL GROUP
Changing your Tomorrow

CLASS : I
SUBJECT : MATHEMATICS
CHAPTER NUMBER: 11
CHAPTER NAME : MEASUREMENT
SUBTOPIC : TIME AND CLOCK

DRAWING HANDS OF A CLOCK

Website: www.odmegroup.org
Email: info@odmps.org
Toll Free: 1800 120 2316
Sishu Vihar, Infocity Road, Patia, Bhubaneswar- 751024

The Hands of Time

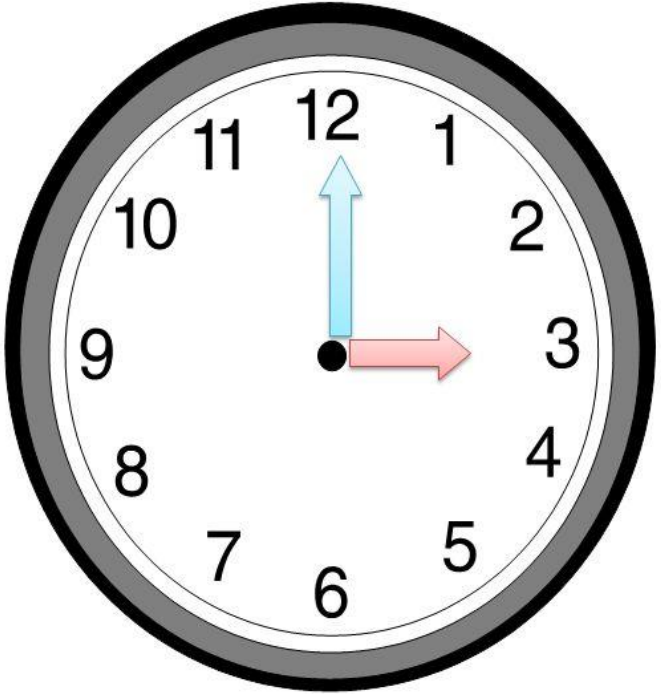

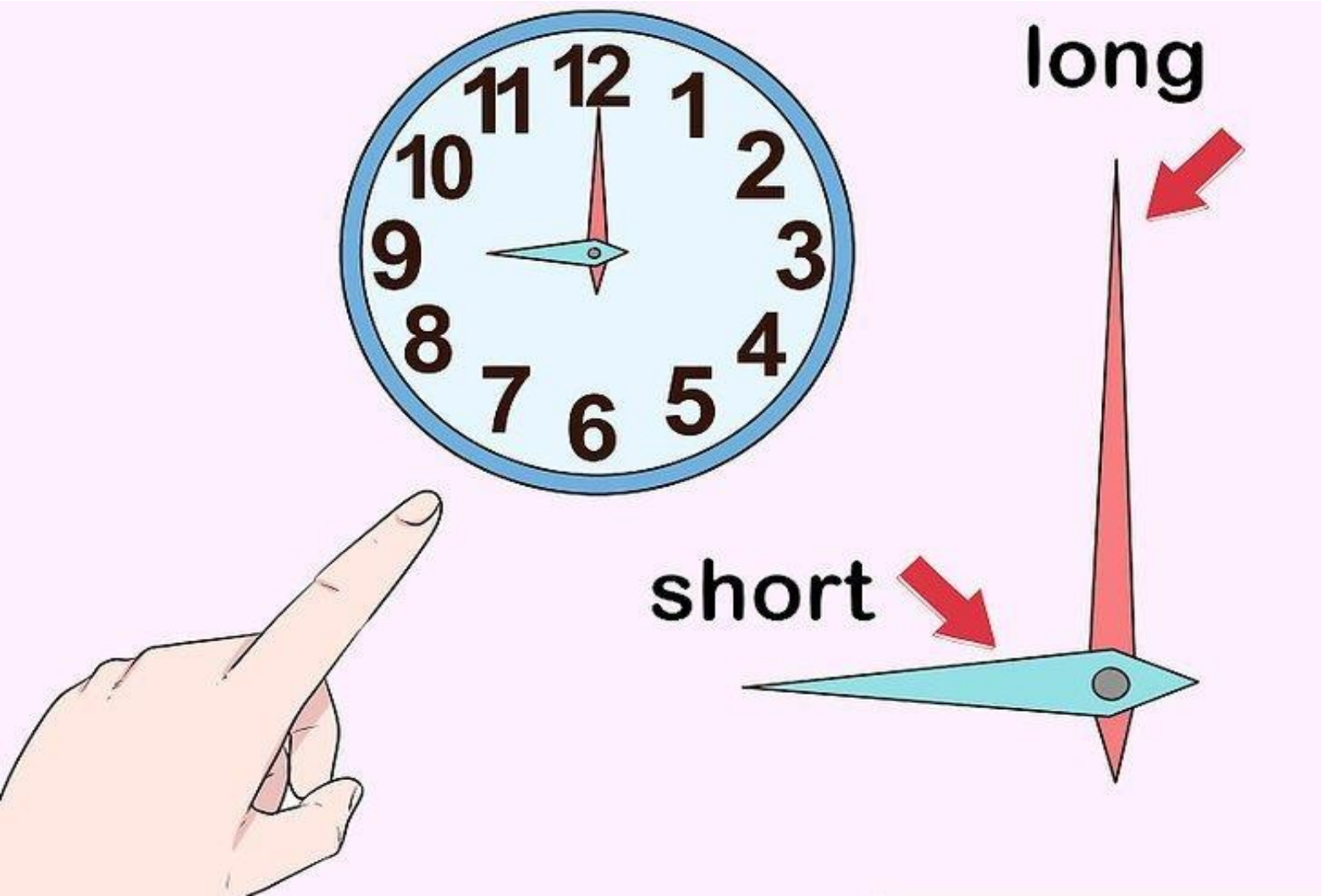

The clock has two hands:

- The long hand is the minute hand
- The short hand is the hour hand:

ODM EDUCATIONAL GROUP
Changing your Tomorrow

CLOCK WITH MINUTES

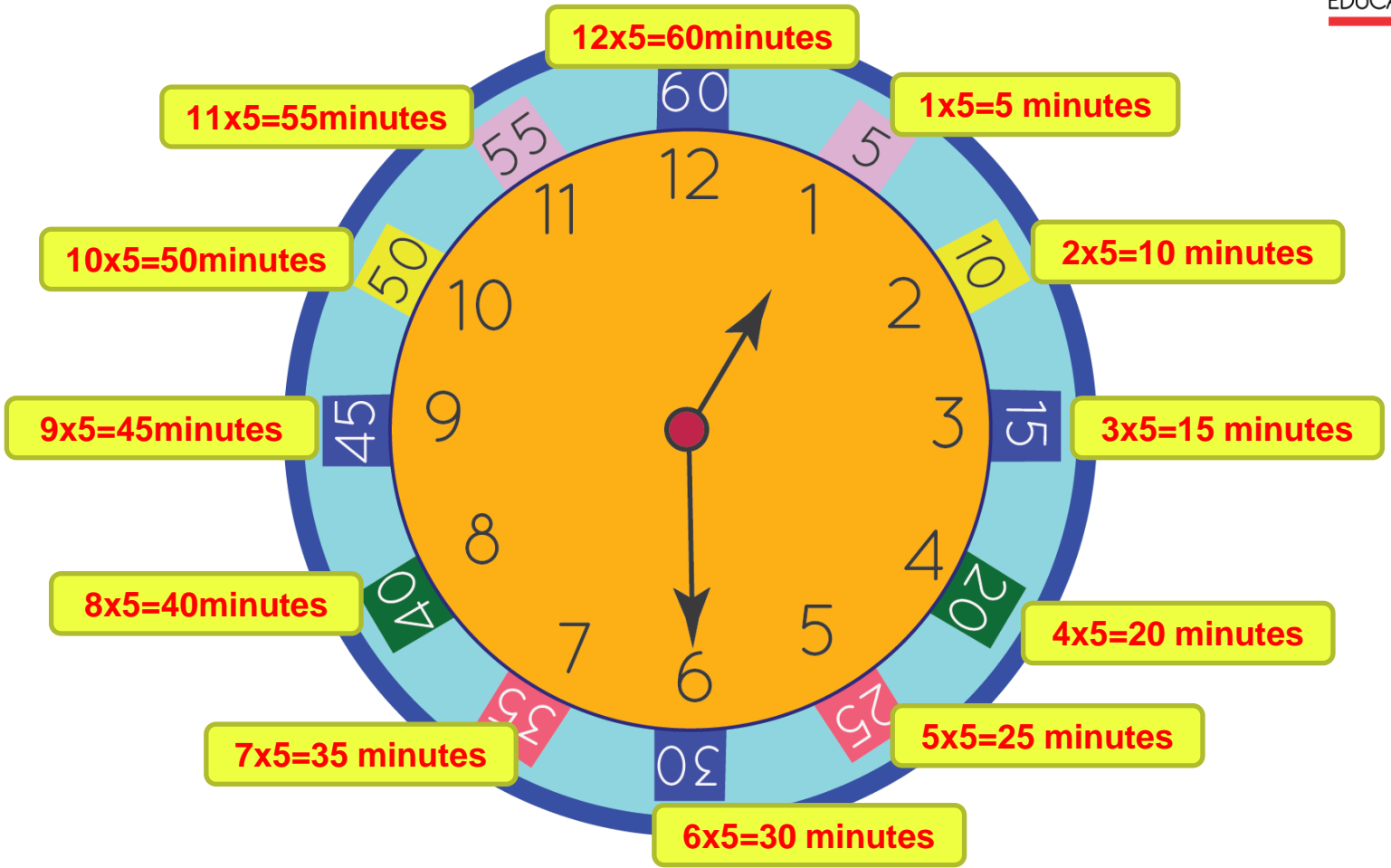

Match the clock with the time by drawing lines.

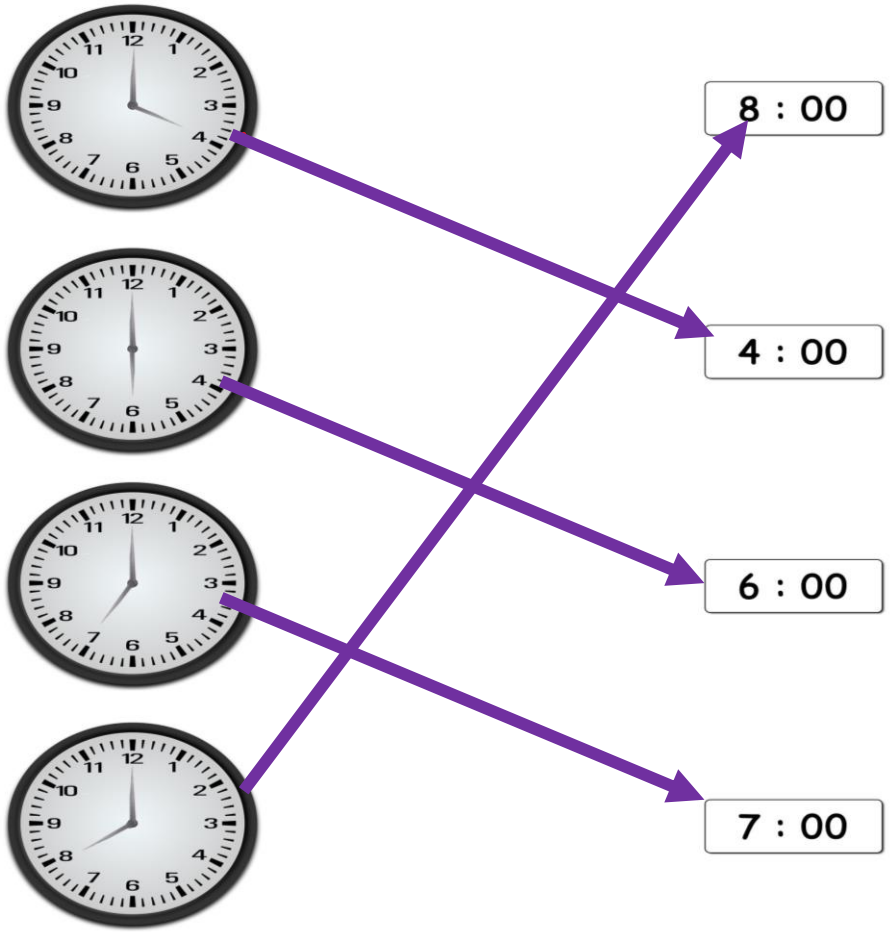

ACTIVITY

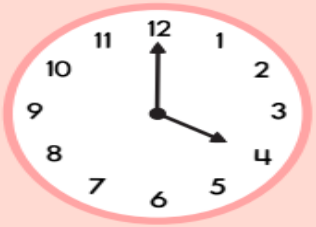

Read the clock. Then circle the correct time below.

3:00 **4:00**

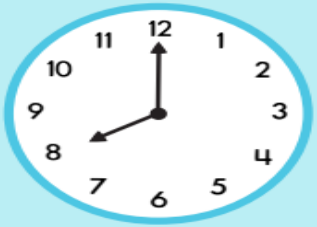

8:00 12:00

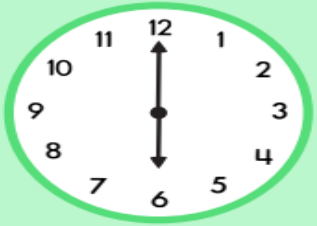

6:00 9:00

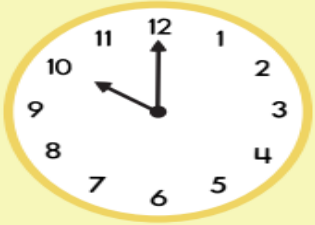

1:00 **10:00**

ACTIVITY

Class work in Note book

ODM EDUCATIONAL GROUP
Changing your Tomorrow

B)Draw the hands of the clocks to tell the given time.

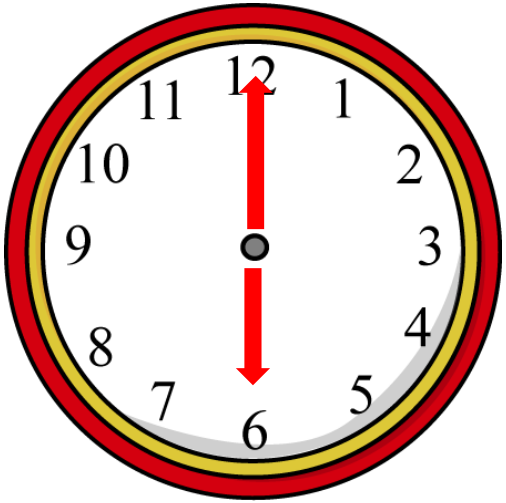

We get up at 6 O’clock

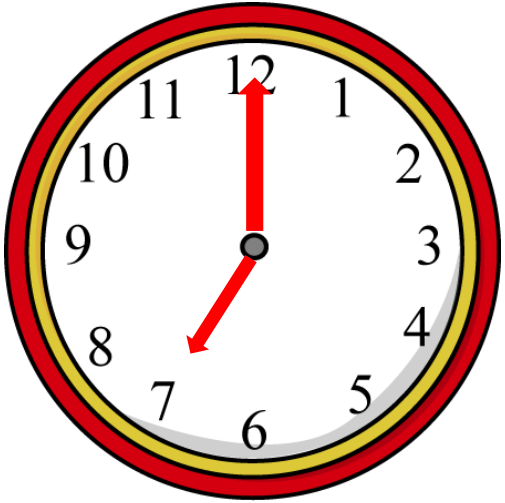

We go to school at 7 O’clock

Class work

B)Draw the hands of the clocks to tell the given time.

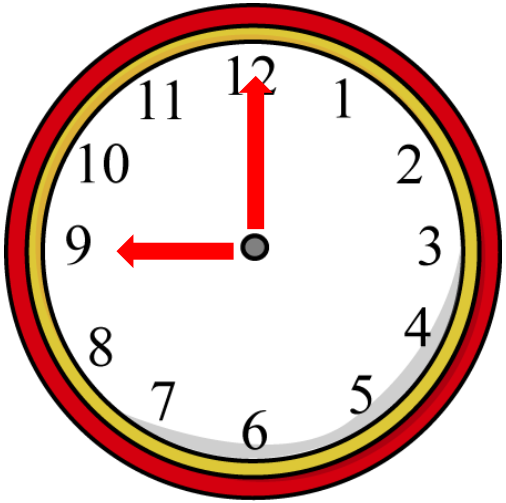

Father goes to office at 9 O’clock

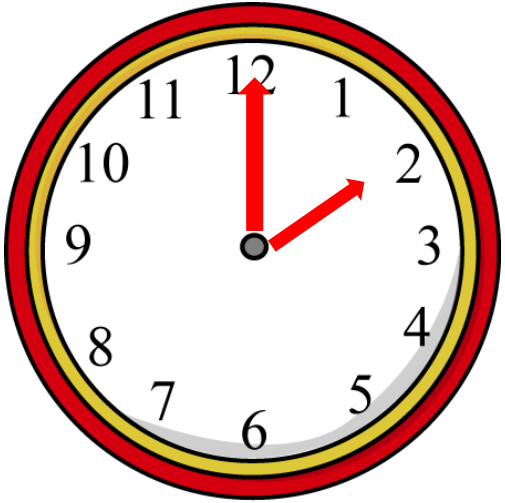

We eat our lunch at 2 O’clock

Class work

ODM EDUCATIONAL GROUP
Changing your Tomorrow

B)Draw the hands of the clocks to tell the given time.

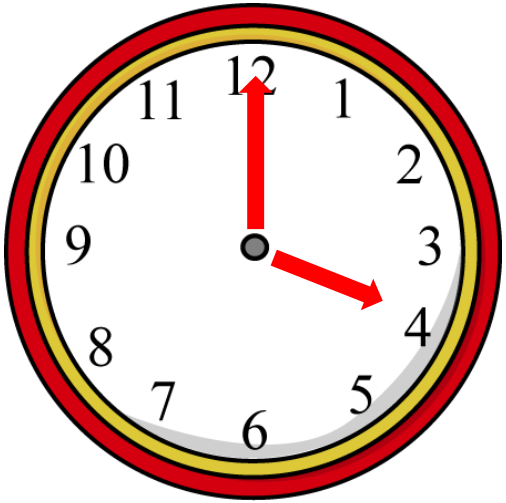

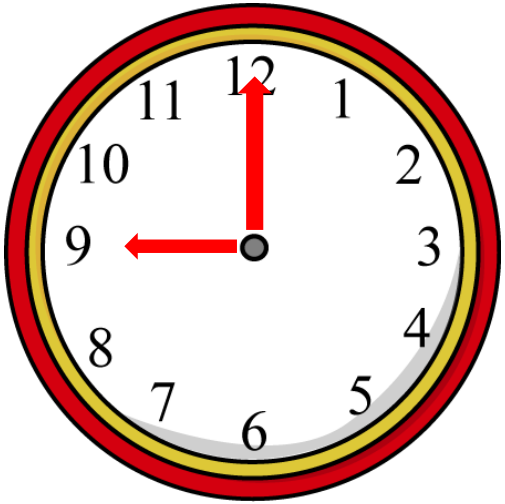

We play
at 4 O’clock

We go to bed
at 9 O’clock

SUB	HOME ASSIGNMENT
Mathematics	_____

LEARNING OUTCOME :

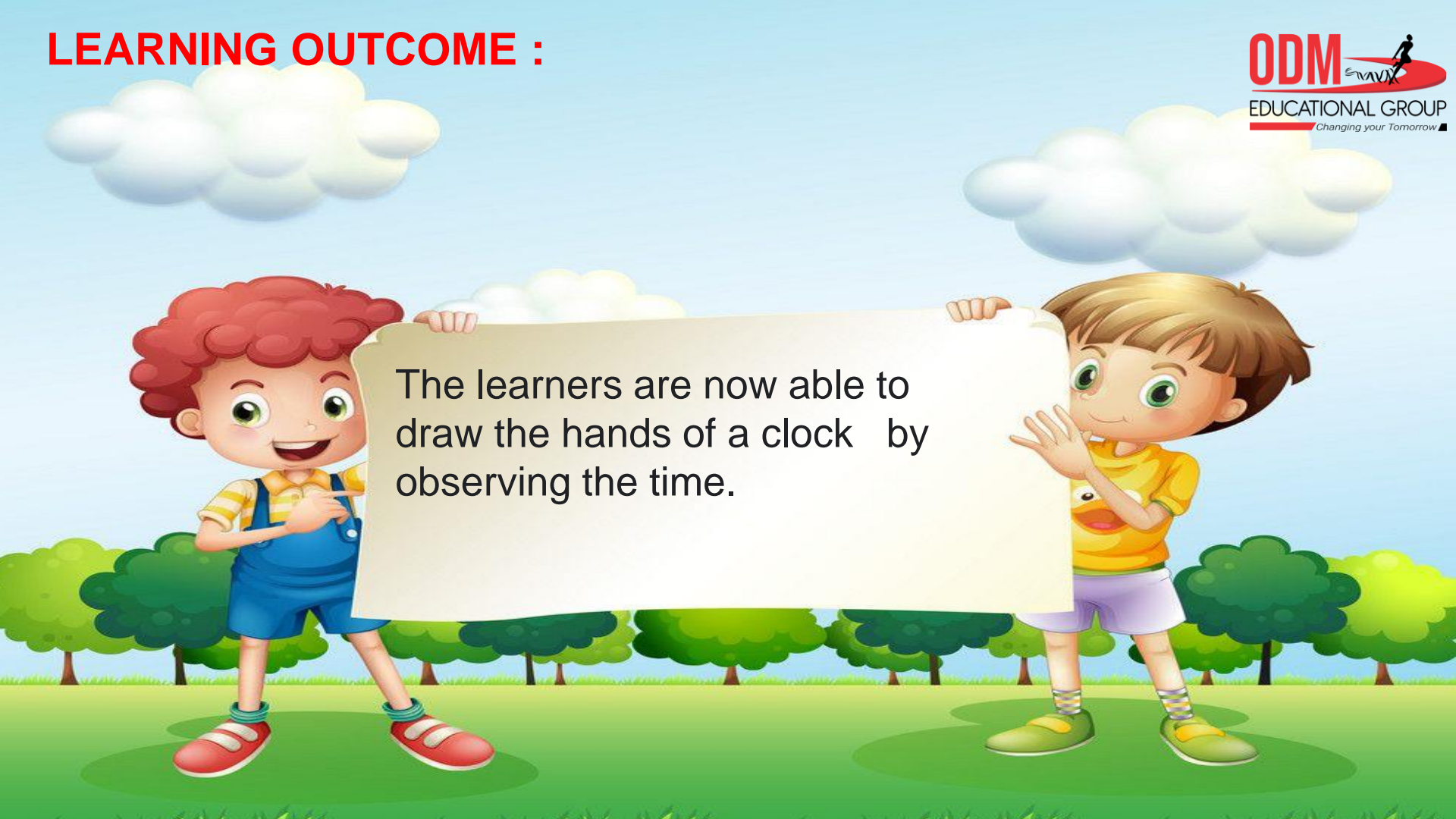

The learners are now able to draw the hands of a clock by observing the time.

ODM EDUCATIONAL GROUP
Changing your Tomorrow

THANKING YOU

ODM EDUCATIONAL GROUP