ODM EDUCATIONAL GROUP
Changing your Tomorrow

WELCOME TO ON LINE CLASS

CLASS-UKG

SUBJECT-MATHS

TOPIC-EQUAL TO,GREATER THAN & LESS THAN

(Bk pg 63 & 64)

LESS THAN / GREATER THAN

LESS THAN

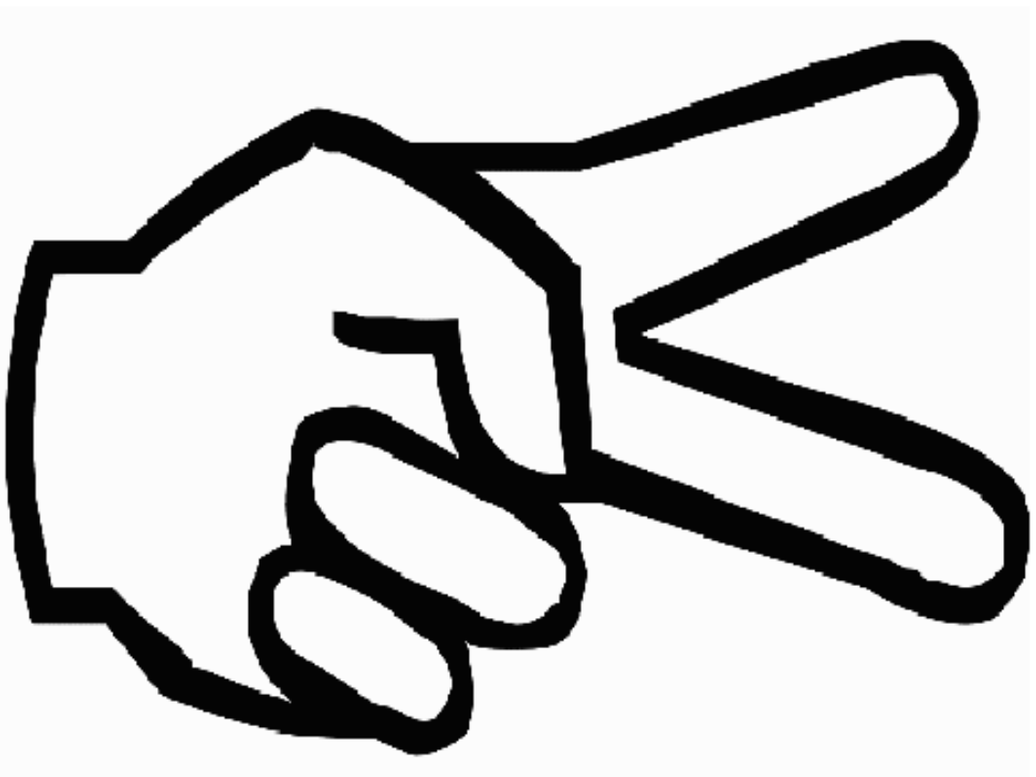

GREATER THAN

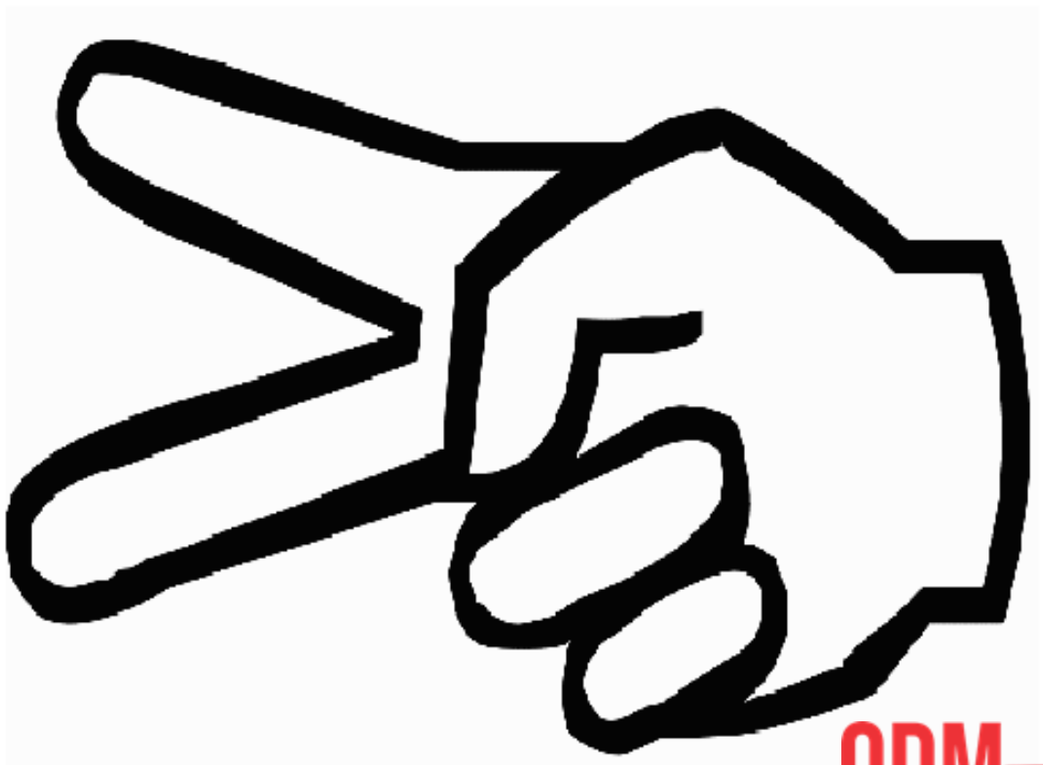

ODM EDUCATIONAL GROUP
Changing your Tomorrow

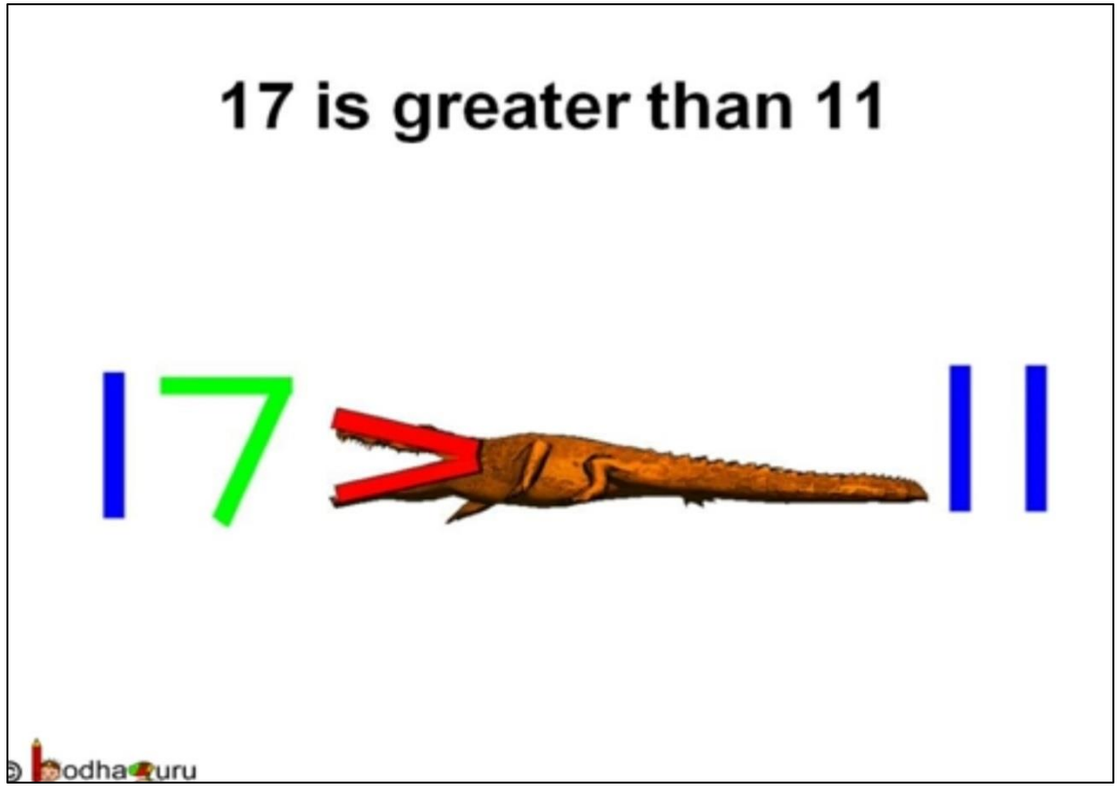

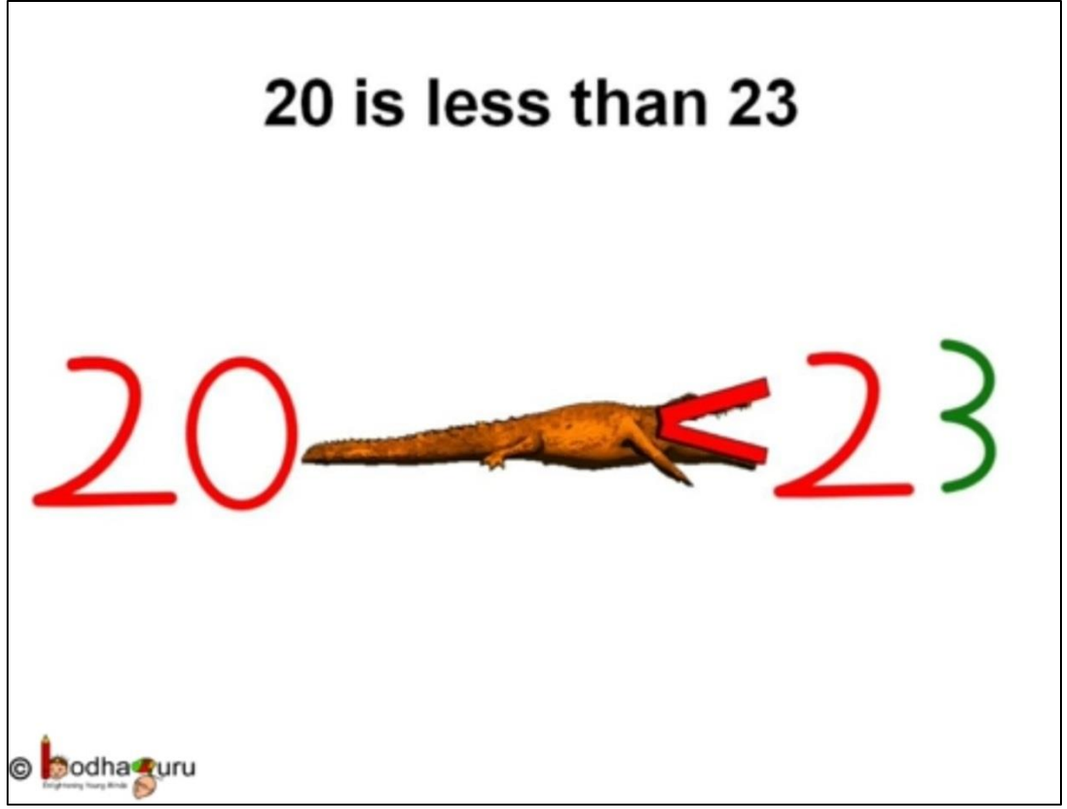

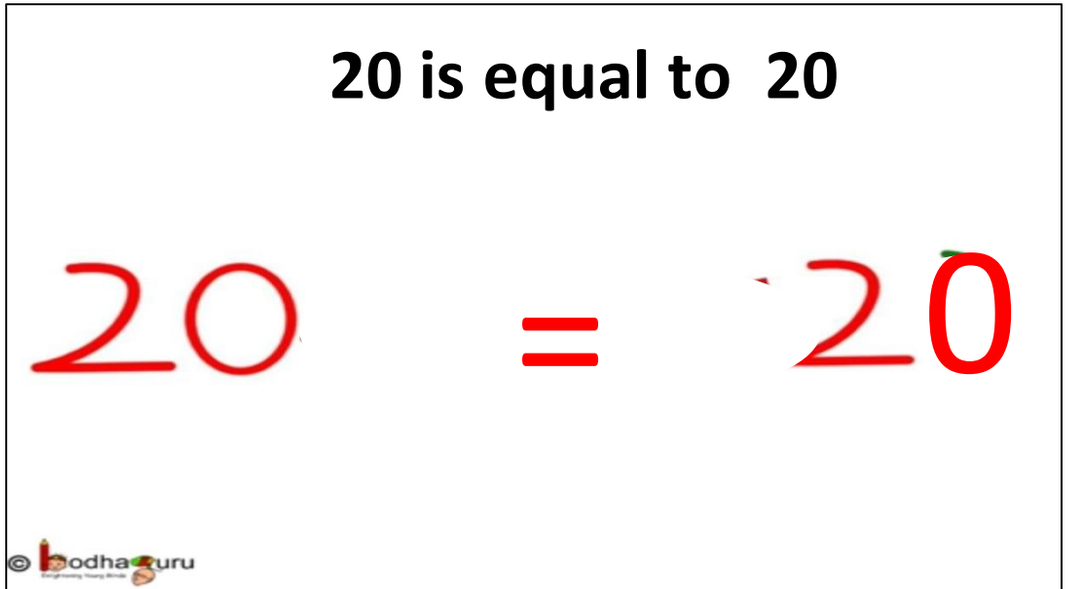

ODM EDUCATIONAL GROUP
Changing your Tomorrow

Which number Coco will eat ?

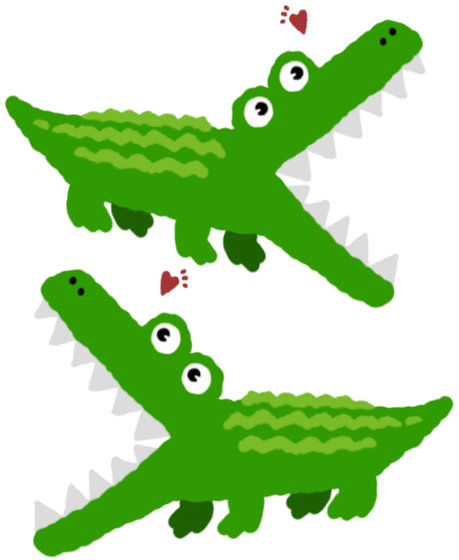

40

42

32

28

43

43

41

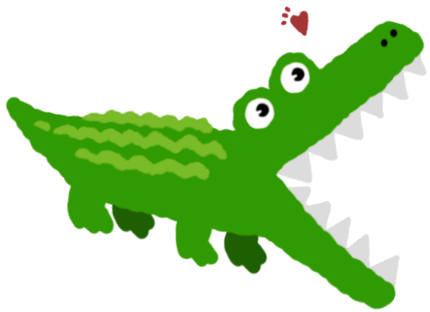

50

>

<

=

ODM EDUCATIONAL GROUP
Changing your Tomorrow

PUT THE CORRECT SIGN(<, > & =)

31	<	45
23	>	12
38	=	38

ODM EDUCATIONAL GROUP
Changing your Tomorrow

CW
16.8.21

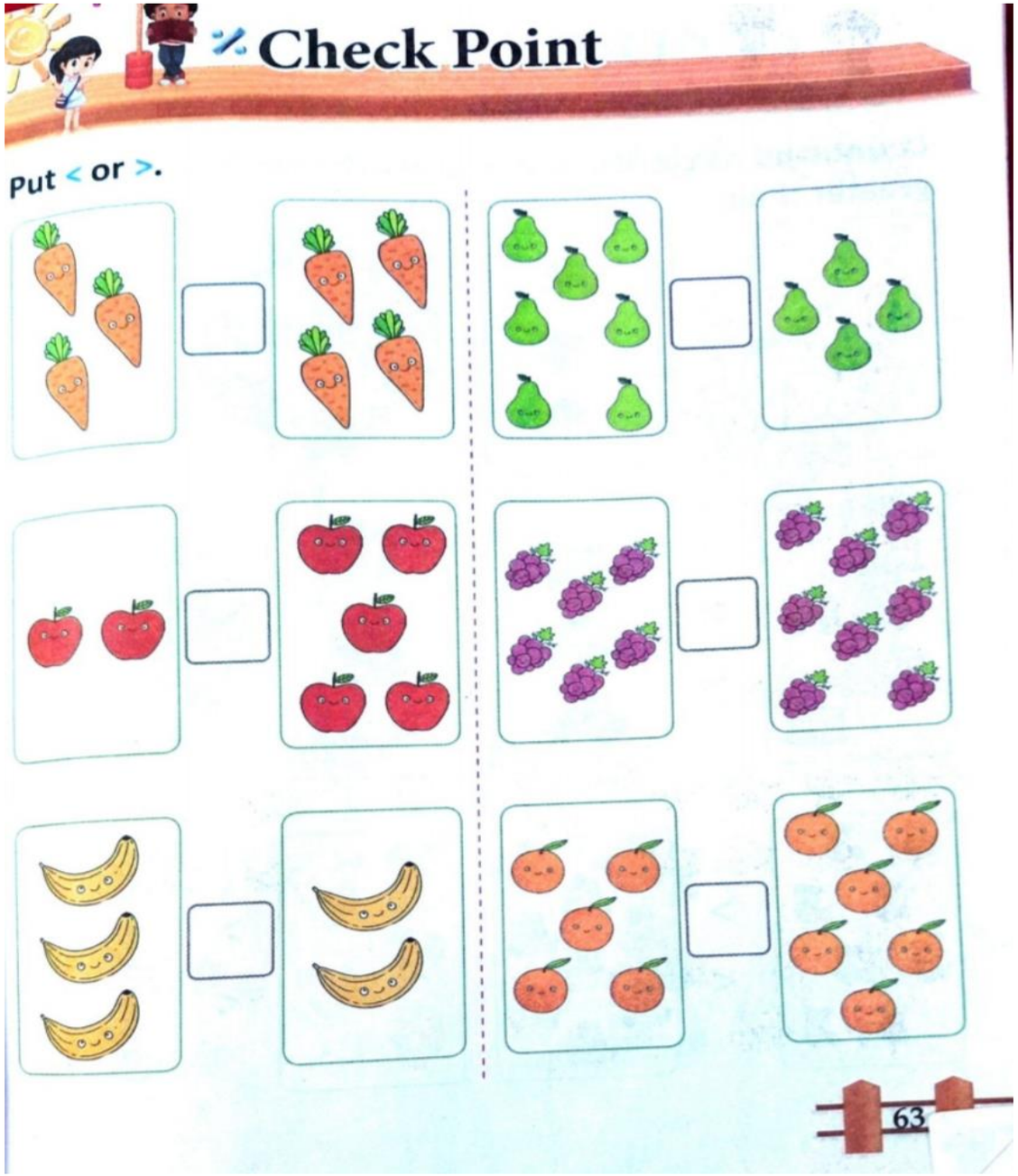

Check Point

Put < or >.

ODM EDUCATIONAL GROUP
Changing your Tomorrow

HW
16.8.21

Once Again

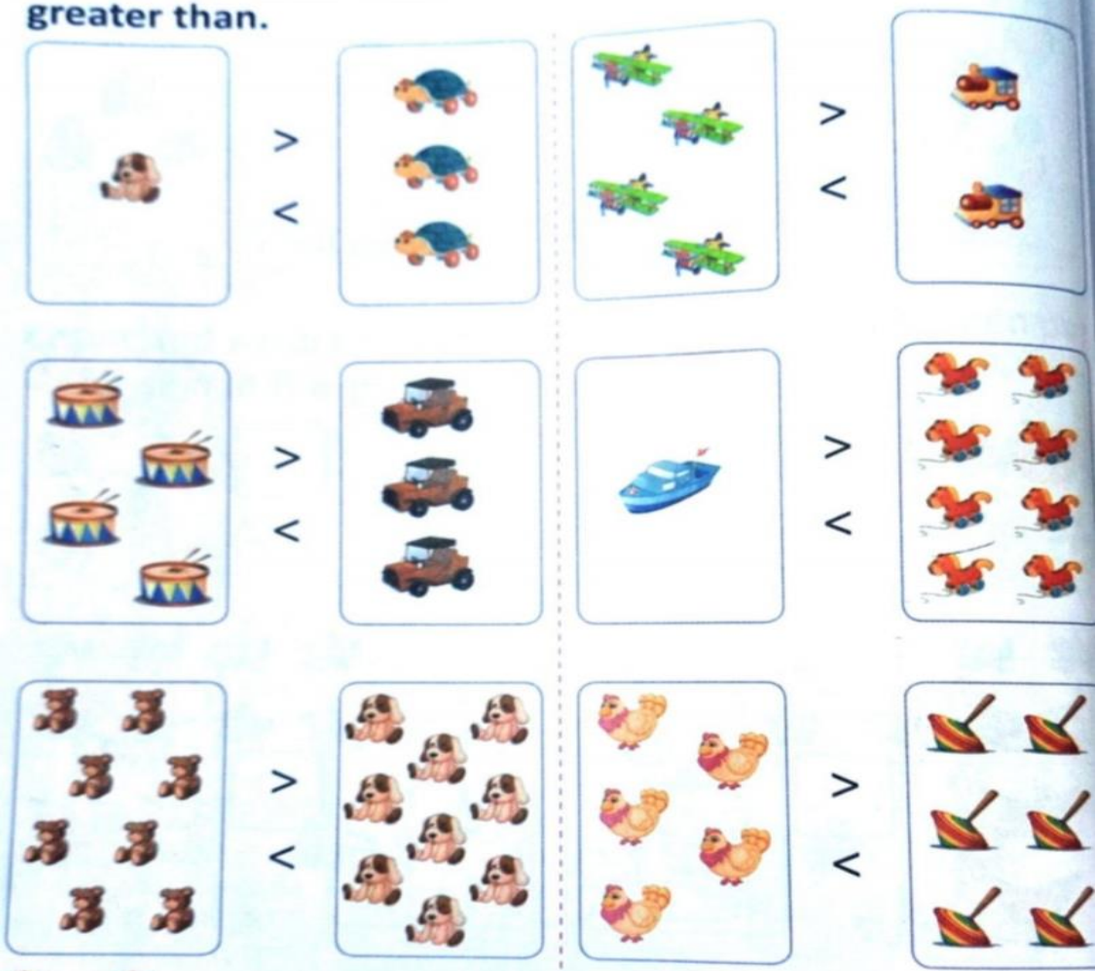

Count and circle the correct sign to show less than or greater than.

ODM EDUCATIONAL GROUP
Changing your Tomorrow

THANKING YOU

ODM EDUCATIONAL GROUP

CHANGING YOUR TOMORROW

Website: www.odmegroup.org
Email: info@odmps.org

Toll Free: **1800 120 2316**
Sishu Vihar, Infocity Road, Patia, Bhubaneswar- 751024