ODM EDUCATIONAL GROUP
Changing your Tomorrow

SESSION : 8
CLASS : I
SUBJECT : MATHEMATICS
CHAPTER NUMBER:4
CHAPTER NAME :COMPARISON OF NUMBERS
SUBTOPIC : REVIEW

Website: www.odmegroup.org
Email: info@odmps.org
Toll Free: 1800 120 2316
Sishu Vihar, Infocity Road, Patia, Bhubaneswar- 751024

LET’S HAVE A QUICK RECAP

Activity - 1

Let’s play with Rainbow

ODM EDUCATIONAL GROUP
Changing your Tomorrow

What number is this?

Tens

Ones

46

63

Activity - 2

Form 2-digit numbers using the given digits
Now arrange the numbers in order

Method - 1

Smallest

Greatest

22 33 55

23 25 32 35 52 53

2,3,5

Find the Greatest and Smallest Number formed by the digits

Method - 2

Greatest Number

T	O

7 8 9

Smallest Number

T	O

Points to remember

NB: We have to place ‘0’ in ones place only If we write ‘0’ in tens place the number will become a one-digit number. E.g. 01,02

T	O
~~0~~	~~1~~

= ~~01~~

10 ✓

This is a one digit number

NB: The greatest 2-digit number is 99

NB: The smallest 2-digit number is 10

Tricks to learn before and after numbers

QDM EDUCATIONAL GROUP
Changing your Tomorrow

41 42 43 44 45 46 47 48 49 50

What comes just before?

44 45

49 50

What comes just after?

41 42

46 47

Cw Do in Maths note book

ODM EDUCATIONAL GROUP
Changing your Tomorrow

Review

1. Write True or False for the following statements.

(a) 29 is lesser than 33. ..... True

(b) 45 comes after 46. ..... False

(c) 98 is greater than 89. ..... True

(d) 90 is the greatest 2-digit number. ..... False

Cw Do in Maths note book

ODM EDUCATIONAL GROUP
Changing your Tomorrow

2. Fill in the blanks using suitable words/signs.

(a) 84 comes between 83 and 85.

(b) 31 is > 30.

(c) 1 comes just after 0.

(d) 98 comes just before 99.

Cw Do in Maths note book

ODM EDUCATIONAL GROUP
Changing your Tomorrow

3. Fill in the blanks using appropriate symbols or numbers.

(a) 91 > 90

(b) 43 < 45

(c) 27 = 27

(d) 90 < 91

SUB	HOME ASSIGNMENT
Mathematics	Practice book page 35

LEARNING OUTCOME :

ODM EDUCATIONAL GROUP
Changing your Tomorrow

The learners are now able to solve the question answers by themselves.

THANKING YOU

ODM EDUCATIONAL GROUP