ch-11 Patterns

Manasyu Das Std-3(A)

Worksheet

1. Complete the following:

1. 6 8 10 12 14 16

2. 80 75 70 75 60 65

3. 30 6 9 12 15 18

4. 30 40 50 60 70 80

5. 10 9 8 7 6 5

6. 1 2 1 2 1 2

7. 3 4 3 4 3 4

8. 6 7 6 7 6 7 6 7 6

SUCCESSFUL
Date
Page No.

9 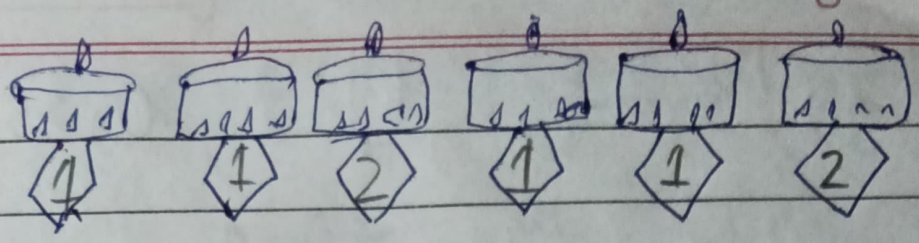

10 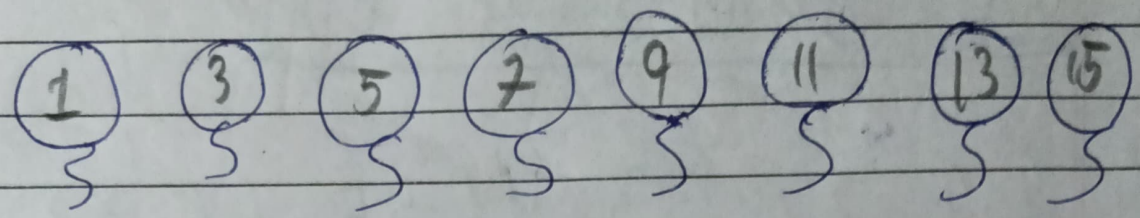

11. Do as directed:

Find the pattern rule.

1. 6, 8, 10, 12, 14, 16, 18, 20 start at 6, add 2 each time

2. 56, 49, 42, 35, 28, 21, 14, 7 start at 56, subtract 7 each time

3. 45, 40, 35, 30, 25, 20, 15, 10 start at 45, subtract 5 each time

Teacher's Signature.....

4. 12, 15, 18, 21, 24, 27, 30, 33 start at 12, add 3 each time

5. 11, 22, 33, 44, 55, 66, 77, 88 start at 11, add 11 each time