Chapter-13

Time

WORKSHEET

1. Fill in the blanks.

a.Thursday comes after wednesday.

b.July comes before August.

c.Republic Day is celebrated on 26th of January .

d. The longer hand is the minute hand.

e. The time from 12.00 to 12.00 is known as a.m.

2. Do as directed.

a.

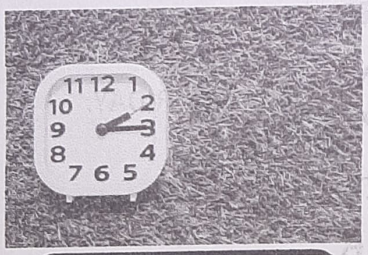

Write the time shown by each clock.

2.15

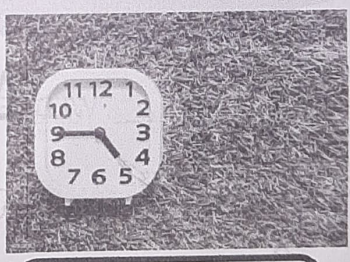

5.45

b. Draw the hands according to the given time.

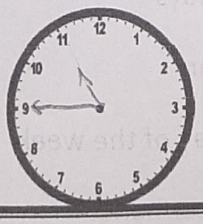

Quarter to 11

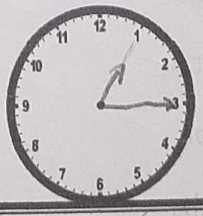

Quarter past 1

c. **Which days are known as weekend?**
Write the names in the given box.

Sunday	Saturday

d. **Write the given months in the correct tray.**

AUGUST NOVEMBER
FEBRUARY

Having 31 days	Having 30 days
August	November

e. **Write the missing days.**

MONDAY, Tuesday, WEDNESDAY, Thursday, FRIDAY.

3. **Match the followings.**

A	B
Saturday	3:30
Hour hand	366 days
Half past 3	1 year
Leap year	6th day of the week
12 months	Shorter hand.

XXXX