Chapter- 9

Multiplication

WORKSHEET

Q1. Choose the correct answer and fill in the blanks.

a. Multiplication is repeated addition (addition, subtraction, division)
b. 3 groups of 5 is equal to 3x5. (5+5+5, 3+5, 3x5)
c. 4 taken 6 times make 24. (24, 2, 20)
d. 6+6+6 can also be written as 3x3. (3x6, 6x3, 3+6)
e. 5 fives are 5 tens. (2 tens 5 ones, 5 tens 2 ones, 2 tens 0 one)

Q2. Match the following.

a. 7 groups of 5	a. Seventy- two
b. 5 taken 4 times	b. Eighteen
c. Nine twos are	c. Twenty
d. 8 times 6	d. Thirty-five
e. 9 x 8	e. Forty- eight

Q3. Do as directed.

a.

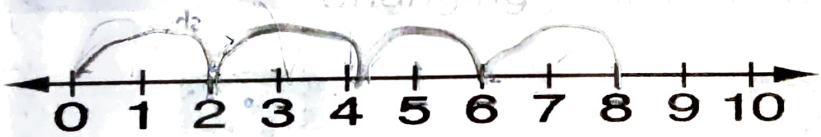

Multiply on a number line.

4 x 2 = 8

b.

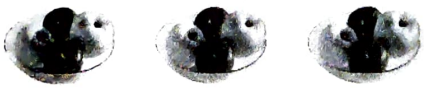

Fill in the blanks.

3 groups of 4 apples = 12

3 x 4 = 12

c. **Multiply and write the answer.**

T	O
4	3
x	2
8	6

H	T	O
2	3	4
X		2
4	6	8

d.

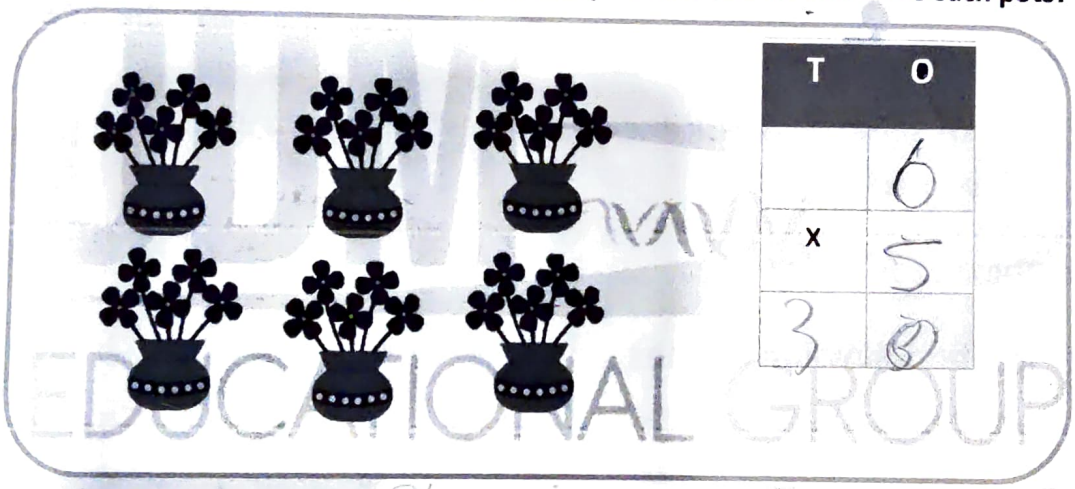

There are 5 flowers in a pot. How many flowers will be there in 6 such pots?

T	O
	6
x	5
3	0

EDUCATIONAL GROUP
Changing your Tomorrow

e. **Multiply and write the product.**

T	O
3	
4	8
X	4
19	2

T	O
1	
5	3
X	6
26	8