Rudranshi mishra, class-3, sec-c
School no- 6616, worksheet, ch-8

DATA HANDLING

(1) How many girls are in John's batch? 44

2. How many boys are in John's batch? 46

3 How many girls don't come walking? 41

4 How many boys come in the school bus and in their car? 34

(11)

Types of fruits	Number of fruits	Tally marks
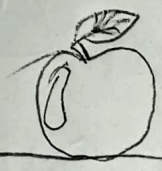	9	~~IIII~~ IIII
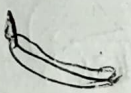	5	~~IIII~~
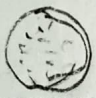	8	~~IIII~~ III
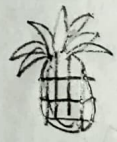	3	III
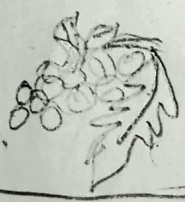	6	~~IIII~~ I
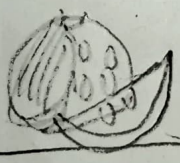	2	II

(111) Which fruit is sold maximum? Apple

2 Which fruit is sold the least? Water melon