ANSHIKA HOTTA STD-II SEC-FLOWER BDA
9138

Chapter- 7

Division

WORKSHEET

1.Choose the correct answer and fill in the blanks.

a.The answer obtained after division is called the quotient.

i.Divisor ii.Remainder iii.Quotient ✓

b.When any number is divided by 1,the quotient is the number itself.

i.itself ✓ **ii.Zero iii.1**

c.15 ÷ 3 = 5

i.12 ii.5 ✓ **iii.10**

2.Write TRUE for correct answer and FALSE for wrong answer.

i. A number can not be divided by 0.(TRUE **)**

ii. The number which is being divided is the divisor. (FALSE **)**

iii.12 ÷ 12 = 12 (FALSE **)**

3.Do as directed.

i.

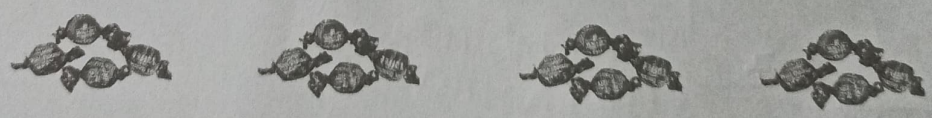

Raju wishes to share 16 toffees among her 4 friends.How many toffees each will get?

Everyone has 4 **toffees.**

We write 16 ÷ 4= 4.

ii.

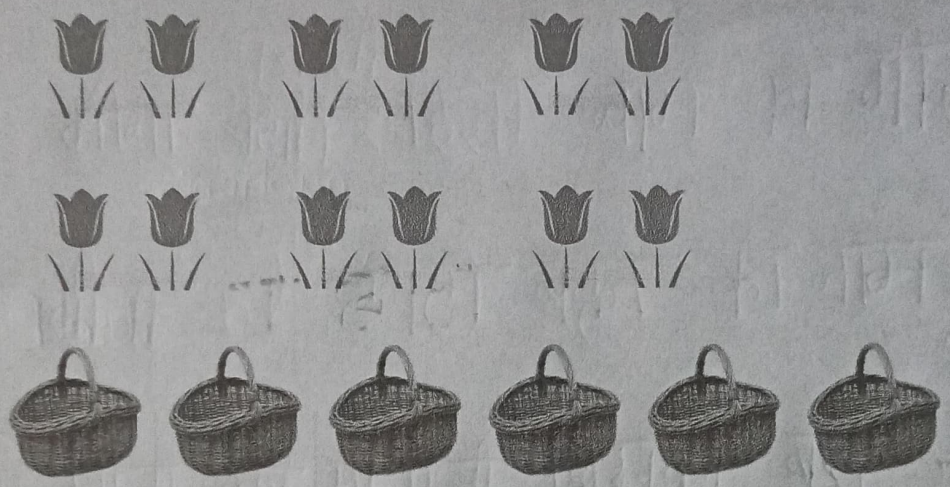

Put 12 flowers equally in 6 baskets.How many flowers will be there in each basket?

Basket 1: 2 , **Basket 2:** 2 , **Basket 3:** 2 ,

Basket 4: 2 , **Basket 5:** 2 , **Basket 6:** 2 ,

iii.

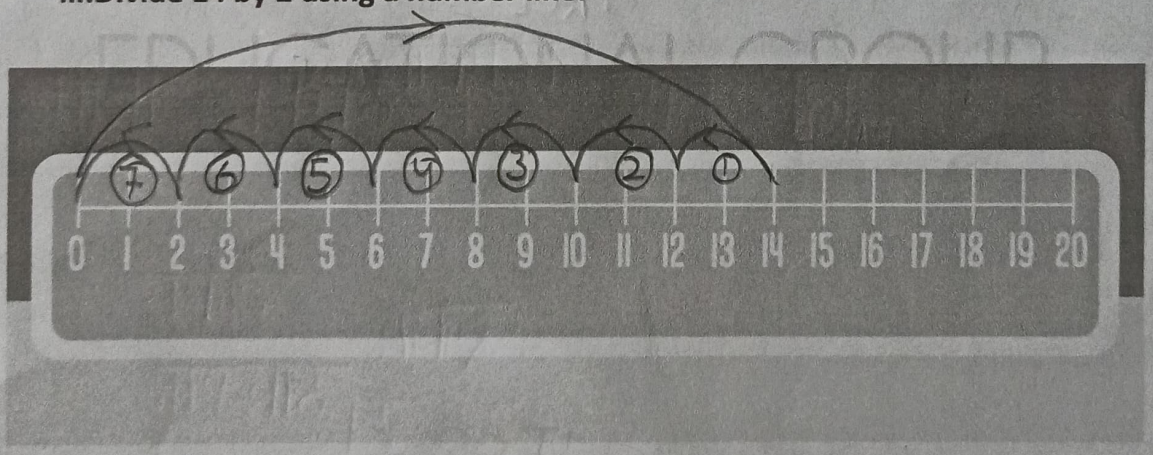

Divide 14 by 2 using a number line.

14 ÷ 2= 7

iv.Fill in the blanks.

35 ÷ 5= 7

7 **× 5 = 35**

3.Solve the following.

i.

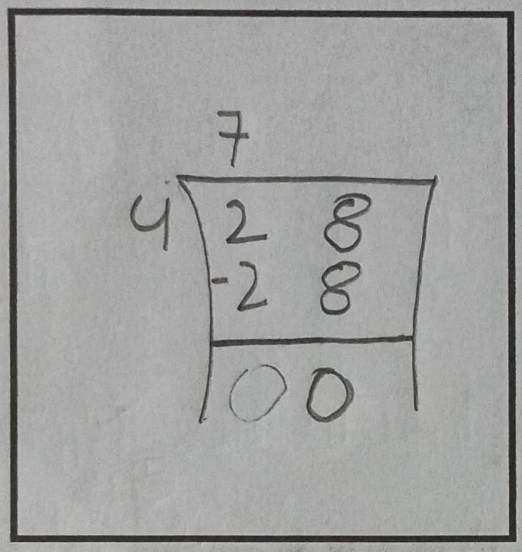

Divide 28 ice -creams equally among 4 students.

ii.

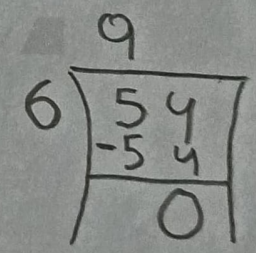

Raj reads 54 pages of a book in 6 days. How many pages did she read in a day ?

Number of pages = 54

Number of days = 6

Pages read in one day =

So,she reads 9 pages in a day.

Is reading book a good habit? Yes/no (Put tick).

******