Name- Rudransh Behera School no.- 6519
Std- III Sec- B Math- Data Handling

1-

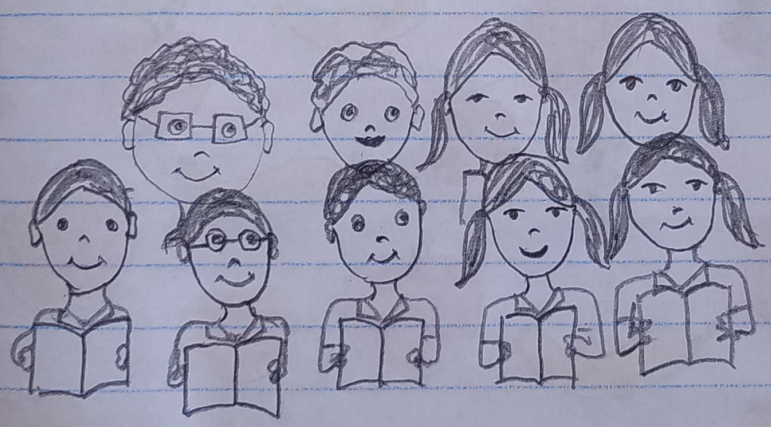

Fill in the blanks

John does a survey of all his batch mates. This was the result.

	No. of boys	No. of girls
Came in school bus	28	9
Came walking	12	3
Came in their car	6	32

Use the table above to write down the answers to these questions-

1- How many girls are in John's batch?- 46

2- How many boys are in John's batch?- 44

3- How many girls don't come walking?- 41

4- How many boys come in the school bus and in their car?- 34

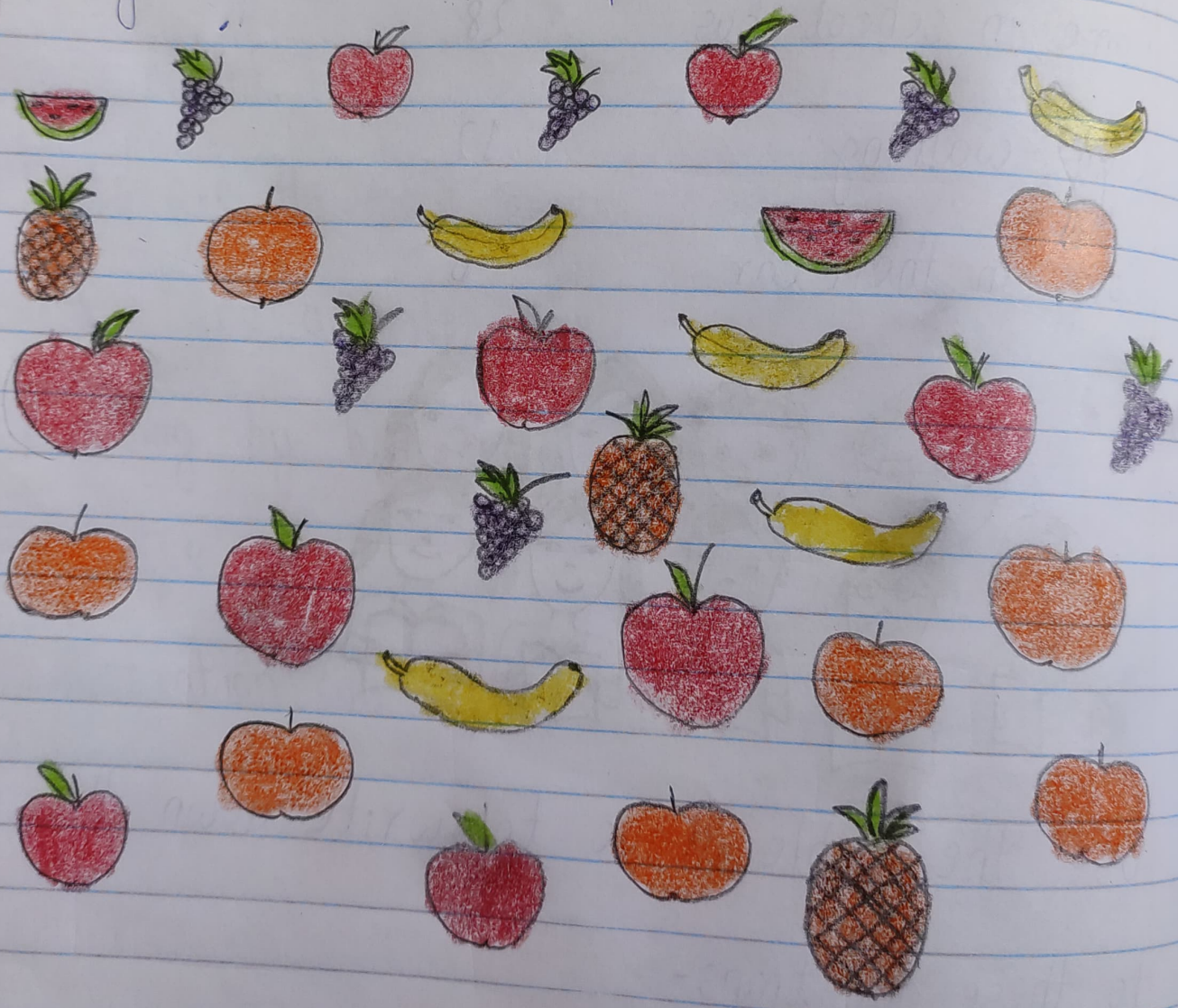

II- Do as directed:-

A fruitseller records the sale of his selling items during a week in his shop as follows:-

Represent the information in a tabular form using tally marks and answer the following questions

TYPES OF FRUITS	NO. OF FRUITS	TALLY MARKS
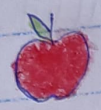	9	~~||||~~ ||||
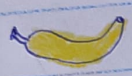	5	~~||||~~
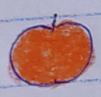	8	~~||||~~ |||
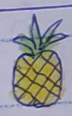	3	|||
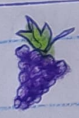	6	~~||||~~ |
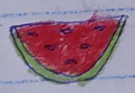	2	||

1- Which fruit is sold maximum? - Apple

2- Which fruit is sold the least? - Watermelon