DIBYAJYOTI JENA
CLASS - II-C, ROLL NO - 17

Chapter- 9

Measurement

WORKSHEET

1.Choose the correct answer and fill in the blanks.

a.The body parts are the non-standard **units of length.**

i.arbitrary ii.non-standard ✓

b.Length of an object may be measured by some other smaller **objects.**

i.smaller ✓ **ii.bigger**

c.Objects which are used to measure the length of other objects are called arbitrary.

i.arbitrary ✓ **ii.standard**

d.The pan having more weight moves down.

i. up ii.down ✓

e. Weight **gives us an idea of whether an object is heavy or light.**

i.length ii.weight ✓

2.Do as directed

i.

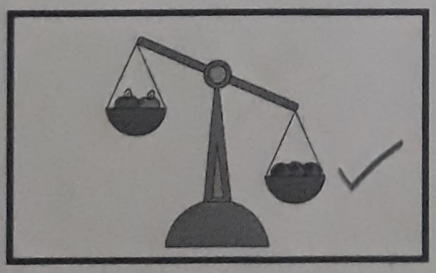

Tick the heavier object.

ODM EDUCATIONAL GROUP
Changing your Tomorrow

ii.Circle the lighter object

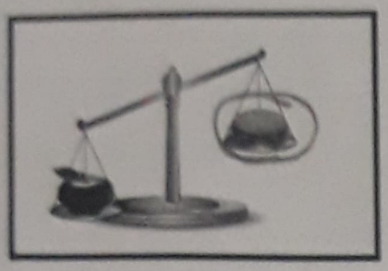

iii.Colour the heaviest object.

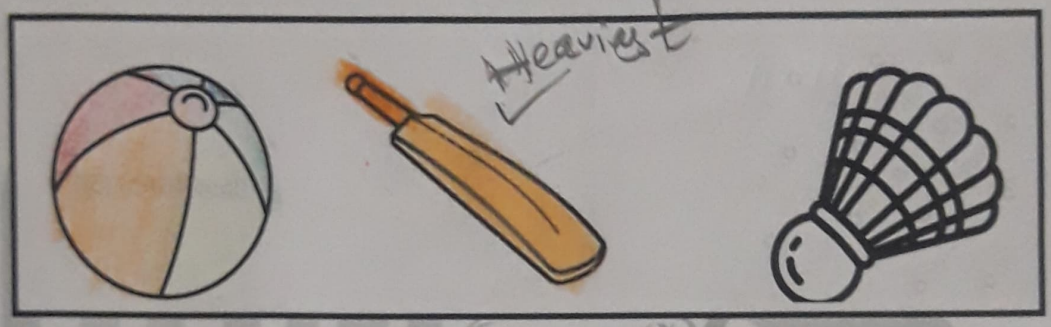

iv.

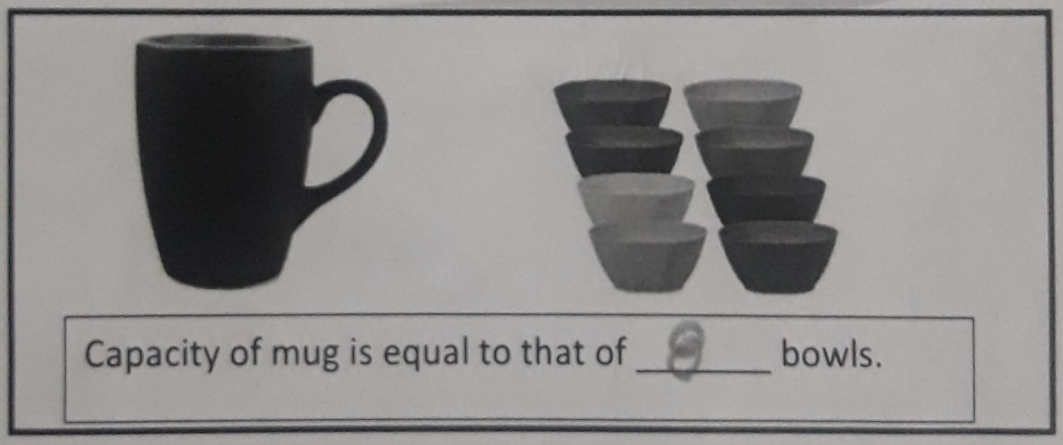

v.

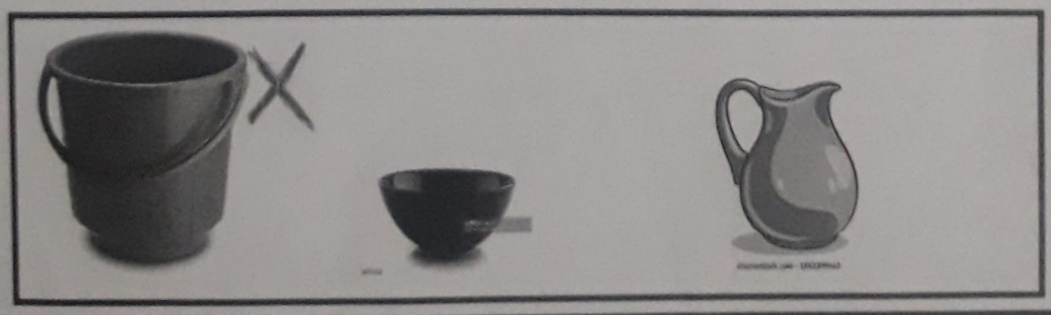

Cross the container whose capacity is maximum.

3.i.Fill in the blanks after measuring the objects using given arbitrary and non-standard units.

a.Your pencil box is ___3___ erasers long.

b.Width of the door is ___5 & half___ cubits long.

c.My room's length is ___20___ steps long.

ii.Draw the pictures.

A cubit

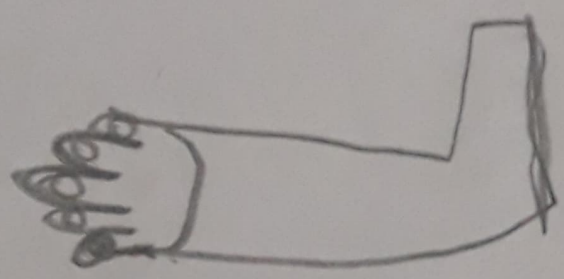

A handspan

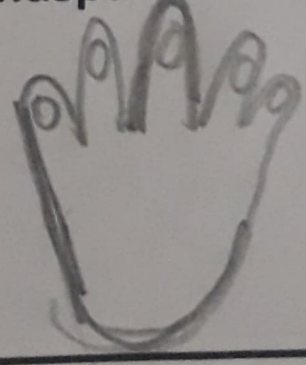

EDUCATIONAL GROUP
ur Tomorrow

_____ x _____