Chapter- 9

Measurement

WORKSHEET

1.Choose the correct answer and fill in the blanks.

a.The body parts are the non-standard **units of length.**

i.arbitrary ii.non-standard

b.Length of an object may be measured by some other smaller **objects.**

i.smaller ii.bigger

c.Objects which are used to measure the length of other objects are called arbitrary **.**

i.arbitrary ii.standard

d.The pan having more weight moves down **.**

i. up ii.down

e. weight **gives us an idea of whether an object is heavy or light.**

i.length ii.weight

2.Do as directed

i.

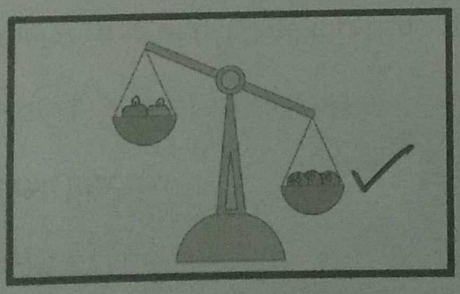

Tick the heavier object.

ii.

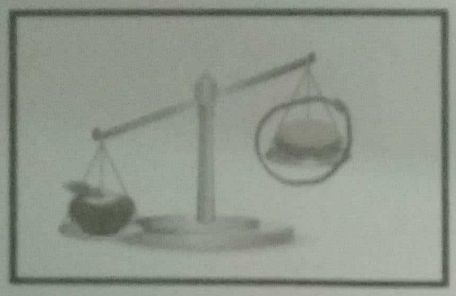

Circle the lighter object

iii.Colour the heaviest object.

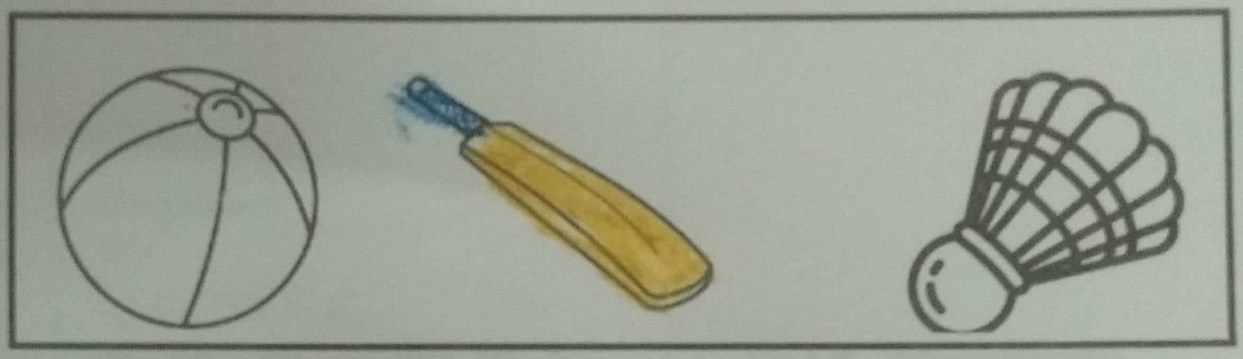

iv.

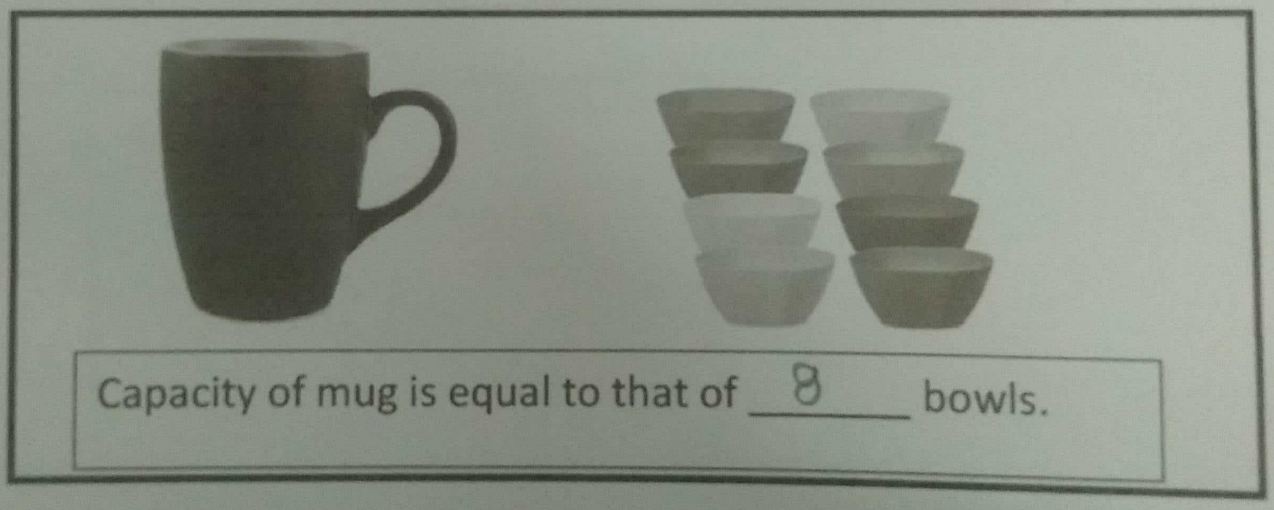

Capacity of mug is equal to that of 8 bowls.

v.

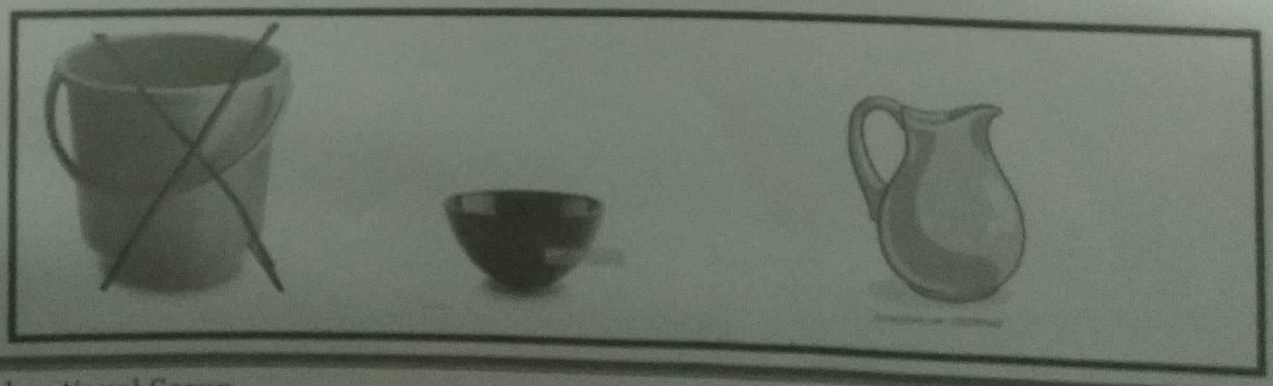

Cross the container whose capacity is maximum.

3.i.Fill in the blanks after measuring the objects using given arbitrary and non-standard units.

a.Your pencil box is ___6___ erasers long.

b.Width of the door is ___2___ cubits long.

c.My room's length is ___18___ steps long.

ii.Draw the pictures.

A cubit

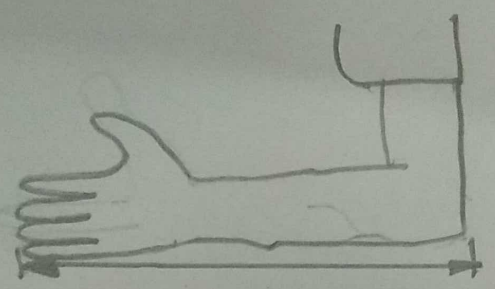

A handspan

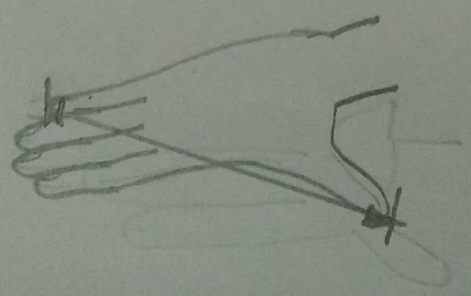

_____ x _____