Ch-8 Geometry

WORKSHEET

1. Choose the correct answer and

a. A triangle has 3 vertices.

b. The square has 4 equal Sides.

c. A hexagon has 6 Sides.

2. write TRUE for correct answer and FALSE for wrong answer.

i. A rectangle has 2 equal diagonals. (TRUE)

ii. A sphere has 2 flat faces. (FALSE)

iii. we draw straight lines by using a ruler. (TRUE)

3. Do as directed.

Name the shapes.

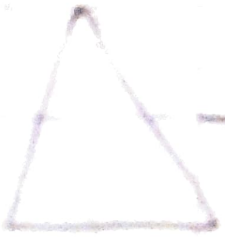

→ Triangle

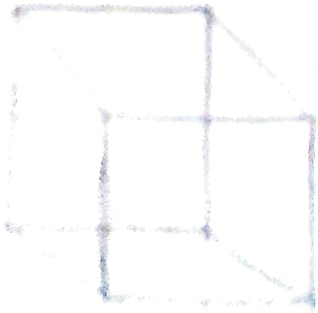

→ Cube

ii. Identify the shapes of given objects.

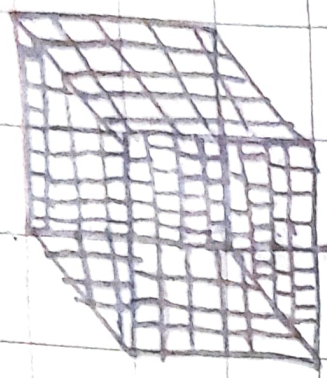

→ Cube

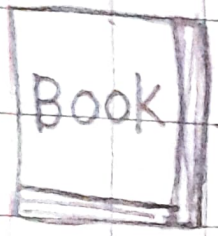

→ Rectangle

iii. Circle the object having:

1 vertex

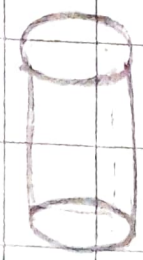

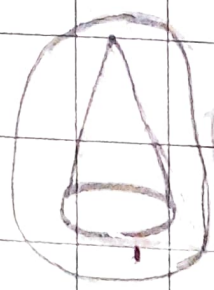

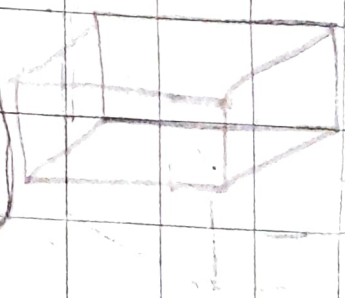

only flat faces

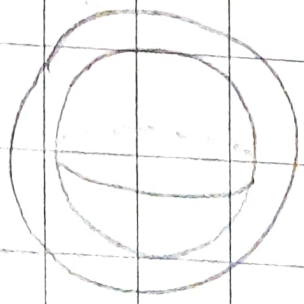

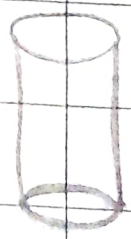

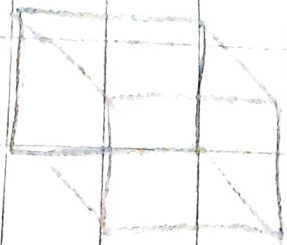

iv. write straight line or curved line.

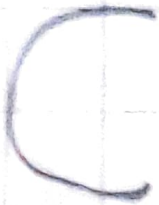

→ Curved line

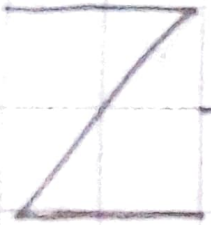

→ Straight line

4.

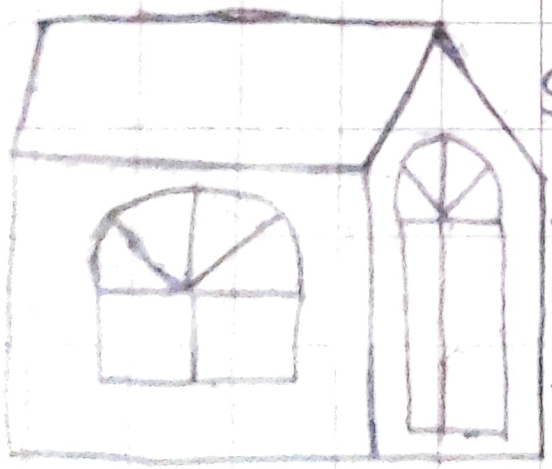

count and write the correct number.

Slanting lines 7

Horizontal lines 7

vertical lines 11

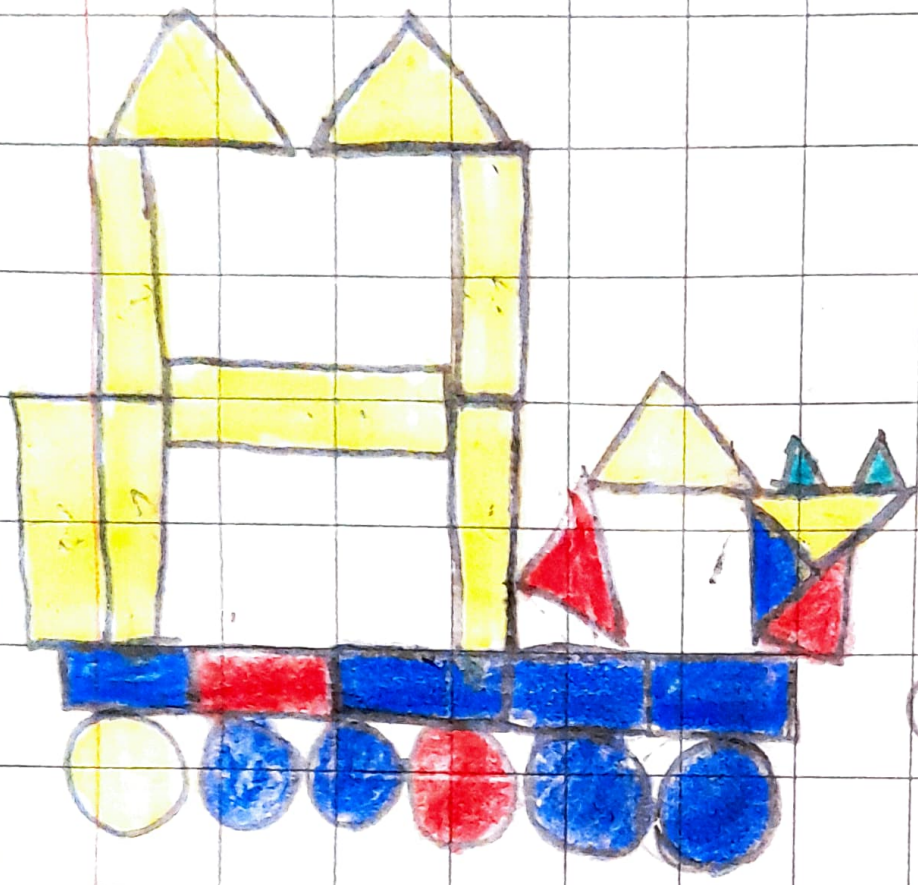

Triangles 9

Rectangles 11

Circles 6