Chapter -8

DATA HANDLING

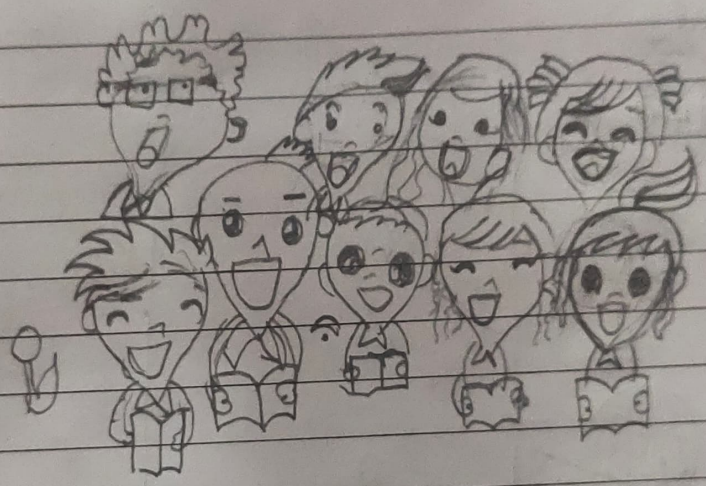

1

	Number of boy	Number of Girls
come in school bus	28	9
come walking	12	3
come in thier car	6	32

1 How many girls are their in John's batch 4.

2 How many boys are their in John's batch 5

28

3 How many girl don't come walking 41

4 How many boys come in the school bus and their car? 34

32

Type of Fruit	Numbe of Fruit	TALLY mark
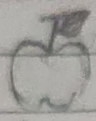	9	
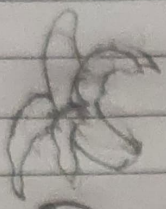	5	
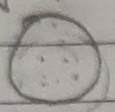	8	
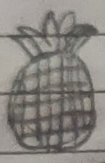	3	
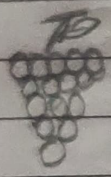	6	
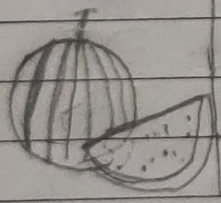	2	

1. which fruit is sold Maximum Apple.

2. which Fruit is sold the least watermelon.