Name- Sadakshi Sahoo, Class-3, 'C'

Date
Page 01

Geometry

a) The 2-D shape has two dimensions.

b) A shape that has 3 sides is triangle.

c) There are 6 faces of a cube.

d) The cylinder 3-D shape has no vertex but has has flat faces.

11

A)

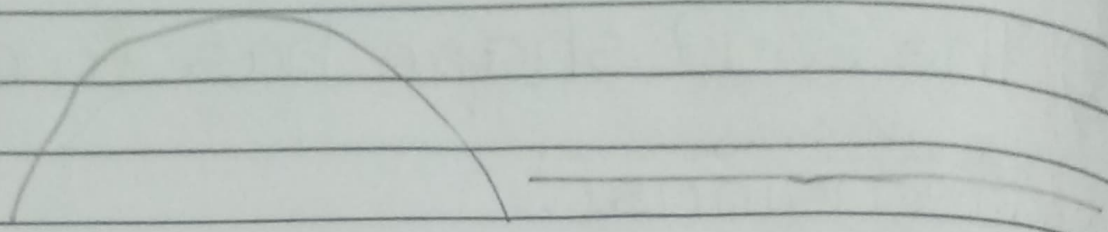

Curved Line Straight Line

B

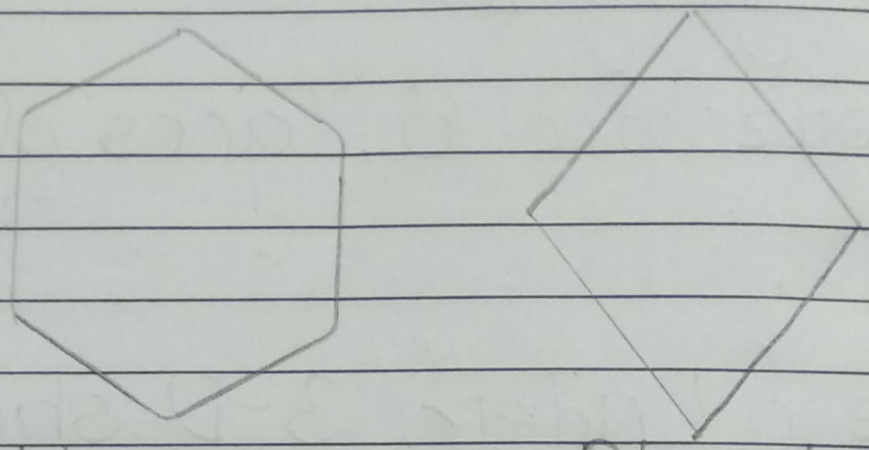

Hexagon Rhombus

c)

Shapes	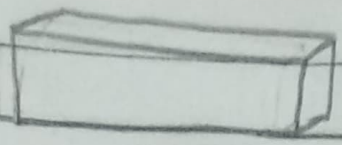	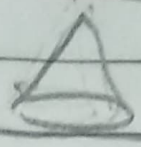
Name	Cuboid	Cone
Flat faces	6	1
Vertices	8	1
Straight edges	12	0

D)

1) 6 Km

2) 1 Km

3) Temple

4) 4 Km