Chapter-8

Geometry

Ayaan Maharana
Class - II
BDA - Fruit

WORKSHEET

1.Choose the correct answer and fill in the blanks.

a.A triangle has __3__ vertices.

i.3 ✓ **ii.4** **iii.5**

b.The Cube **has 4 equal sides.**

i.cuboid **ii.cube** ✓ **iii.square**

c.A hexagon **has 6 sides.**

i. triangle **ii. rectangle** **iii. hexagon** ✓

2.Write TRUE for correct answer and FALSE for wrong answer.

i. A rectangle has 2 equal diagonals.(TRUE

ii. A sphere has 2 flat faces. (FALSE)

iii.We draw straight lines by using a ruler. (TRUE

3.Do as directed.

i.Name the shapes

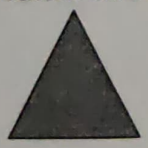

Triangle

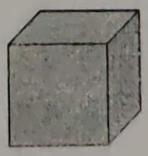

Cube

ii.Identify the shapes of given objects.

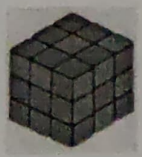

Cube

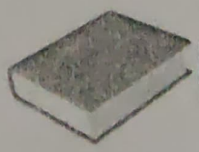

cuboid

ODM EDUCATIONAL GROUP
Changing your tomorrow

iii.Circle the object having:

1 vertex

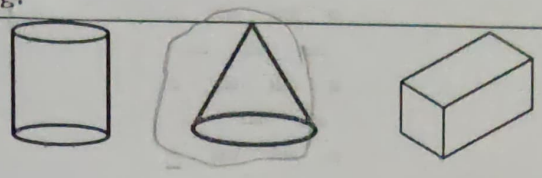

Only flat faces

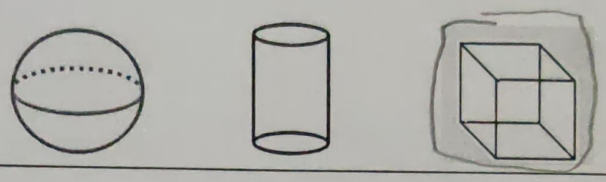

iv.Write straight line or curved line.

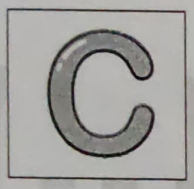

curved

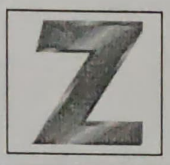

straight

4.

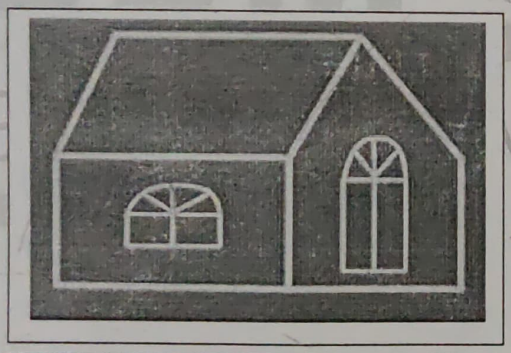

Count and write the correct numbers.

Slanting lines 7

Horizontal lines 7

Vertical lines 9

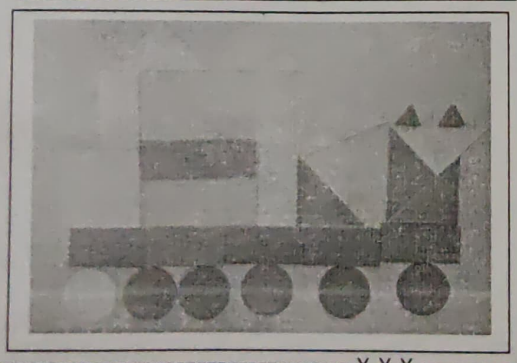

Triangles 9

Rectangles 11

Circles 6

---------- X X X ----------