Pratik Roudray
Roll no - 18
Sec - Flower

Chapter- 7

Division

WORKSHEET

1.Choose the correct answer and fill in the blanks.

a.The answer obtained after division is called the Quotient.

i.Divisor **ii.Remainder** **iii.Quotient**

b.When any number is divided by 1,the quotient is the number it self.

i.itself **ii.Zero** **iii.1**

c.15 ÷ 3 = 5

i.12 **ii.5** **iii.10**

2.Write TRUE for correct answer and FALSE for wrong answer.

i. A number can not be divided by 0.(T **)**

ii. The number which is being divided is the divisor. (F **)**

iii.12 ÷ 12 = 12 (F **)**

3.Do as directed.

i.

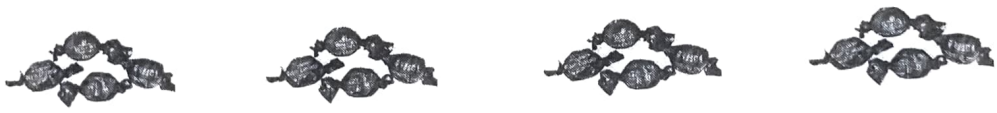

Raju wishes to share 16 toffees among her 4 friends.How many toffees each will get?

Everyone has 4 **toffees.**

We write 16 ÷ 4= 4.

ODM EDUCATIONAL GROUP
Changing your Tomorrow

ii.

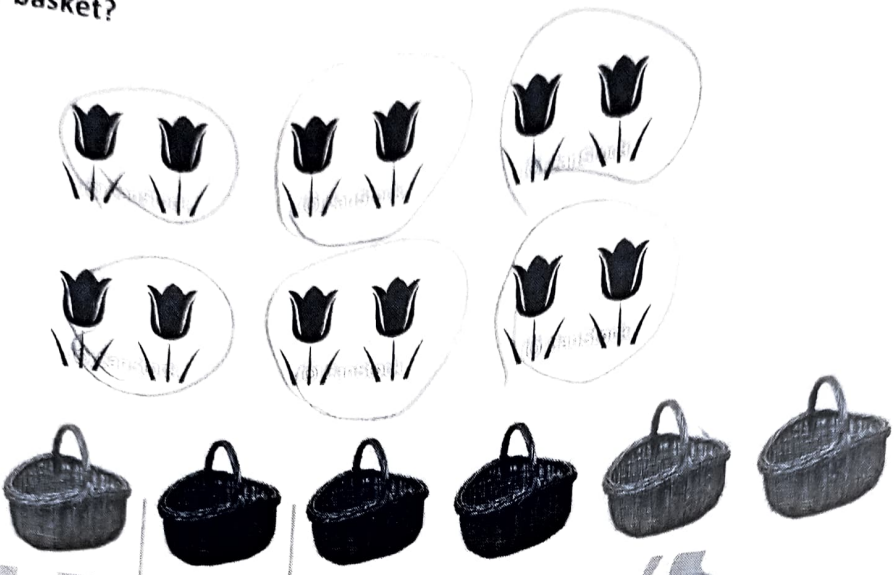

Put 12 flowers equally in 6 baskets.How many flowers will be there in each basket?

Basket 1: 2, Basket 2: 2, Basket 3: 2

Basket 4: 2, Basket 5: 2, Basket 6: 2

iii.

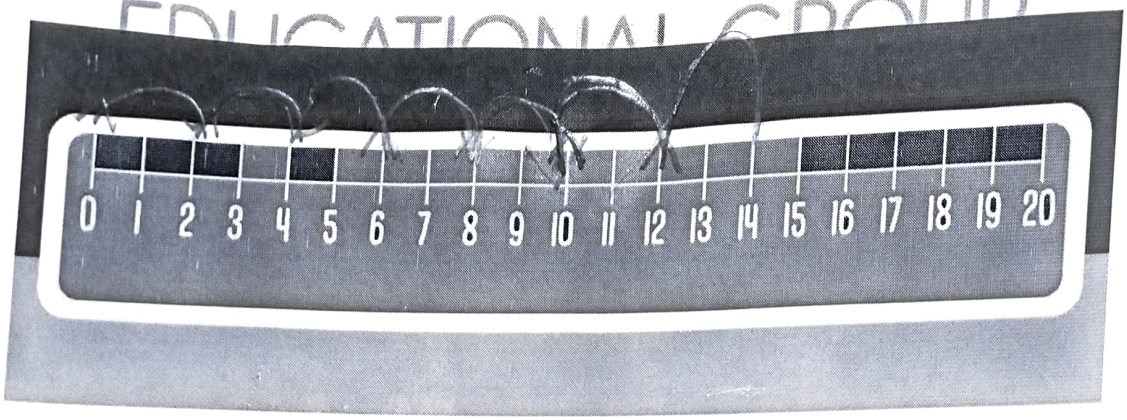

Divide 14 by 2 using a number line.

14 ÷ 2= 7

iv.Fill in the blanks.

35 ÷ 5= 7

7 × 5 = 35

ODM EDUCATIONAL GROUP

3.Solve the following.

i.Divide 28 ice -creams equally among 4 students.

7
4 | 28
-28
00

ii.Raj reads 54 pages of a book in 6 days. How many pages did she read in a day ?

EDUCATIONAL GROUP

~~Number reading book tomorrow~~ Pages - 54

Number day - 6

9
6 | 54
-54
0

So,she reads 9 pages in a day.

Is reading book a good habit? Yes/no (Put tick).

******