chapter- 9

Measurement

WORKSHEET

1.Choose the correct answer and fill in the blanks.

a.The body parts are the non-standard **units of length.**

i.arbitrary ii.non-standard

b.Length of an object may be measured by some other smaller **objects.**

i.smaller ii.bigger

c.Objects which are used to measure the length of other objects are called standard

i.arbitrary ii.standard

d.The pan having more weight moves down **.**

i. up ii.down

e. weight **gives us an idea of whether an object is heavy or light.**

i.length ii.weight

2.Do as directed

i.

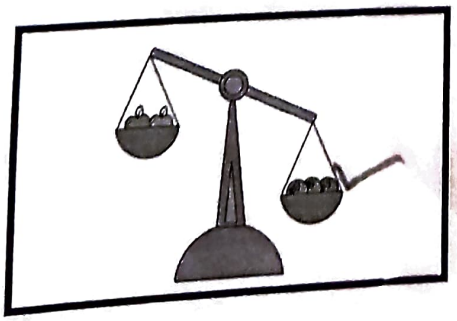

Tick the heavier object.

ODM EDUCATIONAL GROUP Changing your Tomorrow

ii.

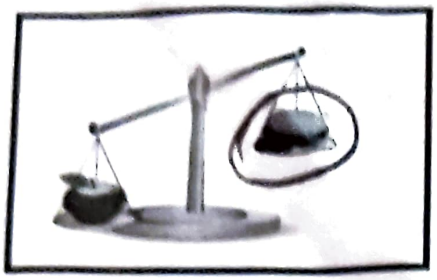

Circle the lighter object

iii.Colour the heaviest object.

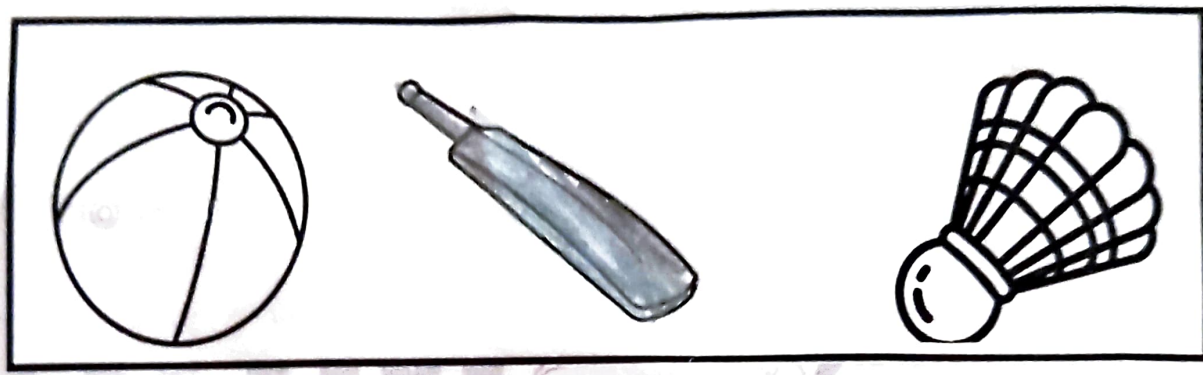

iv.

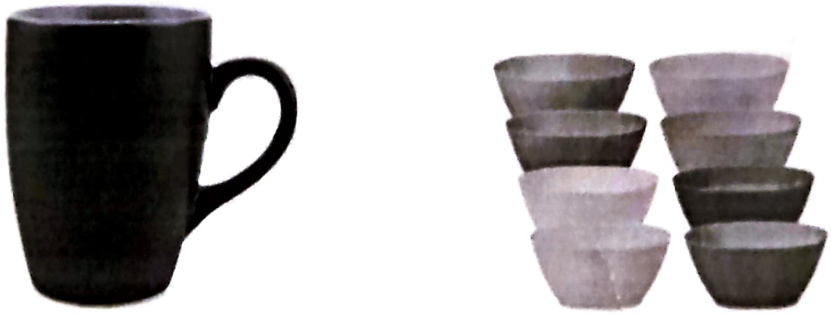

Capacity of mug is equal to that of 8 bowls.

v.

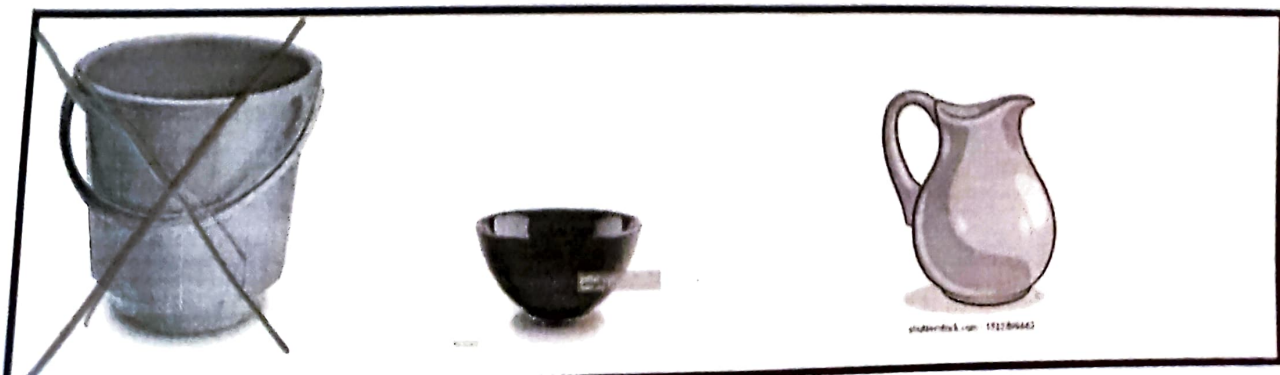

Cross the container whose capacity is maximum.

3.i.Fill in the blanks after measuring the objects using given arbitrary and non-standard units.

a.Your pencil box is ___3___ erasers long.

b.Width of the door is ___6___ cubits long.

c.My room's length is ___8___ steps long.

ii.Draw the pictures.

A cubit

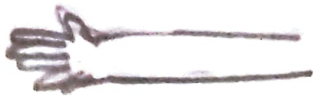

A handspan

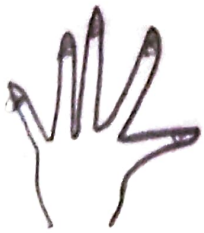

_____ x _____

EDUCATIONAL GROUP
ur Tomorrow