Chapter-13

# Time

## WORKSHEET

1. Fill in the blanks.

   a.Thursday comes after wednesday

   b.July comes before October.

   c.Republic Day is celebrated on 26 th of January .

   d. The longer hand is the minut hand.

   e. The time from noon to night is known as a.m.

2. Do as directed.

   a.Write the time shown by each clock.

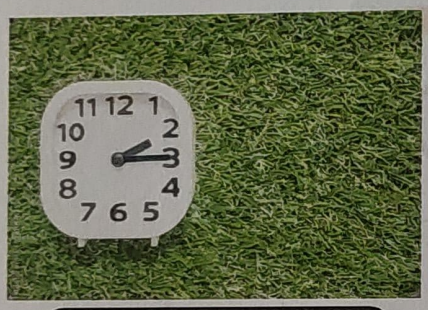

Quarterpast 2

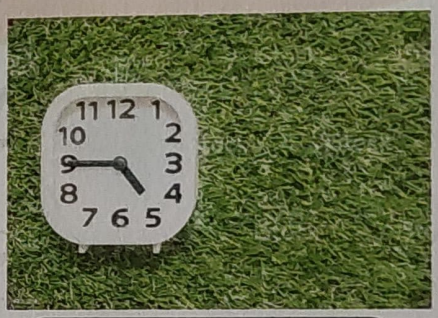

Quarter to 6

   b. Draw the hands according to the given time.

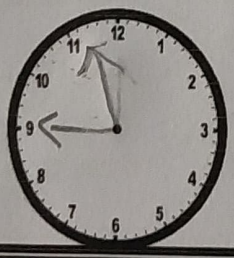

Quarter to 11

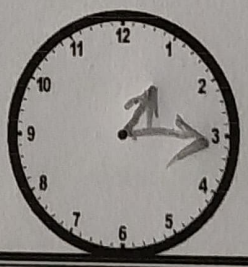

Quarter past 1

c. Which days are known as weekend?
Write the names in the given box.

| | |
|---|---|
| satur day | Sunday |

d. Write the given months in the correct tray.

AUGUST NOVEMBER
FEBRUARY

| Having 31 days | Having 30 days |
|---|---|
| August | November |

e. Write the missing days.

MONDAY, Tuesday, WEDNESDAY, Thursday, FRIDAY.

3. Match the followings.

| A | B |
|---|---|
| Saturday | 3:30 |
| Hour hand | 366 days |
| Half past 3 | 1 year |
| Leap year | 6th day of the week |
| 12 months | Shorter hand. |

XXXX