Geometry

15/11/2021

1 ex - 13 (A)

a A dot represents a point.

b A line has no end points

c line segment has two end points

d A line can be extended in both directions

e A line segments has a fixed length.

2)

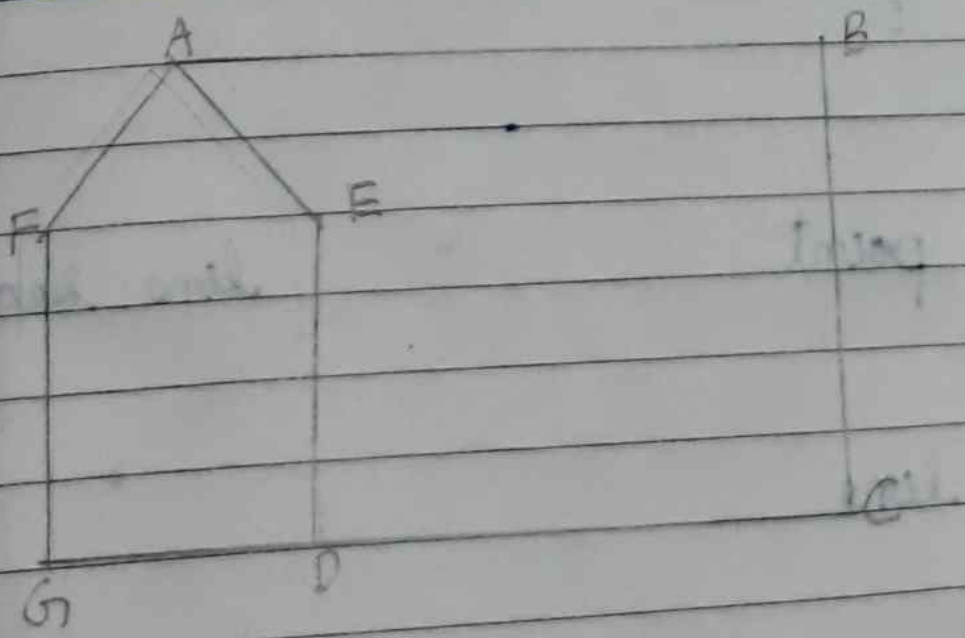

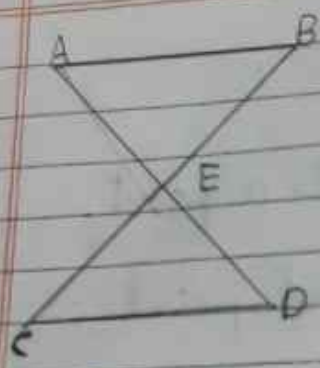

8

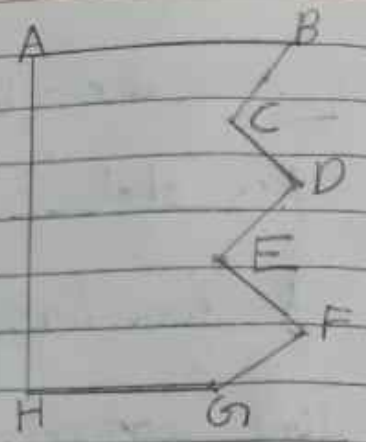

8

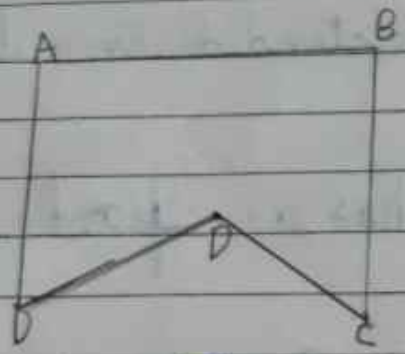

5

3) • point

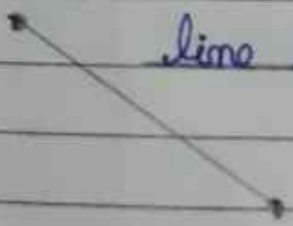

line segment

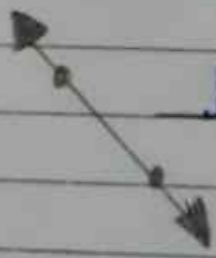

line

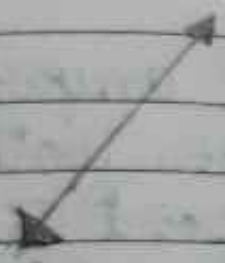

line

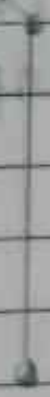

line segment

point

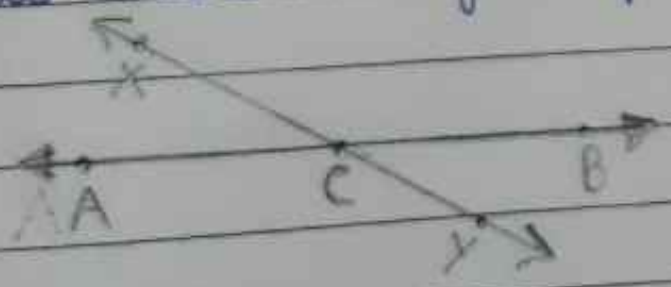

4 Draw a line AB of any length. Mark a point C on the line anywhere Draw another line XY passing through C

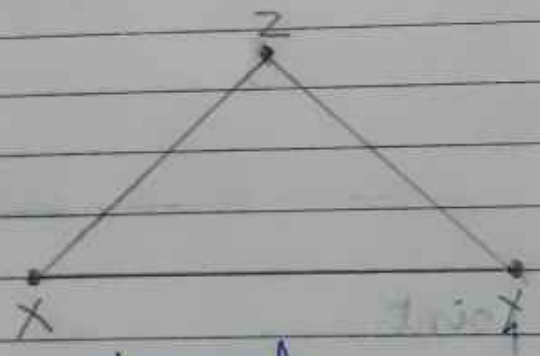

5 Mark points X and Y anywhere on the sheet and then join both the points. Also mark a point Z anywhere above the line and then join Z with points X and Y. What shape do you get.

triangle