CHAPTER - 15 GEOMETRY

Exercise 15A (a)

8 Construction angles of the following.

a) 45°

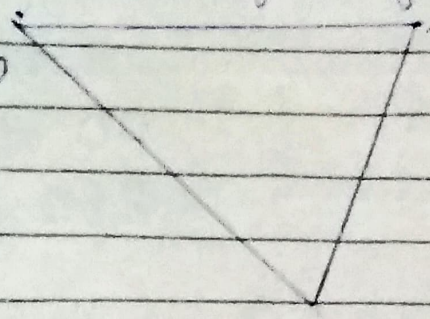

b) 75°

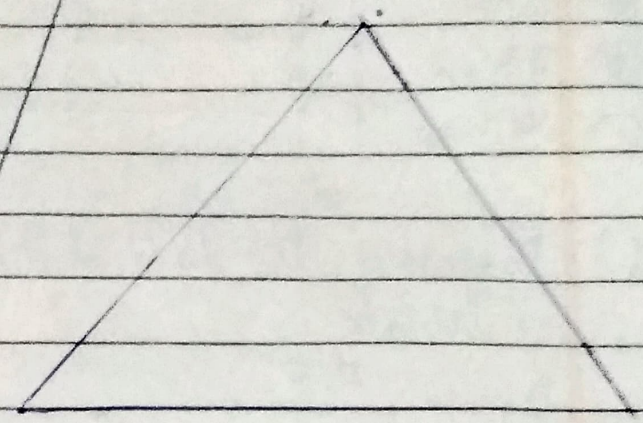

c) 90

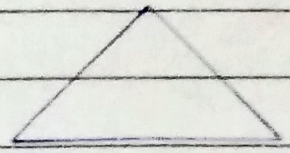

d) 135°

d)

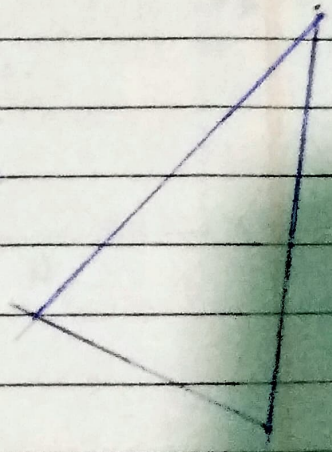

e)

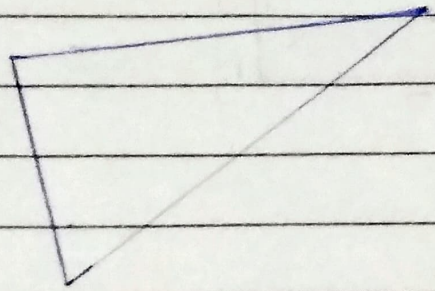

150°

f)

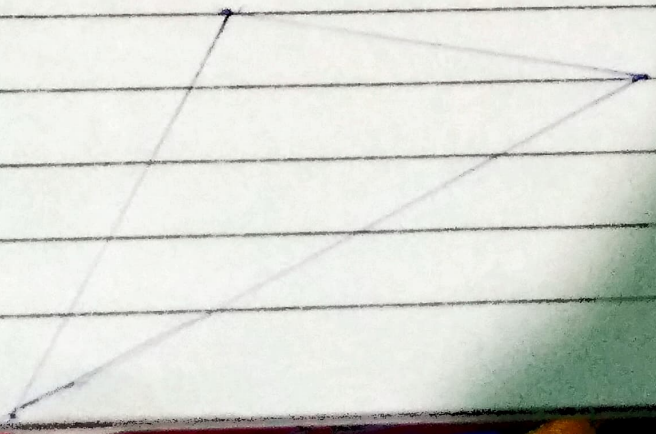

120°

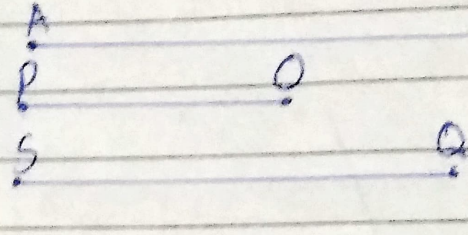

5 Draw line segment of the following

(a) 8 cm
(b) 2.8 cm
(c) 4.5 cm

E = AC of 8
= PO of 2.8 m
= SQ of 4.5 cm