5 40283 = forty-[illegible]

B. Write the number shown on each abacus.

1

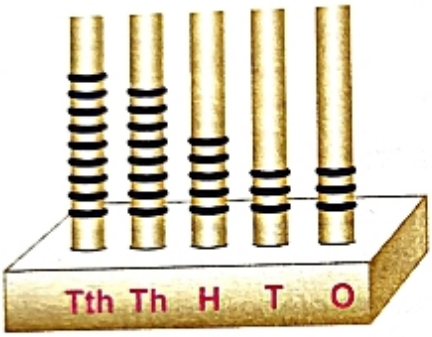

Figure 98533

Words ninty eight thousand five hundred thirty three

2

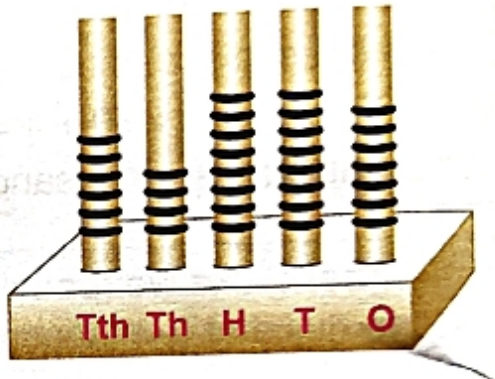

Figure 63887

Words Sixty three thousand eight hundred eighty seven

3

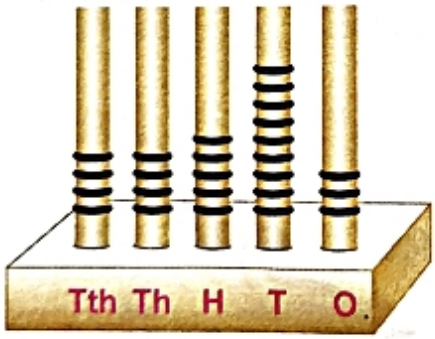

Figure 44593

Words forty four thousand five hundred ninety three

4

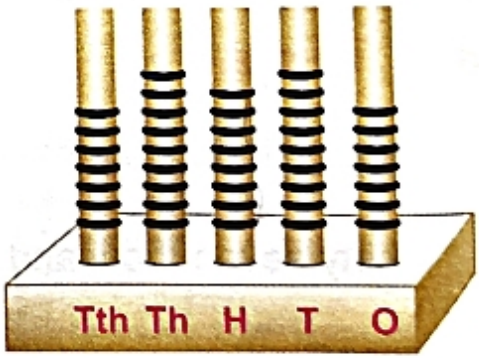

Figure 79897

Words seventy nine thousand eight hundred ninty seven

Scanned By Scanner Go

10.5.2021

NO - C

c- Draw each of the following numbers on an abacus.

a)

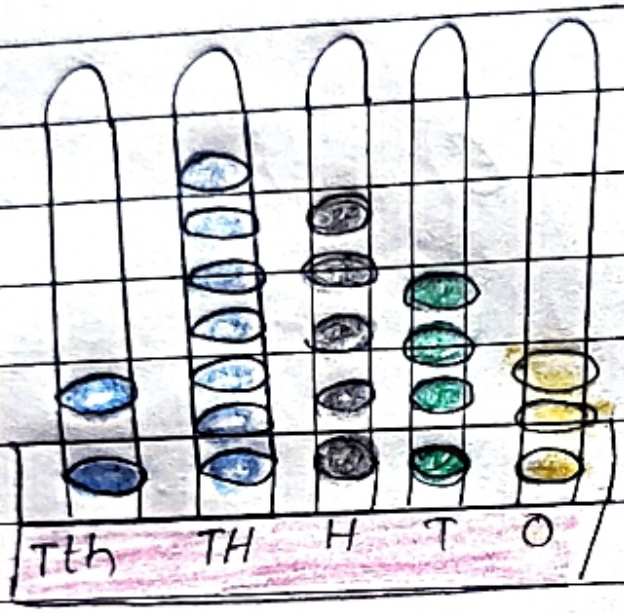

figure - 27643

(b)

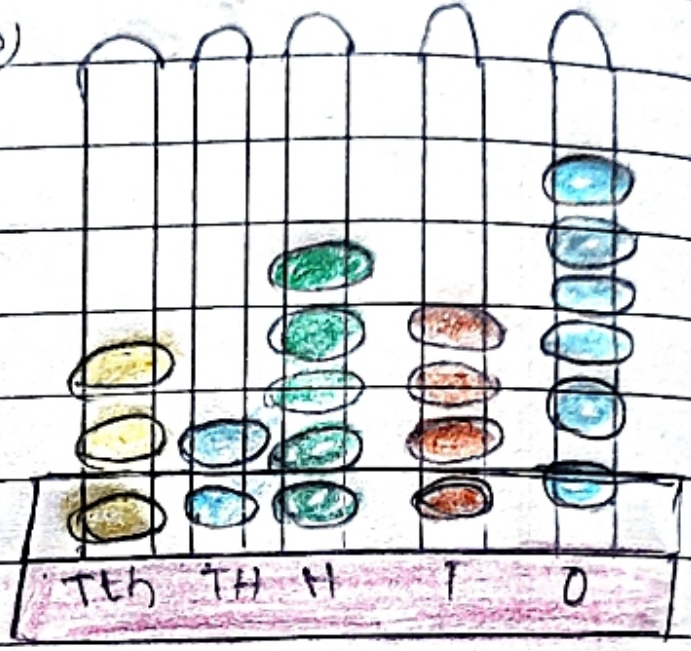

figure - 32647

(c)

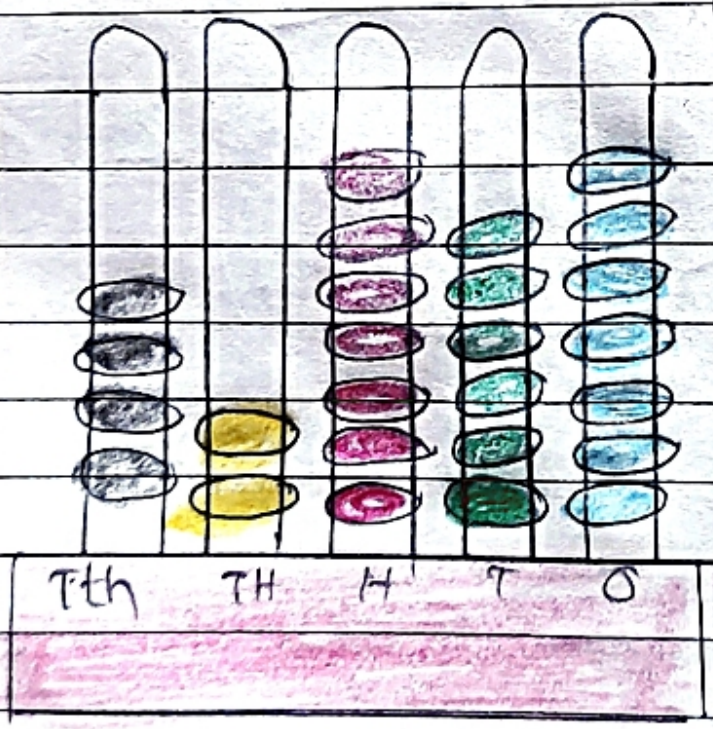

figure - 42767

(d)

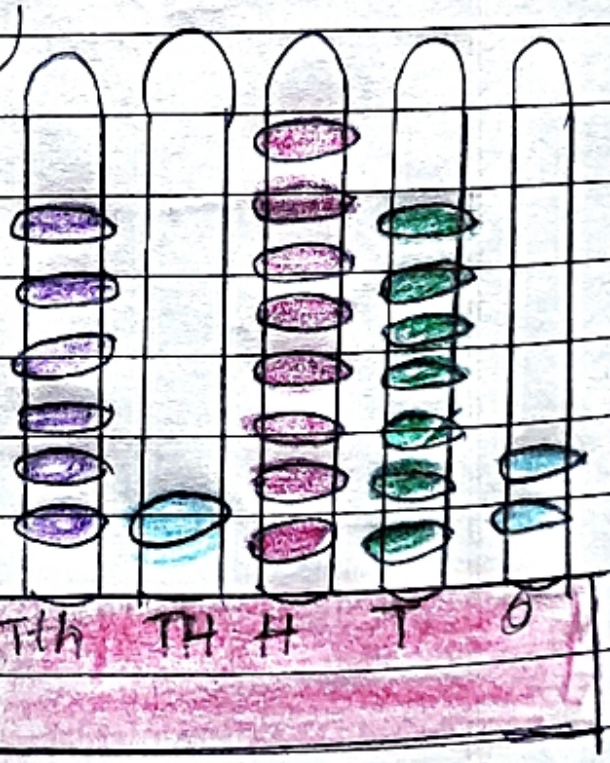

figure - 61872

Scanned By Scanner Go

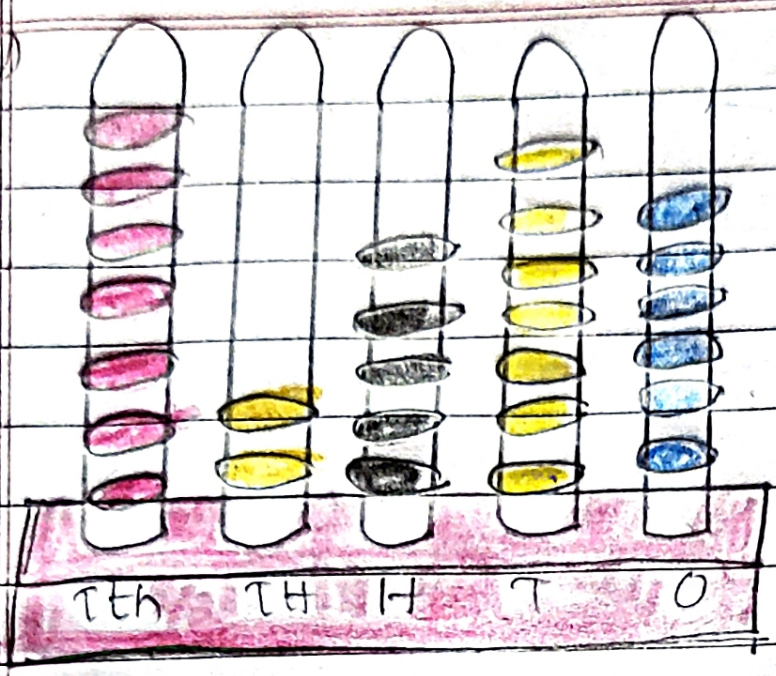

Figure 72678