Exercise

1. Count the following in tens and ones.

(a)

Tens	Ones

1 Tens + 8 Ones = 1 8

(b)

Tens	Ones

4 Tens + 1 One = 4 1

(c)

Tens	Ones

2 Tens + 5 Ones = 2 5

2.

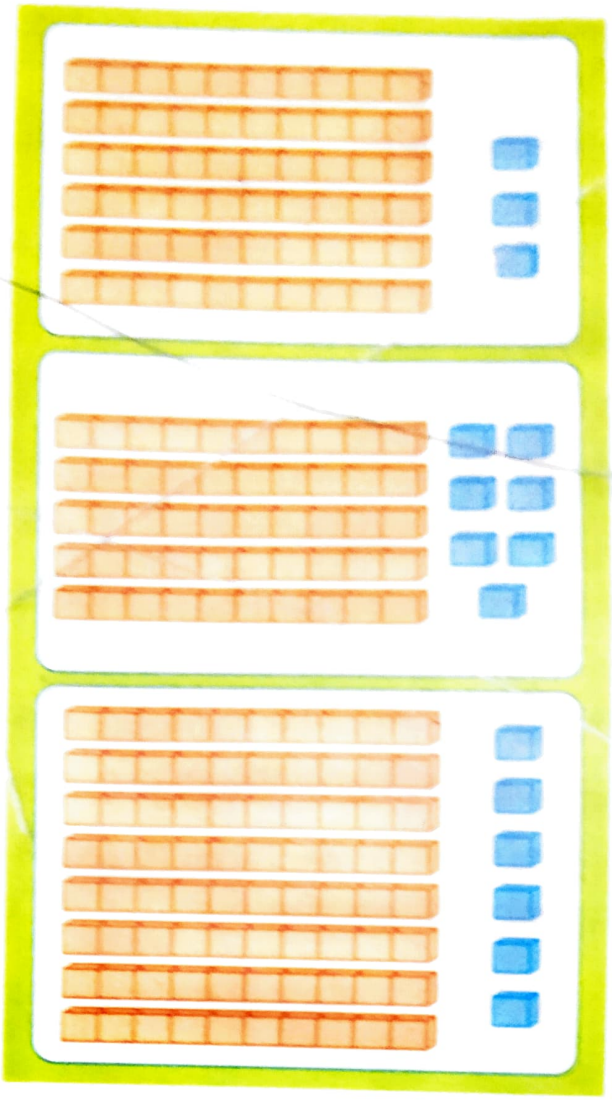

Match the following :

86

63

57

Fifty seven

Eighty six

Sixty three

3. Represent in numeral form.

One ten and eight ones

18

Four tens and 1 one

41

Seven tens and four ones

74

Two tens and nine ones

29

Nine tens and nine ones

99