Exercise

1. Count the following in tens and ones.

(a)

Tens	Ones
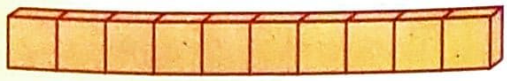	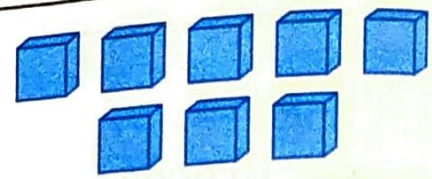

10 Tens + 8 Ones = 1 8

(b)

Tens	Ones
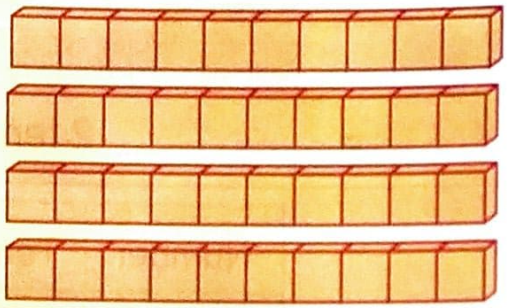	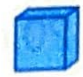

4 Tens + 1 One = 4 1

(c)

Tens	Ones
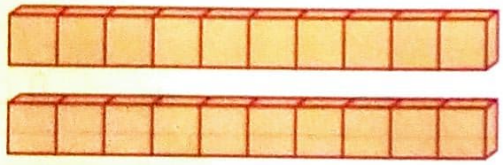	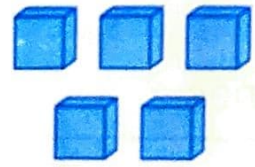

2 Tens + 5 Ones = 2 5