6.8 Word Problems

1. A box contains 12 red balls and 10 green balls. How many balls are there altogether ?

	T	O
	1	2
+	1	0
	2	2

2. Deepu has 64 red colour balloons and 27 blue colour balloons. How many balloons does he have ?

	T	O
	6	4
+	2	7
	9	1

3. Vicky has 72 flowers. Jyoti gave him 18 more flowers. How many flowers does Vicky have now ?

	T	O
	7	2
+	1	8
	9	0

4. There are 40 birds on a tree and 21 birds on another tree. How many birds are there in all ?

	T	O
	4	0
+	2	1
	6	1

5. There are 17 apples in a basket and 86 apples in another basket. How many apples are there altogether ?

	T	O
	1	7
+	8	6
	10	3

6. Ashu has 53 toffees. Ritu has 22 toffees. How many toffees do they have altogether ?

	T	O
	5	3
+	2	2
	7	5

7. There are 18 books in a book shelf and 13 books in another book shelf. How many books are there altogether in both the shelves ?

	T	O
	1	8
+	1	3
	3	1