2. Subtract and answer.

(a) 9 − 3 = 6

(b) 5 − 2 = 3

(c) 5 − 4 = 1

(d) 8 − 6 = 2

(e) 9 minus 4 equals 5

(f) 7 reduced by 5 is 2

(g) 3 decreased from 6 equals 3

(h) 6 less than 8 is 2

(i) 5 subtracted from 9 gives 4

(j) The difference between 6 and 2 is 4

3. Subtract using number line and fill in the boxes.

(a)

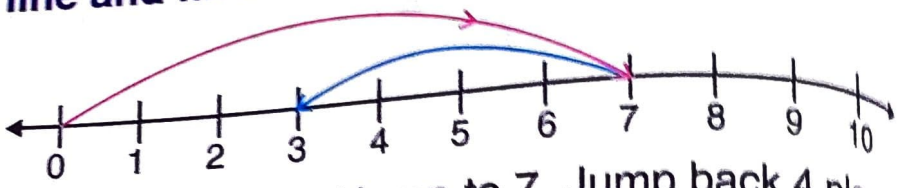

7 − 4 = 3

Method : Start from 0 and jump to 7. Jump back 4 places and you will reach 3.

(b)

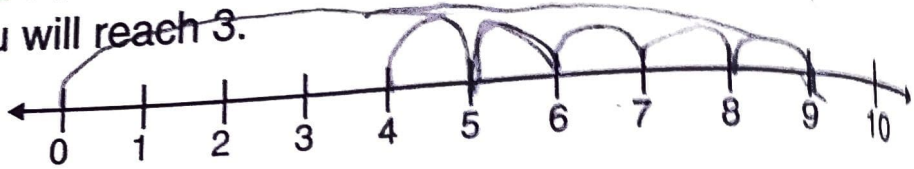

9 − 5 = 4

(c)

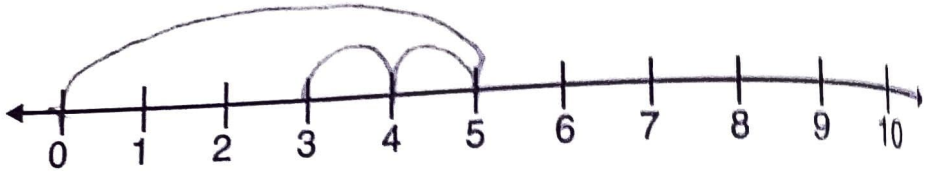

5 − 2 = 3

(d)

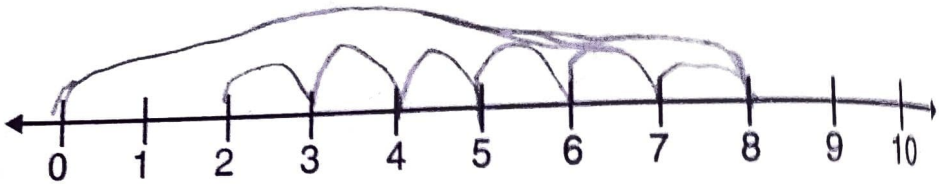

8 − 6 = 2

(e)

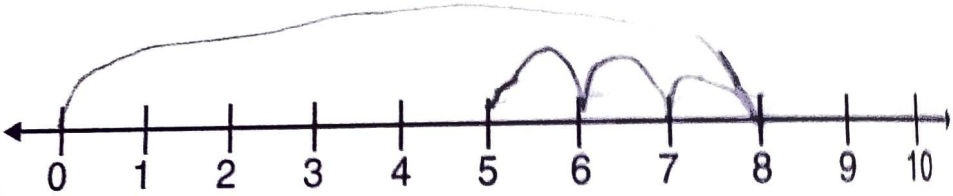

8 − 3 = 5

(f)

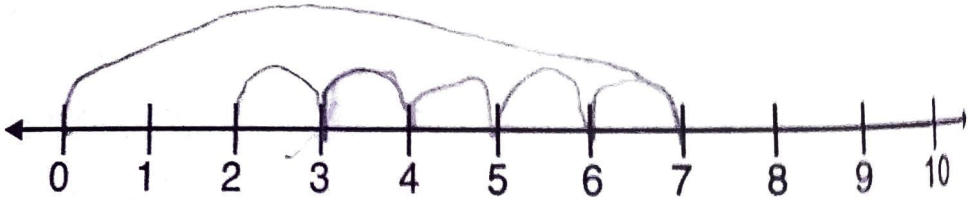

7 − 5 = 2