

C.W

25.1.22

TUE


classmate

Date

Page 72

DATA HANDLING Exercise 21 B pg-176

1) Daily sale of sugar in a departmental store is shown in the bar graph below.



Scale 1 cm = 300 kg

Ans-a) Monday

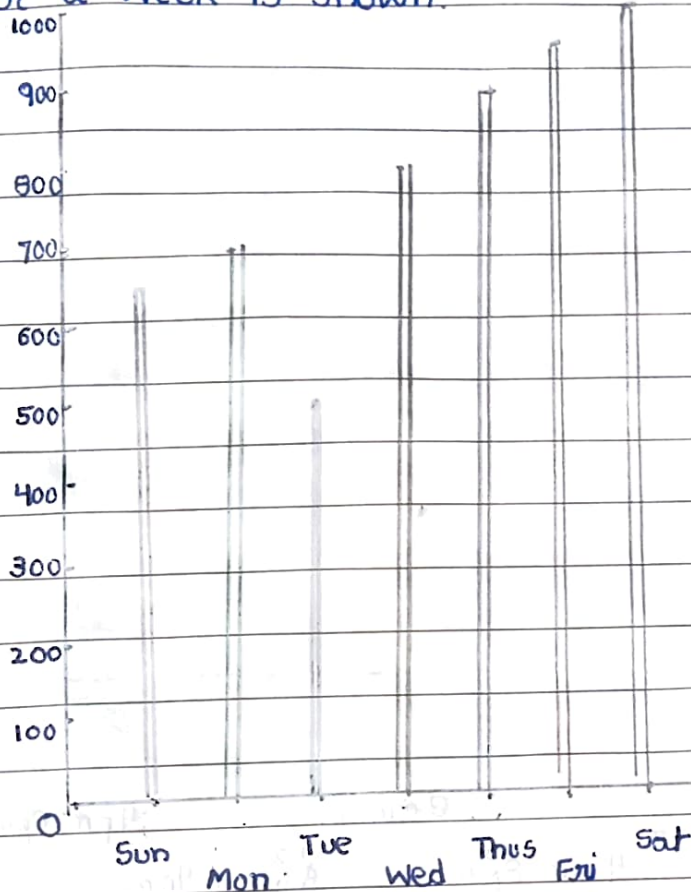
b) Thursday

c) 6150 kg

d) Saturday and Sunday

e) Rs. 2,58,300

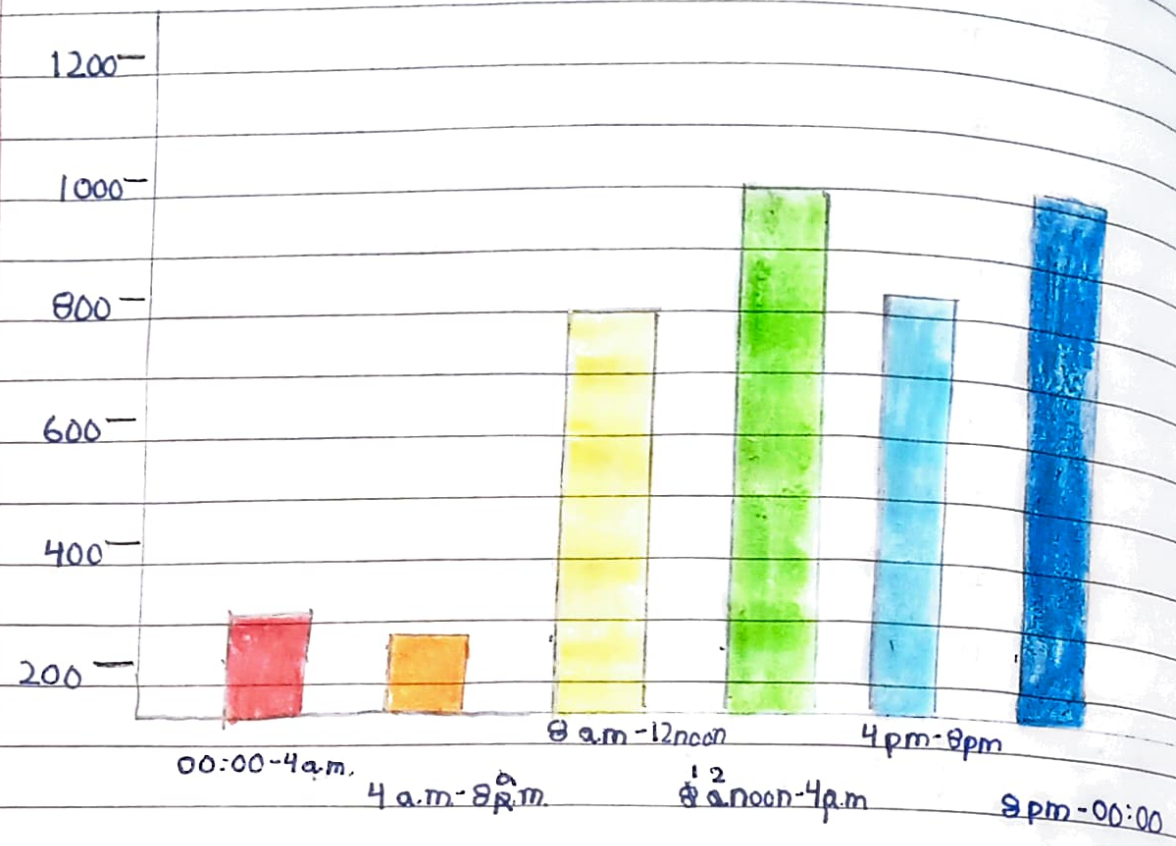
2) In the bar graph below, sale of chocolates from a store for a week is shown.



1 sq. cm = 100 chocolates


- a) Saturday
- b) Tuesday
- c) 5500
- d) ₹ 1,37,500

3. The customer visit graph of the medical shop.



- a. 12 noon to 4 p.m.
- b. 4 a.m. to 8 a.m.
- c. 4450
- d. 2900 people

4. Sale of few items in a departmental store is as per the details given below for a week.



- a. Clothes.
b. Sports items.
c. 6800
d. Clothes and Food